# Sumas En imágenes

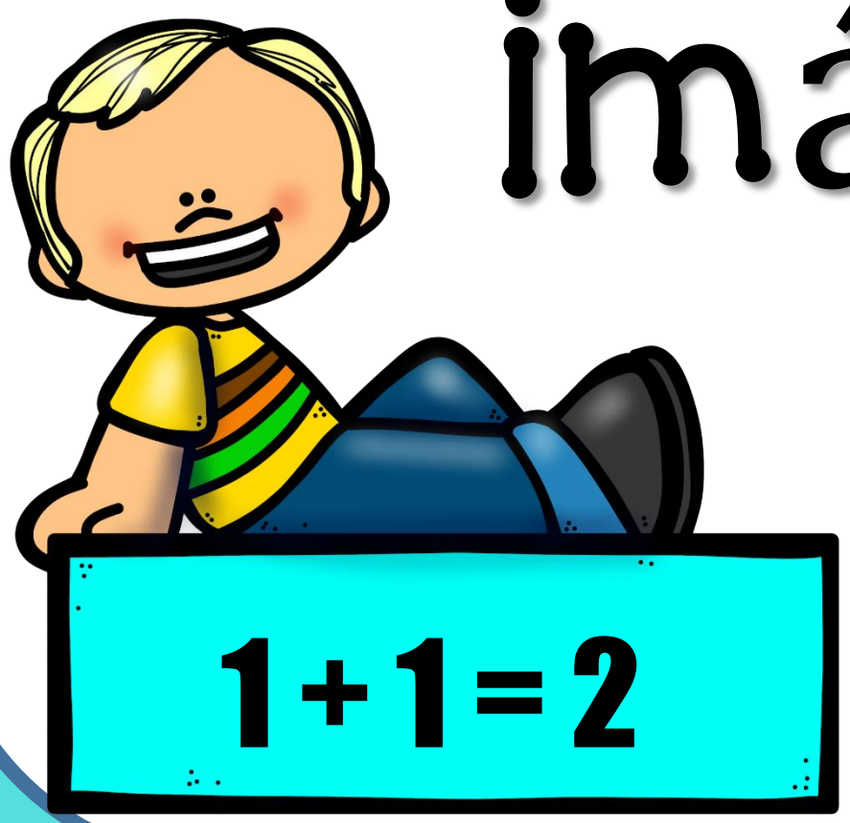


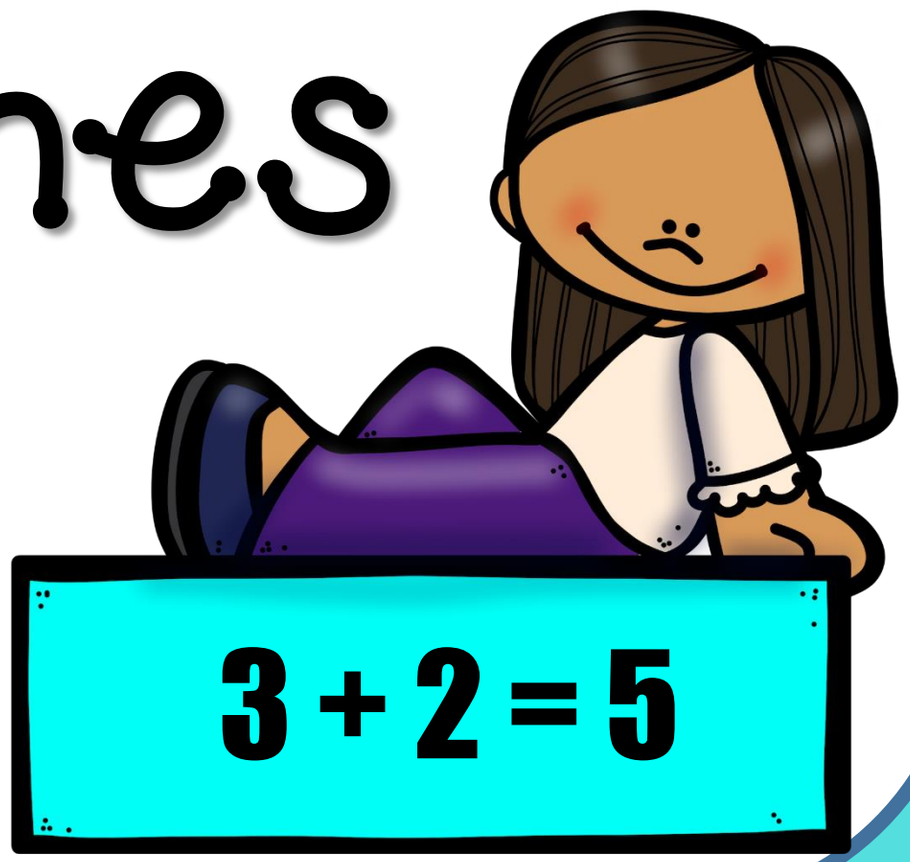

# Sumas sin llevada

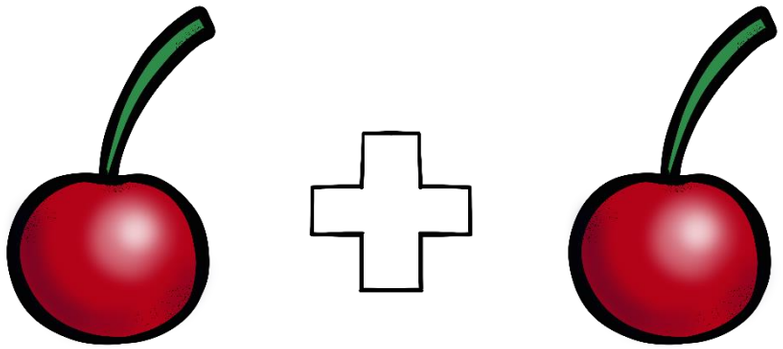

1 + 1 = 2

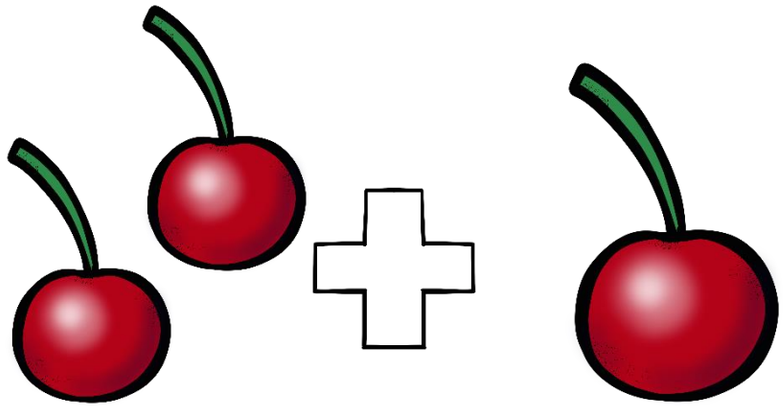

_ + _ = _

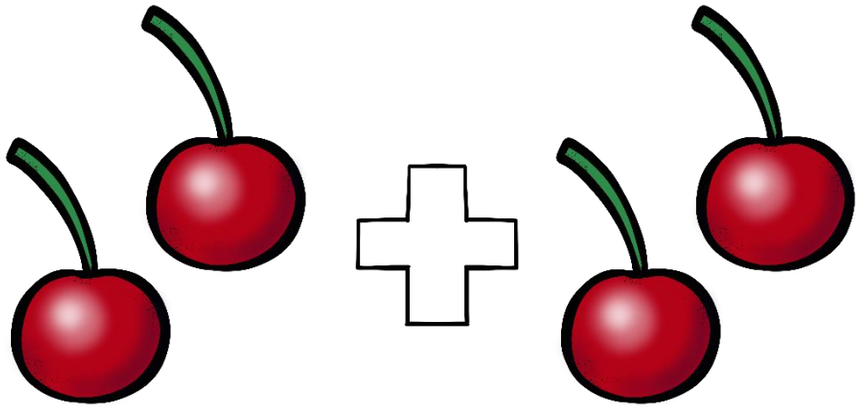

_ + _ = _

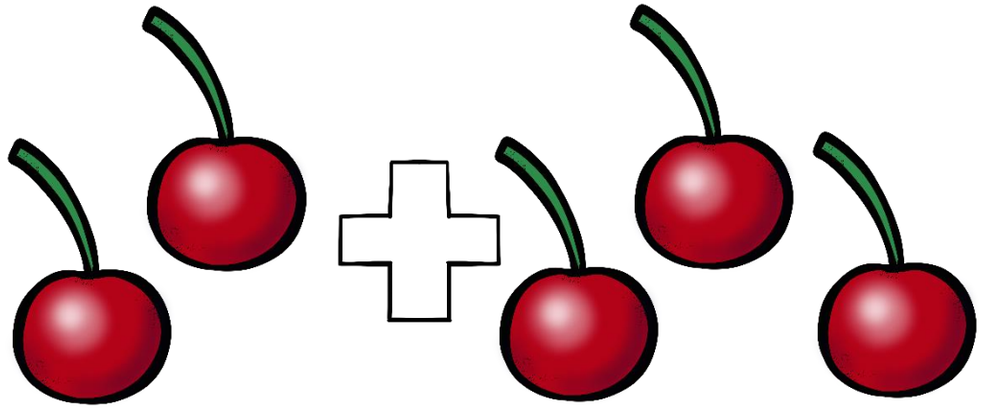

_ + _ = _

# Sumas sin llevada

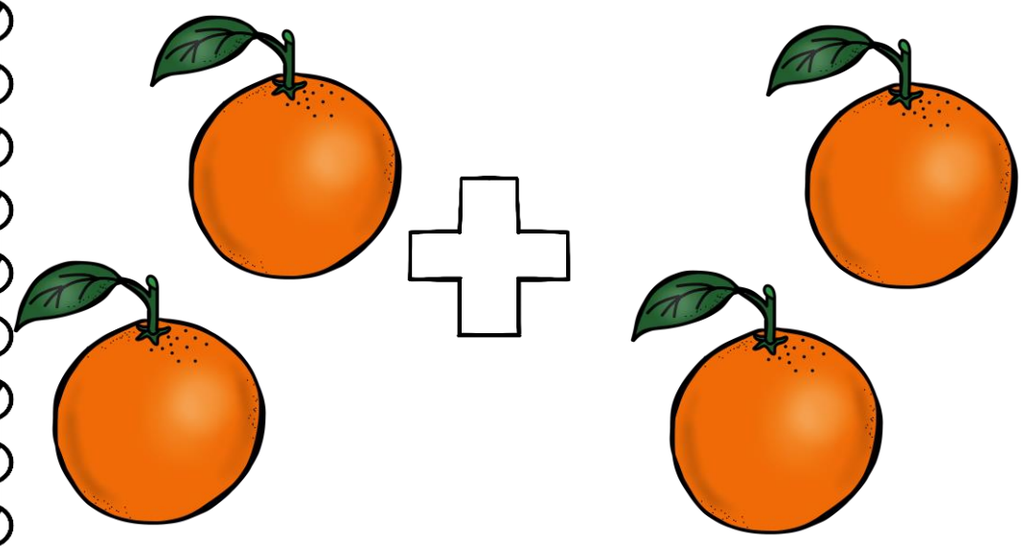

2 + 2 =4

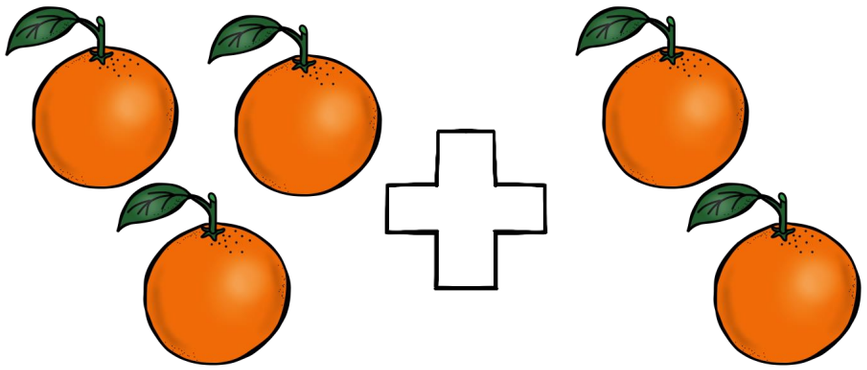

_ + _ = _

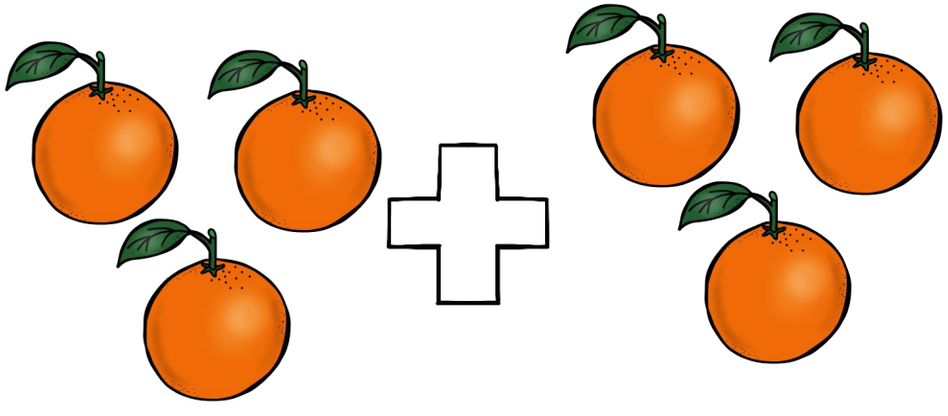

_ + _ = _

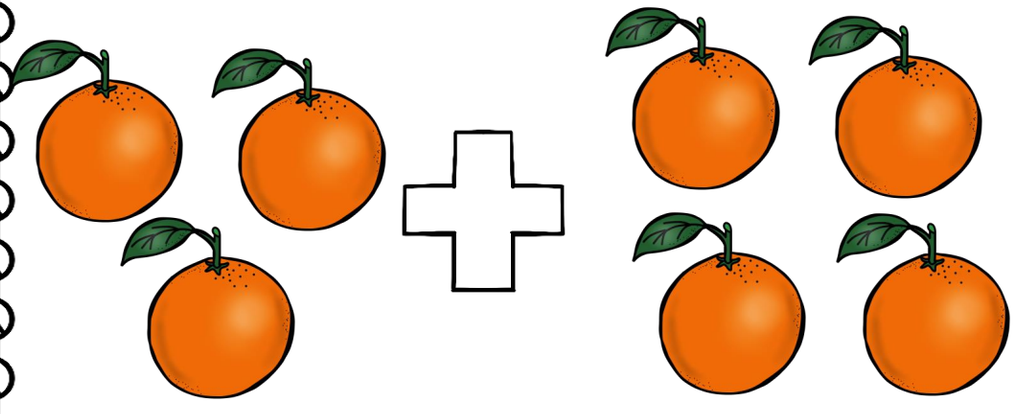

_ + _ = _

# Sumas sin llevada

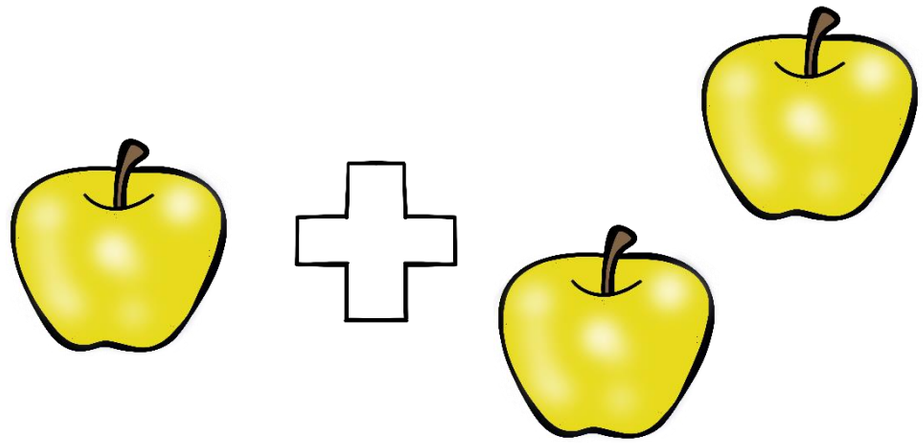

1 + 2 =3

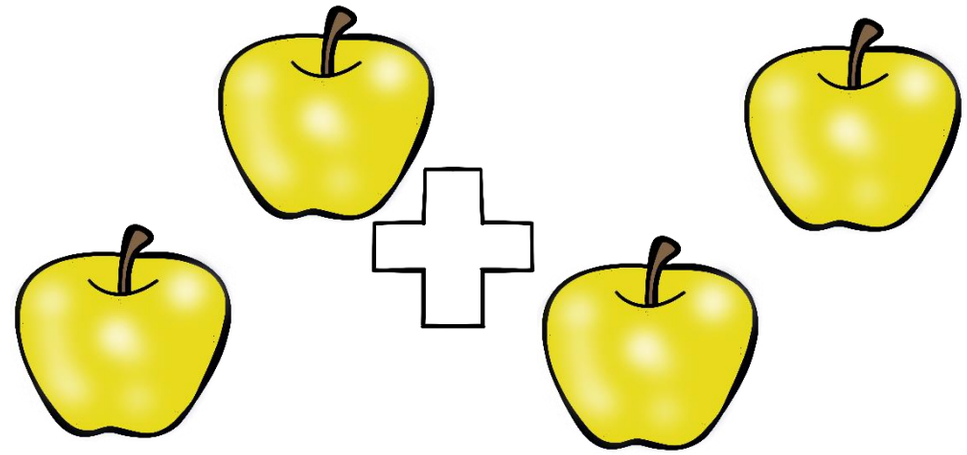

_ + _ = _

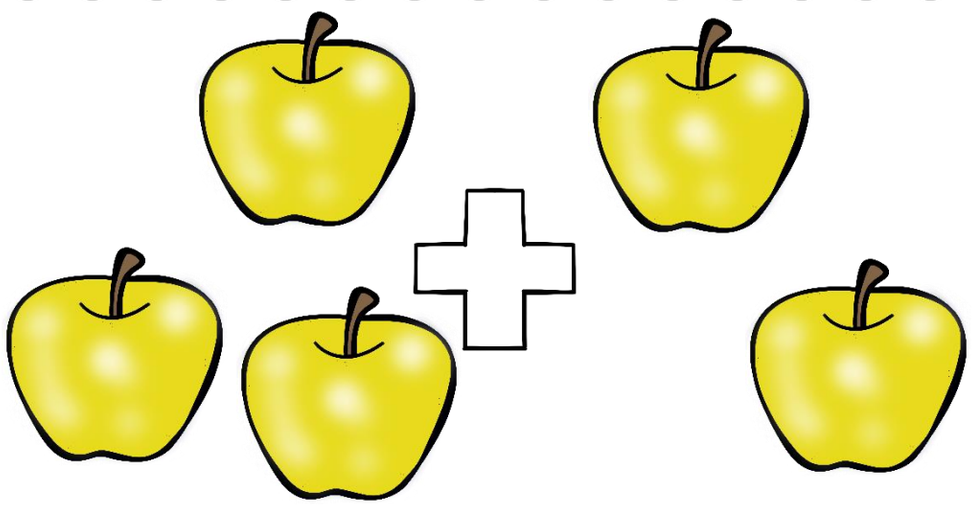

_ + _ = _

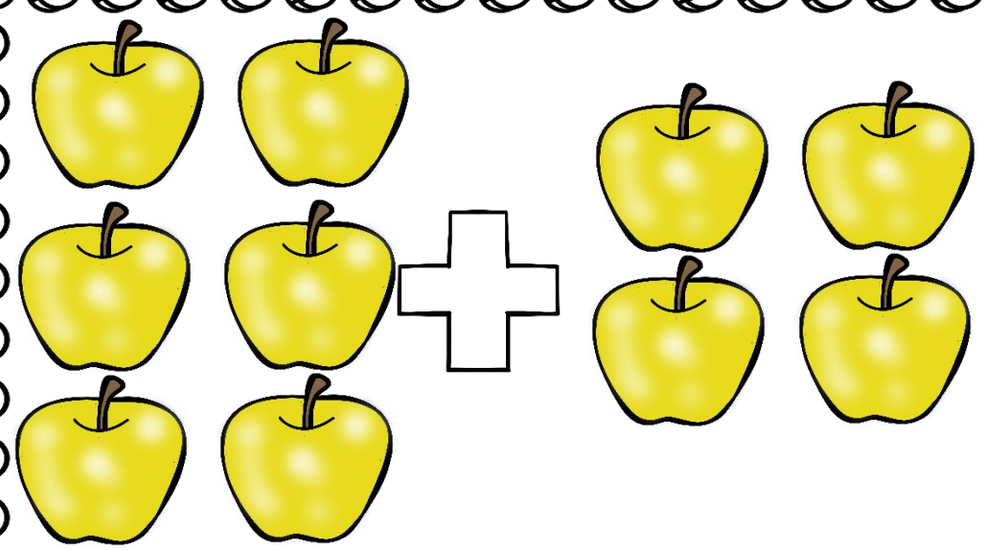

_ + _ = _

# Sumas sin llevada

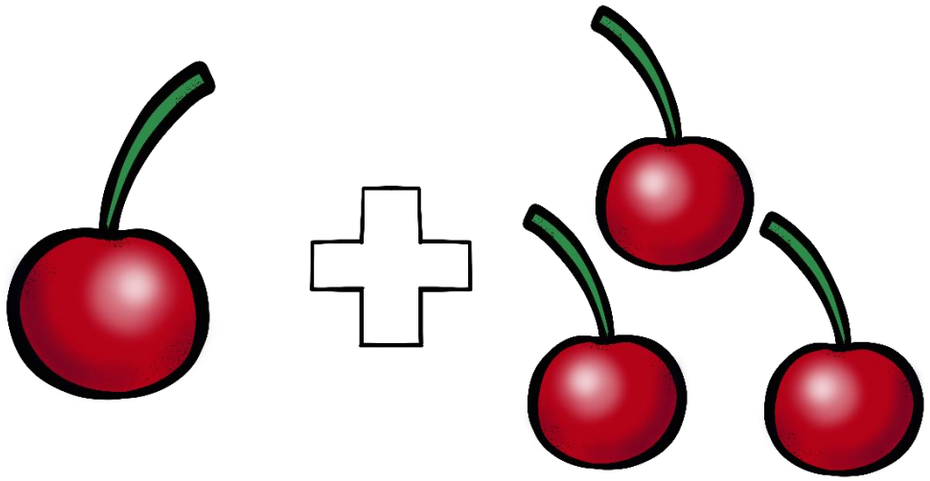

1 + 3 =4

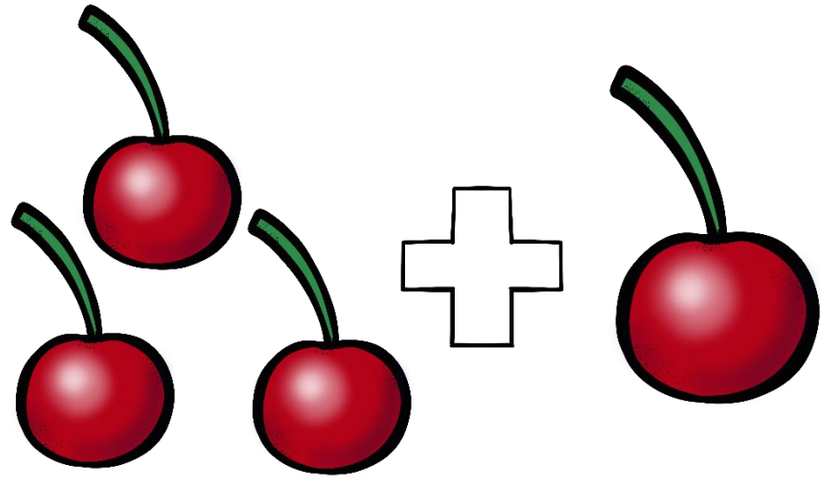

_ + _ = _

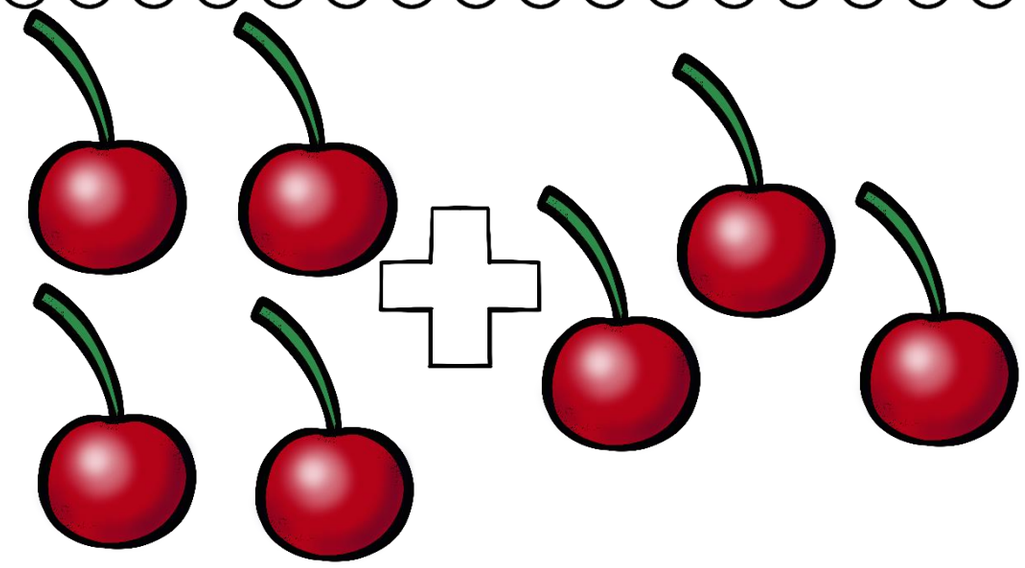

_ + _ = _

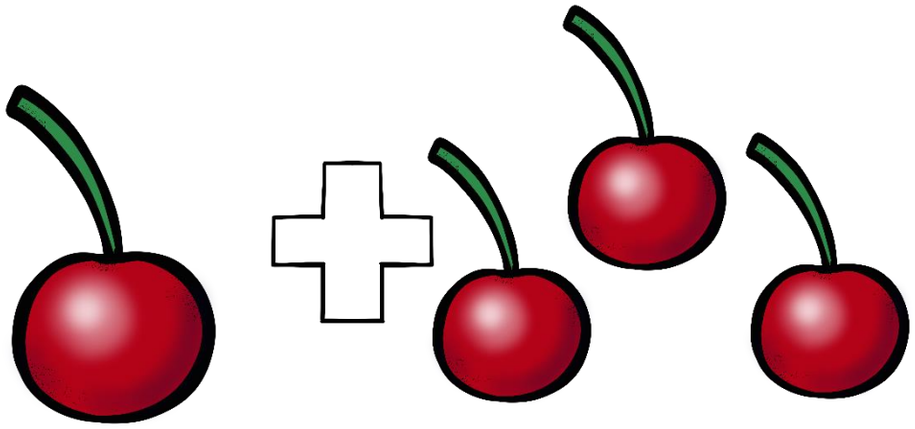

_ + _ = _

# Sumas sin llevada

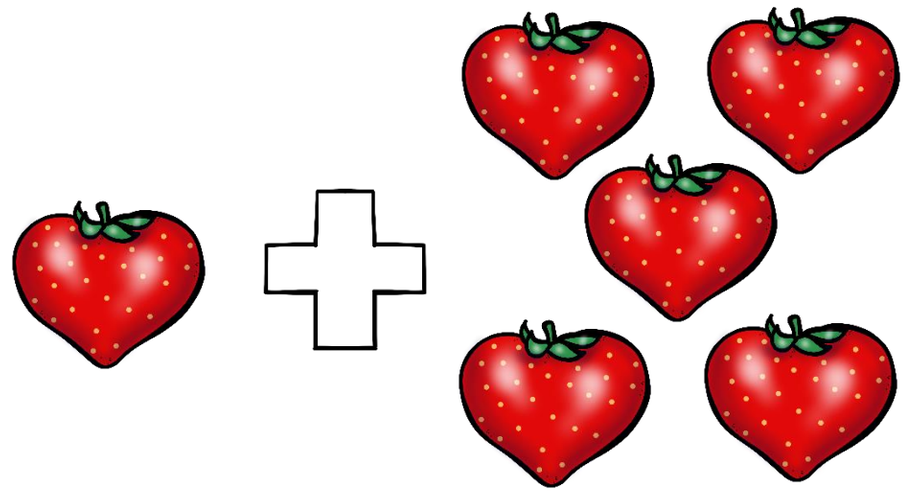

1 + 5 =6

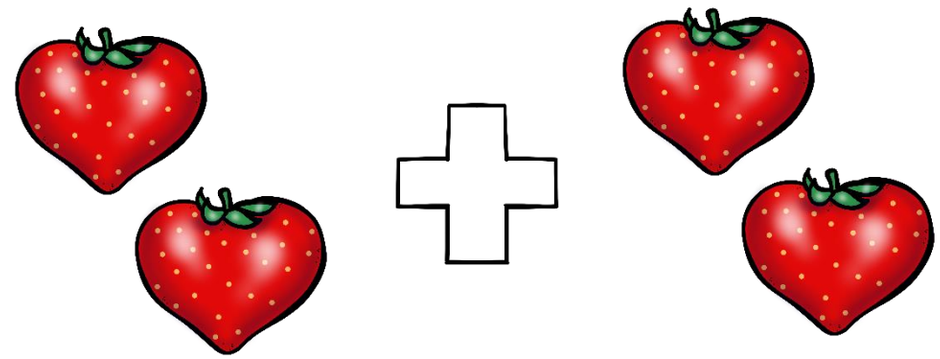

_ + _ = _

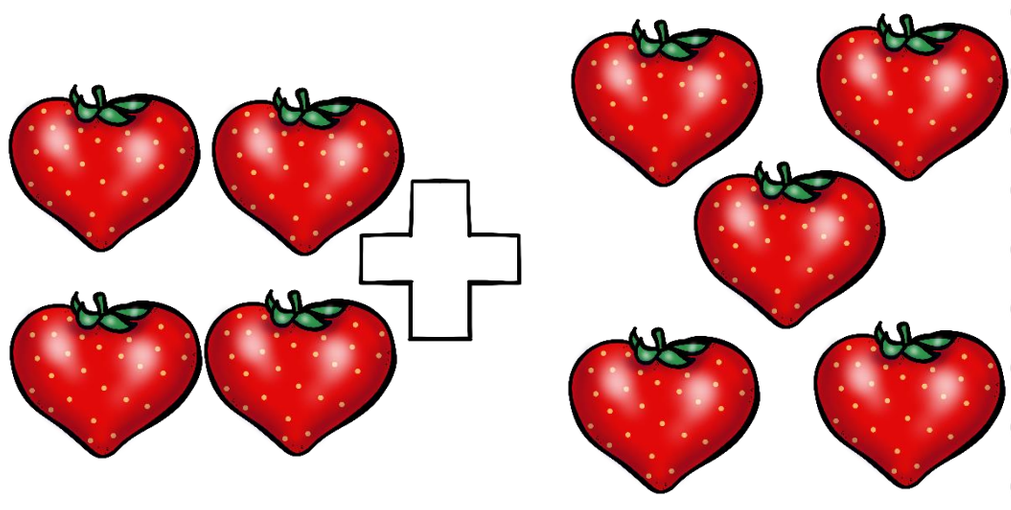

_ + _ = _

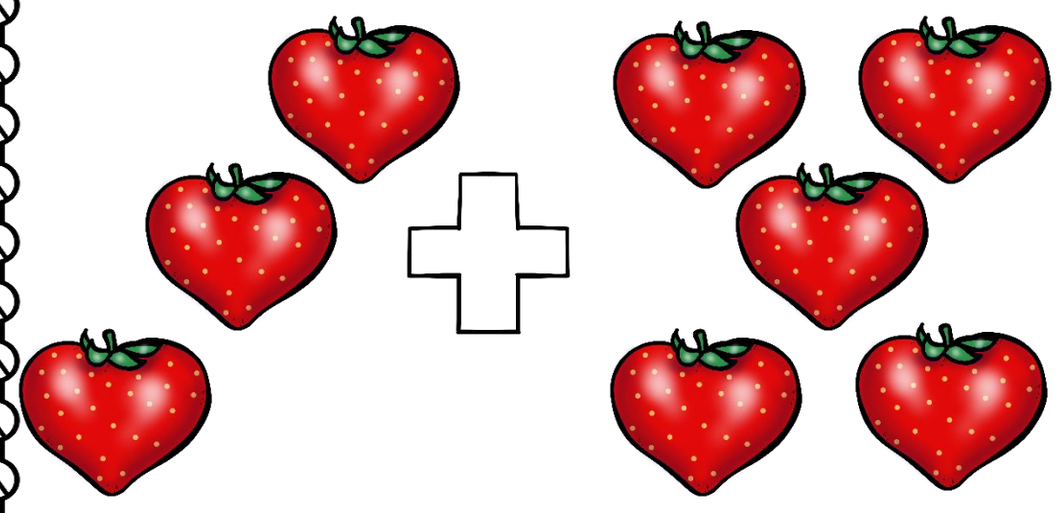

_ + _ = _