









Escribe el número que representan los palillos

| | | |
|--------------------|----|---|
| UNIDADES | U |  |
| DECENAS | D |  |
| CENTENAS | C |  |
| UNIDADES DE MILLAR | UM |  |
| DECENAS DE MILLAR | DM |  |
| CENTENAS DE MILLAR | DM |  |


Escribe el número que representan los palillos



Escribe el número que representan los palillos




A blue rounded rectangular frame containing six vertical wooden toothpicks on the left and a purple rounded rectangular box on the right.




A green rounded rectangular frame containing seven vertical wooden toothpicks on the left and a blue rounded rectangular box on the right.

Escribe el número que representan los palillos



A row of 11 toothpicks. On the left, there is a bundle of 5 toothpicks tied together with a red string. To the right of this bundle are 6 individual toothpicks standing vertically. To the right of the toothpicks is a large, empty rounded rectangular box with a green border, intended for writing the number.




A row of 14 toothpicks. On the left, there are two bundles of 5 toothpicks each, both tied together with red strings. To the right of these bundles are 4 individual toothpicks standing vertically. To the right of the toothpicks is a large, empty rounded rectangular box with an orange border, intended for writing the number.

Escribe el número que representan los palillos



Escribe el número que representan los palillos



Escribe el número que representan los palillos



Escribe el número que representan los palillos



Escribe el número que representan los palillos



Escribe el número que representan los palillos



A rectangular box with a purple border containing 10 sticks. On the left, there is a bundle of 10 sticks tied together with a green rubber band. Next to it is a bundle of 5 sticks tied together with a red rubber band. To the right of these bundles is a single stick. On the right side of the box is a light blue rounded square box for writing the number.



A rectangular box with a brown border containing 18 sticks. From left to right, there are two bundles of 5 sticks each, tied with red rubber bands. This is followed by three single sticks. Finally, there are two more bundles of 5 sticks each, also tied with red rubber bands. On the right side of the box is an orange rounded square box for writing the number.

Escribe el número que representan los palillos

