Los medios de Transporte

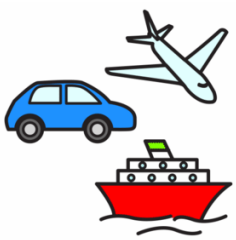

Los medios de transporte 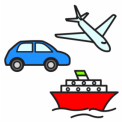 son los vehículos que usamos las personas 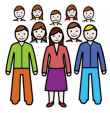 para ir 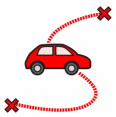 de un lugar a otro.

Mis papás tienen un coche 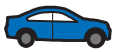 que es de color gris 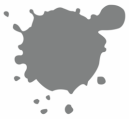 con el coche vamos al cole 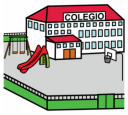

, al supermercado 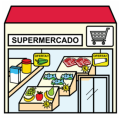

y a visitar a la familia 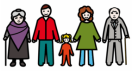 que vive en Jaén 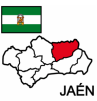

.

A mi 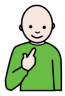 me gusta montarme en el coche 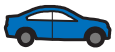 y ponerme el cinturón 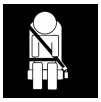 .

Lee 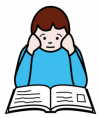 con atención 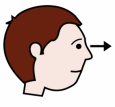 y colorea 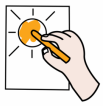 la respuesta correcta 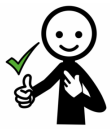 .

- ◯ Los medios de transporte son para viajar
- ◯ Los medios de transporte son los columpios
- ◯ Los niños pueden conducir los coches como papá y mamá.
- ◯ El coche es un medio de transporte.
- ◯ El autobús sirve para viajar.
- ◯ Cuando vamos en el coche no nos abrochamos el cinturón

Escribe los números del 20 en adelante

20				

Rodea el número que es mayor (más grande)

1	7	3
10	0	1
21	5	8
7	15	10
7	2	12
3	19	9

Lee el nombre de estos medios de transporte

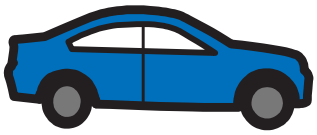

Coche

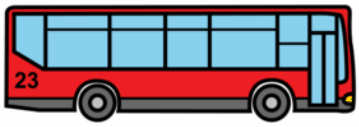

Autobús

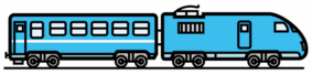

Tren

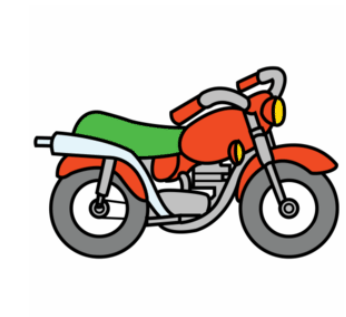

Moto

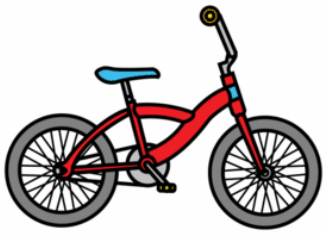

Bicicleta

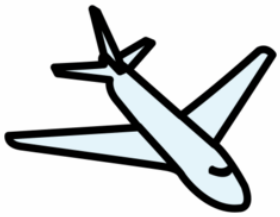

Avión

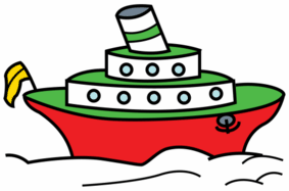

Barco

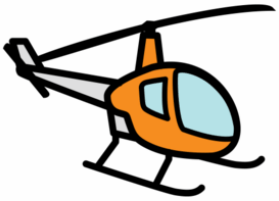

Helicóptero

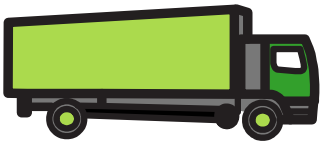

Camión

Restar y dibuja

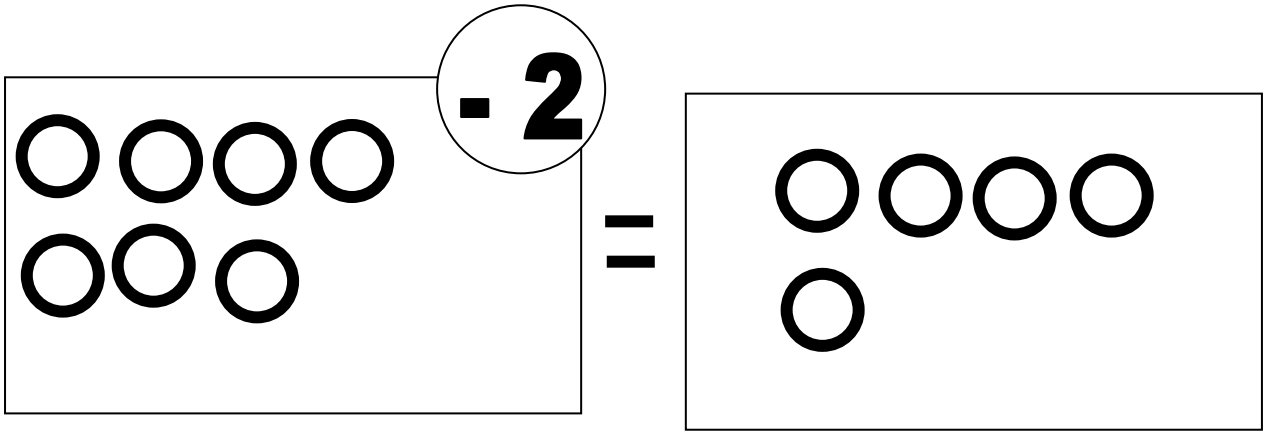

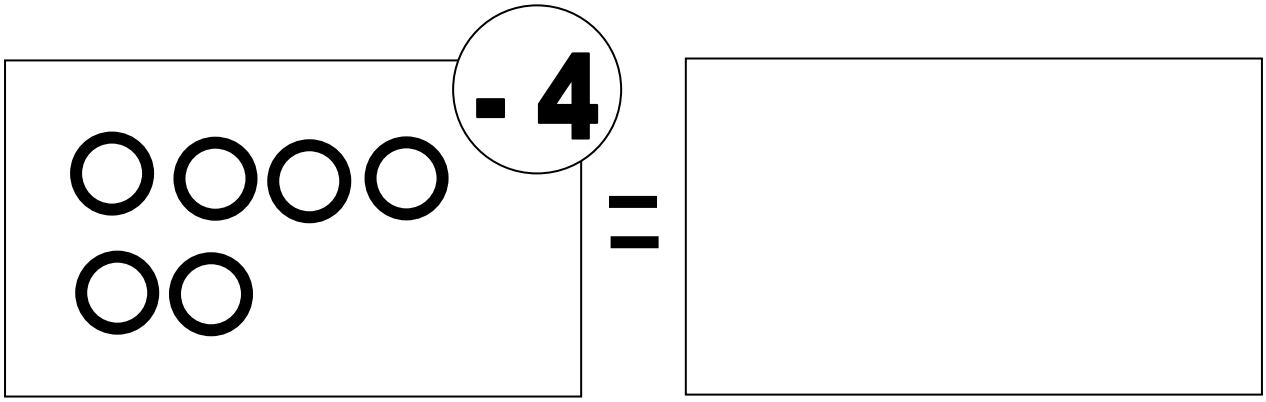

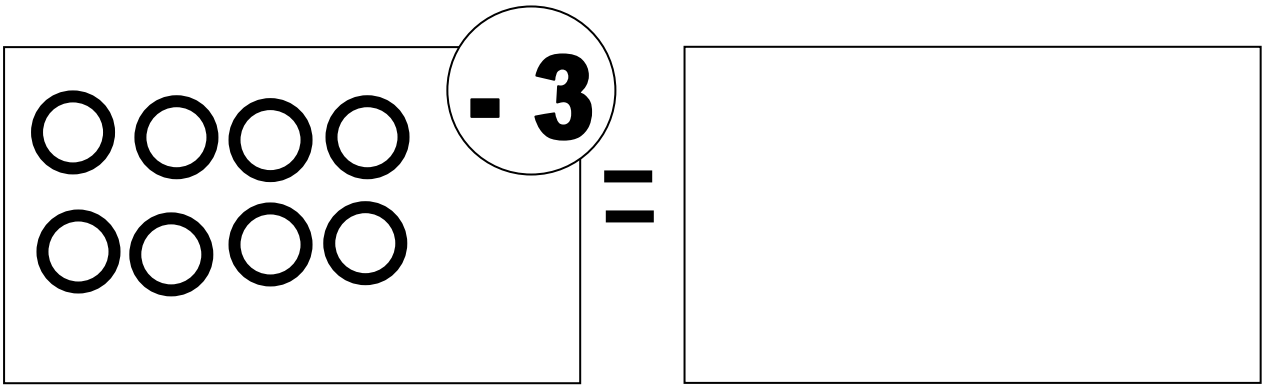

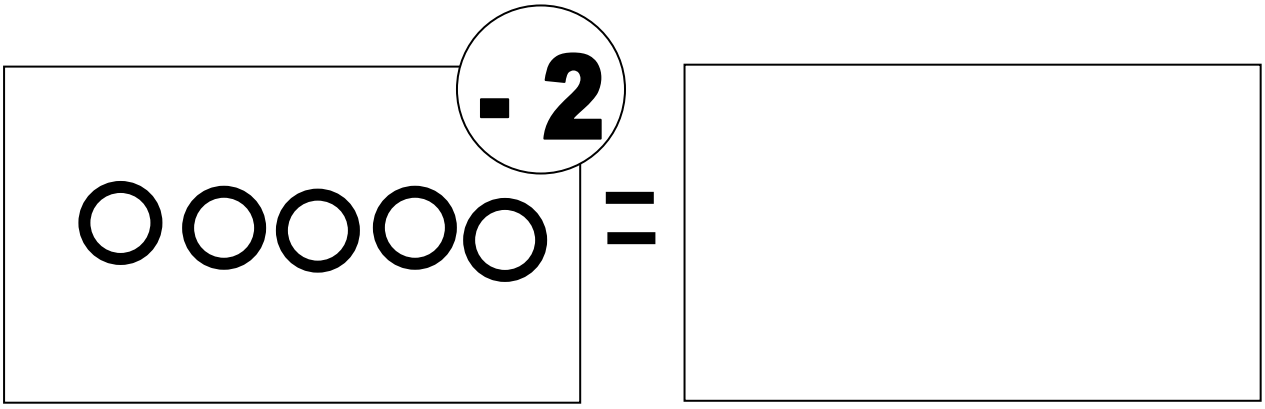

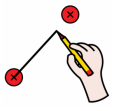

Une con flechas

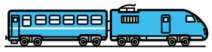

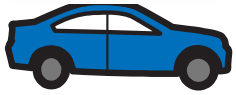

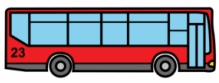

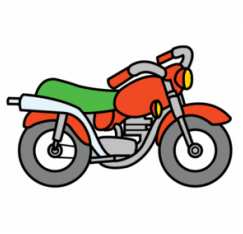

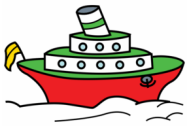

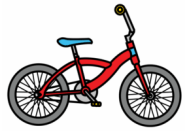

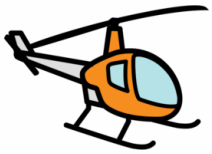

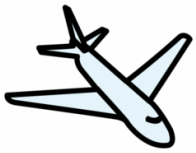

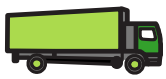

Coche

Avión

Moto

Tren

Autobús

Bicicleta

Barco

Helicóptero

Camión

Recorta los medios de transporte.

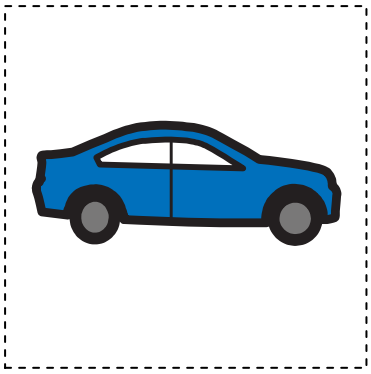

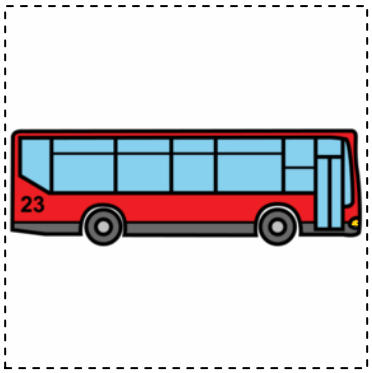

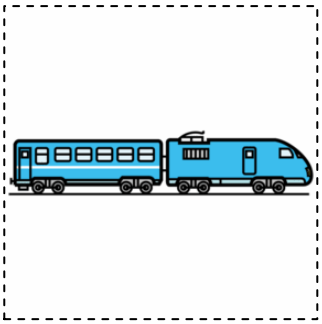

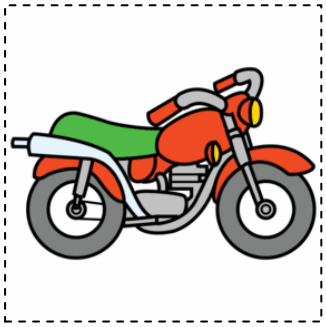

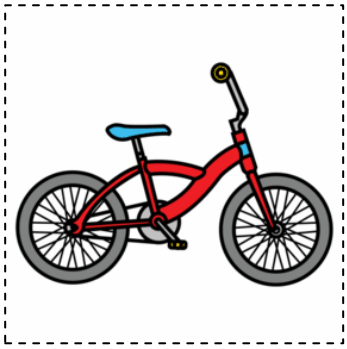

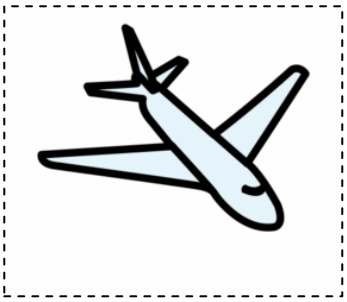

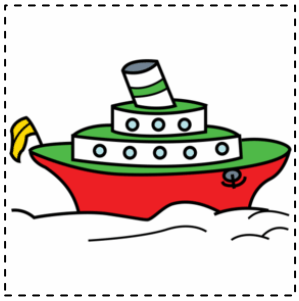

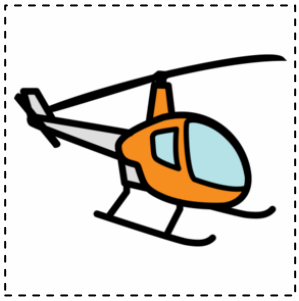

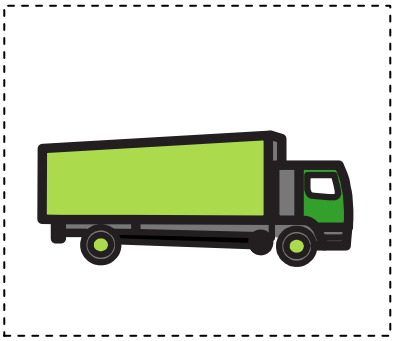

Lee y pega cada uno en su lugar

Coche	Autobús	Tren
Moto	Bicicleta	Avión
Barco	Helicóptero	Camión

Rodea la respuesta correcta

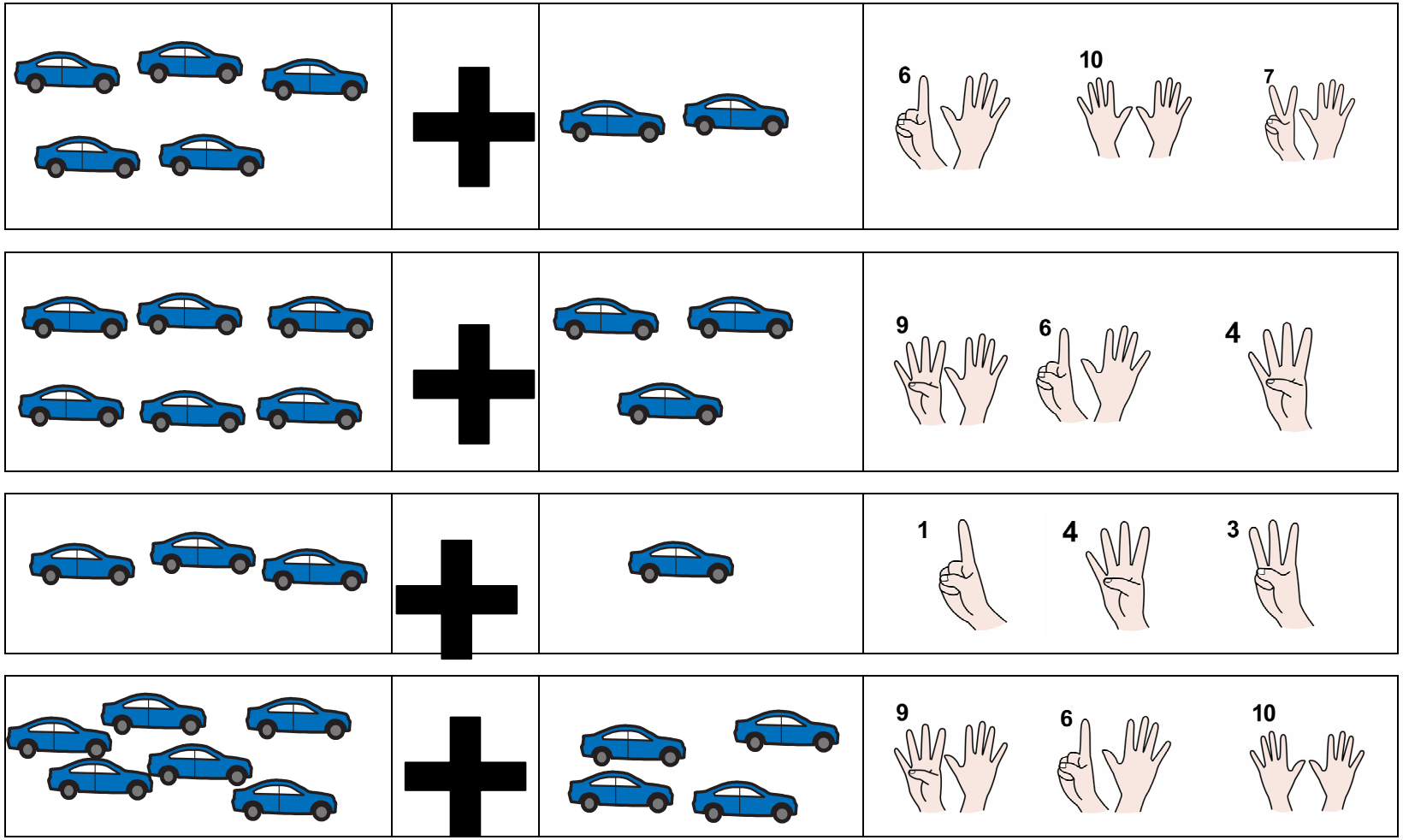

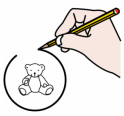

Rodea la palabra correcta.

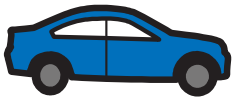

Coche

Camión

Avión

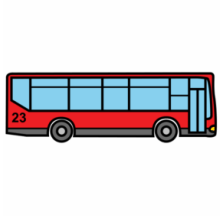

Moto

Tren

Autobús

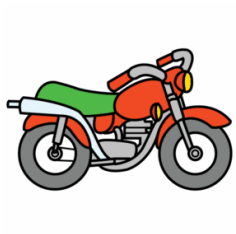

Moto

Camión

Tren

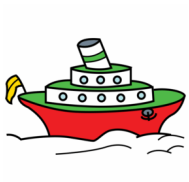

Bicicleta

Barco

Helicóptero

Suma

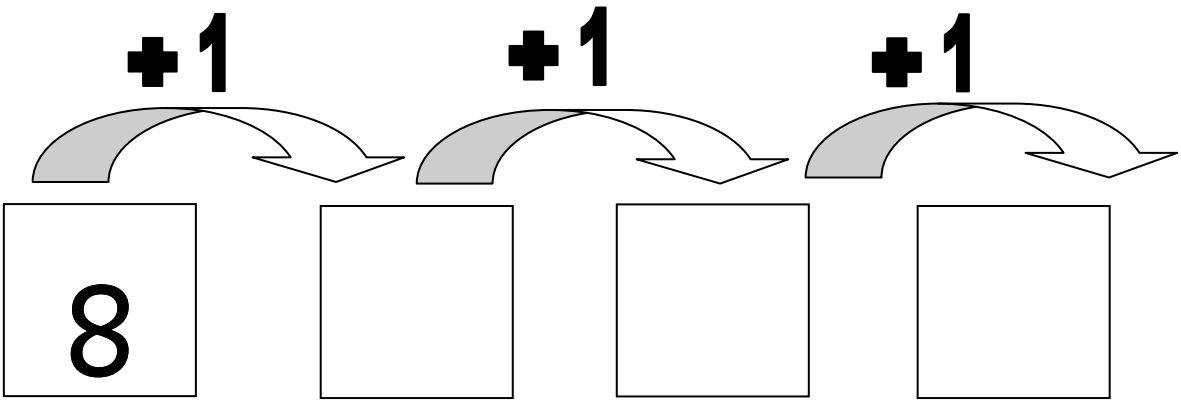

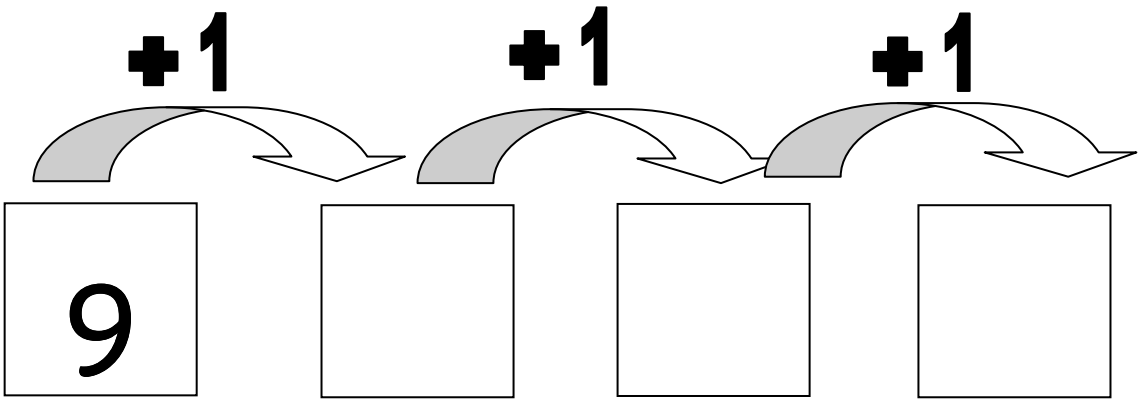

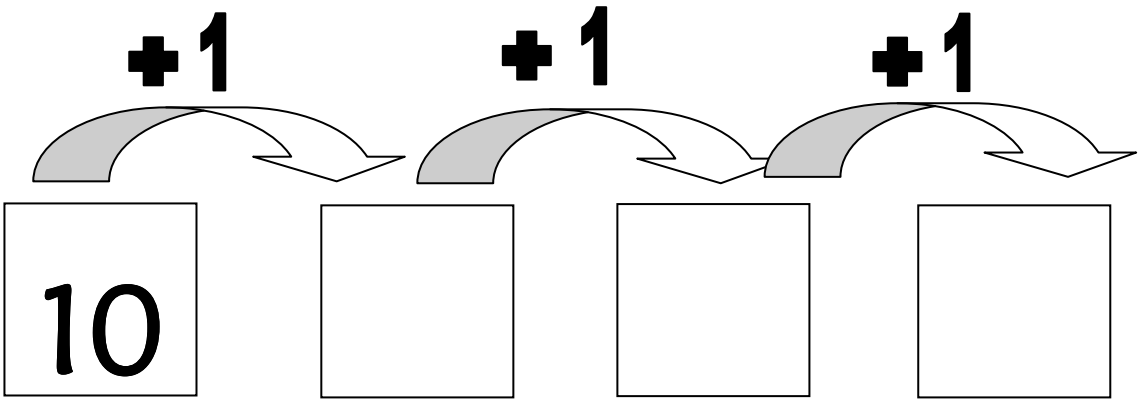

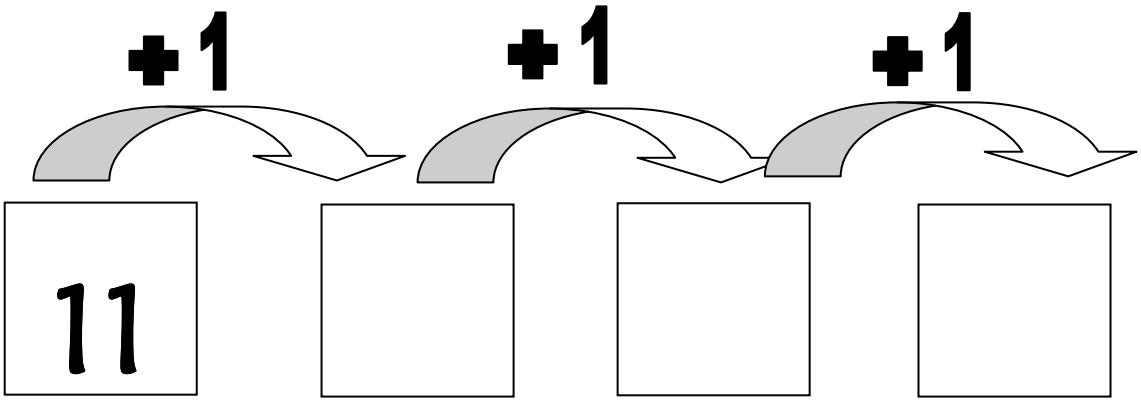

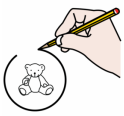

Rodea la palabra correcta.

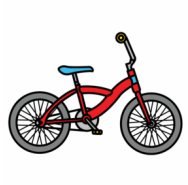

Coche

Bicicleta

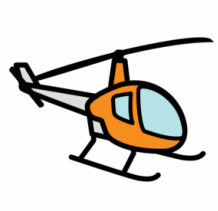

Moto

Helicóptero

Autobús

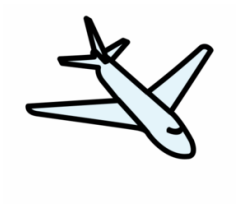

Avión

Tren

Barco

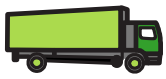

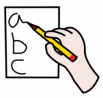

Camión

Tren

Autobús

Escribe el nombre.

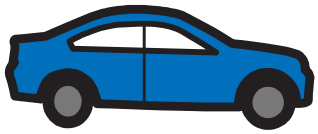

_____

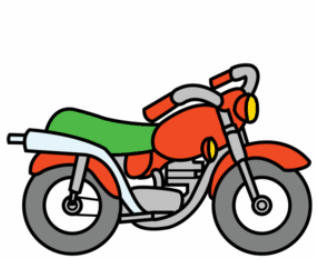

_____

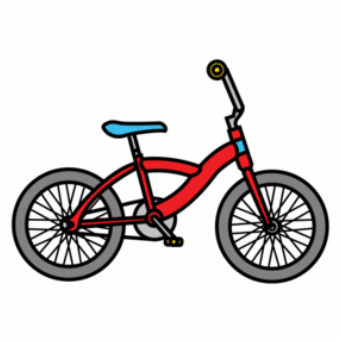

_____

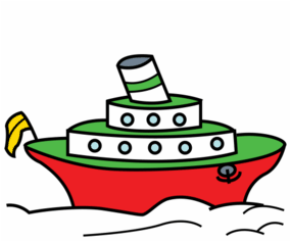

_____

$$\begin{array}{r} 8 \\ +\,2 \\ \hline \end{array}$$ Suma:

$$\begin{array}{r} 1 \\ +\,10 \\ \hline \square \end{array}$$

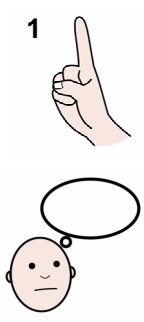

$$\begin{array}{r} 2 \\ +\,10 \\ \hline \square \end{array}$$

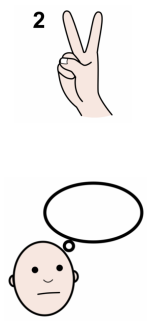

$$\begin{array}{r} 3 \\ +\,10 \\ \hline \square \end{array}$$

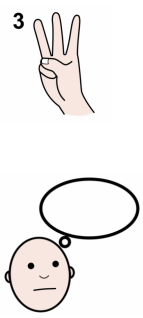

$$\begin{array}{r} 10 \\ +\,4 \\ \hline \square \end{array}$$

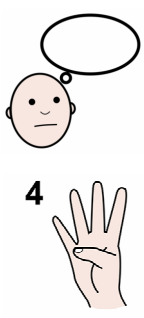

Resta:

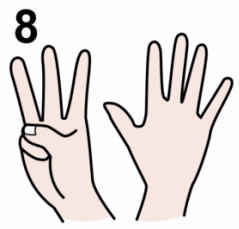	–	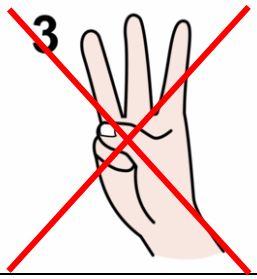	
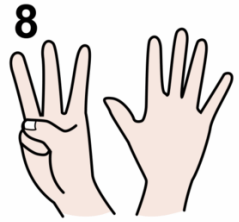	–	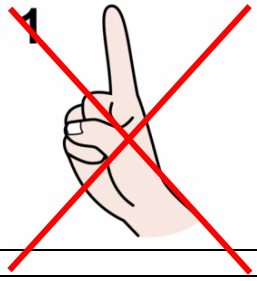	
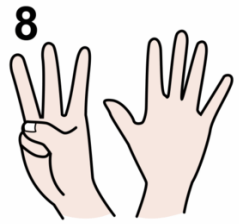	–	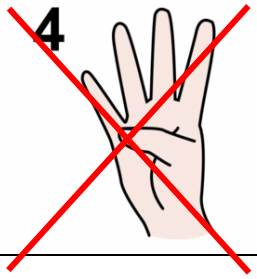	
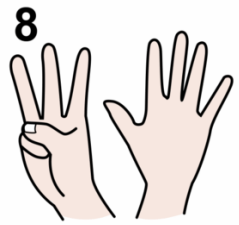	–	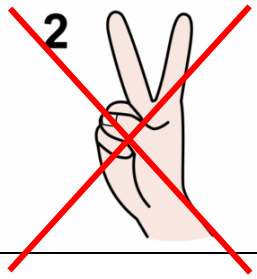	
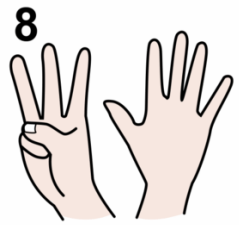	–	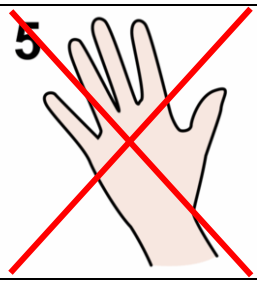	

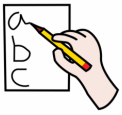

Escribe el nombre.

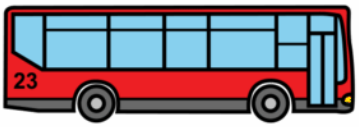

_____

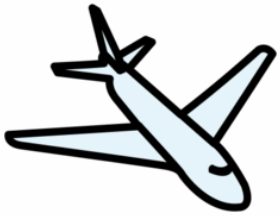

_____

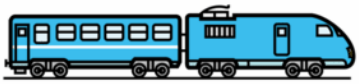

_____

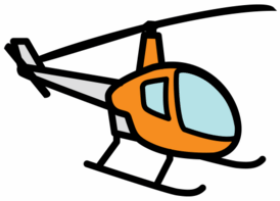

_____

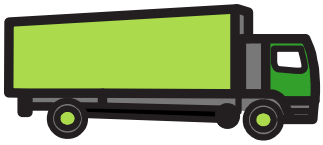

_____

Suma

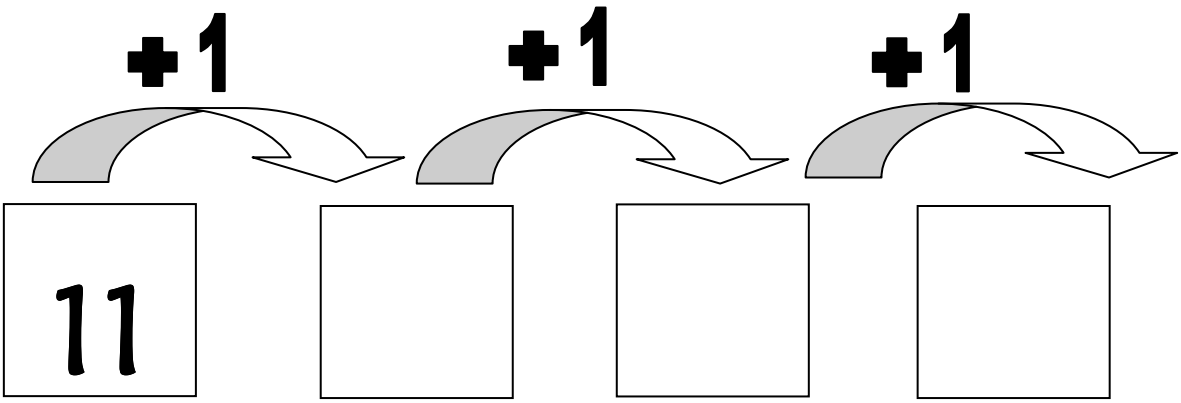

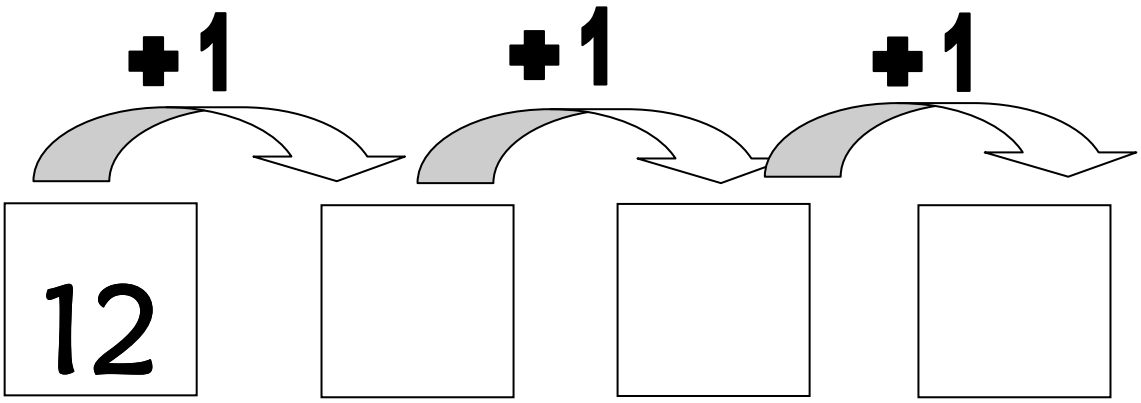

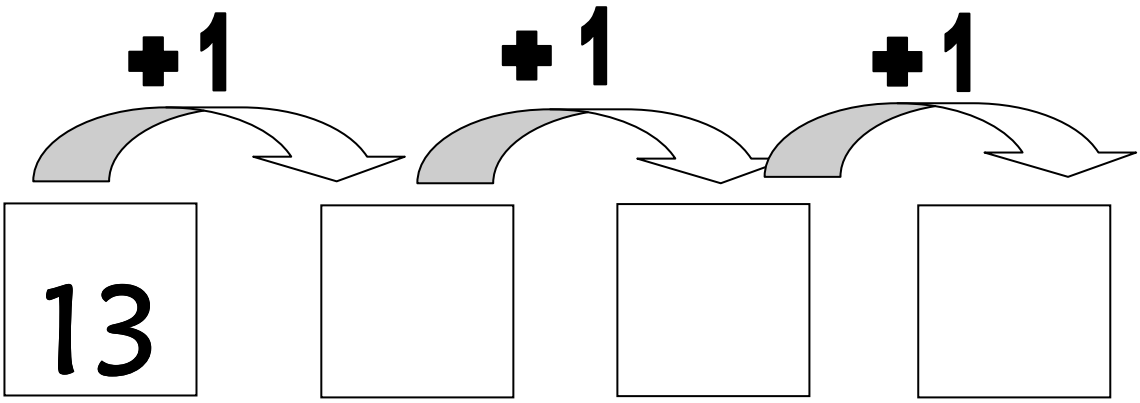

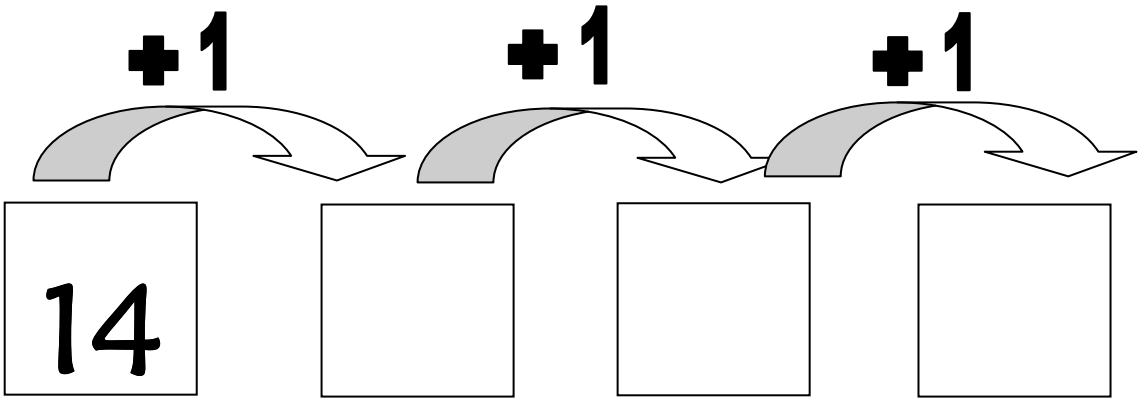

Restar y dibuja

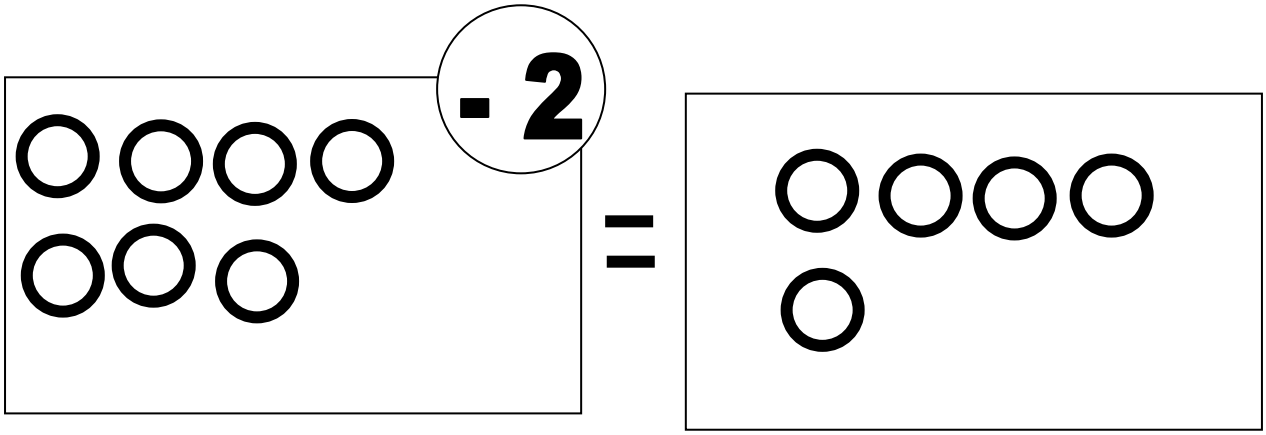

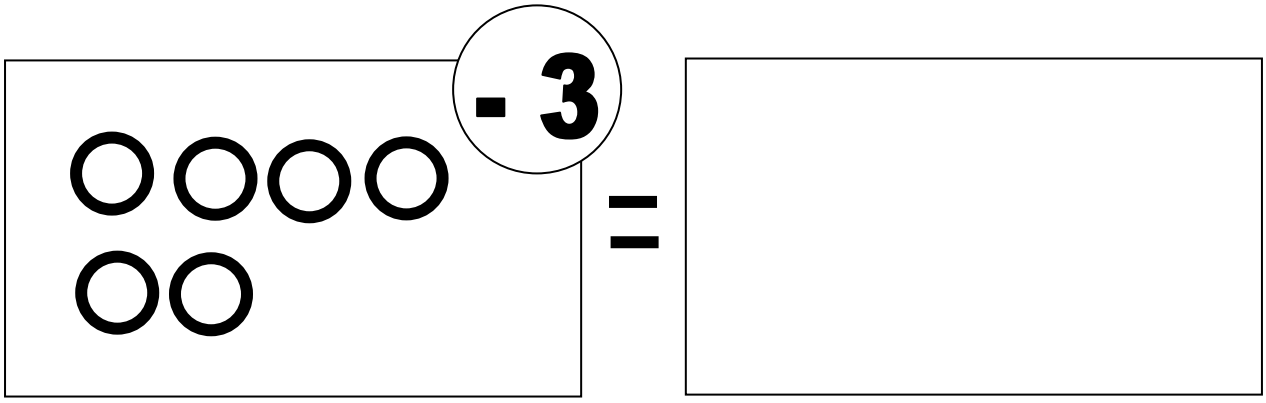

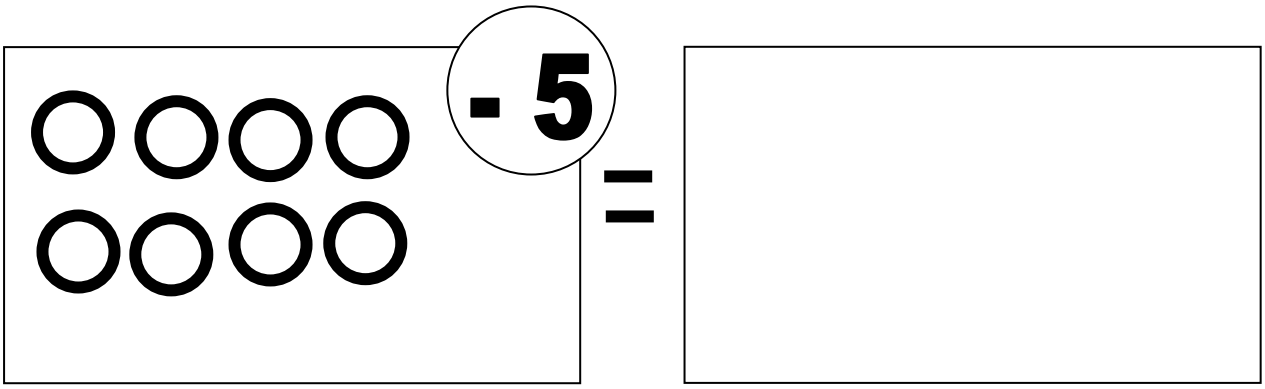

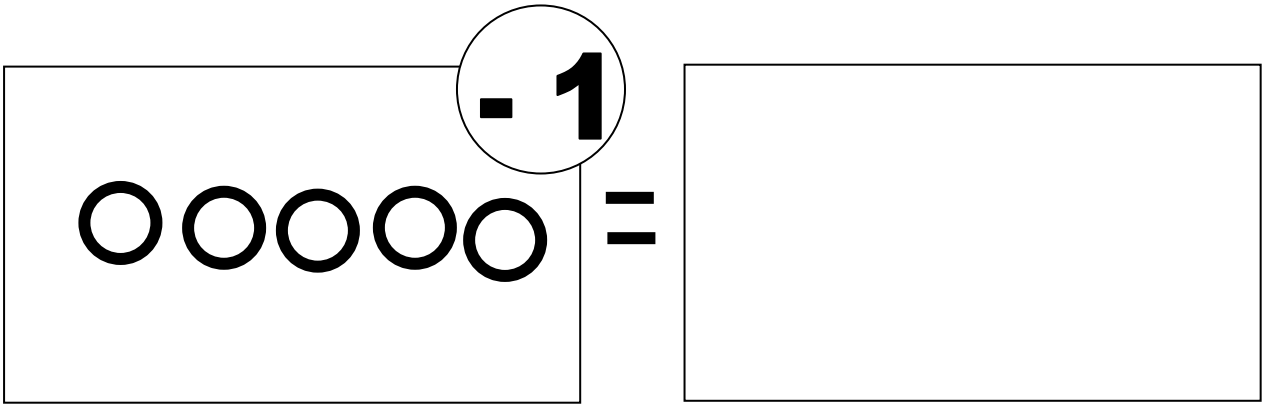

Lee el nombre de estos medios de transporte

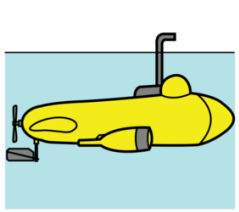

Submarino

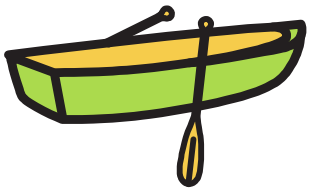

Barca

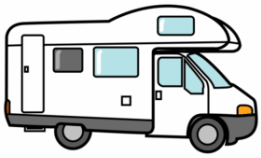

Carvana

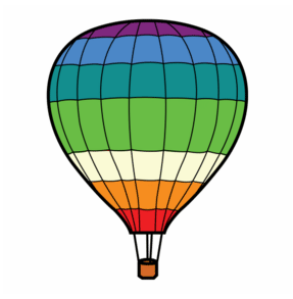

Globo

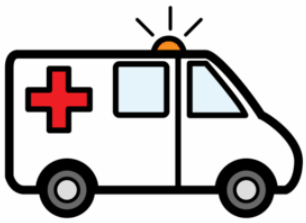

Ambulancia

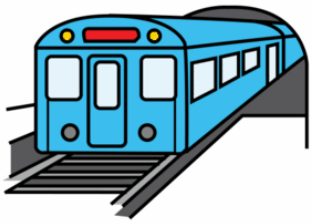

Metro

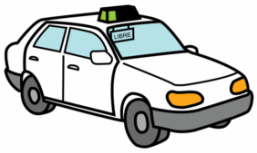

Taxi

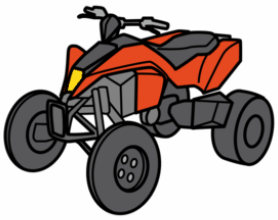

Quad

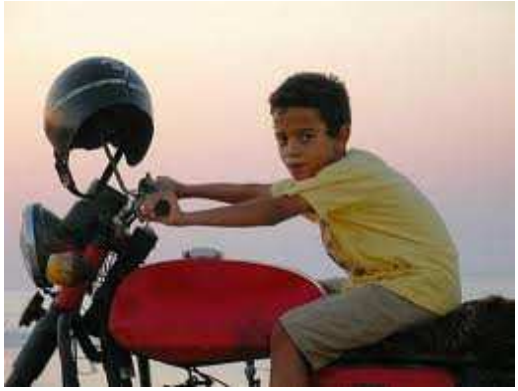

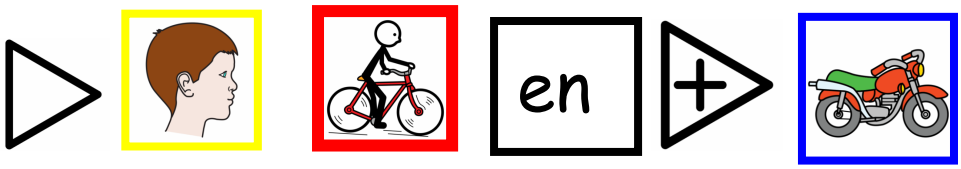

El niño monta en la moto

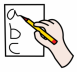

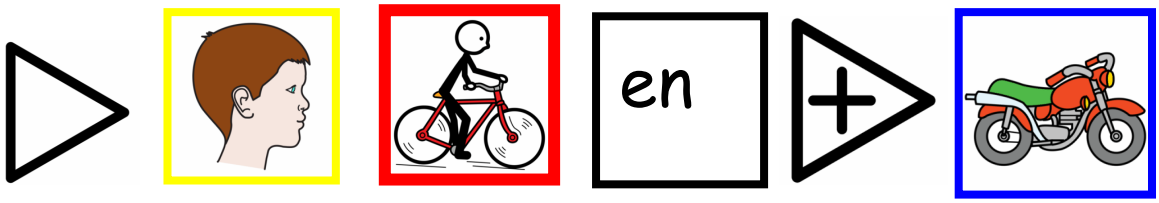

Ahora escribe tú la frase:

Cuenta cuantos caramelos hay de cada tipo

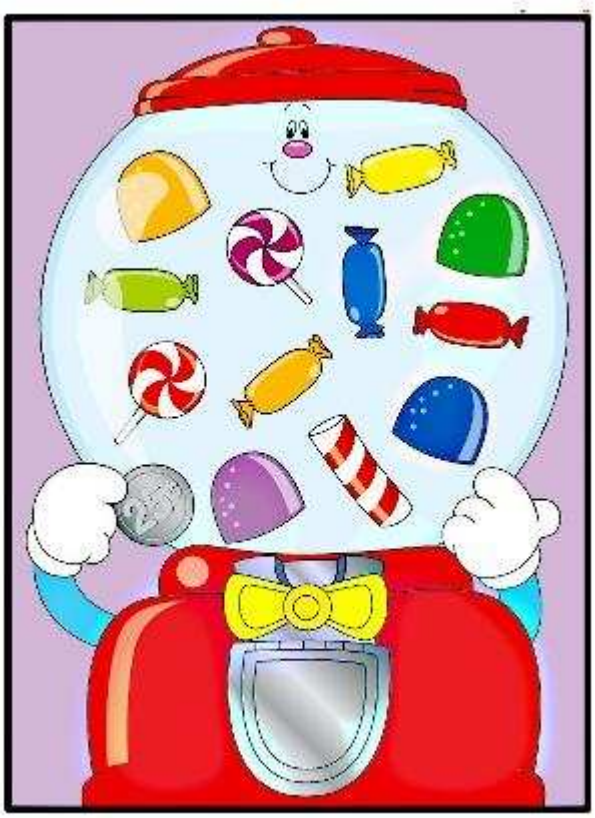

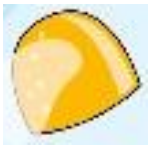

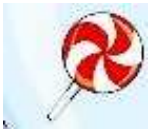

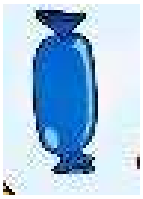

Une con flechas

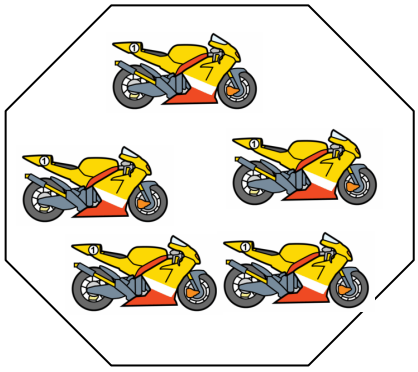

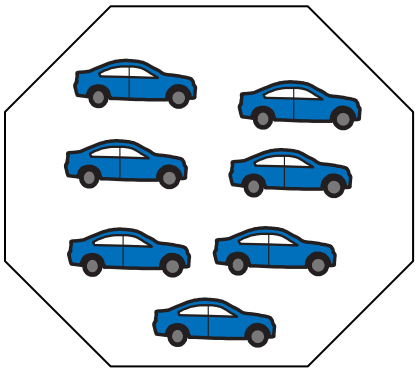

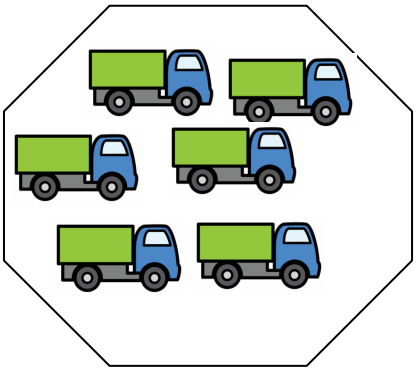

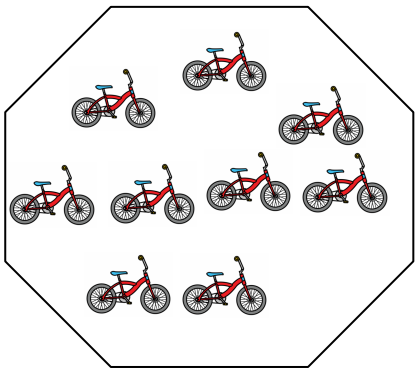

1
2
3
4
5
6
7
8
9
10

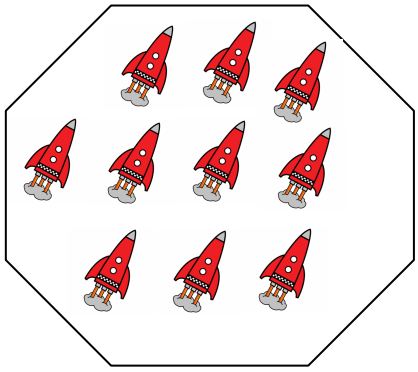

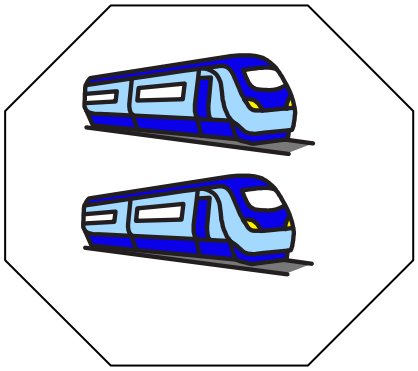

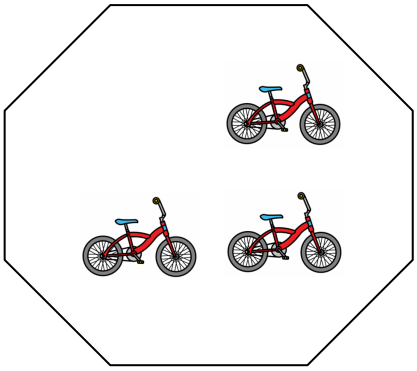

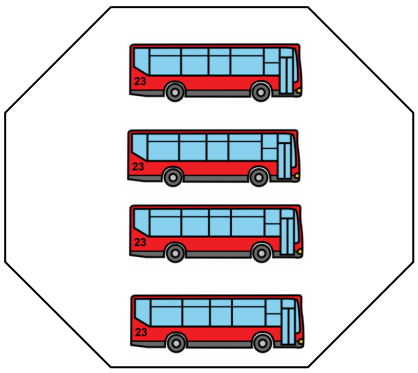

¿Quién los conduce?

Los medios de transporte 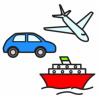 los conducen 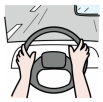 las personas 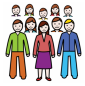 .

Por ejemplo la persona que conduce un coche 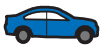 se llama conductor 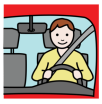 .

La persona que conduce un barco 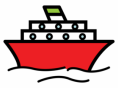 se llama capitán.

La persona que conduce que conduce un avión 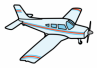 también se llama piloto 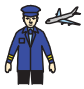 .

La persona que conduce una moto 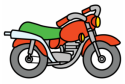 se llama motorista 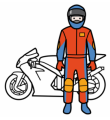 .

La persona que conduce una bicicleta 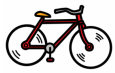 se llama ciclista 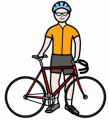 .

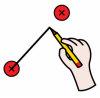

Une con flechas.

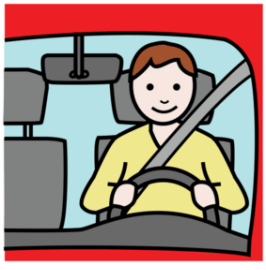

ciclista

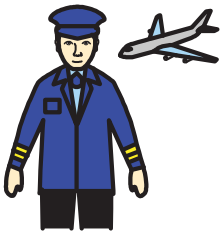

motorista

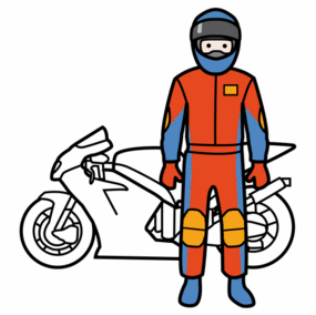

piloto

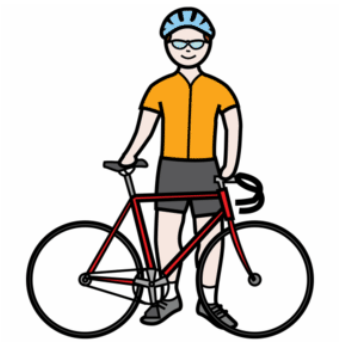

conductor

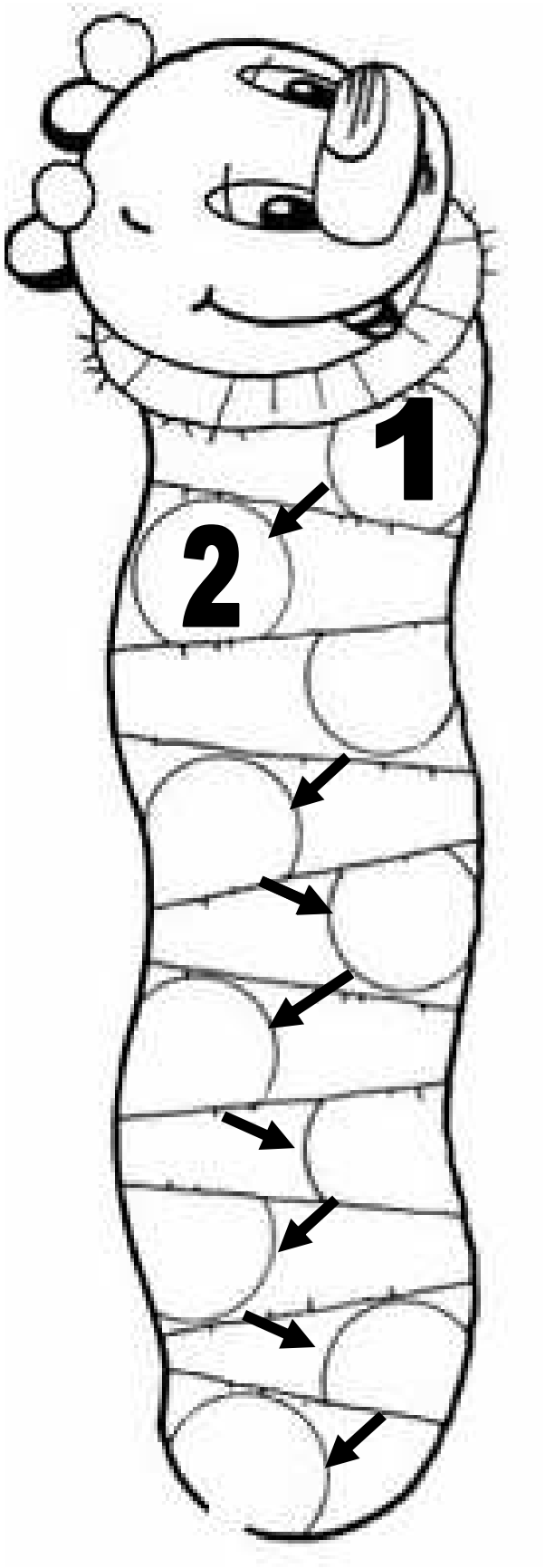

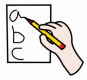

Completa los números que le faltan al gusano

Escribe el nombre

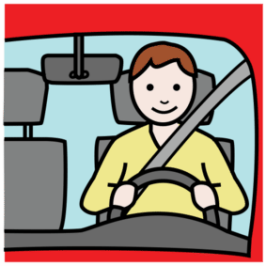

_____.

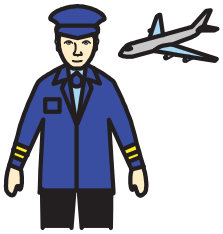

_____.

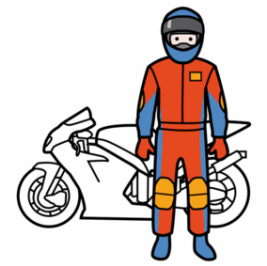

_____.

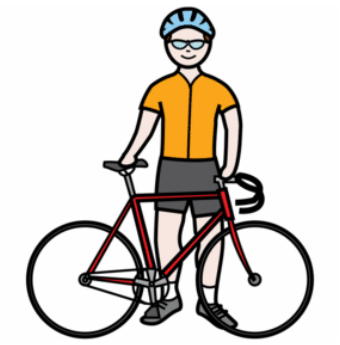

_____.

Une los números y colorea el dibujo

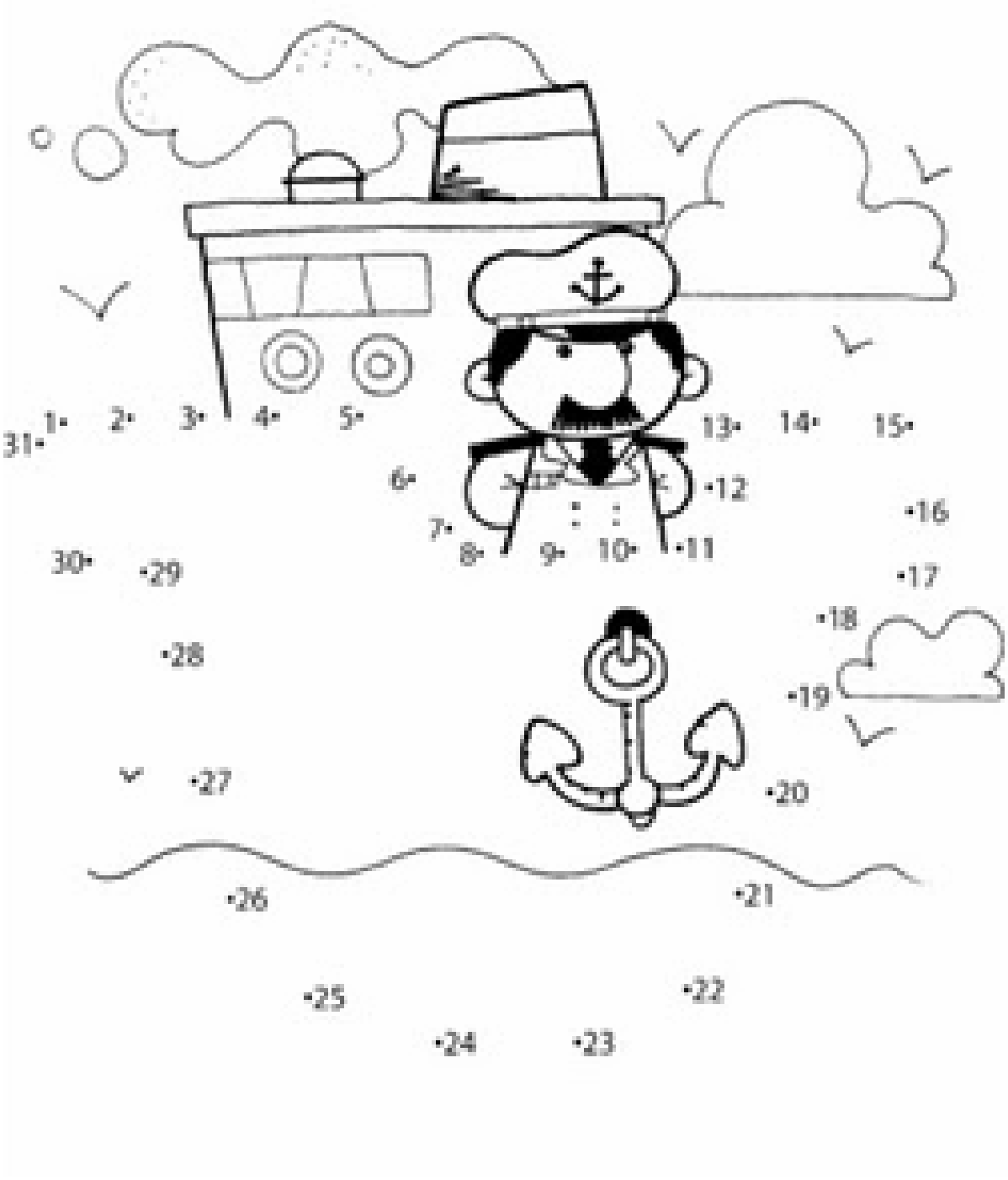

¿Qué es? Es un _____

Completa el siguiente cuadro

+	10	diez
1	11	once
2		
3		
4		
5		
6		
7		
8		
9		

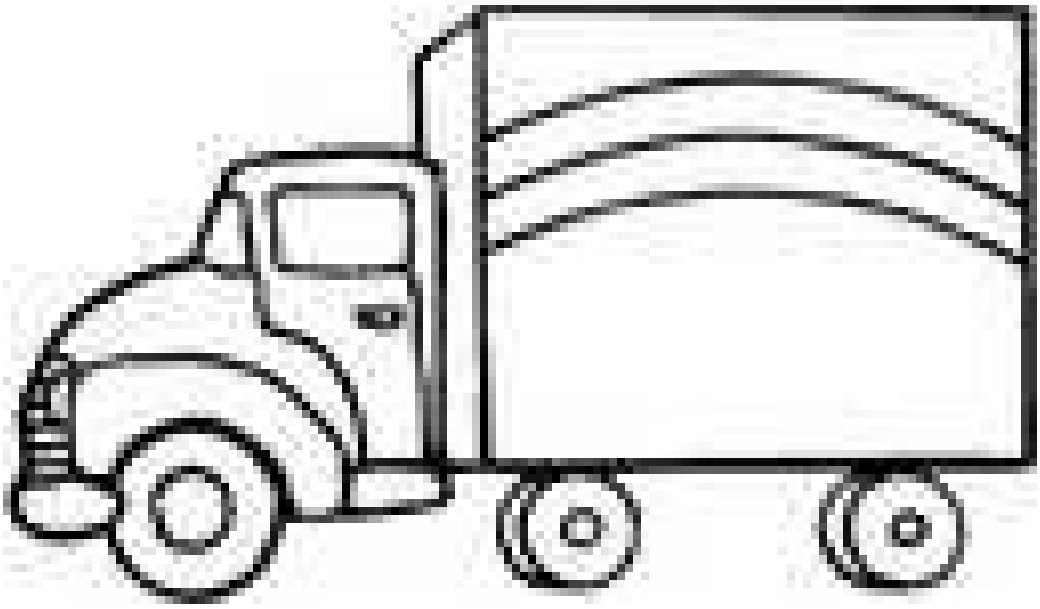

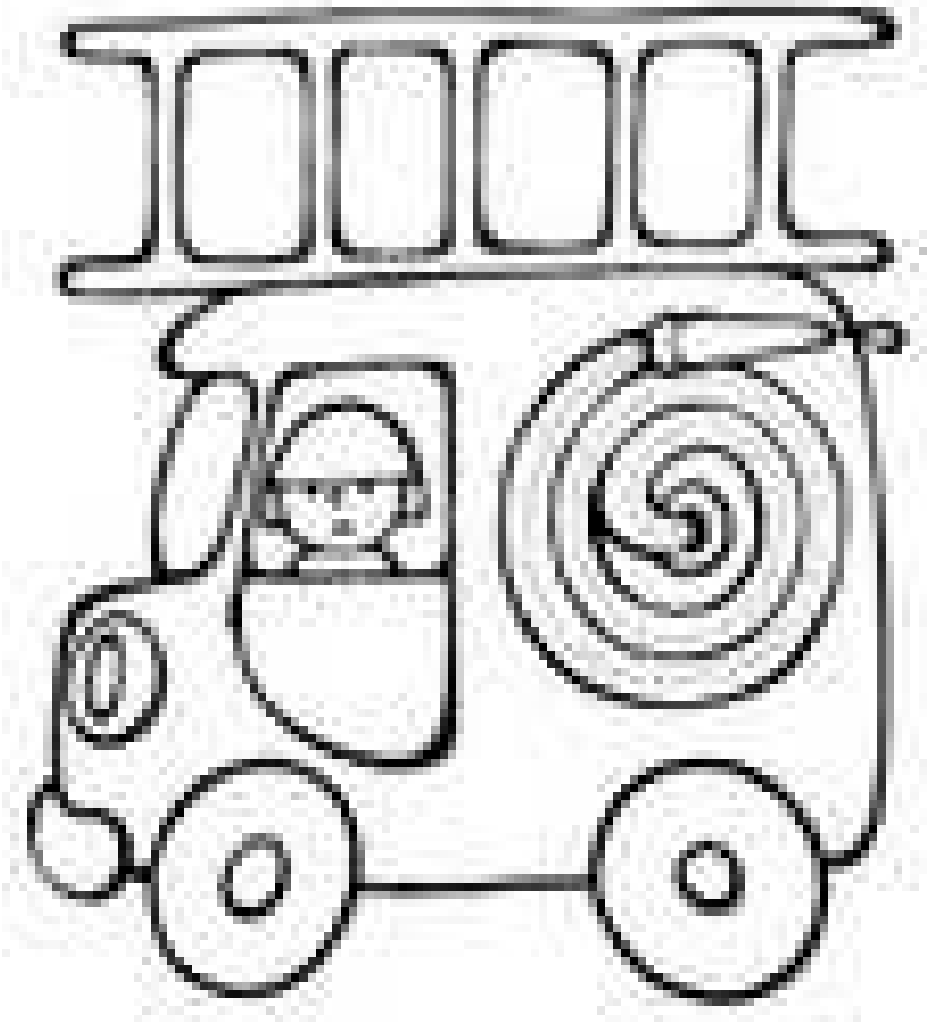

Colorea el dibujo que más te guste

Completa el siguiente cuadro

+	20	veinte
1	21	veintiuno
2		
3		
4		
5		
6		
7		
8		
9		

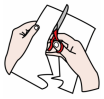

Recorta

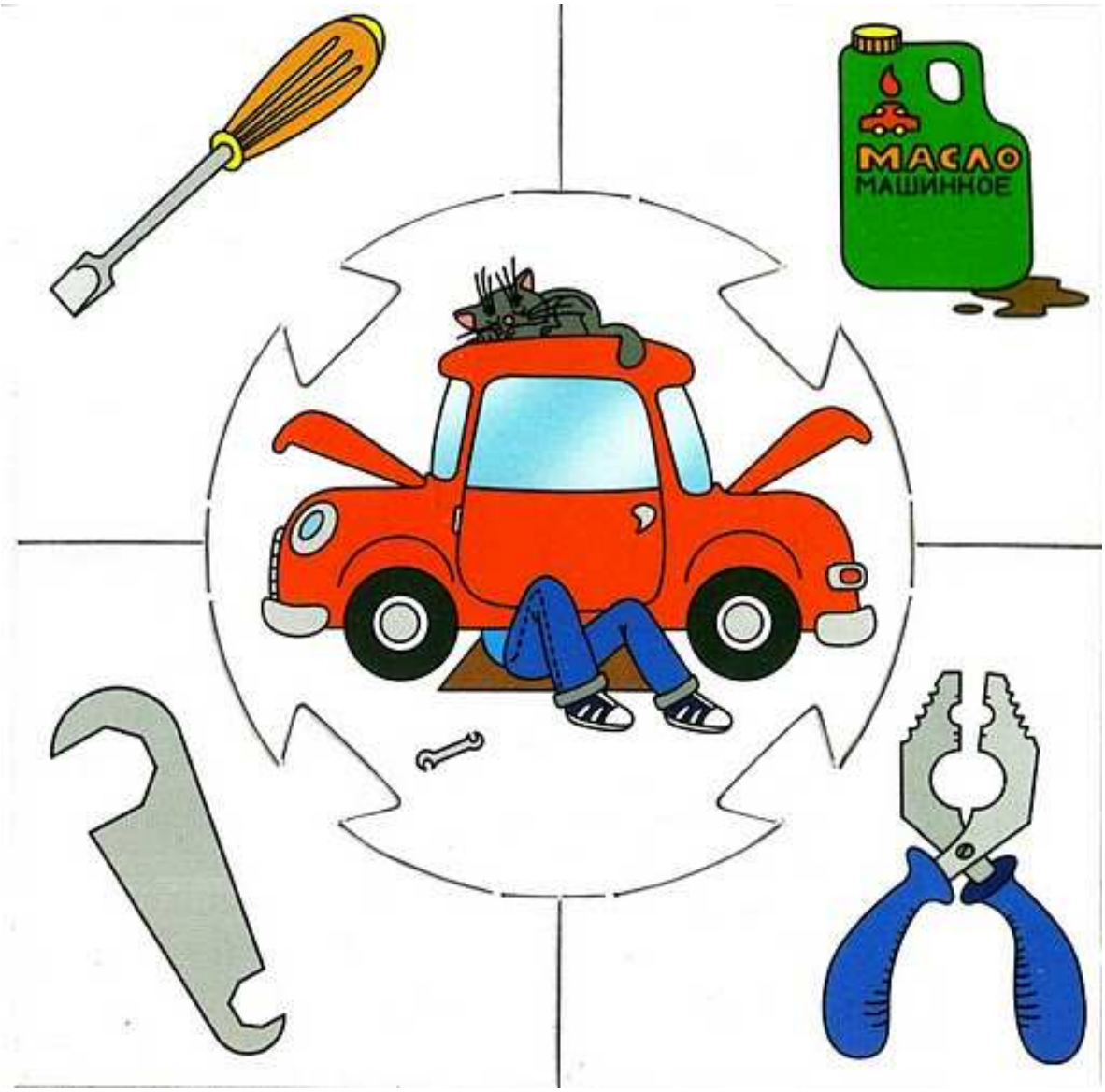

Escribe el nombre

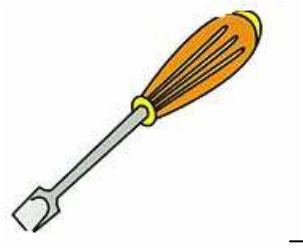

_____

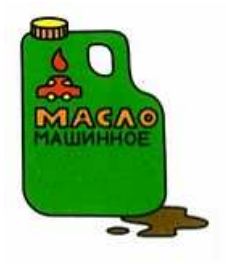

_____

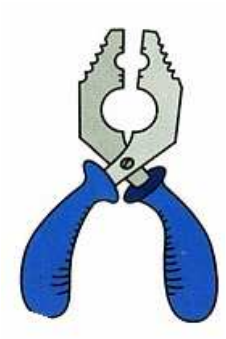

_____

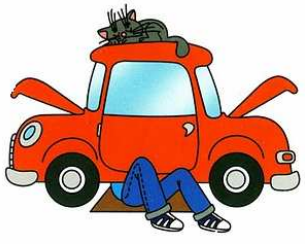

_____

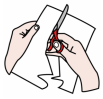

Recortar

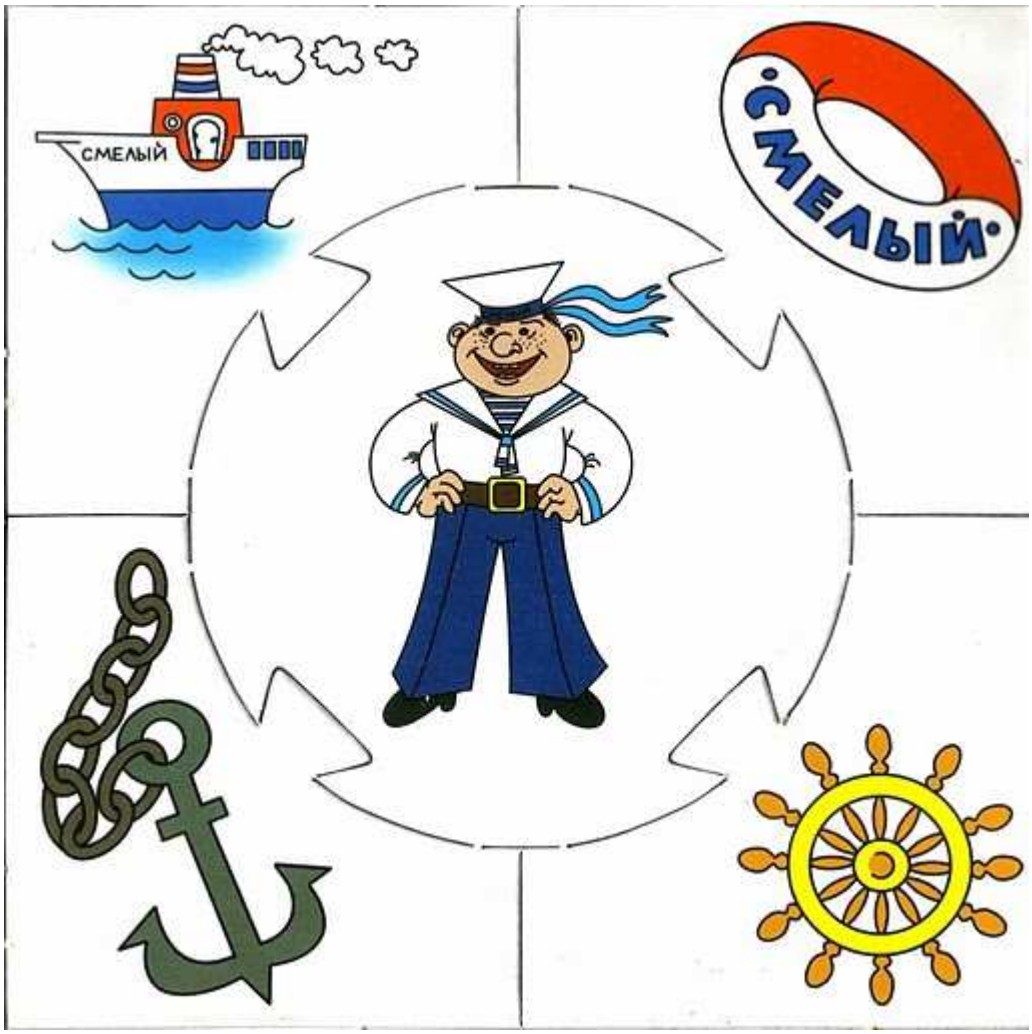

Escribe el nombre

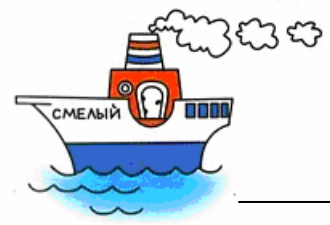

_____

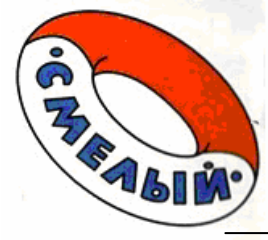

_____

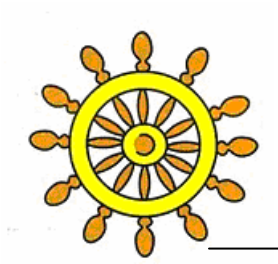

_____

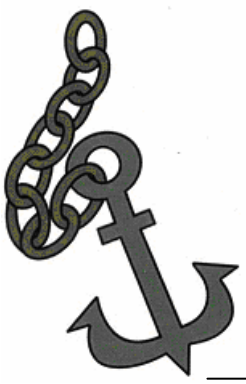

_____

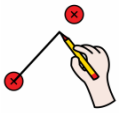

Une con flechas.

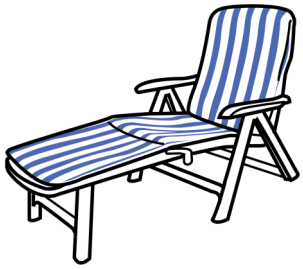

aterrizaje

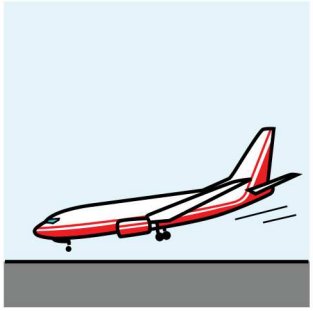

barco

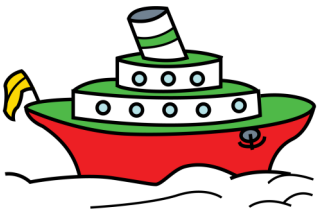

hundir

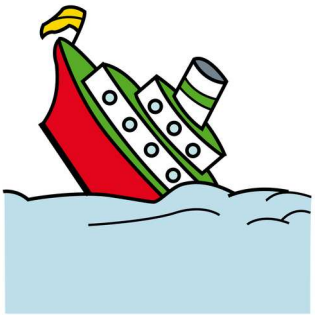

hamaca

Resta. Tacha cuantos le quitamos

6 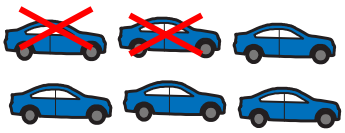

\- 2

9 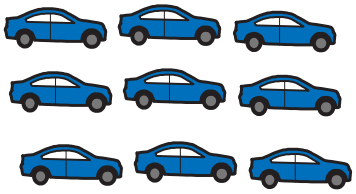

\- 6

4 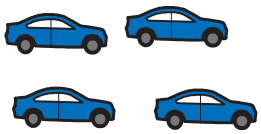

\- 2

9 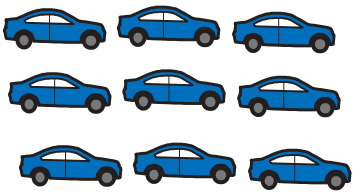

\- 9

Completa con los medios de transporte que correspondan.

- Por la carretera pasa el _____

- Por el cielo pasa el _____

- Por las vias pasa el _____

- Por el agua pasa el _____

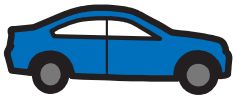
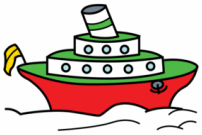
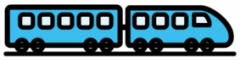
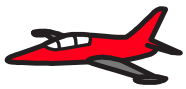

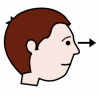

Mira con atención

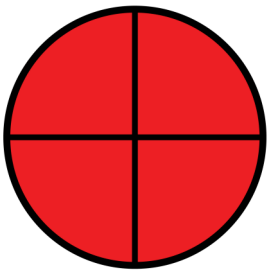

Entero

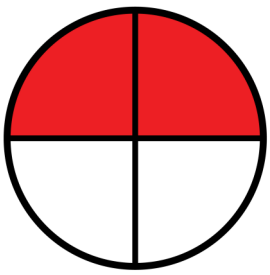

Mitad

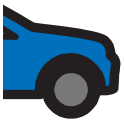

Entero

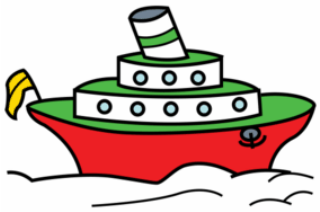

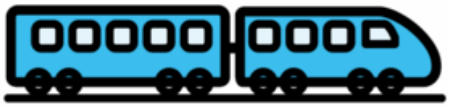

Mitad

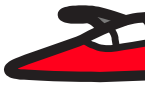

Completa el siguiente cuadro

+	30	treinta
1		
2		
3		
4		
5		
6		
7		
8		
9		

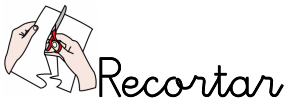

Coloca cada dibujo en su lugar

Ch	ll	ñ

Recortar

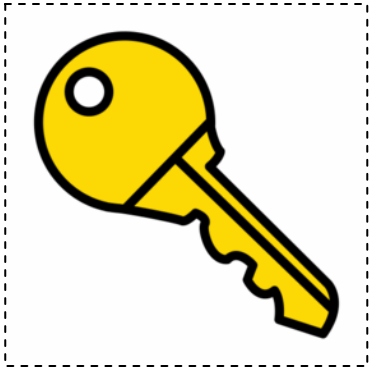

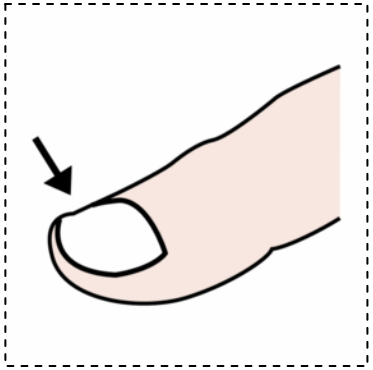

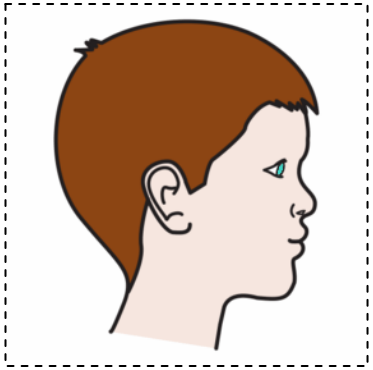

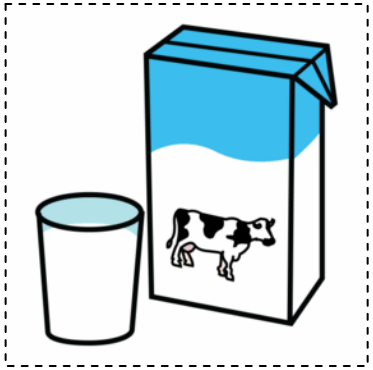

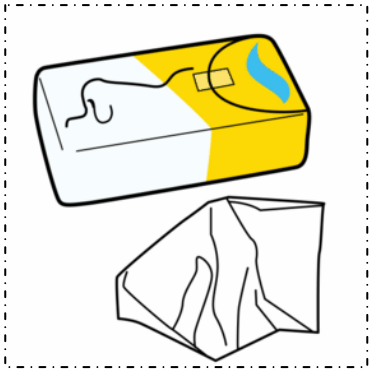

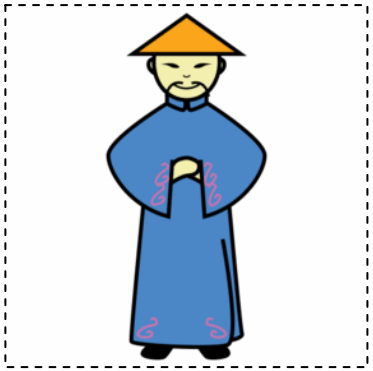

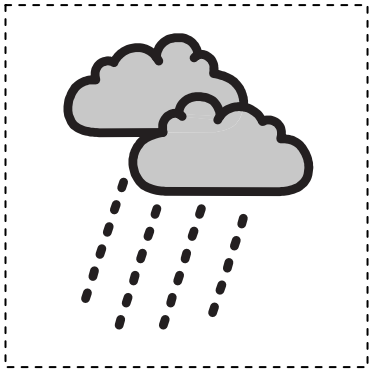

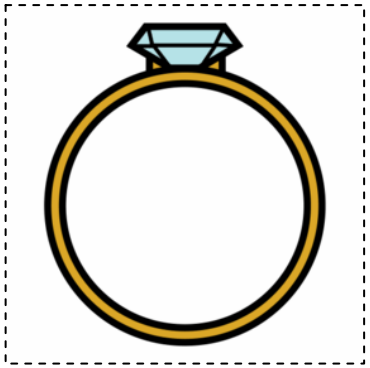

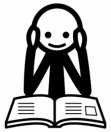

Lee y mira atento

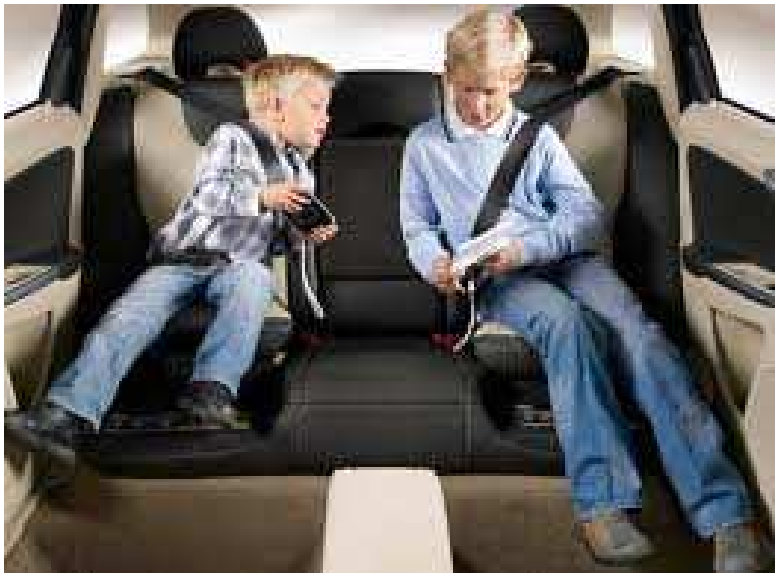

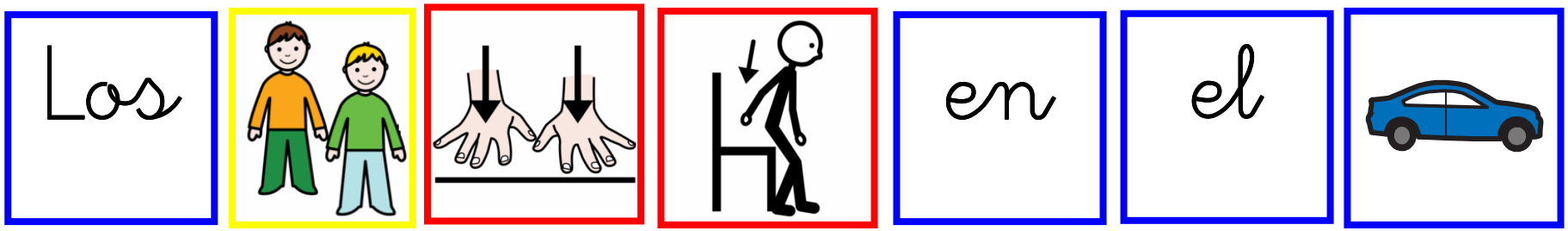

Los niños están sentados en el coche

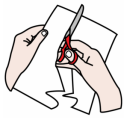

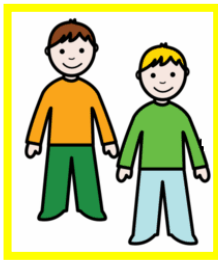

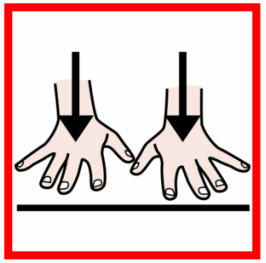

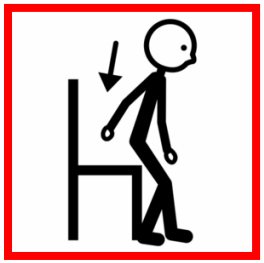

Recortar

Los

en

el

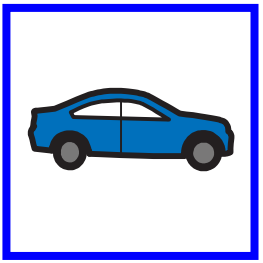

Ordena la frase.

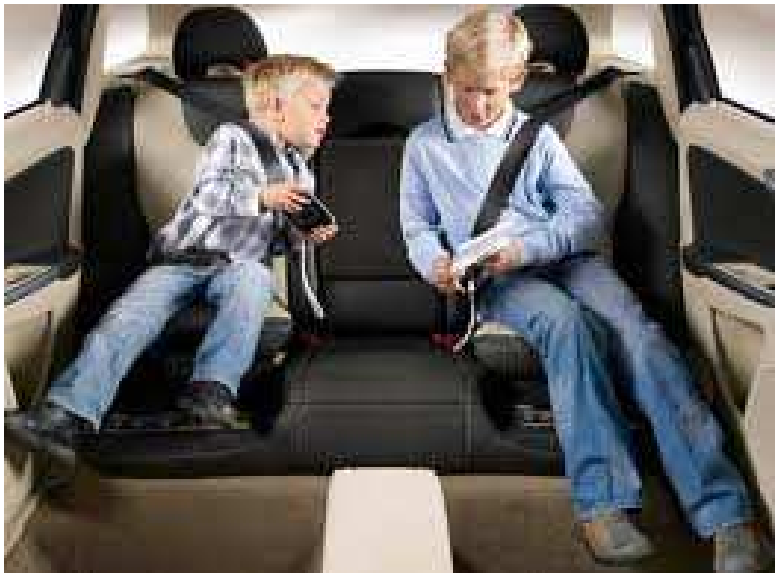

Escribe la frase

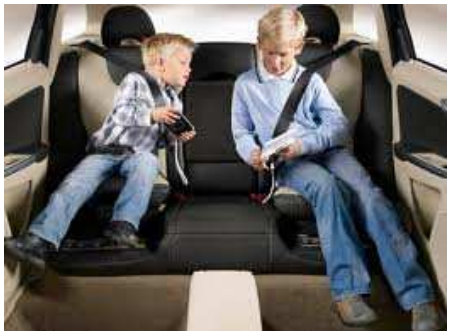

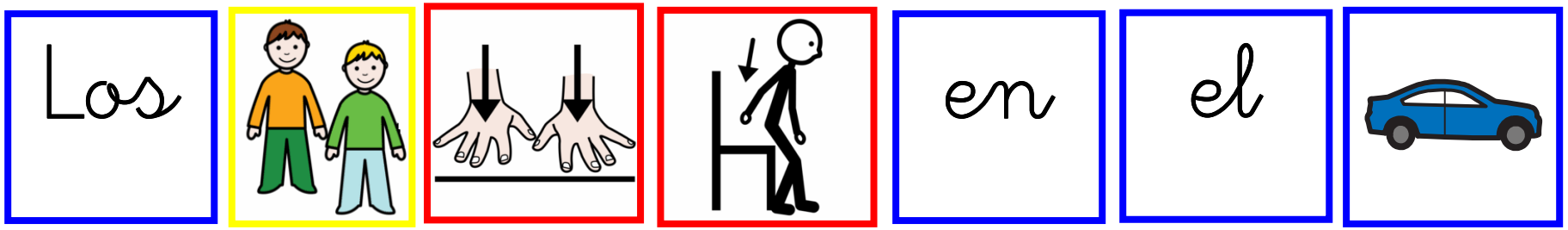

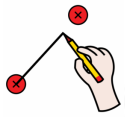

Une cada serie de puntos, desde 0 hasta 9.

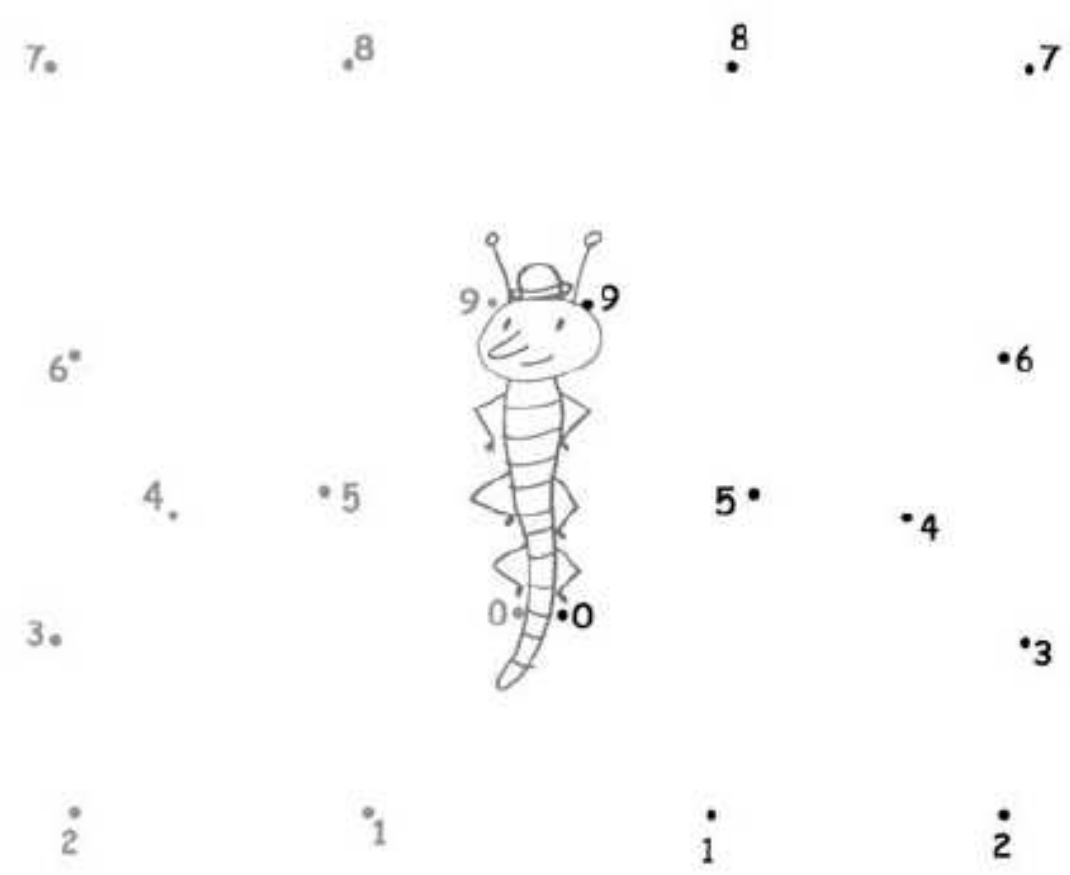

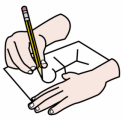

Dibuja y suma

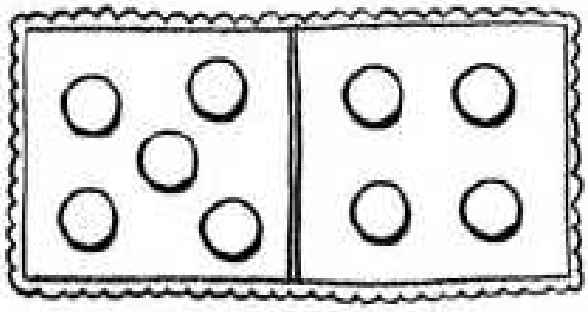

5 + 4

5 + 4 = ☐

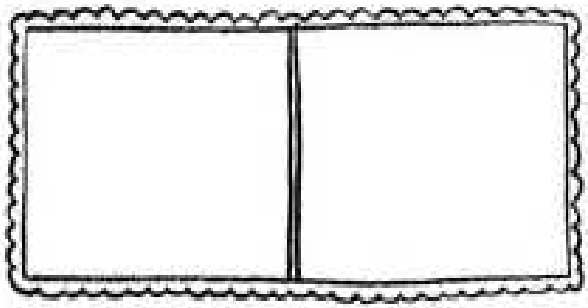

4 + 2

☐ + ☐ = ☐

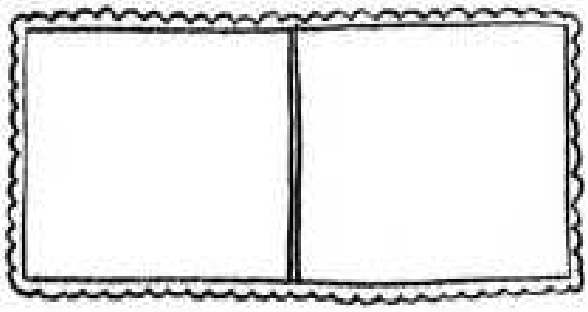

7 + 1

☐ + ☐ = ☐

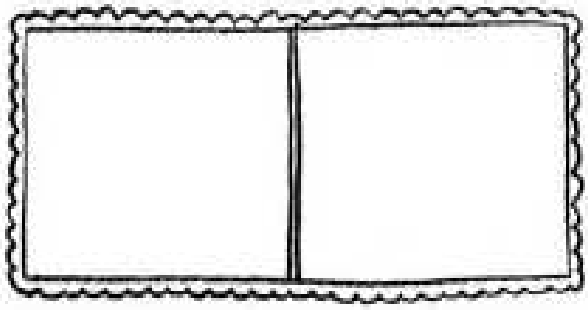

5 + 2

☐ + ☐ = ☐

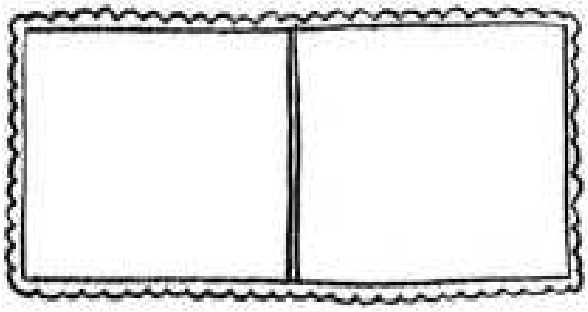

2 + 3

☐ + ☐ = ☐

6 + 3

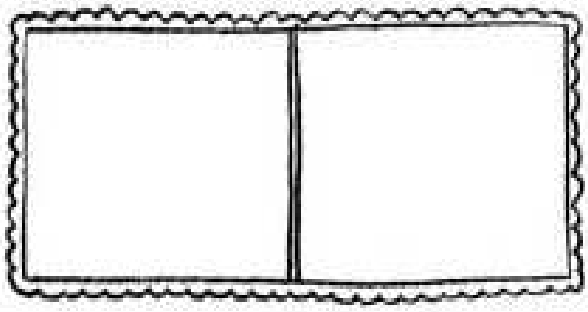

☐ + ☐ = ☐

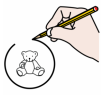

Rodea la que está bien

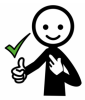

Por el cielo va …

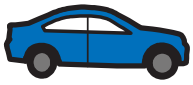

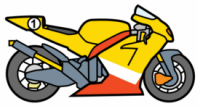

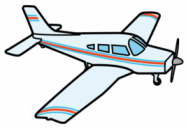

Por el mar va ….

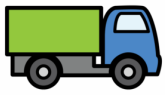

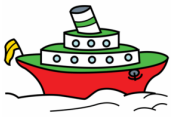

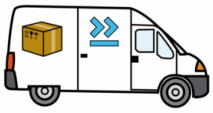

Por la carretera va …

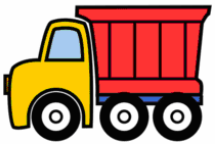

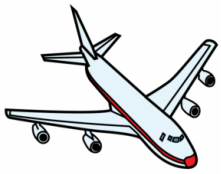

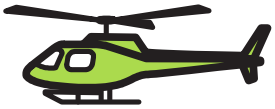

Por el cielo va …

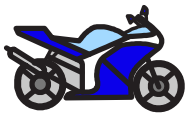

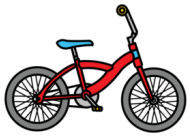

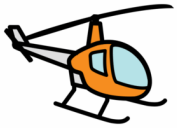

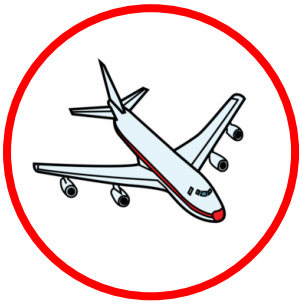

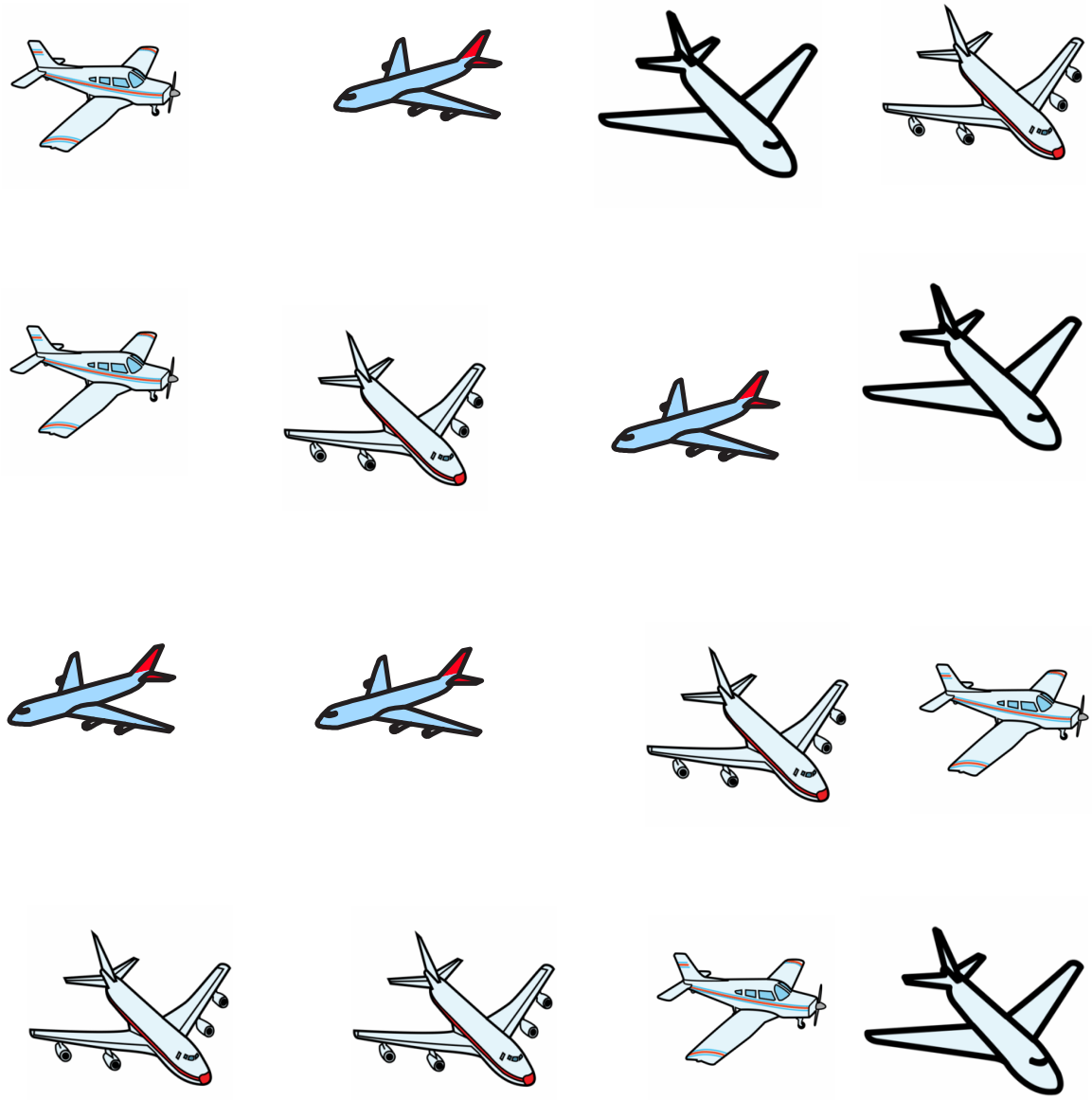

Rodea todos los aviones que son iguales que este:

Rodea el mayor

6

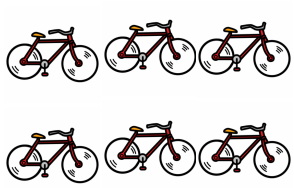

4

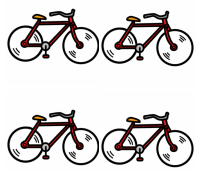

7

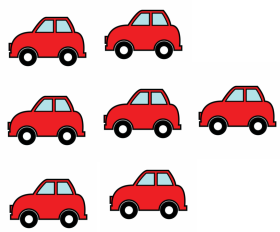

8

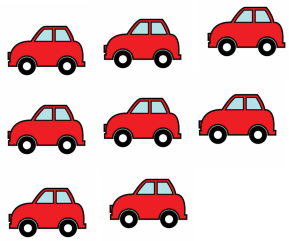

3

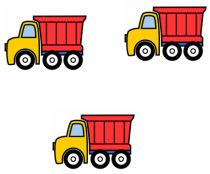

5

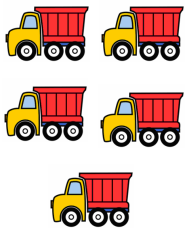

4

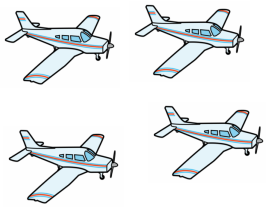

3

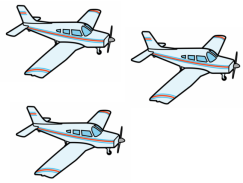

9

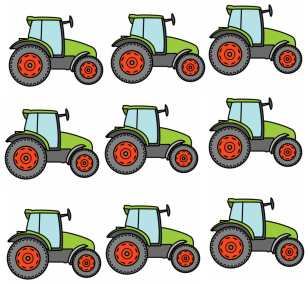

7

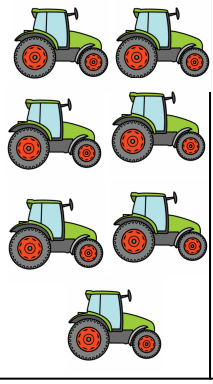

4

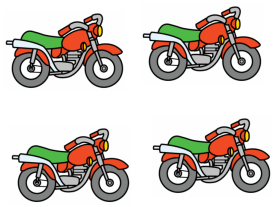

3

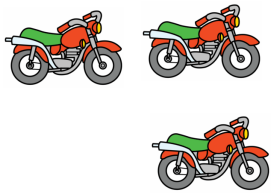

Resta. Tacha cuantos le quitamos

6 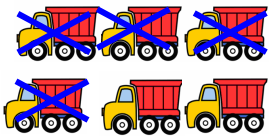

\- 4

8 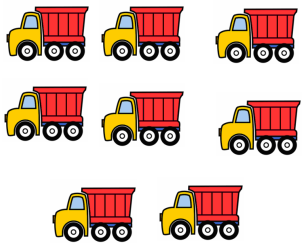

\- 6

4 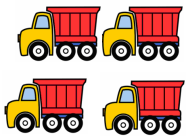

\- 2

10 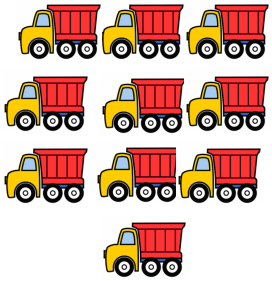

\- 9

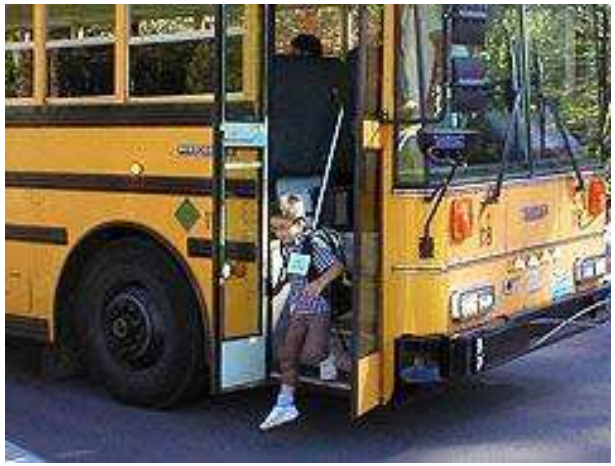

Lee y mira atento

El 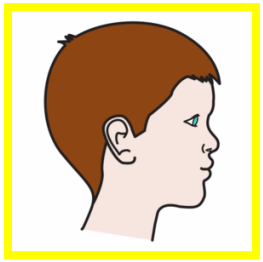 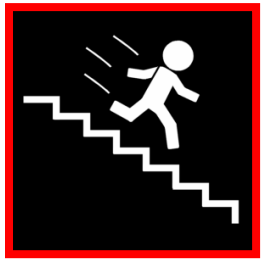 del 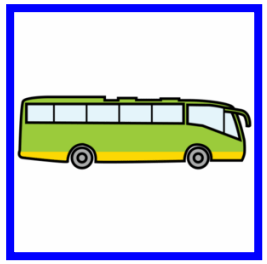

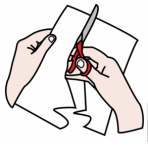

El niño baja del autobús

Recorta

El

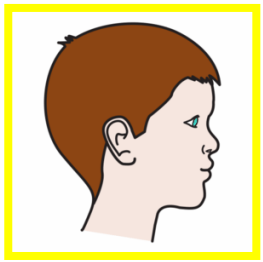

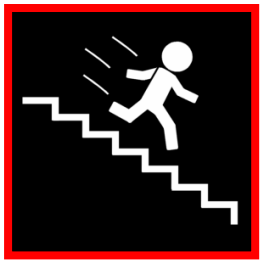

del

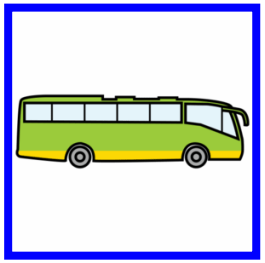

Ordena la frase.

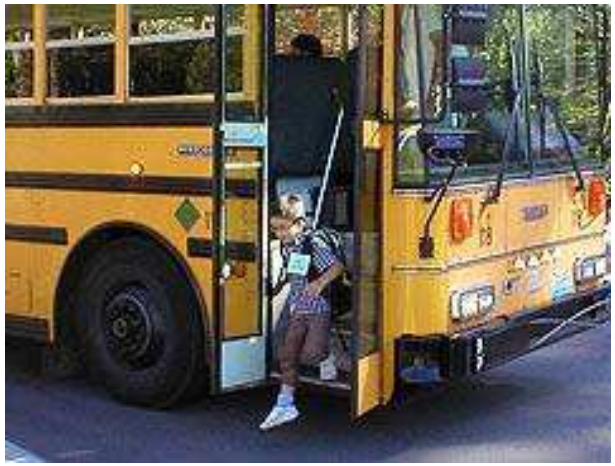

Escribe la frase

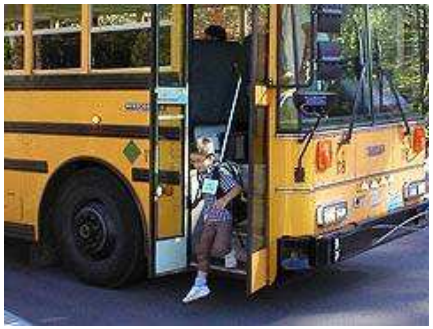

El 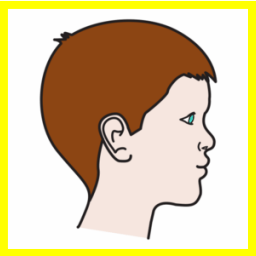 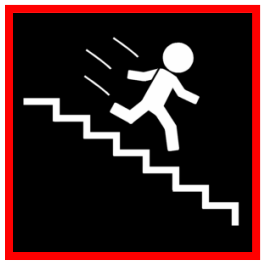 del 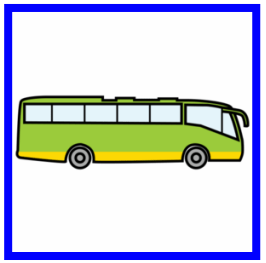

Suma

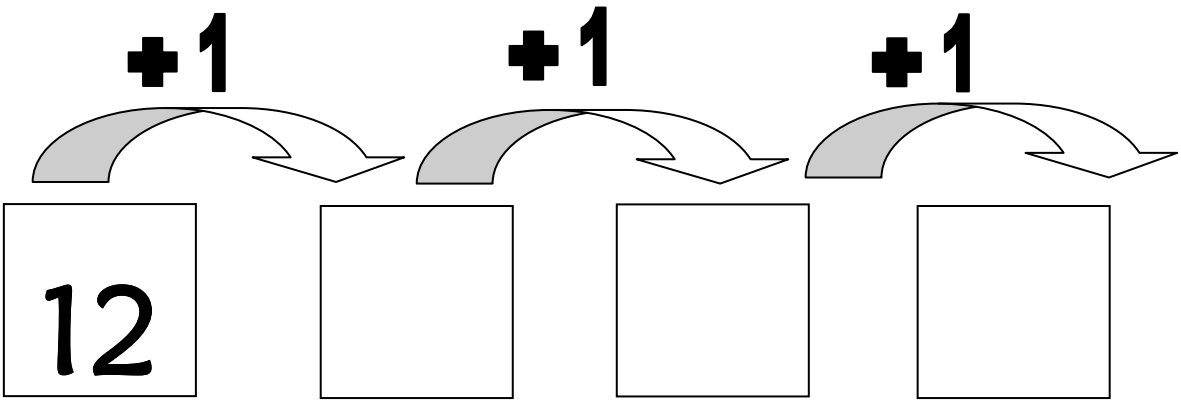

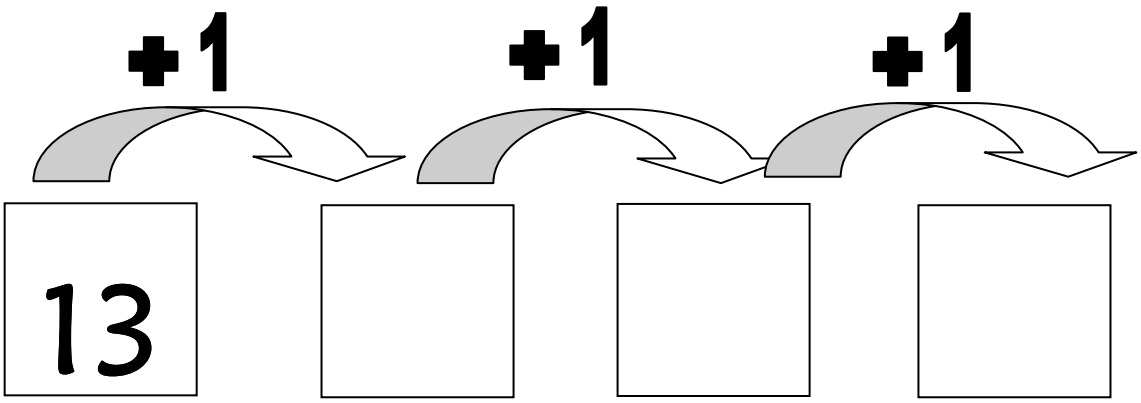

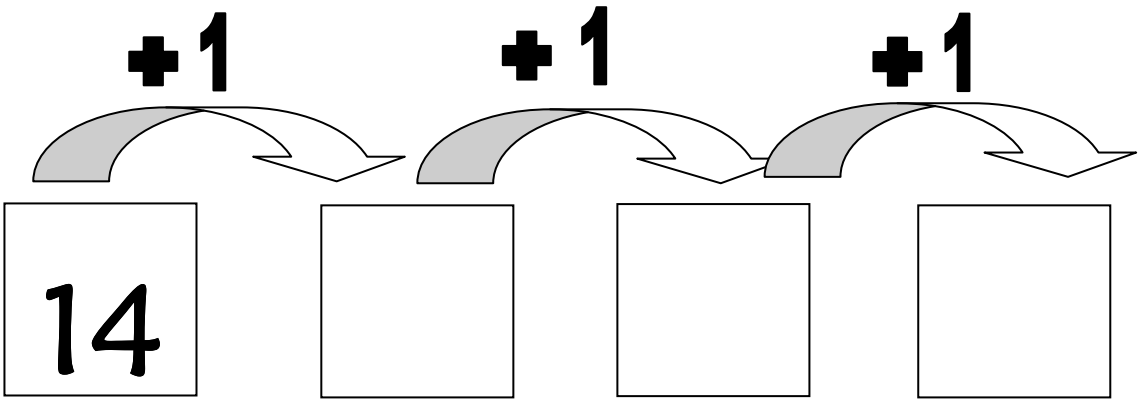

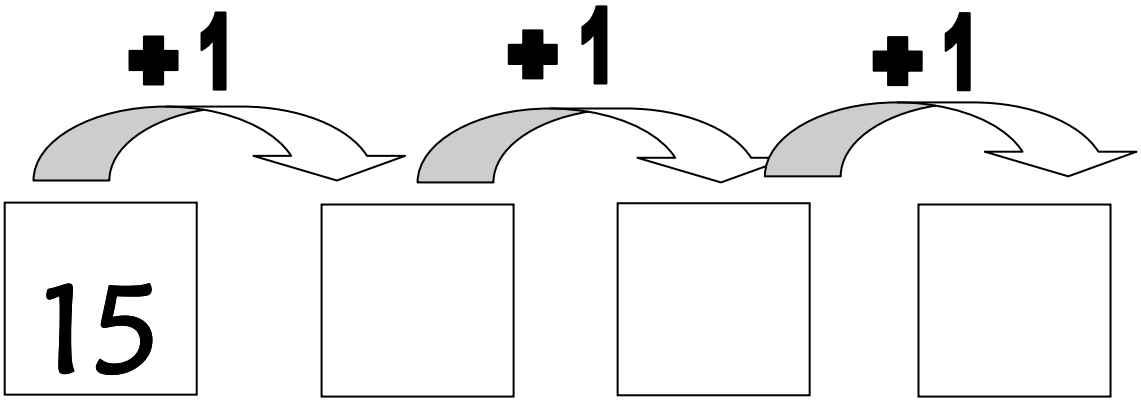

Une con flechas

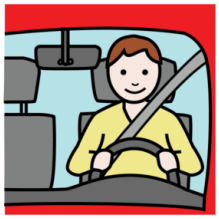

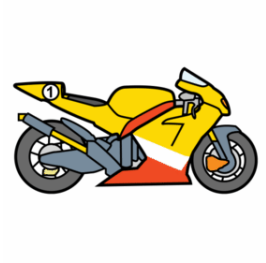

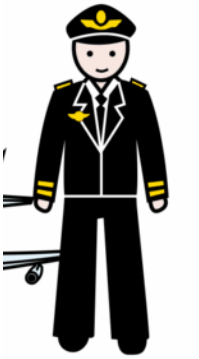

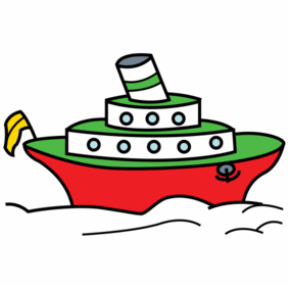

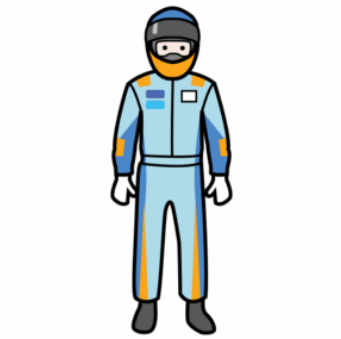

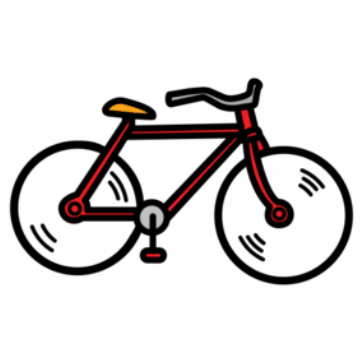

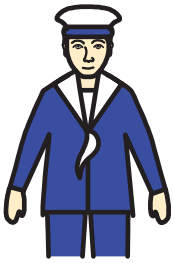

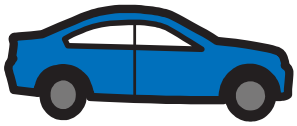

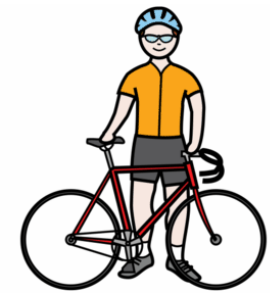

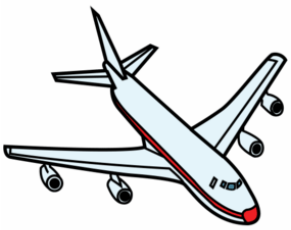

Rodea el mayor

6

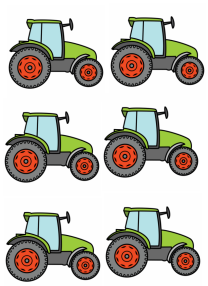

8

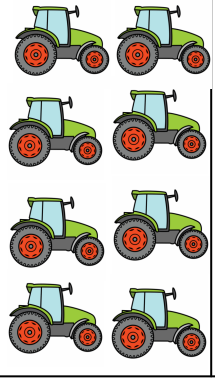

6

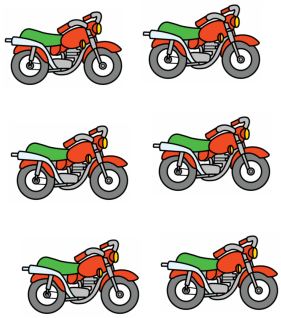

7

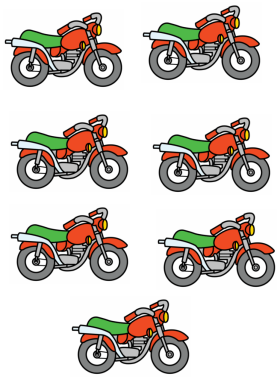

4

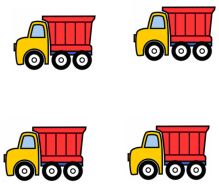

6

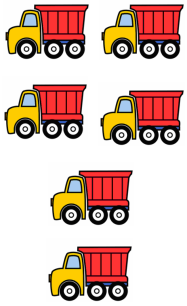

5

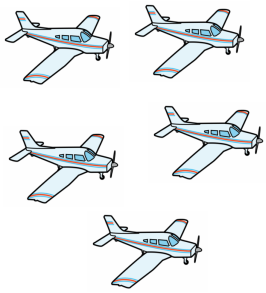

3

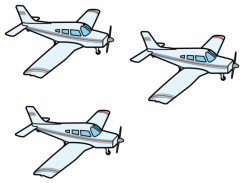

12

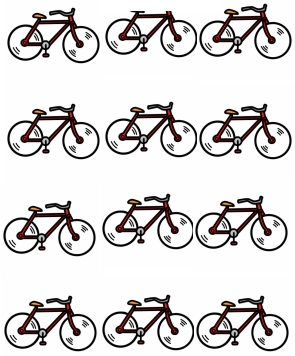

8

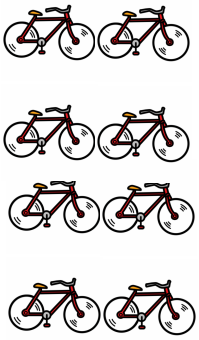

7

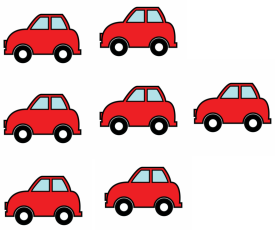

11

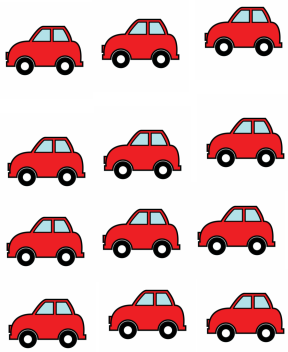

Une con flechas

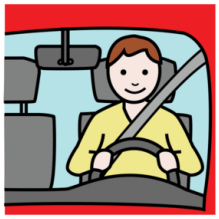

piloto

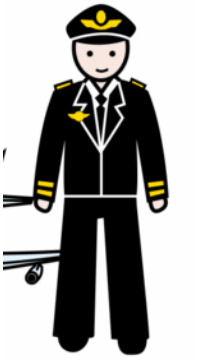

ciclista

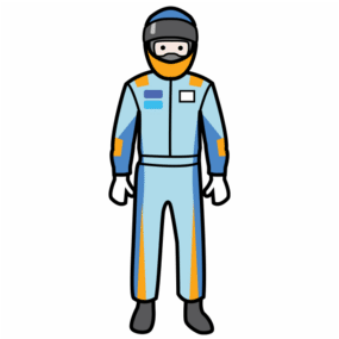

conductor

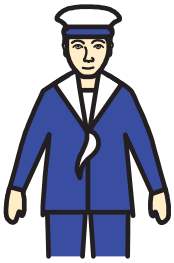

motorista

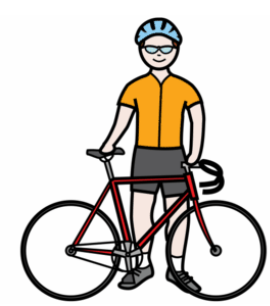

marinero

Une con flechas

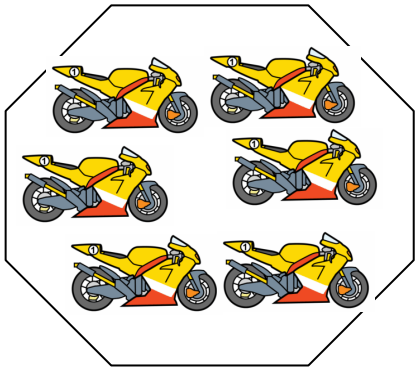

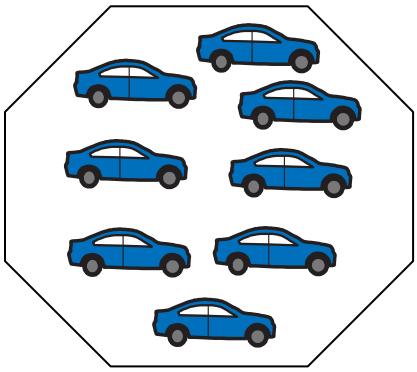

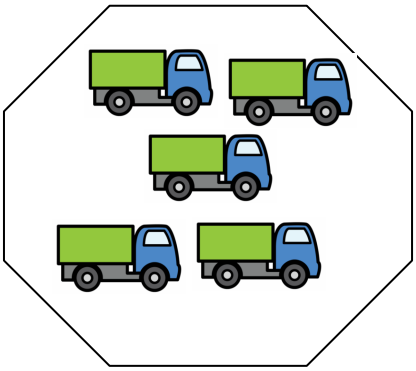

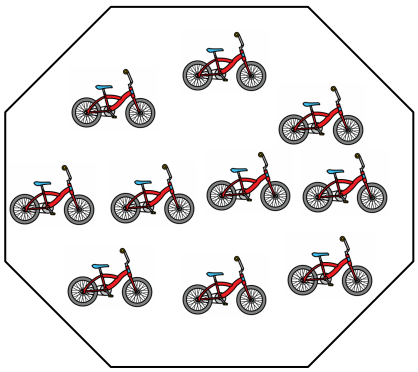

1
2
3
4
5
6
7
8
9
10

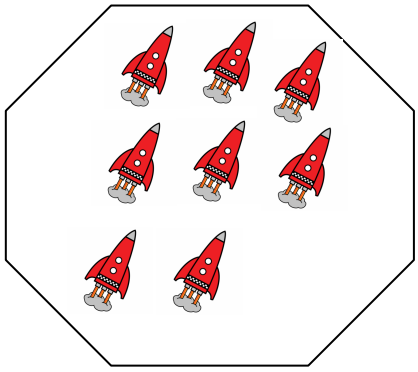

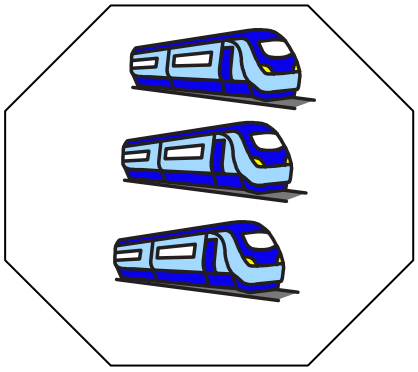

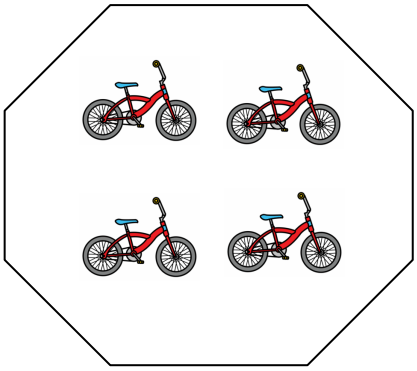

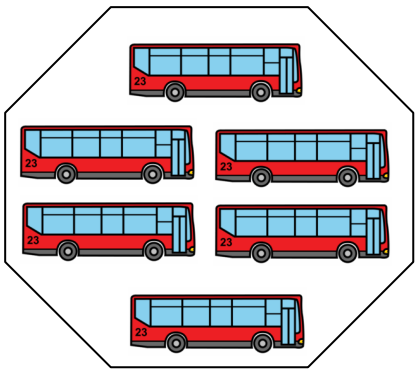

$$\begin{array}{r} 8 \\ +\,2 \\ \hline \end{array}$$

Suma:

$$\begin{array}{r} 1 \\ +\,9 \\ \hline \square \end{array}$$

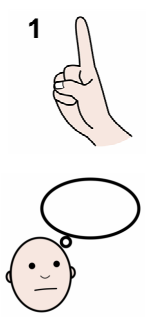

$$\begin{array}{r} 2 \\ +\,7 \\ \hline \square \end{array}$$

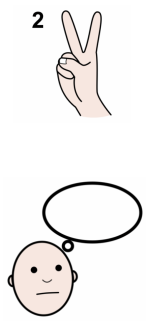

$$\begin{array}{r} 3 \\ +\,9 \\ \hline \square \end{array}$$

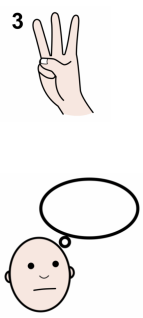

$$\begin{array}{r} 5 \\ +\,4 \\ \hline \square \end{array}$$

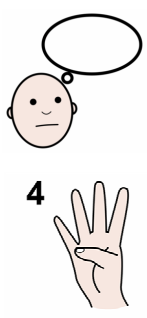

Escribe el nombre

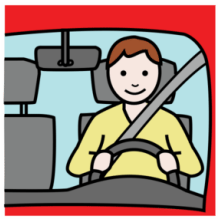

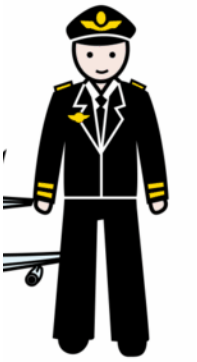

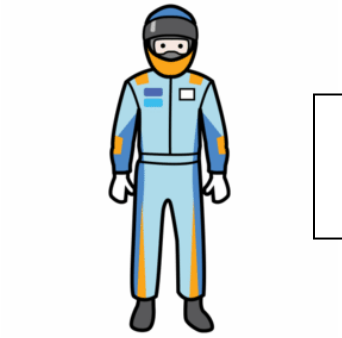

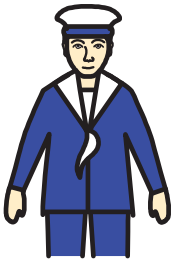

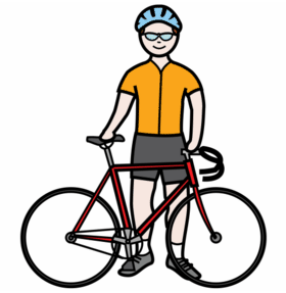

Lee y mira atento

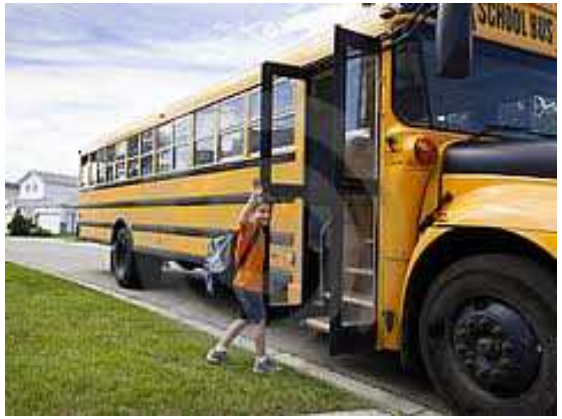

El 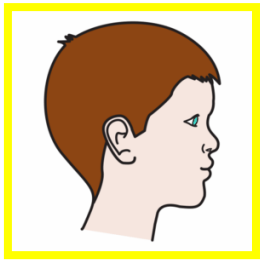 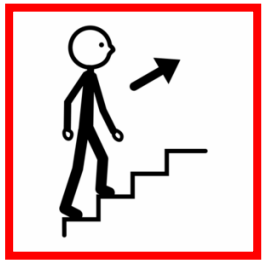 al 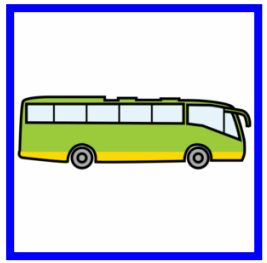

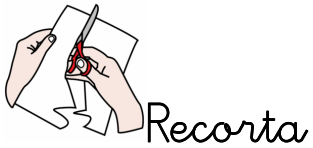

El niño sube al autobús

Recorta

El

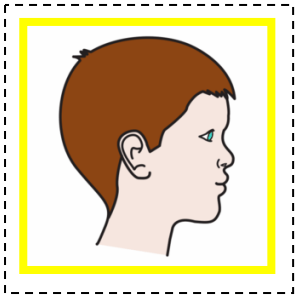

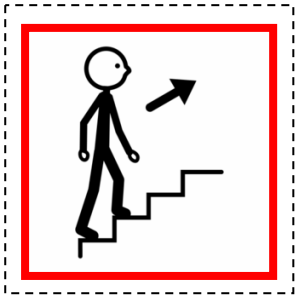

al

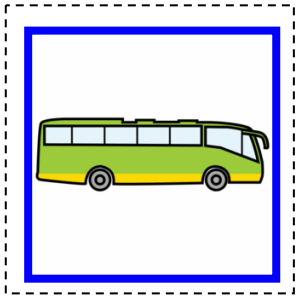

Ordena la frase.

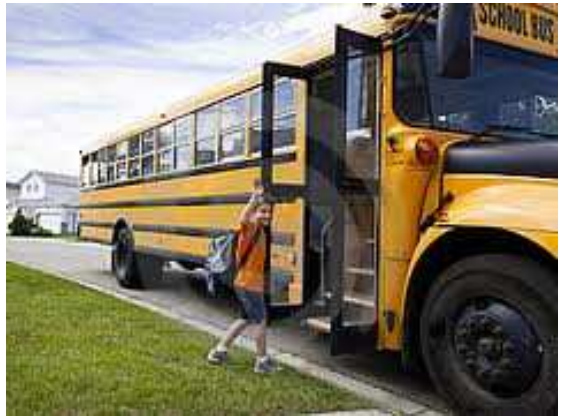

Escribe la frase

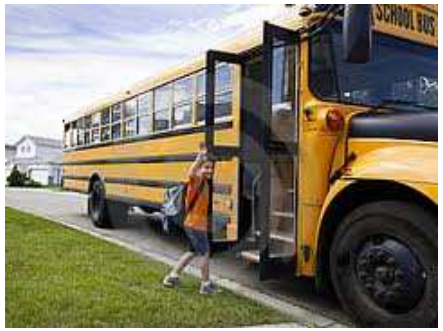

El 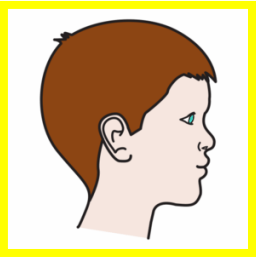 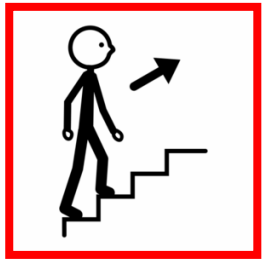 al 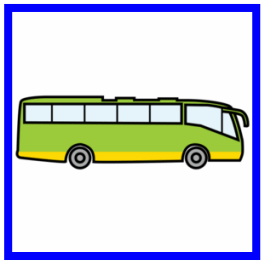

Suma

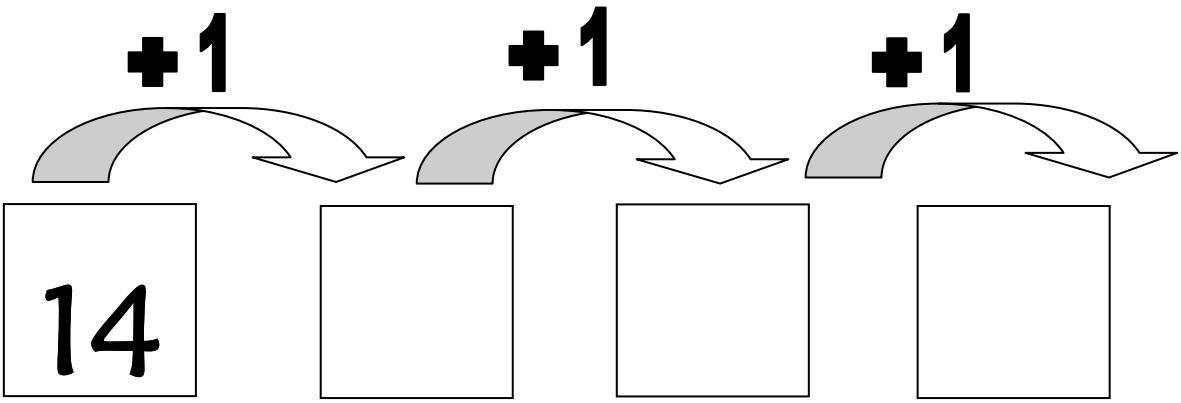

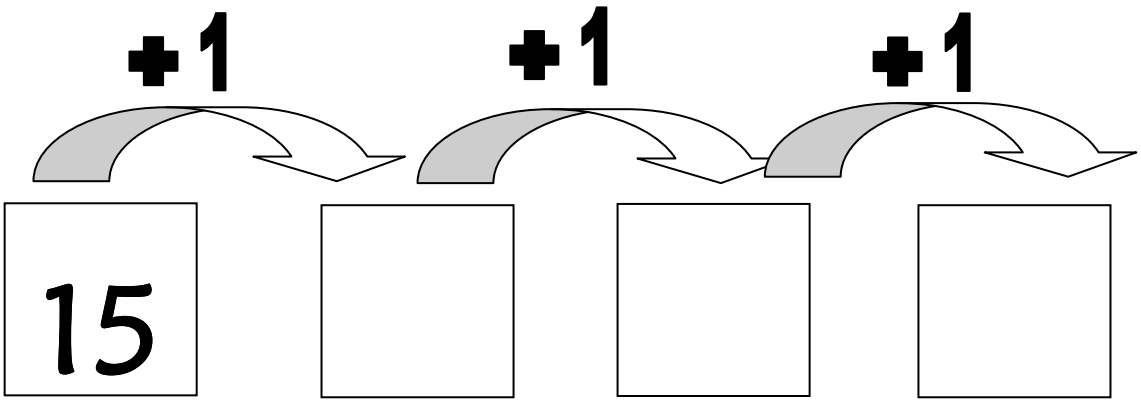

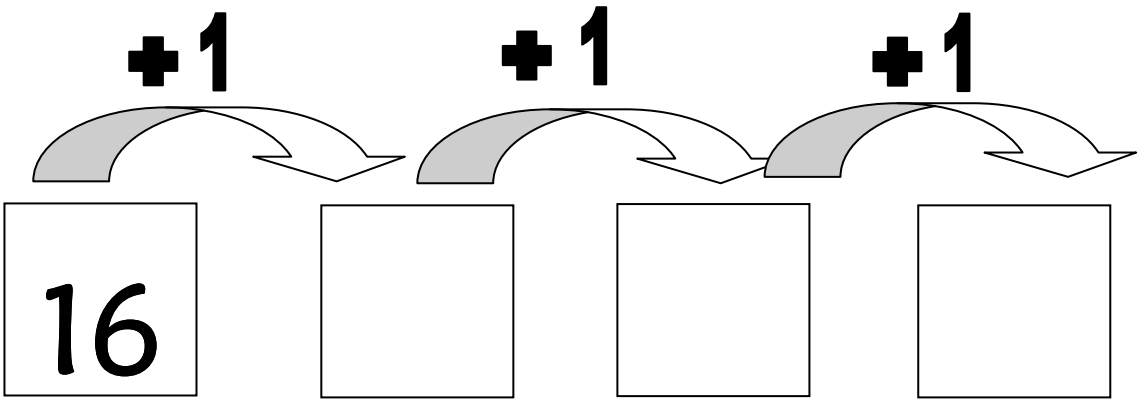

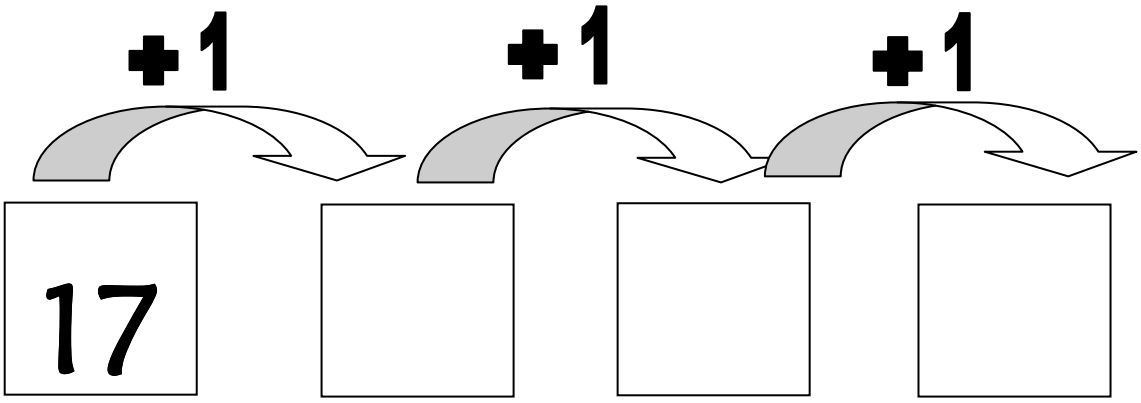

Lee atento la frase

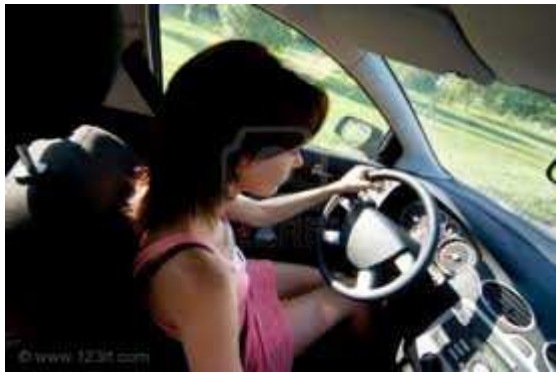

La	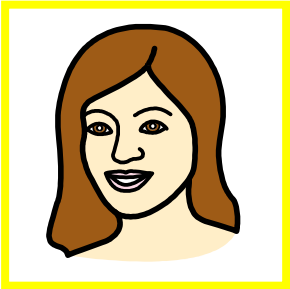	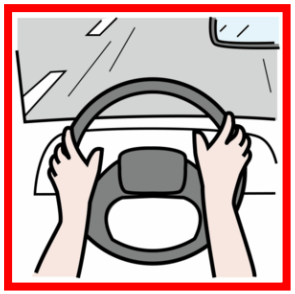	el	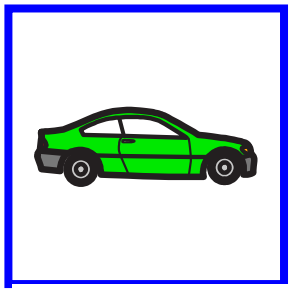
La	mujer	conduce	el	coche

Recorta

La

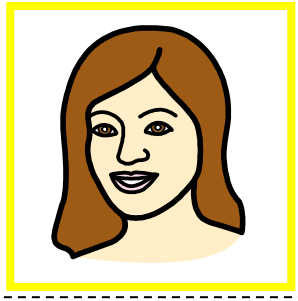

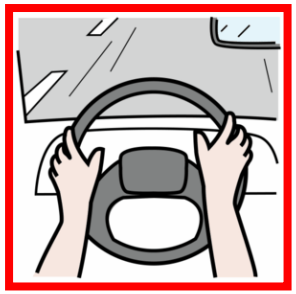

el

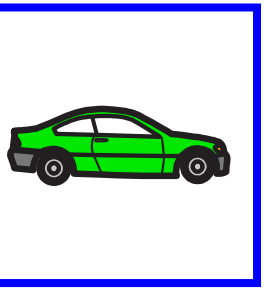

Ordena la frase

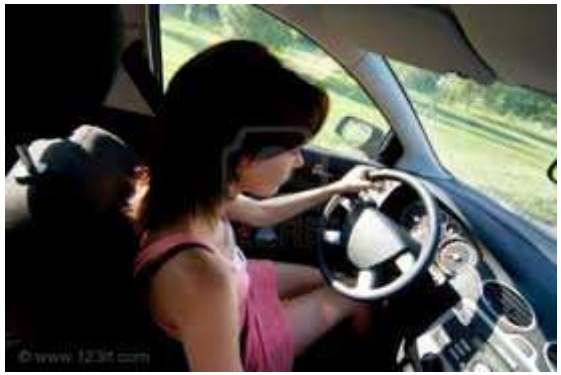

Escribe la frase

La

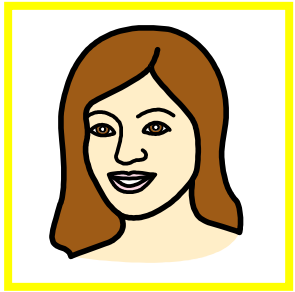

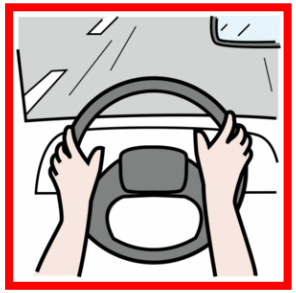

el

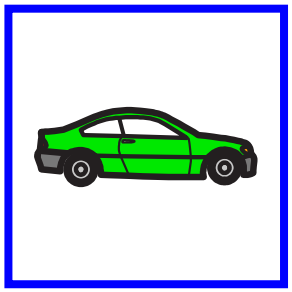

Restar y dibuja

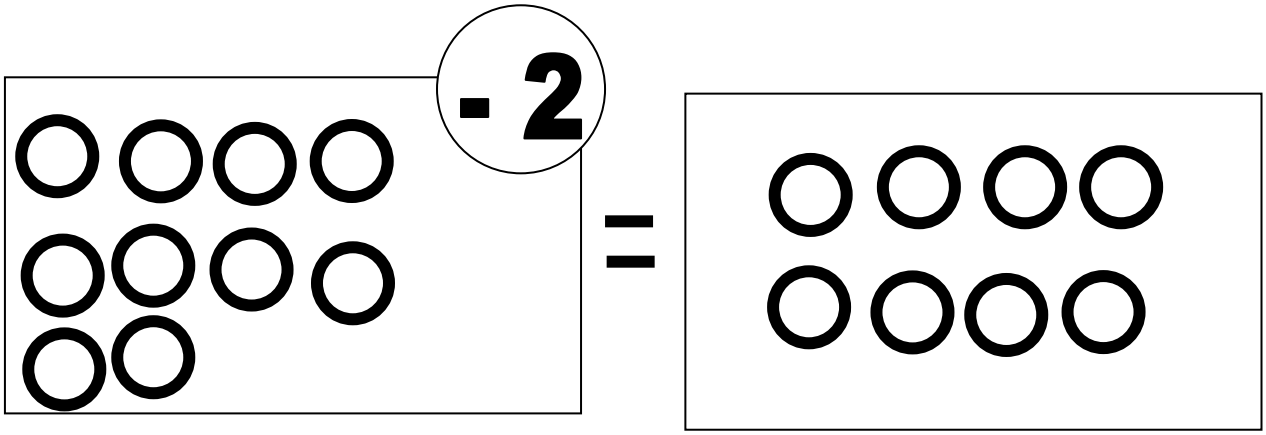

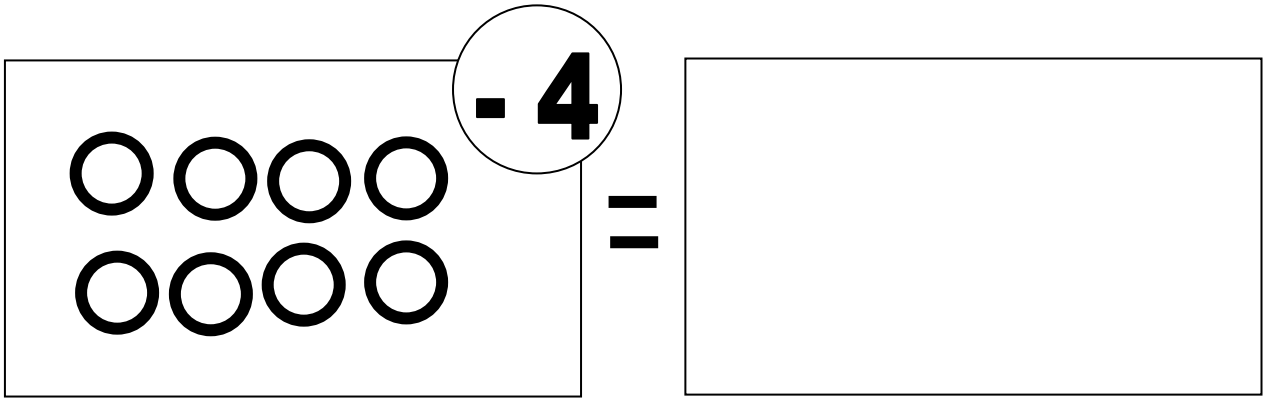

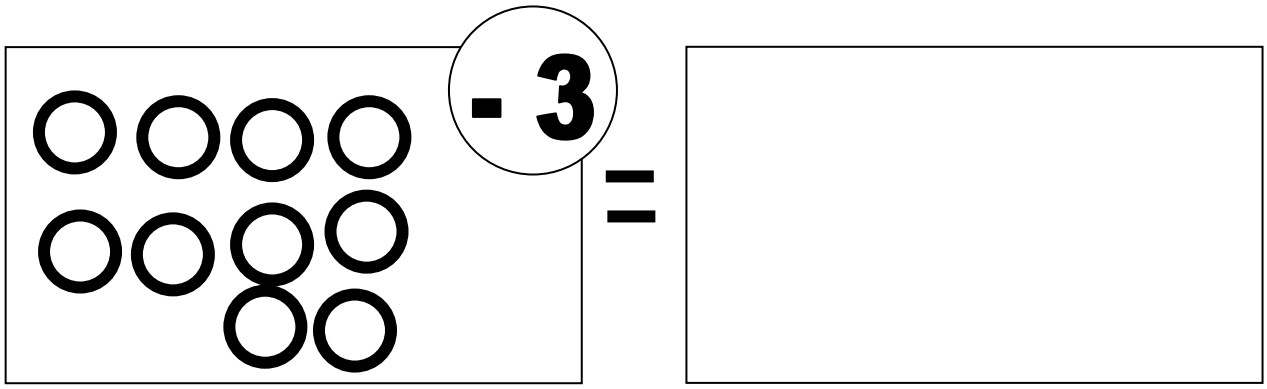

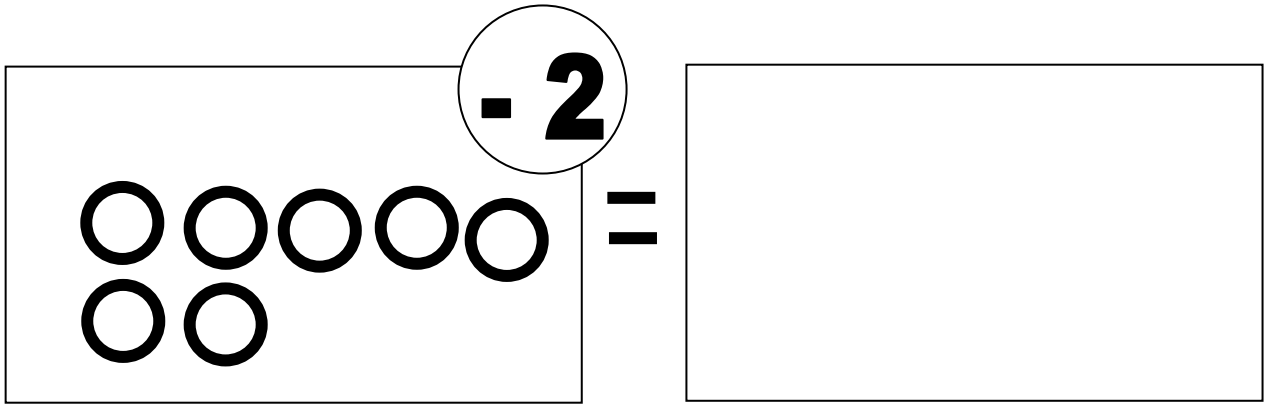