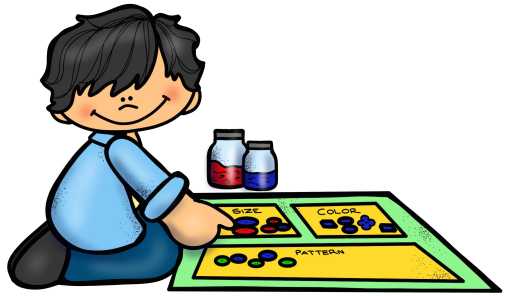

CONTEO:
MÁS y MENOS

Actividad Matemática

Orientación Andújar

María Olivares para Orientación Andújar

Indica los dos grupos con mayor número de frutas

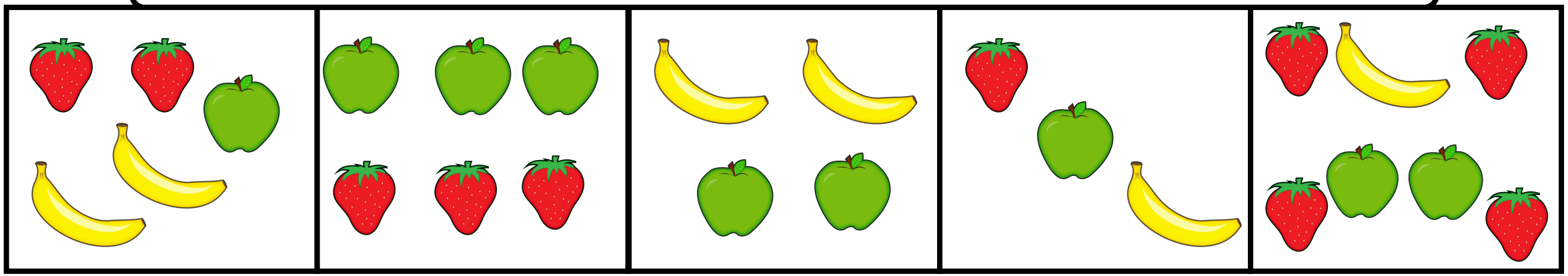

Indica los dos grupos con menor número de frutas

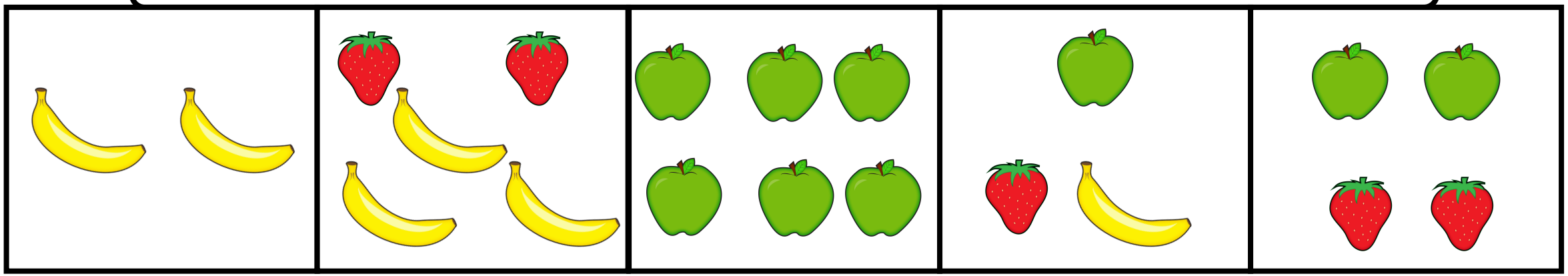

Indica los <u>dos</u> grupos con <u>mayor</u> número de mariposas

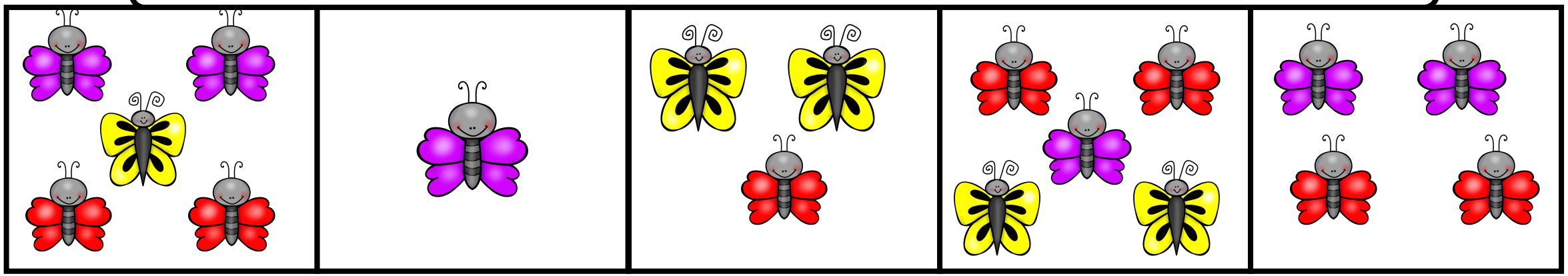

Indica los <u>dos</u> grupos con <u>menor</u> número de mariposas

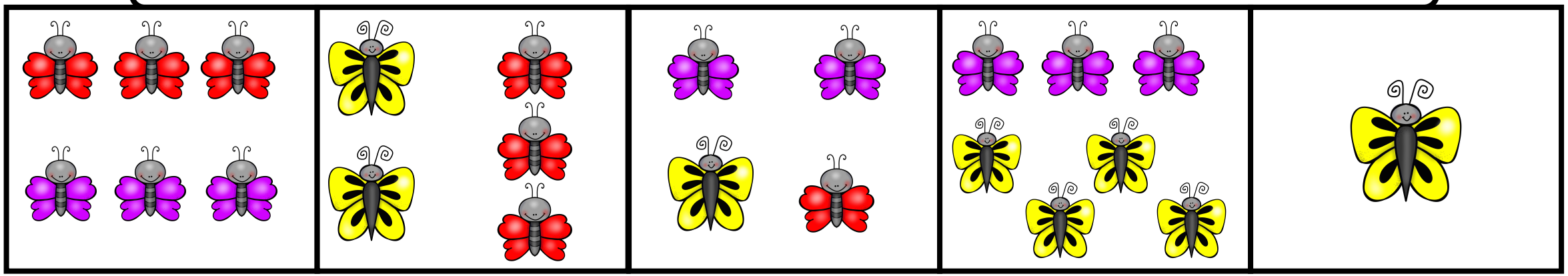

Orientación Andújar

Indica los dos grupos con mayor número de lápices

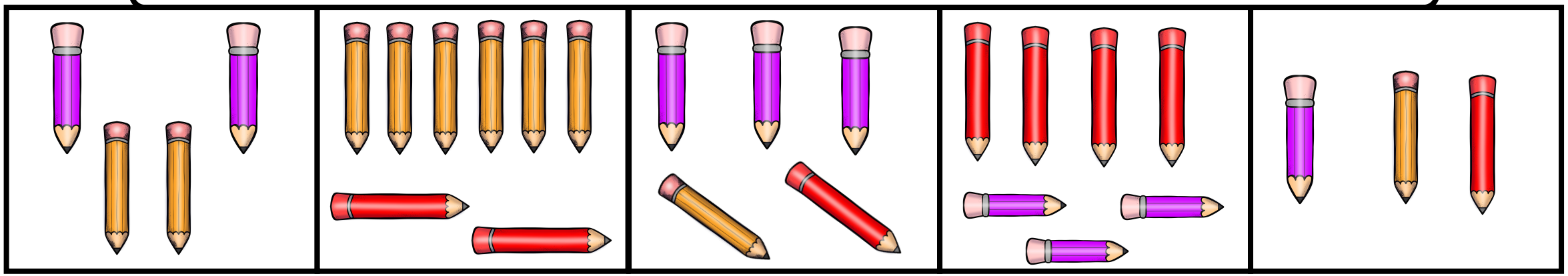

Indica los dos grupos con menor número de lápices

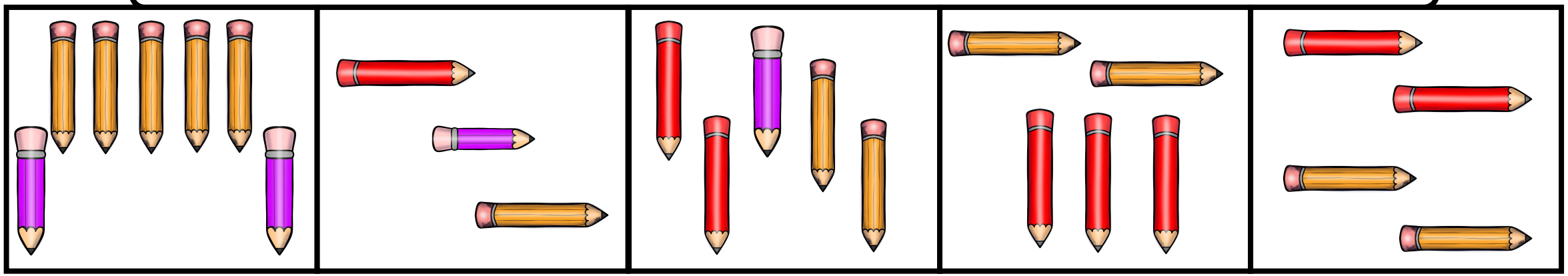

Indica los dos grupos con mayor número de coches

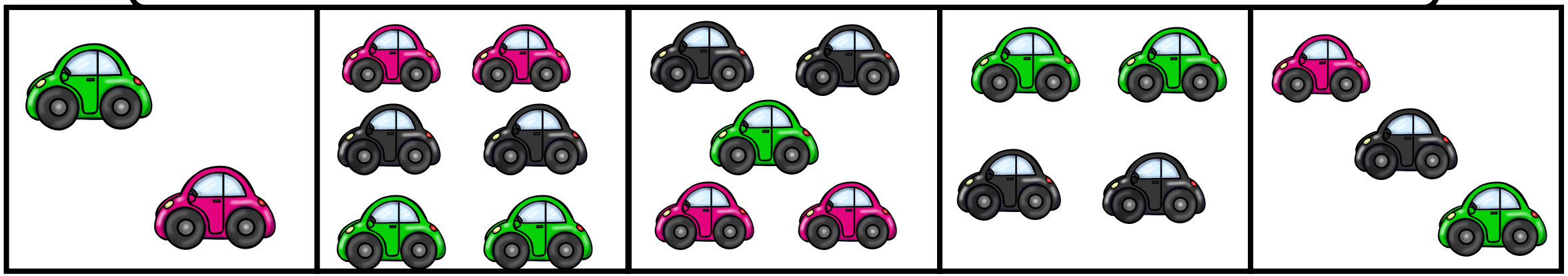

Indica los dos grupos con menor número de coches

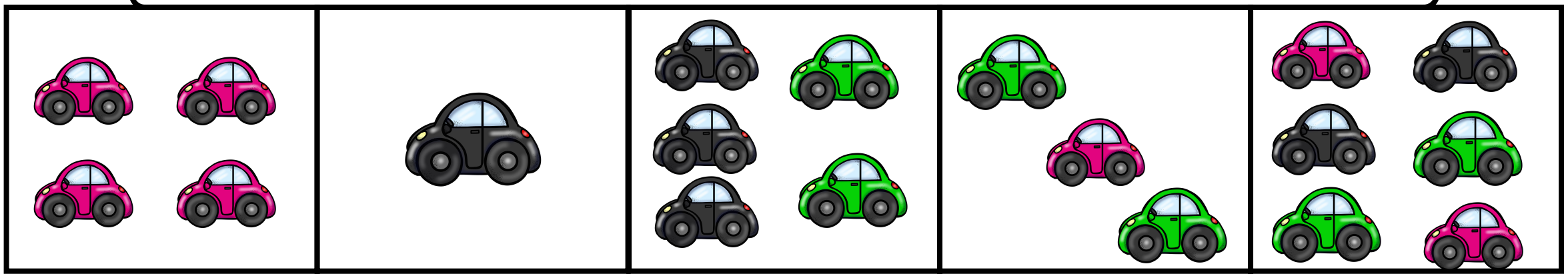

Orientación Andújar

Indica los dos grupos con mayor número de niñas

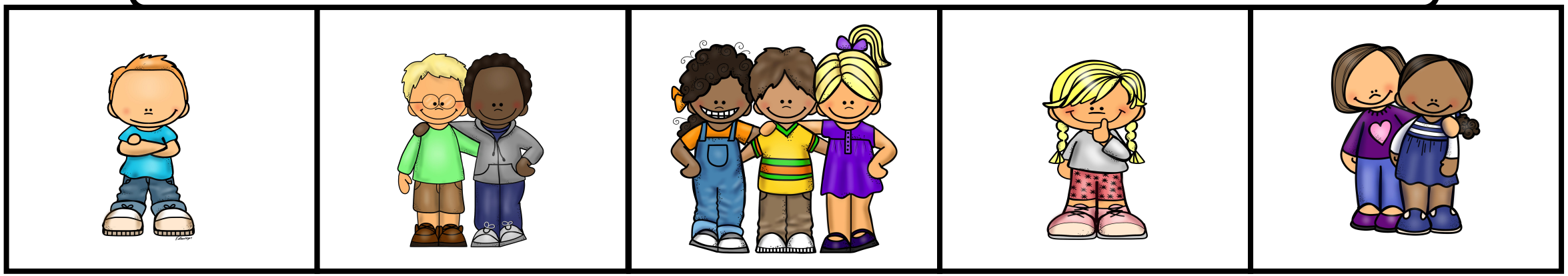

Indica los dos grupos con menor número de niñas

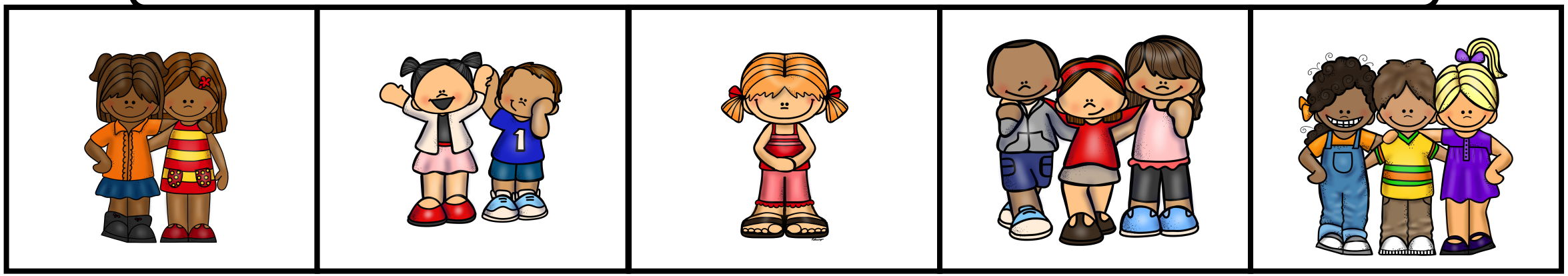

Orientación Andújar

Indica los dos grupos con mayor número de niños

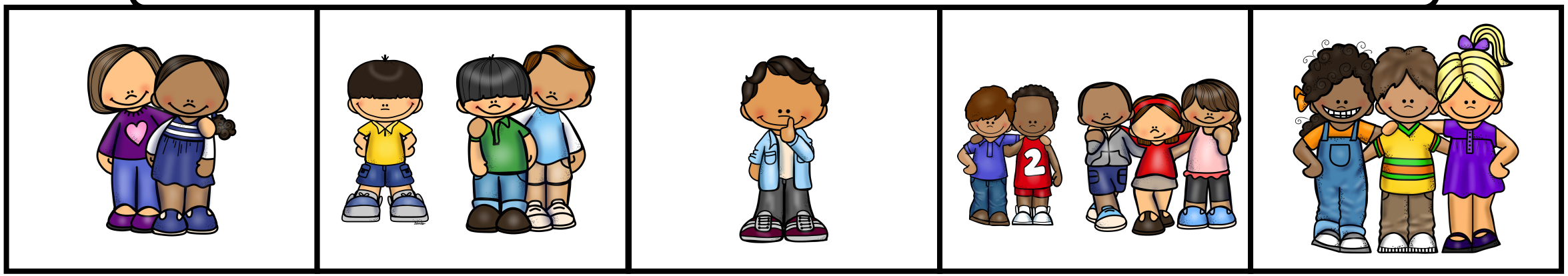

Indica los dos grupos con menor número de niños

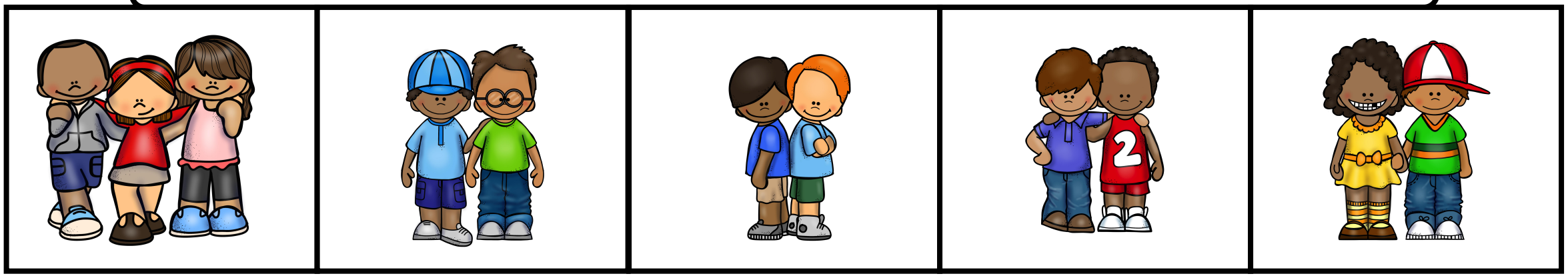