Nombre: _____ Fecha: _____

# Contar y relacionar cantidades

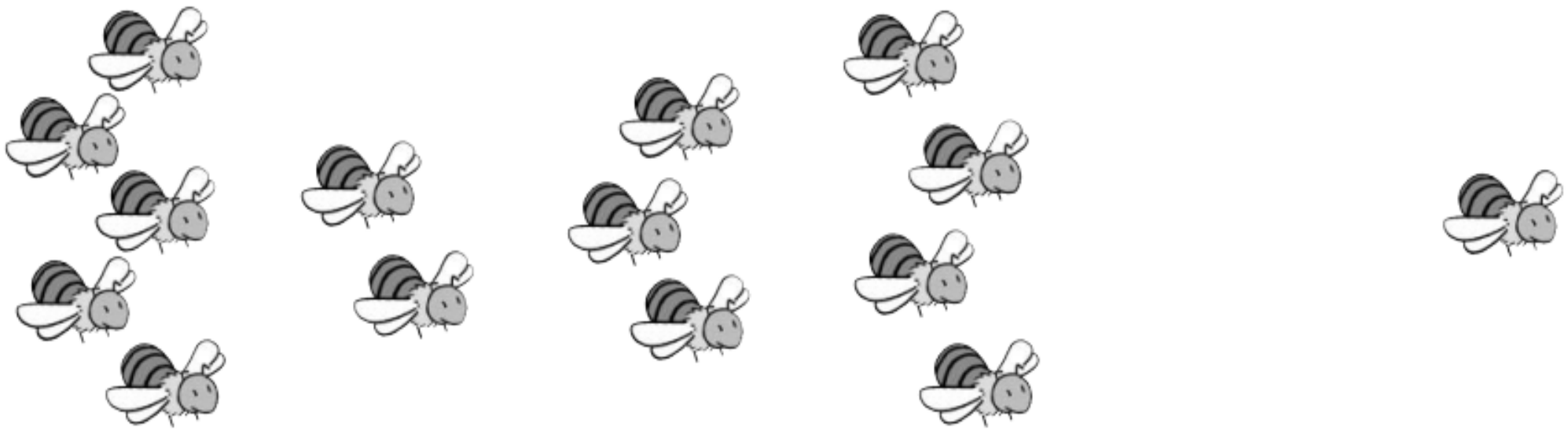

| | | | | | |
|---|---|---|---|---|---|
| 2 | 1 | 3 | 0 | 5 | 4 |

Nombre: _____ Fecha: _____

# Cuenta y relaciona

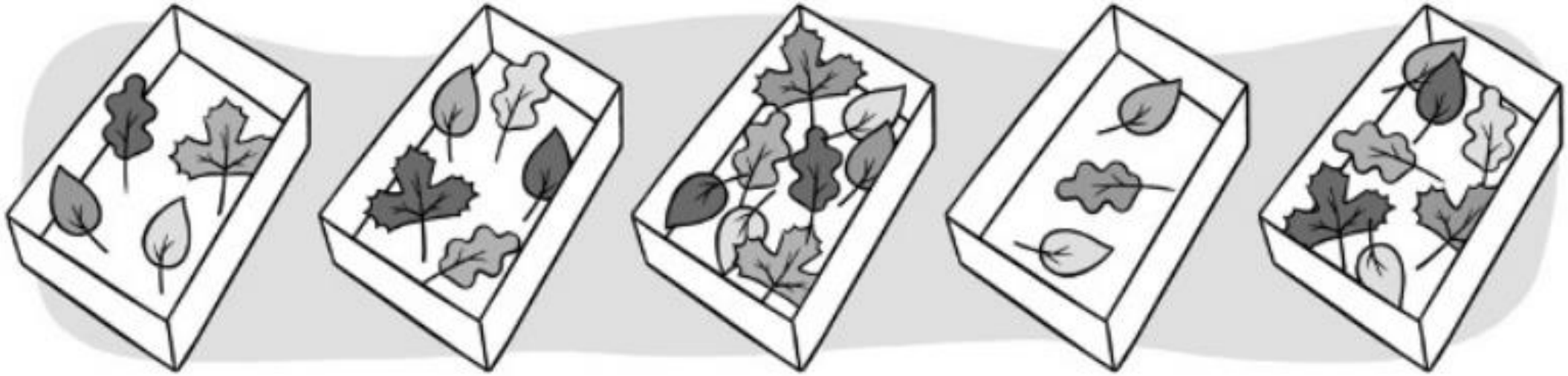

8 7 3 5 4

Nombre: _____ Fecha: _____

# Cuenta la cantidad y ecribe el numero correspondiente.

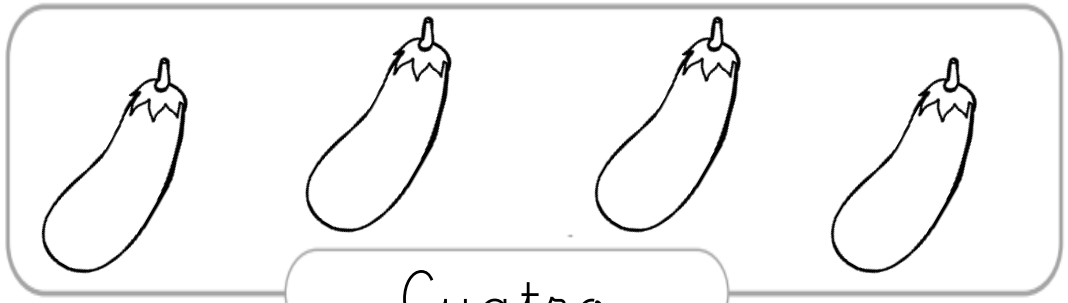

Cuatro

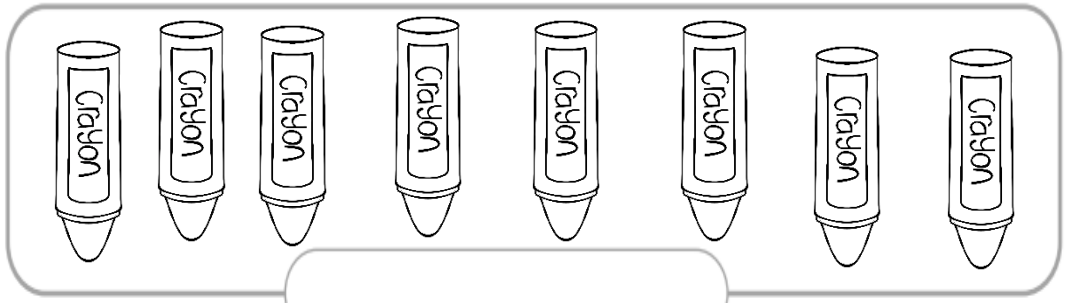


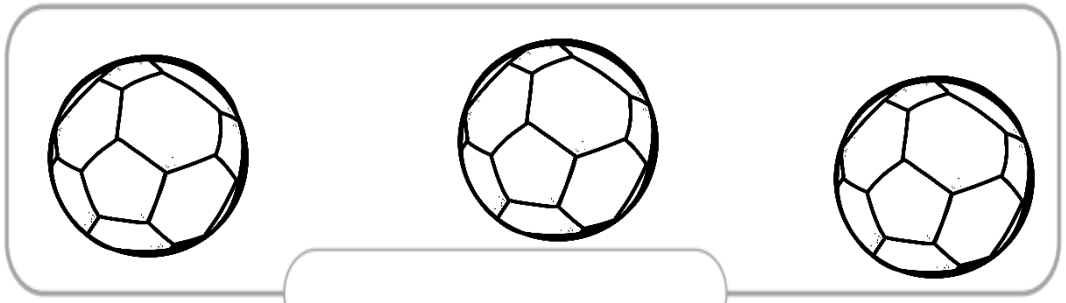

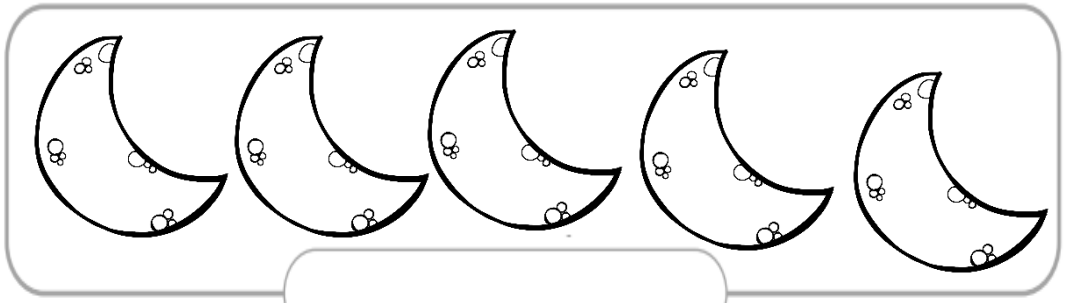

Nombre: _____ Fecha: _____

# Relaciona cantidades

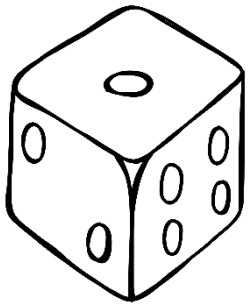

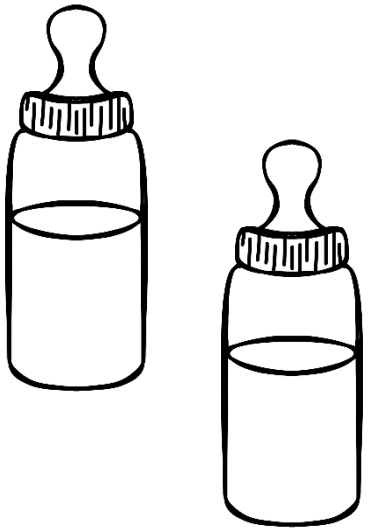

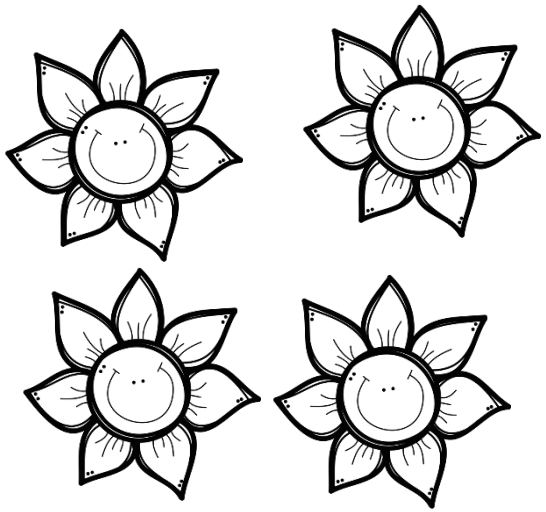

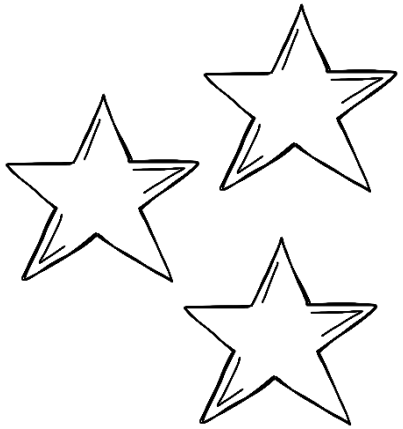

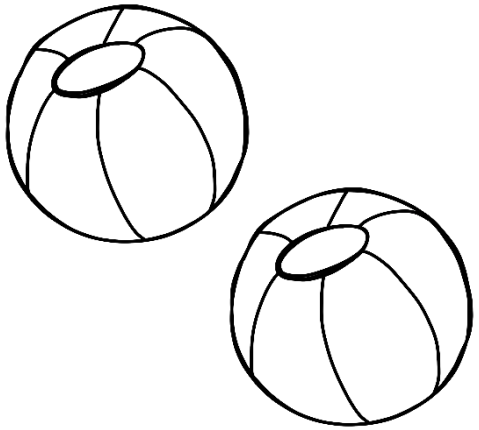

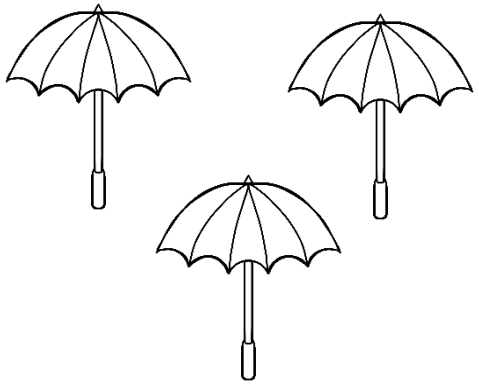

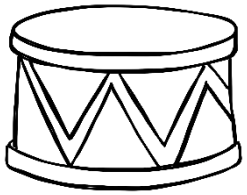

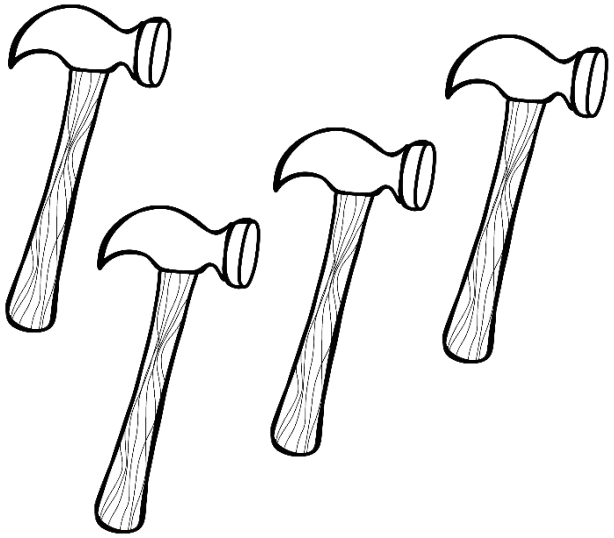

Nombre: _____ Fecha: _____

# Tacha donde hay 5 objetos

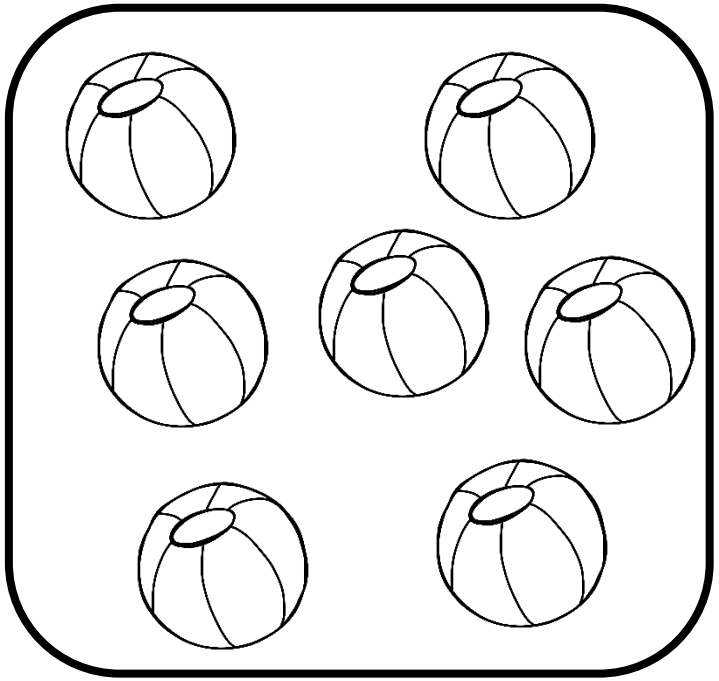

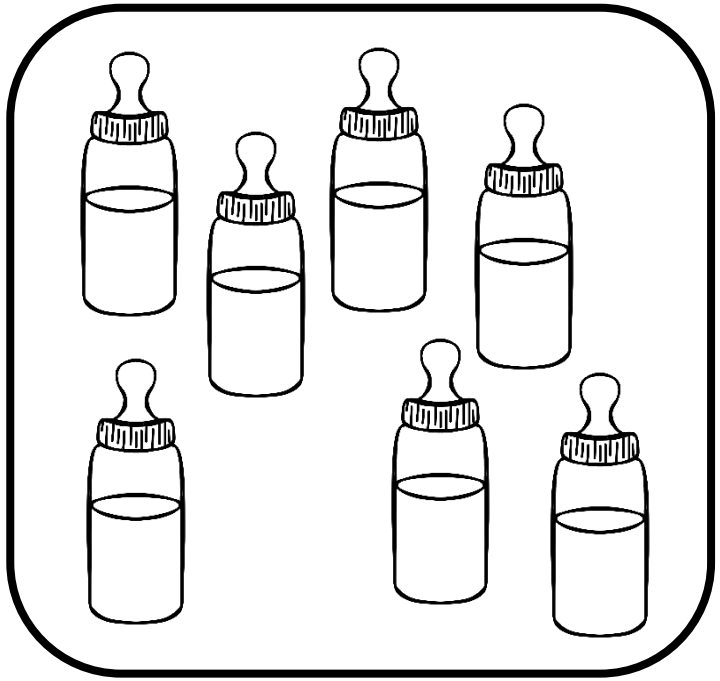

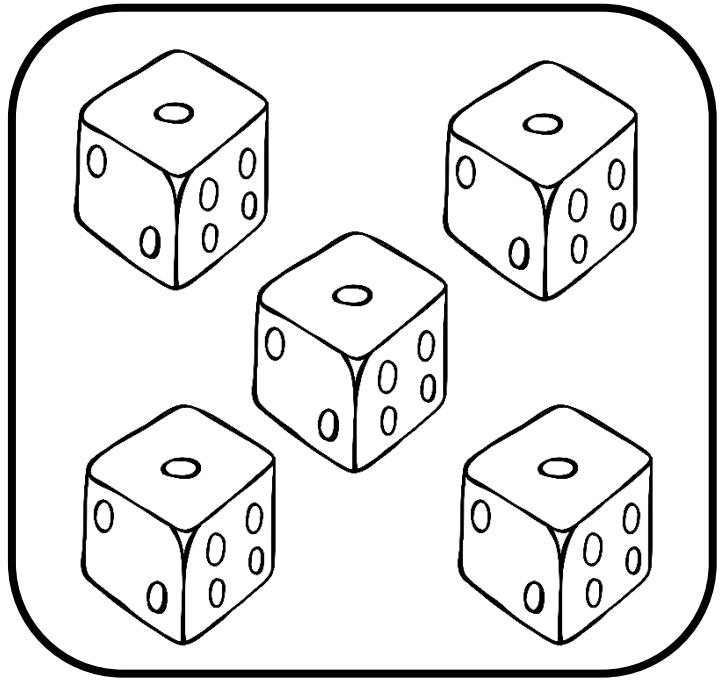

Nombre: _____ Fecha: _____

# Colorea tantos elementos como se indica

| | |
|---|---|
| 4 | 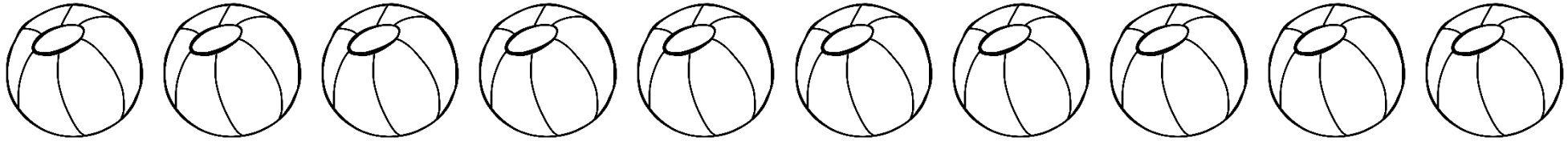 |
| 6 | 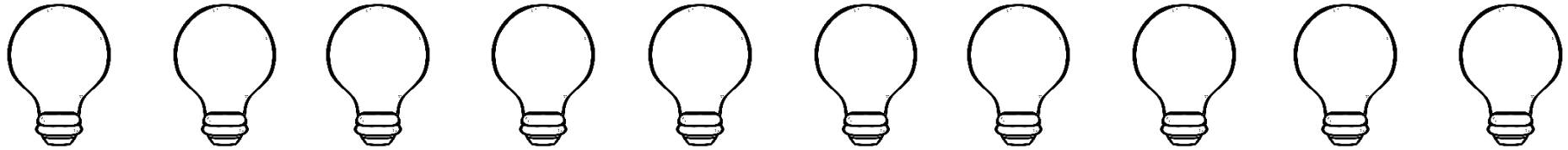 |
| 3 | 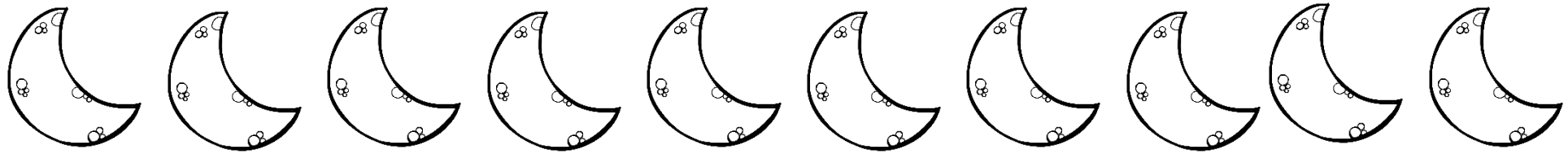 |
| 7 | 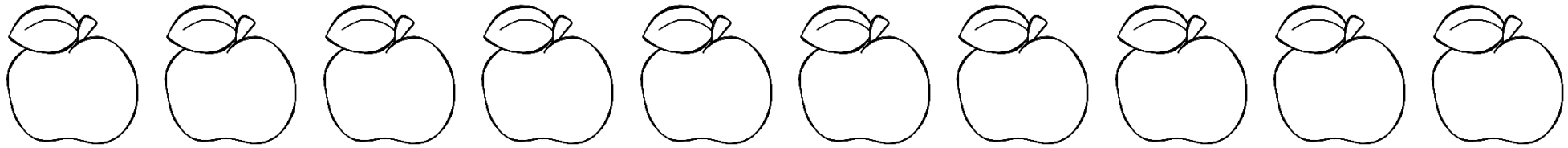 |

Nombre: _____ Fecha: _____

# Encuentra y colorea seis unicornios

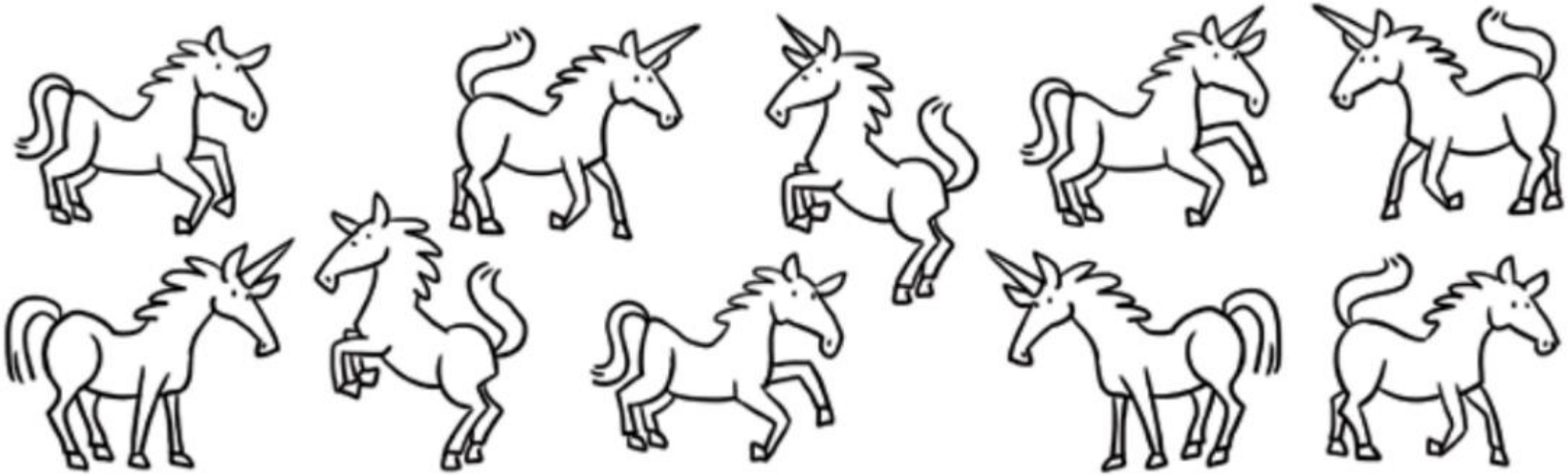

Nombre: _____ Fecha: _____

# Dibuja hasta completar una decena

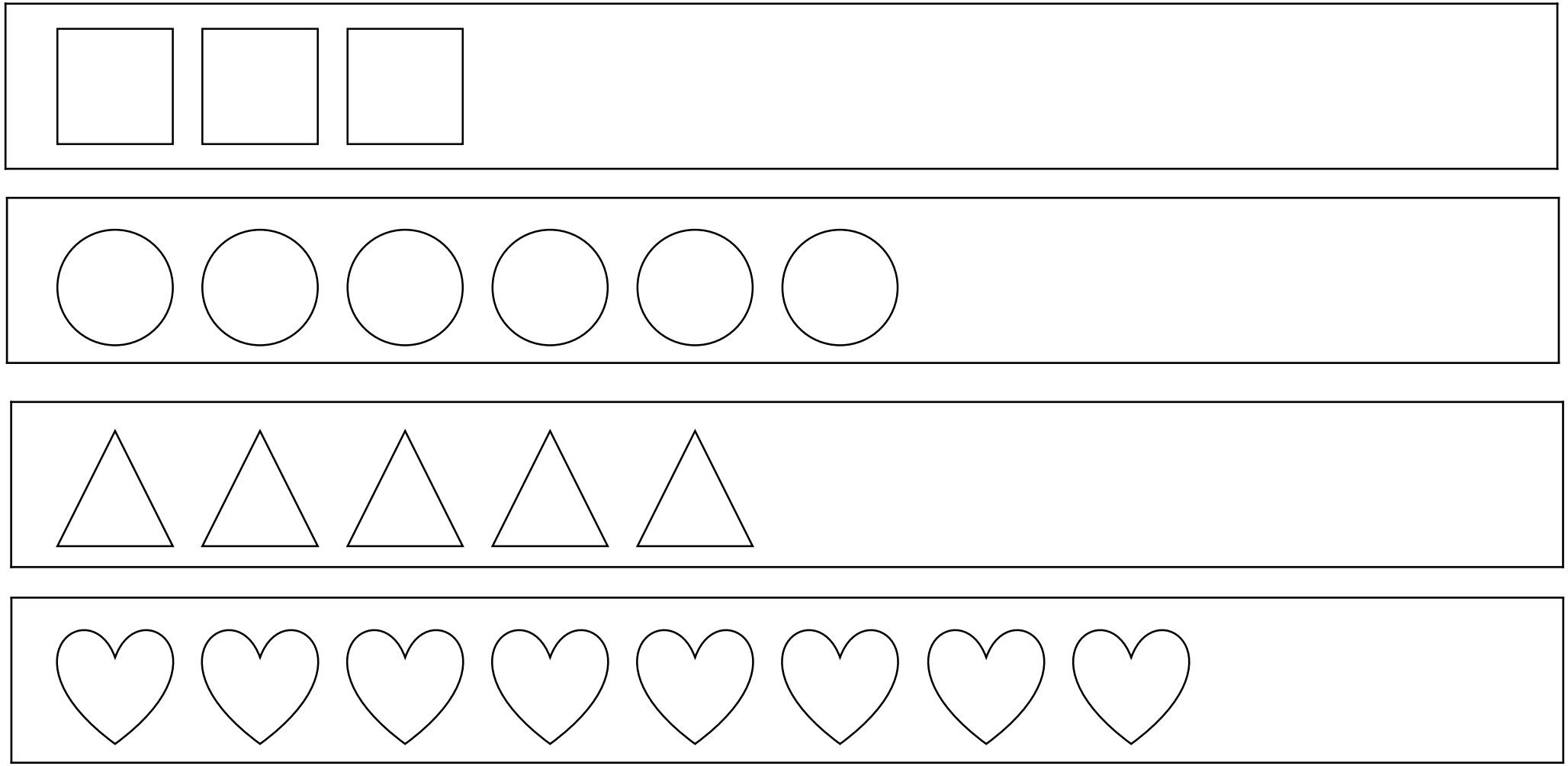

Nombre: _____ Fecha: _____

# Cuenta y rodea el numero de flores en cada maceta

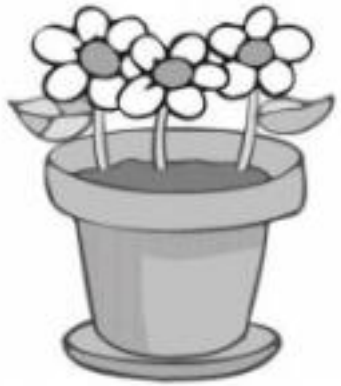

0 1 2 3 4 5

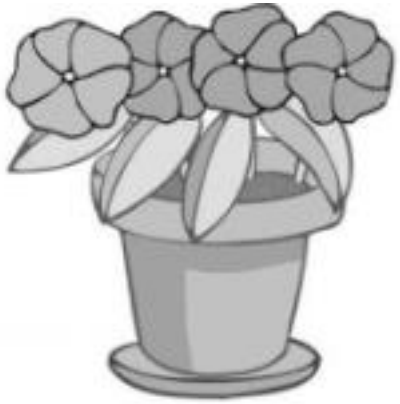

0 1 2 3 4 5

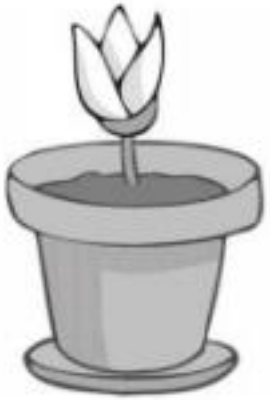

0 1 2 3 4 5

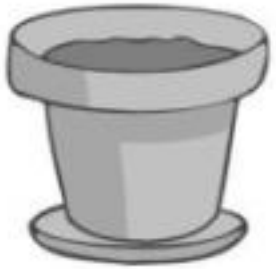

0 1 2 3 4 5

Nombre: _____ Fecha: _____

# Rodea tantos dibujos como se indican

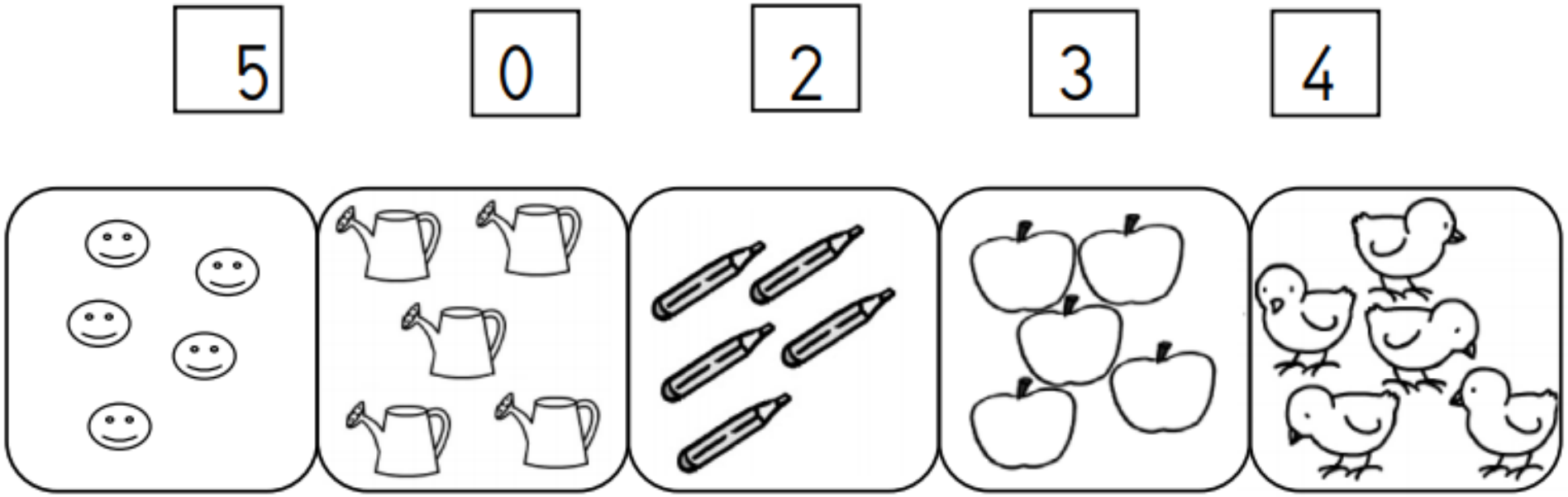

Nombre: _____ Fecha: _____

# Trabajamos las sumas

Nombre: _____ Fecha: _____

# Completa las sumas y colorea

3 + 2 = 5

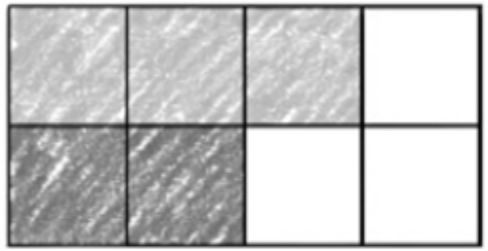

2 + 2 = ☐

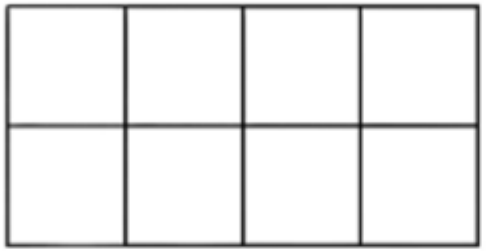

6 + 1 = ☐

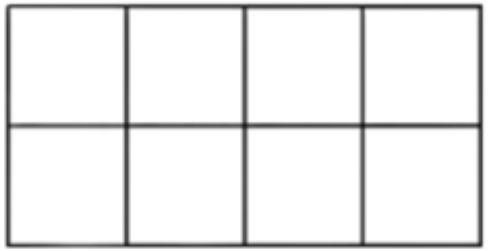

2 + 1 = ☐

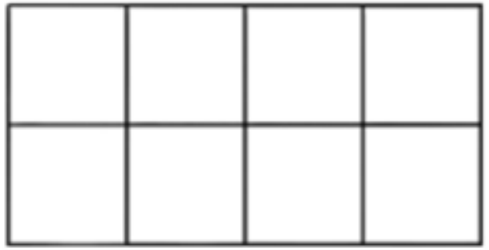

3 + 4 = ☐

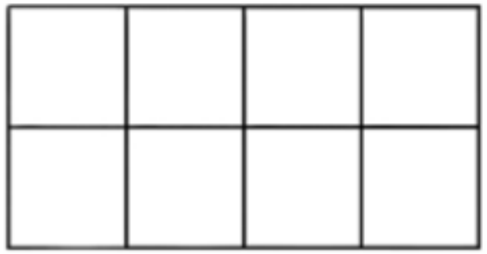

4 + 4 = ☐

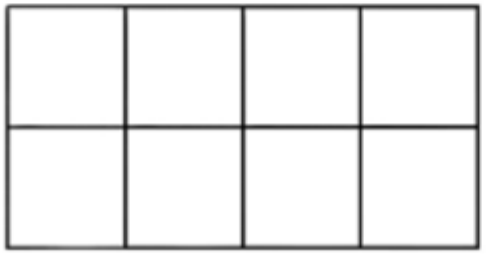

5 + 3 = ☐

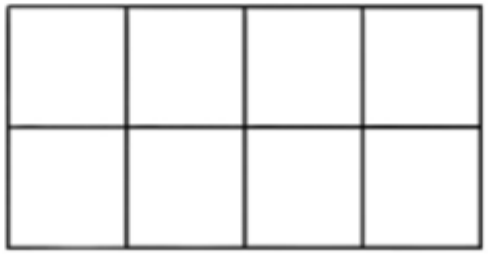

5 + 4 = ☐

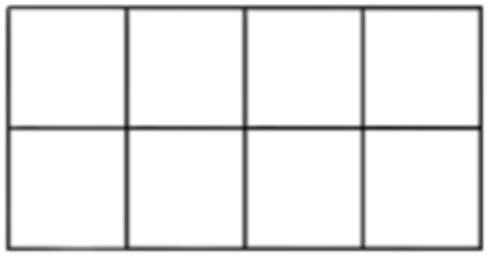

Nombre: _____ Fecha: _____

# Completa el dibujo y escribe

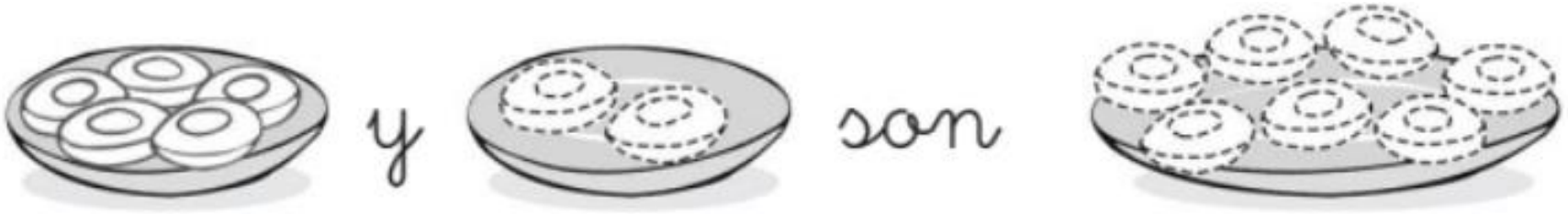


5 + 2 = 7

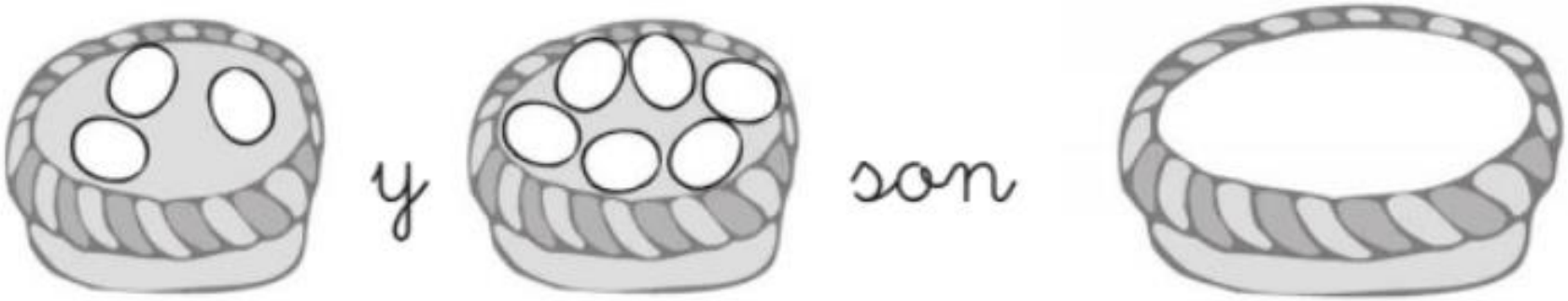


3 + ..... = 9

Nombre: _____ Fecha: _____

# Completa el dibujo y escribe

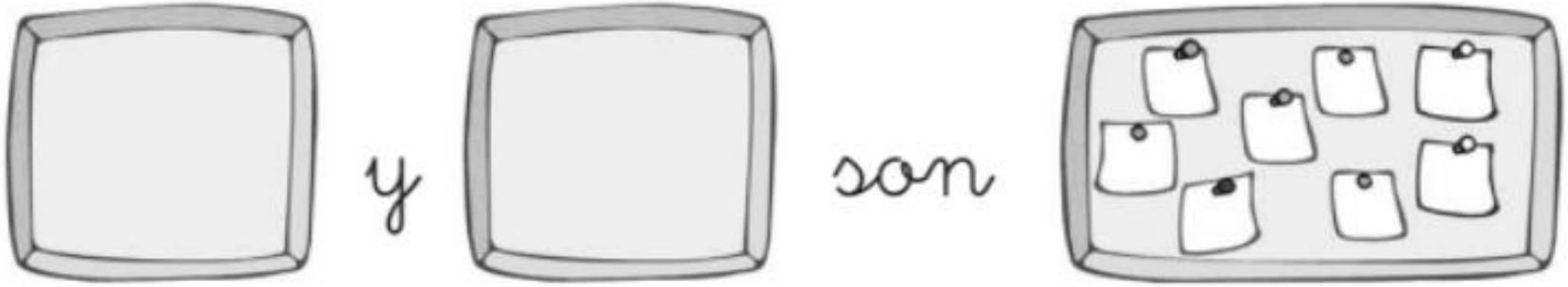

y



son



5 ◯ 3 ◯ .....

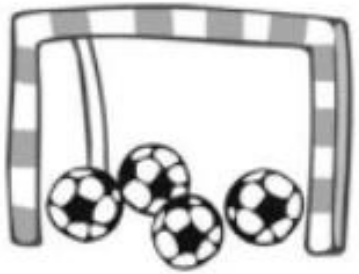

y

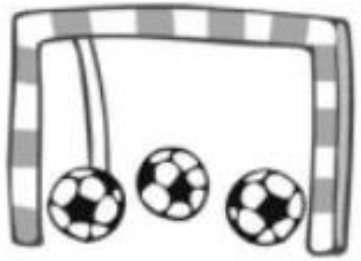

son

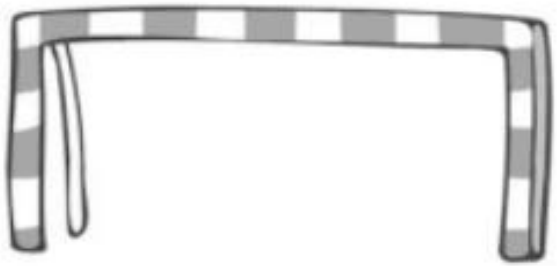

..... + ..... = .....

Nombre: _____ Fecha: _____

# Suma y dibuja el resultado en el ábaco

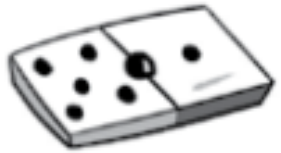

5 + 1 = ....

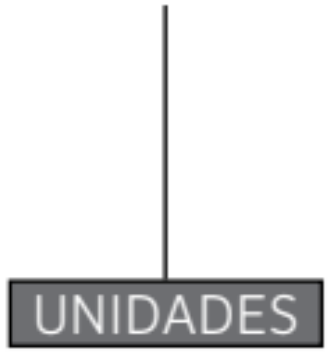


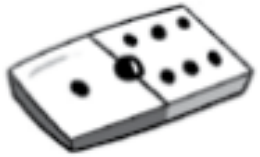

1 + 6 = ....

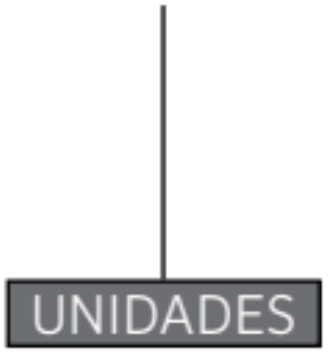


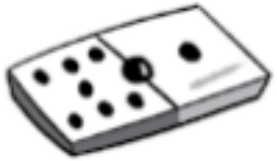

7 + 1 = ....

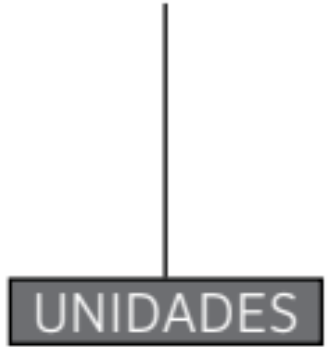


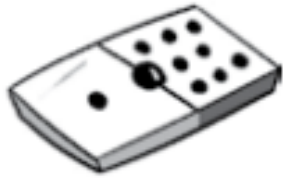

1 + 8 = ....

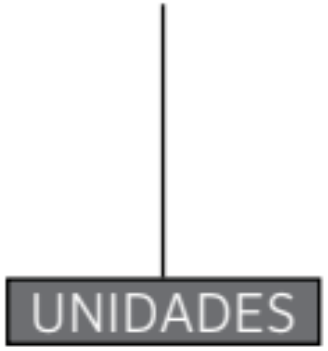

Nombre: _____ Fecha: _____

# Une

| | |
|---|---|
| 2 + 6 | 9 |
| 4 + 5 | 6 |
| 2 + 2 | 4 |
| 3 + 3 | 8 |

Nombre: _____ Fecha: _____

# Series numéricas

Nombre: _____ Fecha: _____

# Une los números del uno al 9

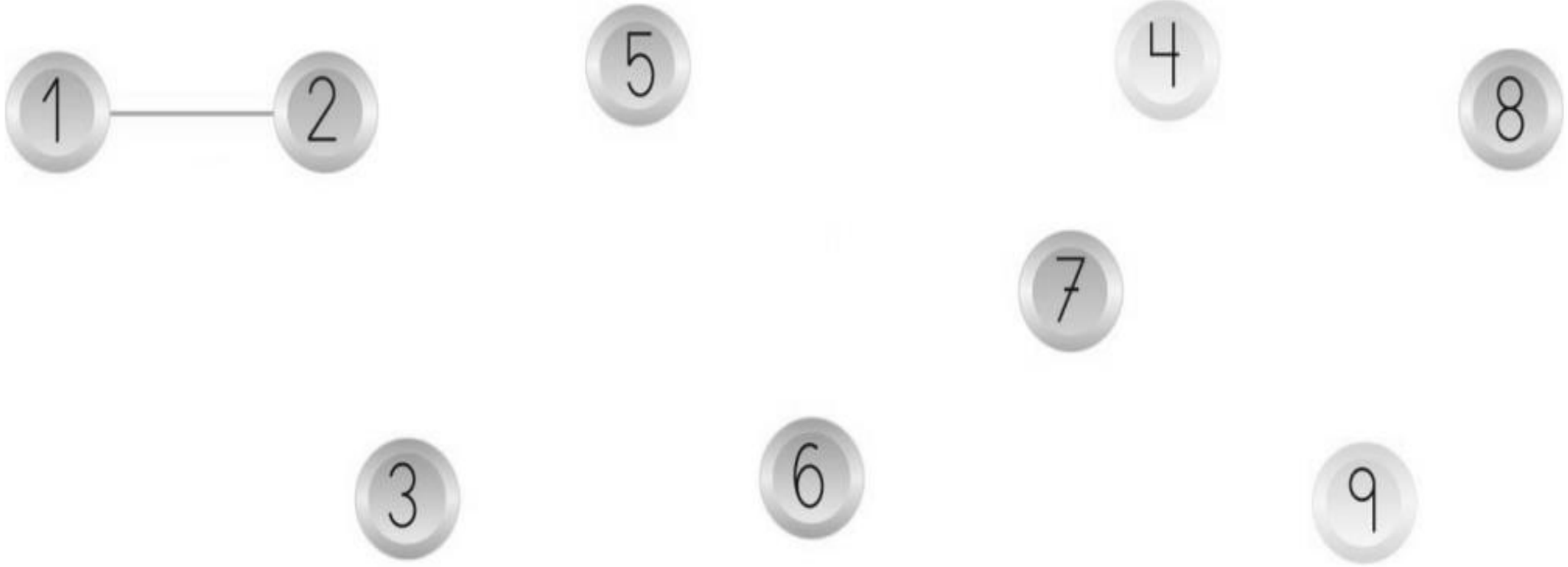

Nombre: _____ Fecha: _____

# Observa y completa las series

| | | | | | | | | | |
|---|---|---|---|---|---|---|---|---|---|
| 0 | 1 | | | 4 | | | | | 9 |
| 9 | 8 | | | 5 | | | | | 0 |

Nombre: _____ Fecha: _____

# Completa la serie dibujando puntitos

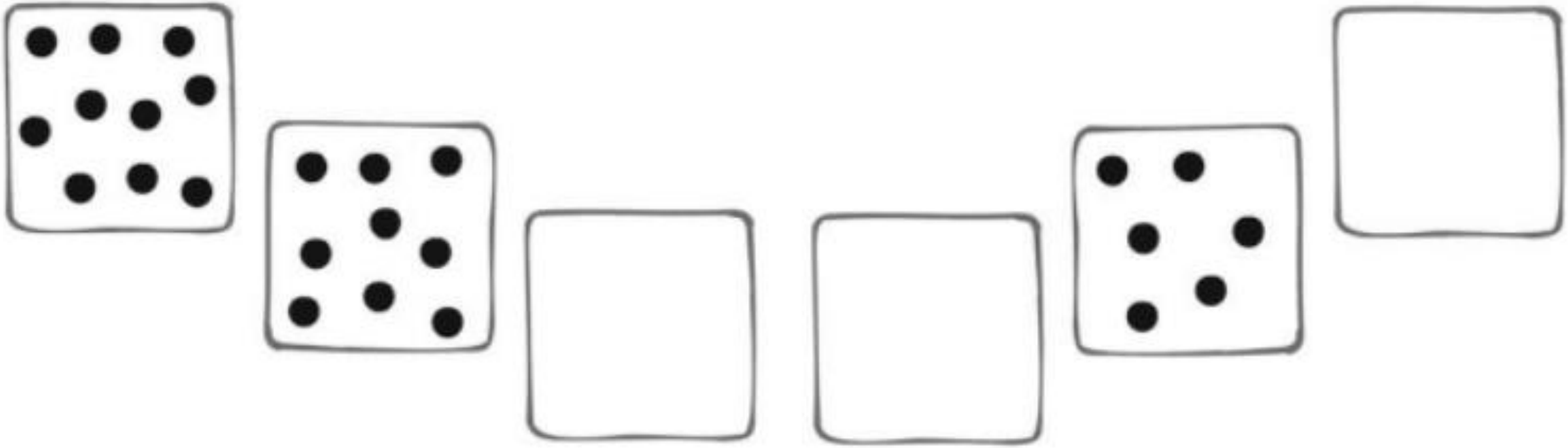

Nombre: _____ Fecha: _____

# Fíjate en el modelo y completa

| | | | | | |
|---|---|---|---|---|---|
| 4 | → | 5 | → | 6 | |
| 6 | → | | → | | |
| | → | | → | 3 | |
| 3 | → | | → | | |

| | | | | | |
|---|---|---|---|---|---|
| | → | 6 | → | | |
| | → | | → | 9 | |
| | → | 7 | → | | |
| | → | | → | 8 | |

Nombre: _____ Fecha: _____

# Rodea los triángulos y tacha los cuadrados

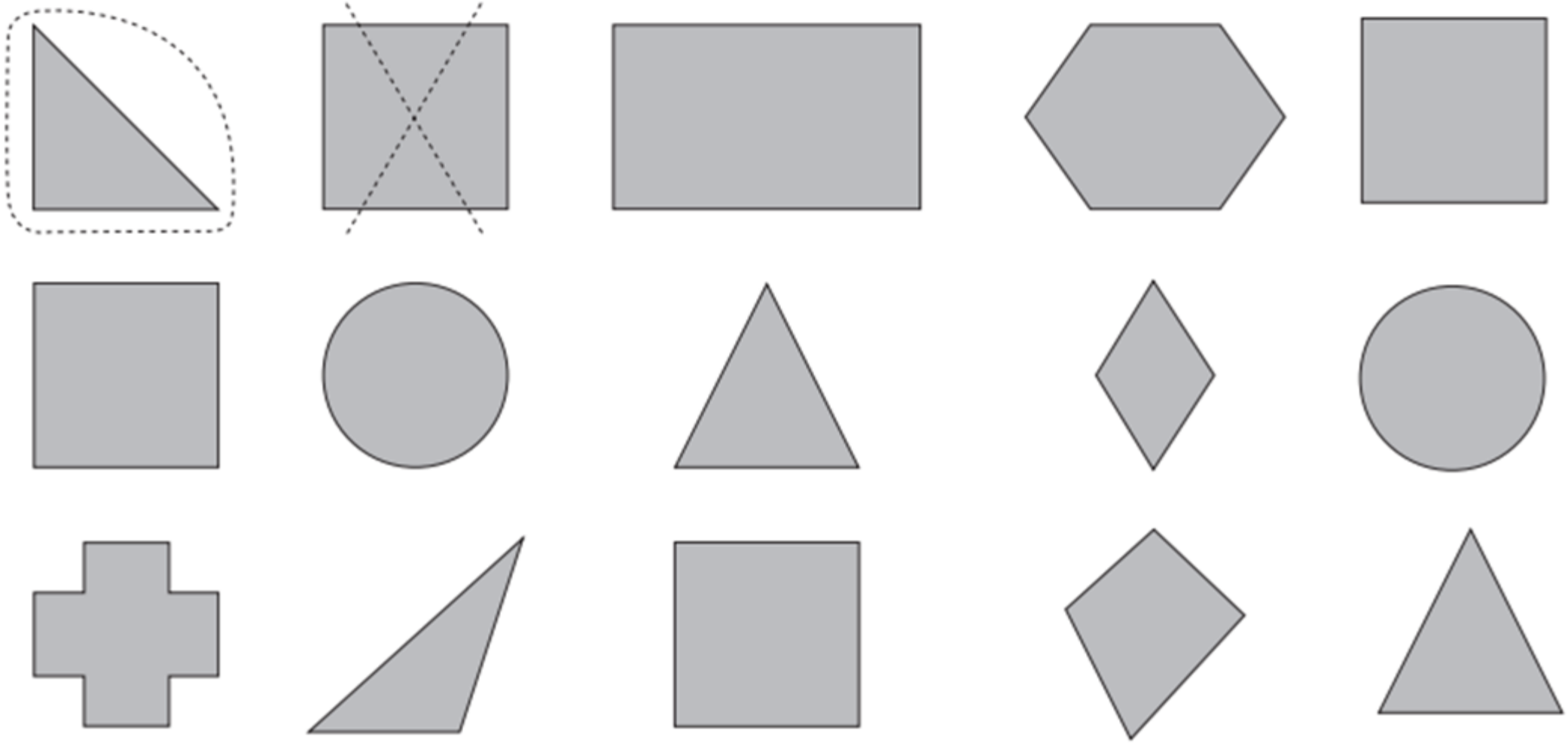

Nombre: _____ Fecha: _____

# Figuras geométricas

Nombre: _____ Fecha: _____

# Dibuja

5 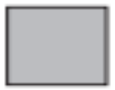

3 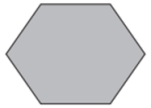

6 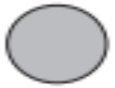

Nombre: _____ Fecha: _____

# Dibuja las figuras que se señalan

3 ○

2 △

5 □

Nombre: _____ Fecha: _____

# Conceptos básicos

Nombre: _____ Fecha: _____

# Señala el mas pequeño

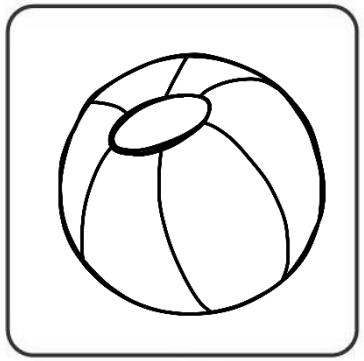

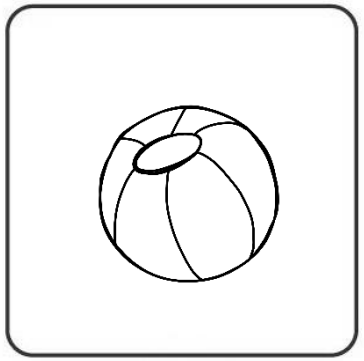

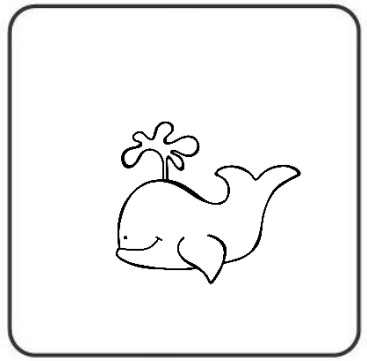

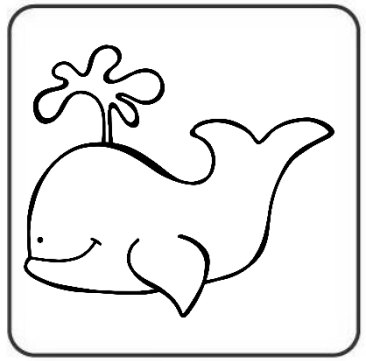

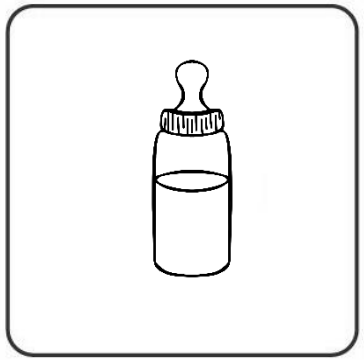

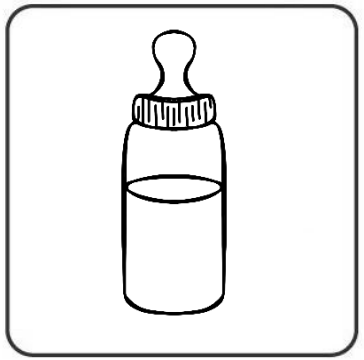

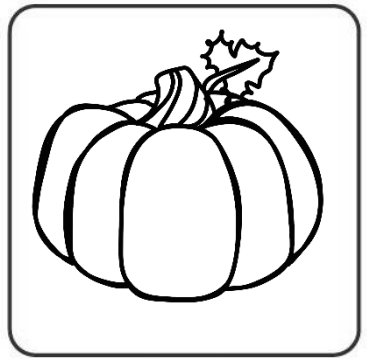

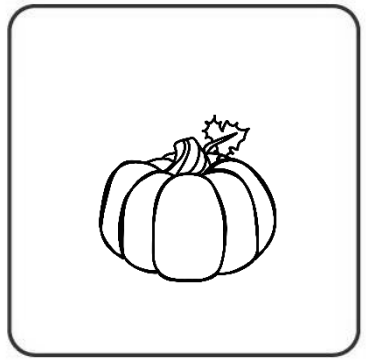

Nombre: _____ Fecha: _____

# Colorea el gusano que esta fuera

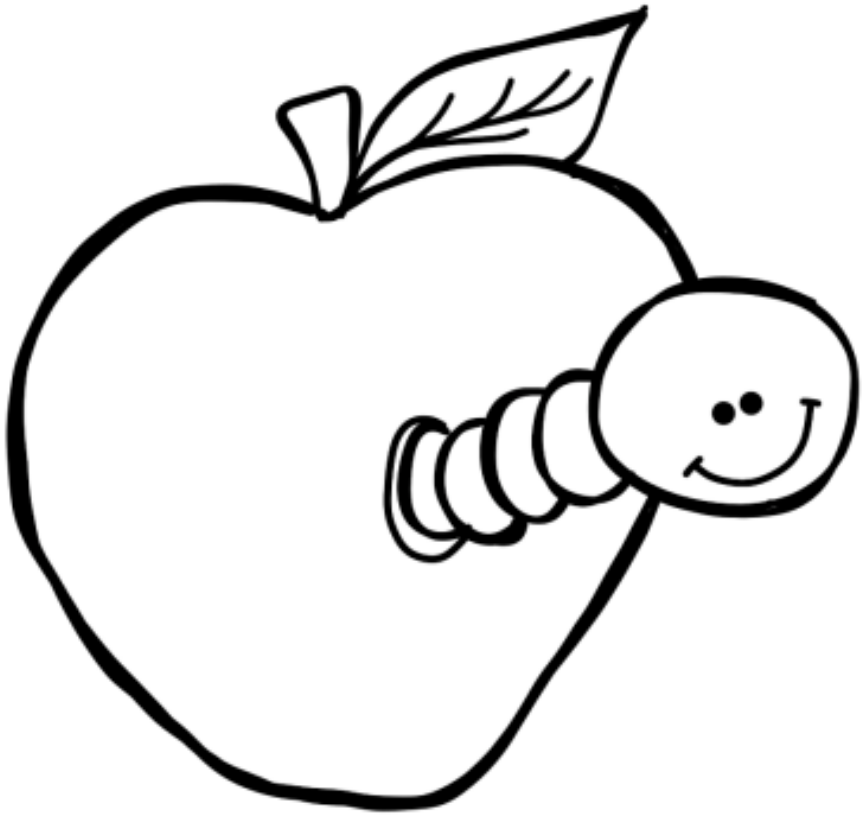

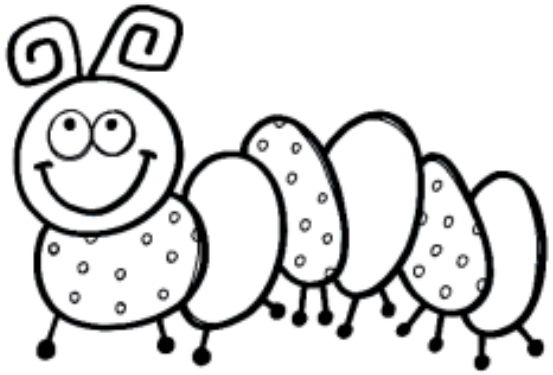

Nombre: _____ Fecha: _____

# Colorea el pajarito que esta sobre la mesa

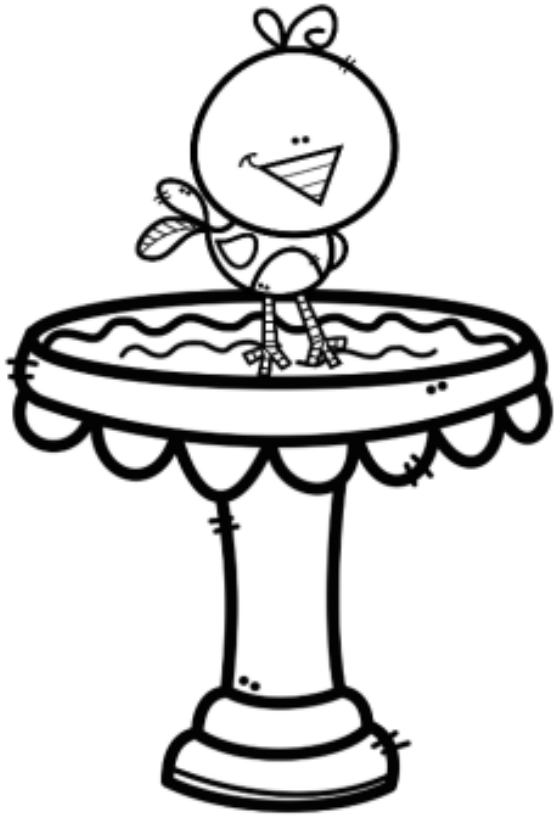

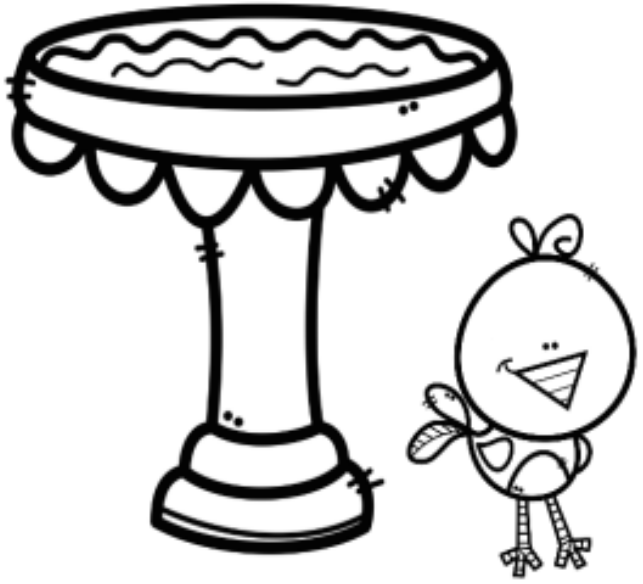

Nombre: _____ Fecha: _____

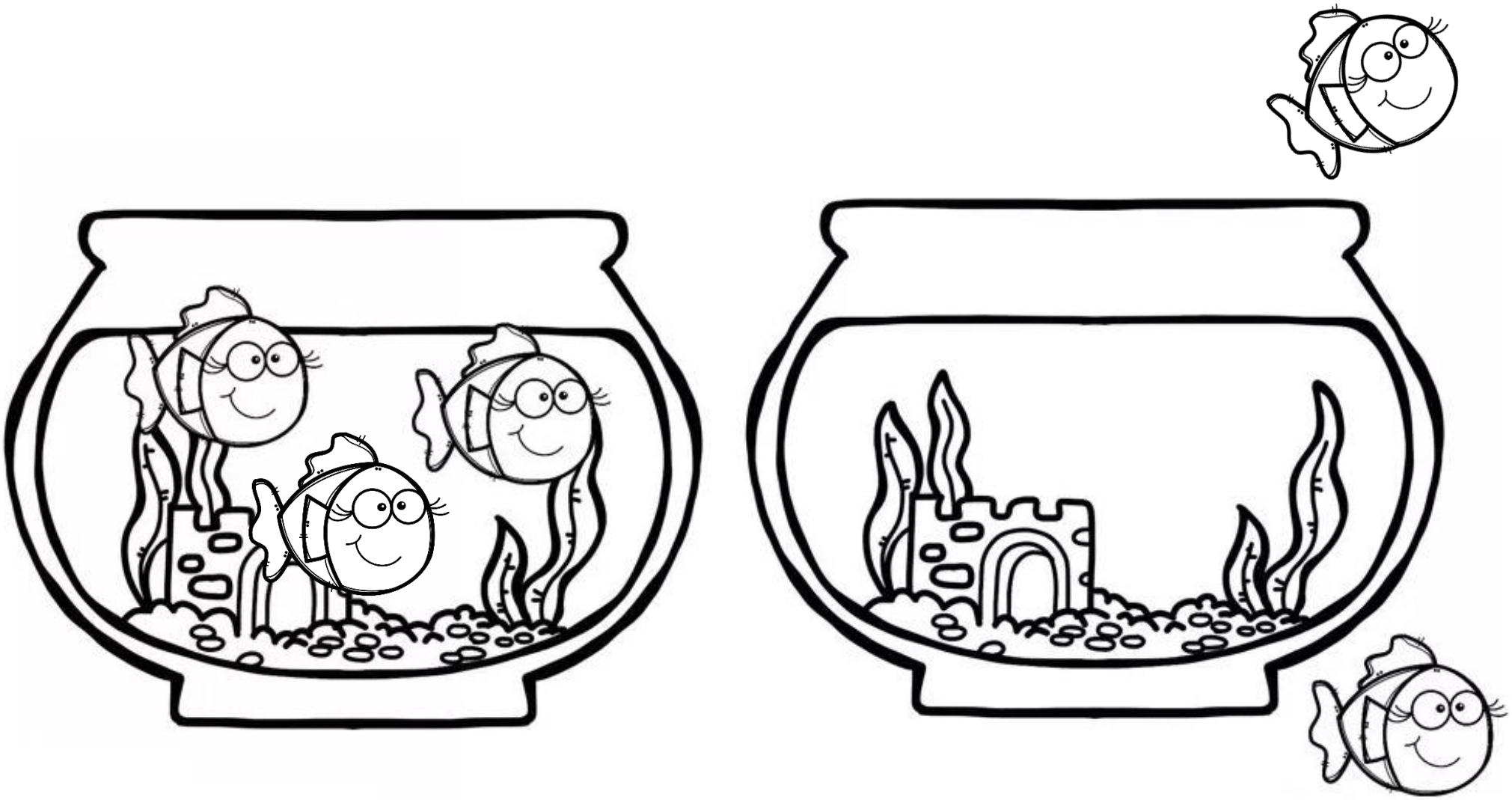

Colorea de rojo los peces que están dentro de la pecera.