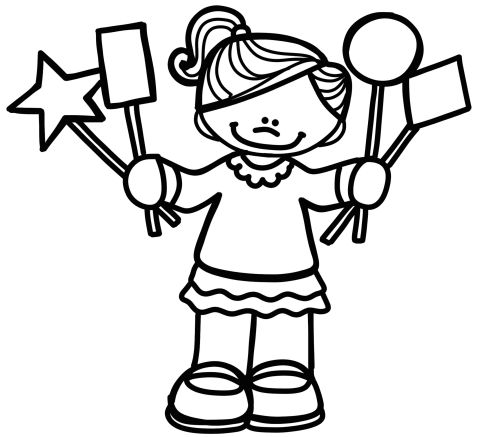

Figuras geométricas incompletas

María Olivares para Orientación Andújar

Marca cual es la forma geométrica que aparece incompleta a la derecha y complétala

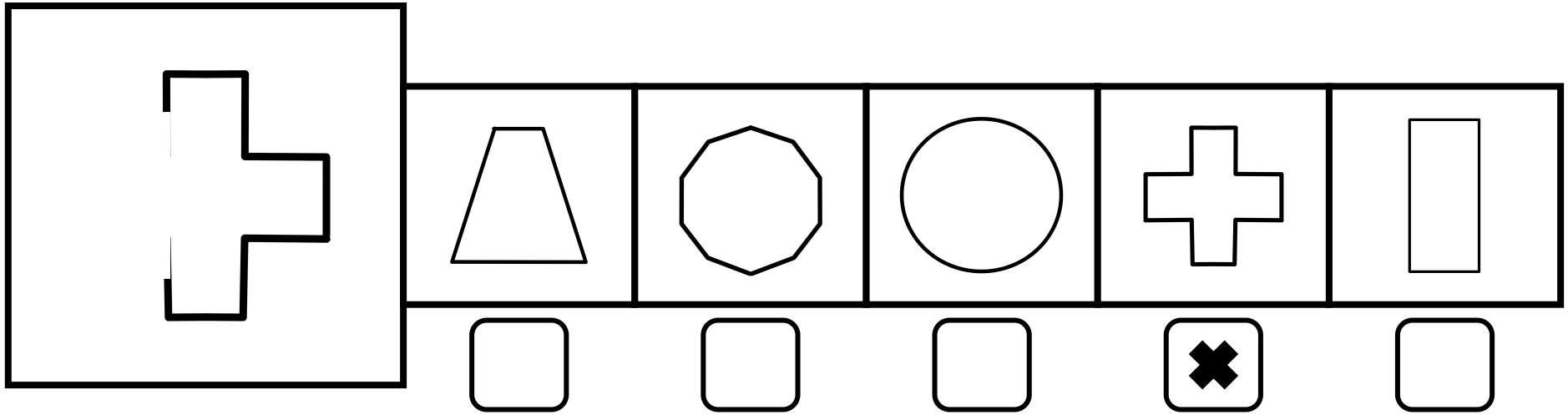

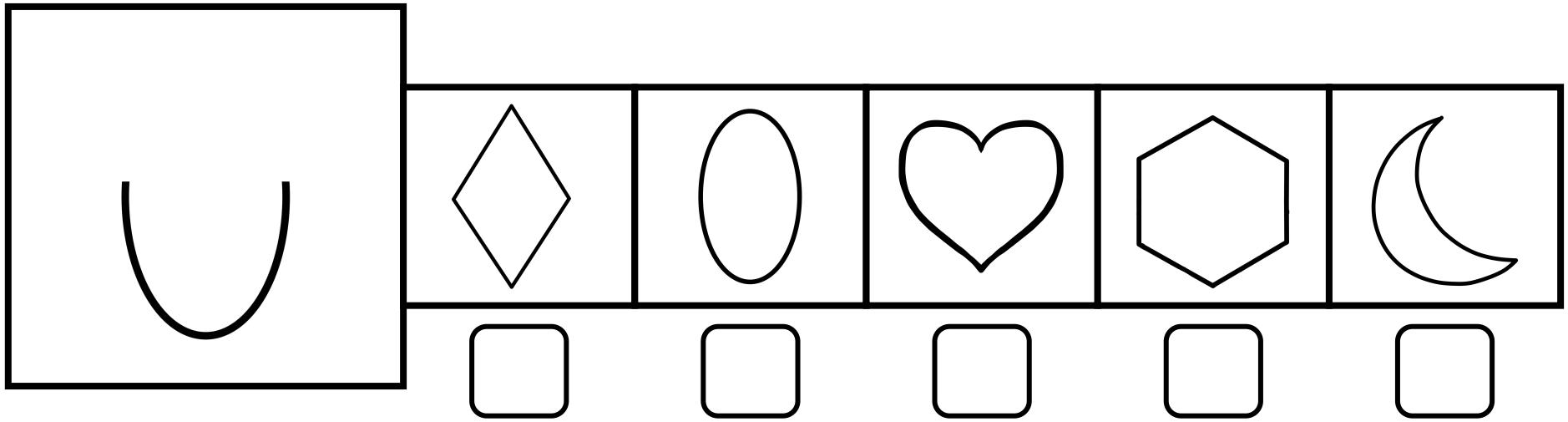

Orientación Andújar

Marca cual es la forma geométrica que aparece incompleta a la derecha y complétala

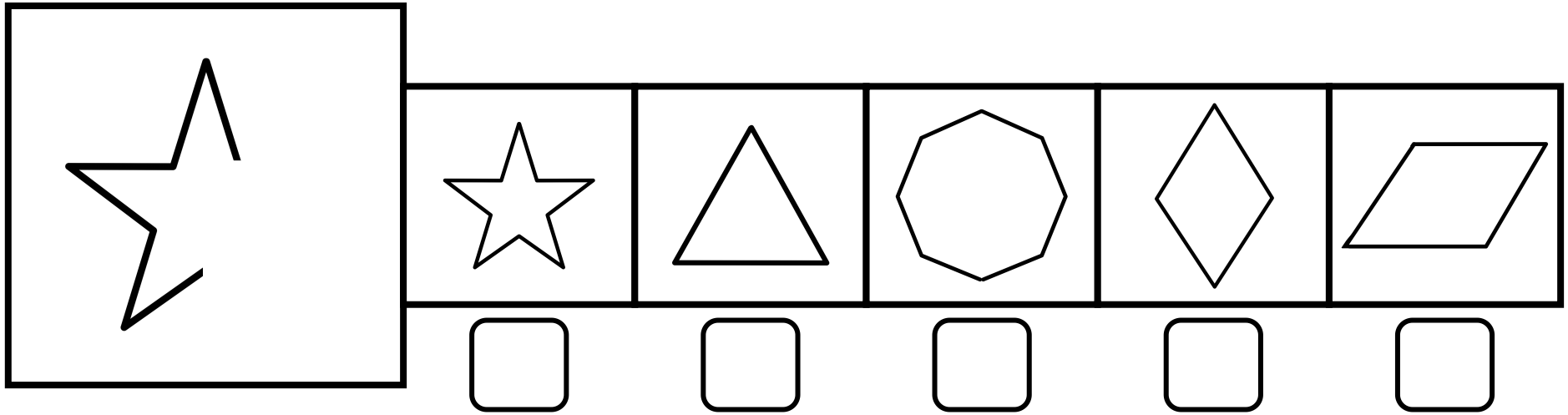

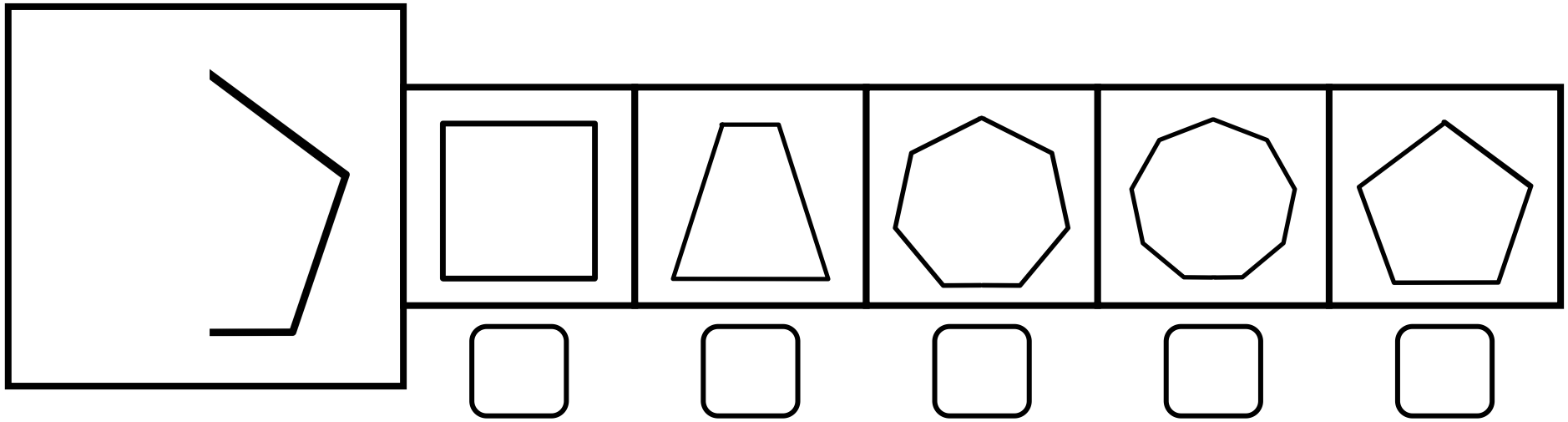

Orientación Andújar

Marca cual es la forma geométrica que aparece incompleta a la derecha y complétala

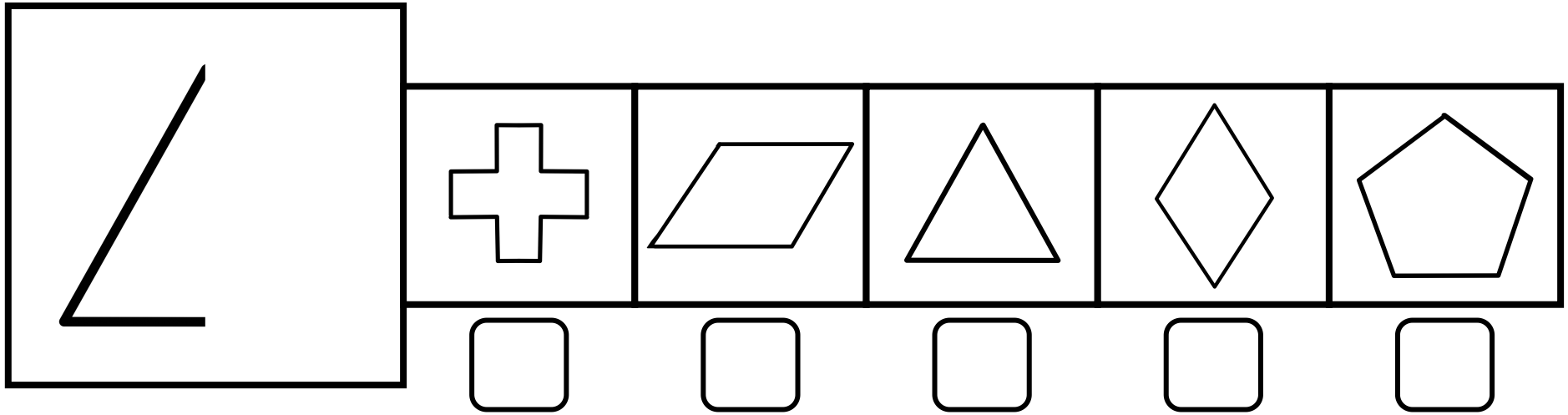

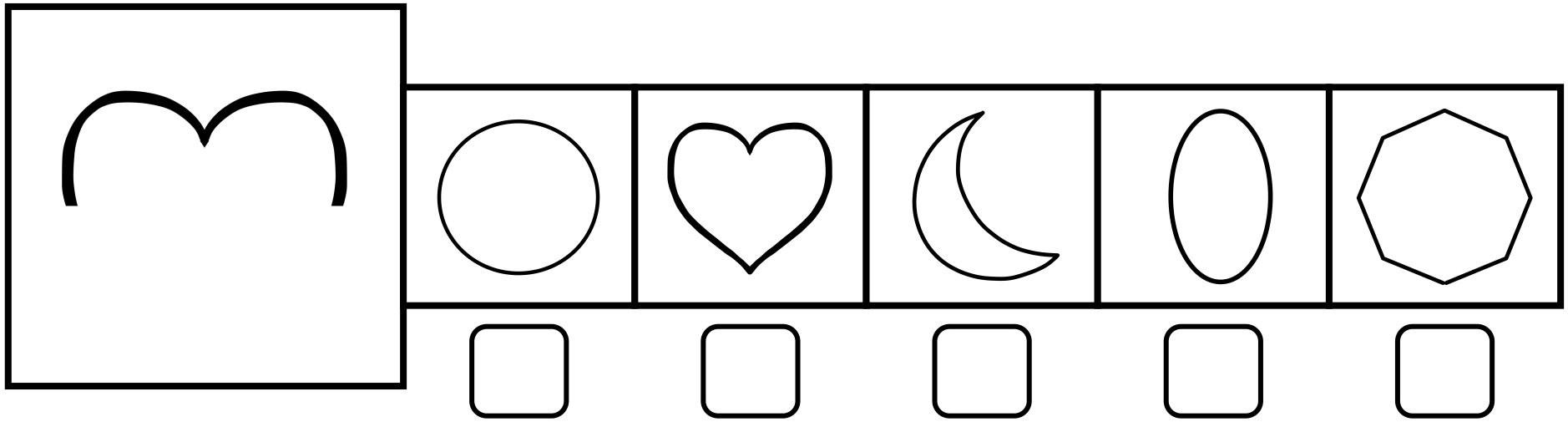

Orientación Andújar

Marca cual es la forma geométrica que aparece incompleta a la derecha y complétala

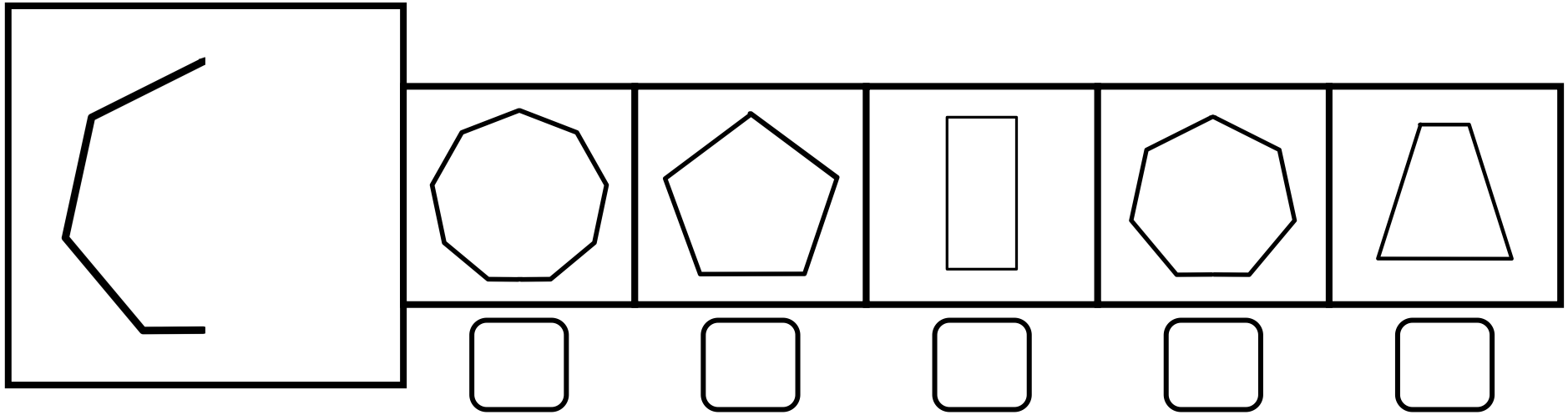

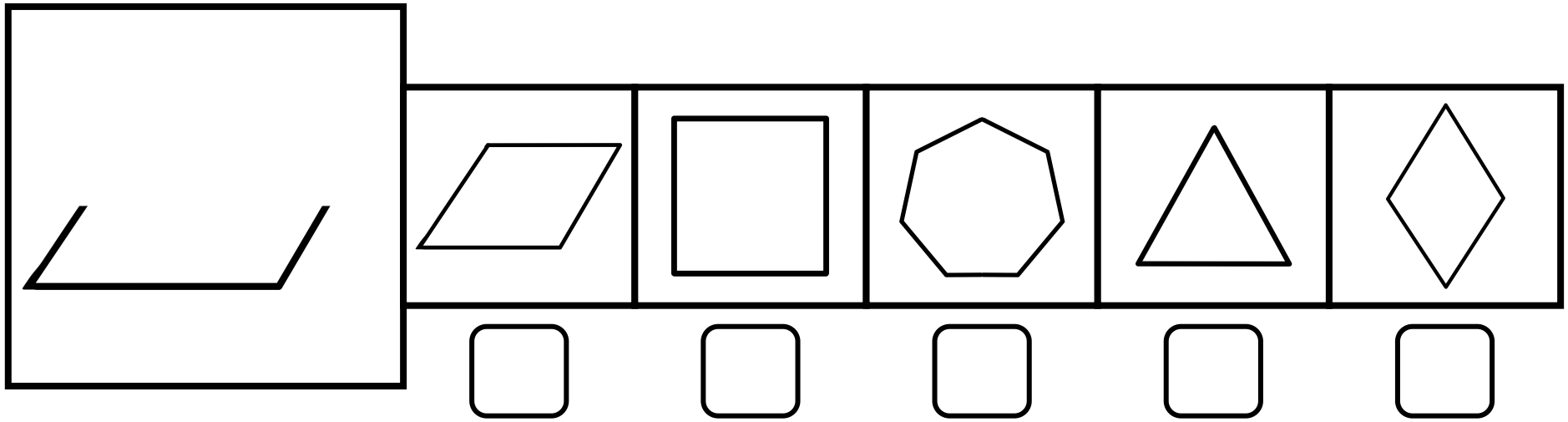

Orientación Andújar

Marca cual es la forma geométrica que aparece incompleta a la derecha y complétala

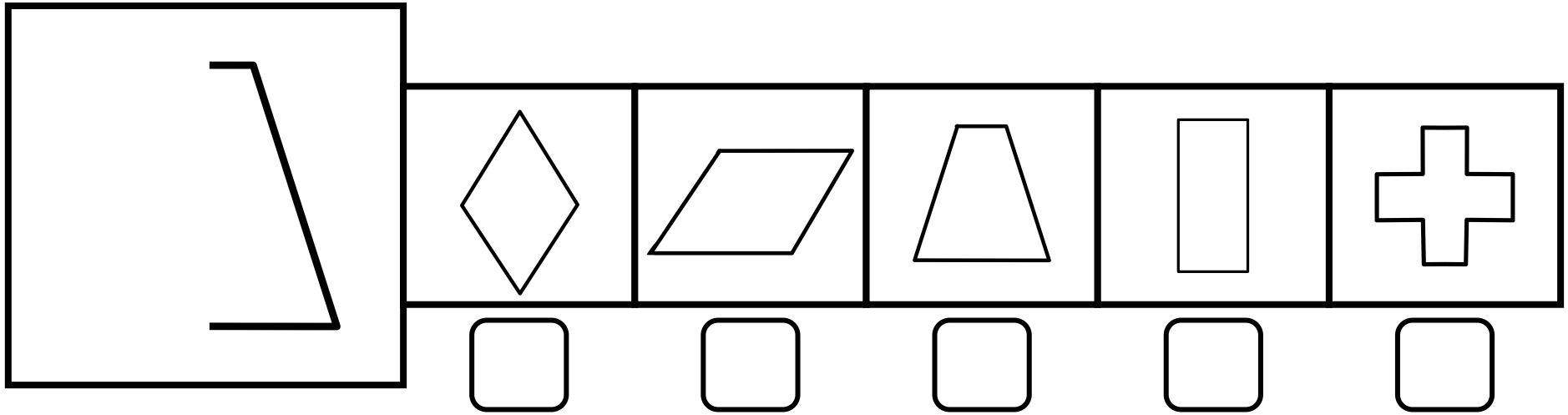

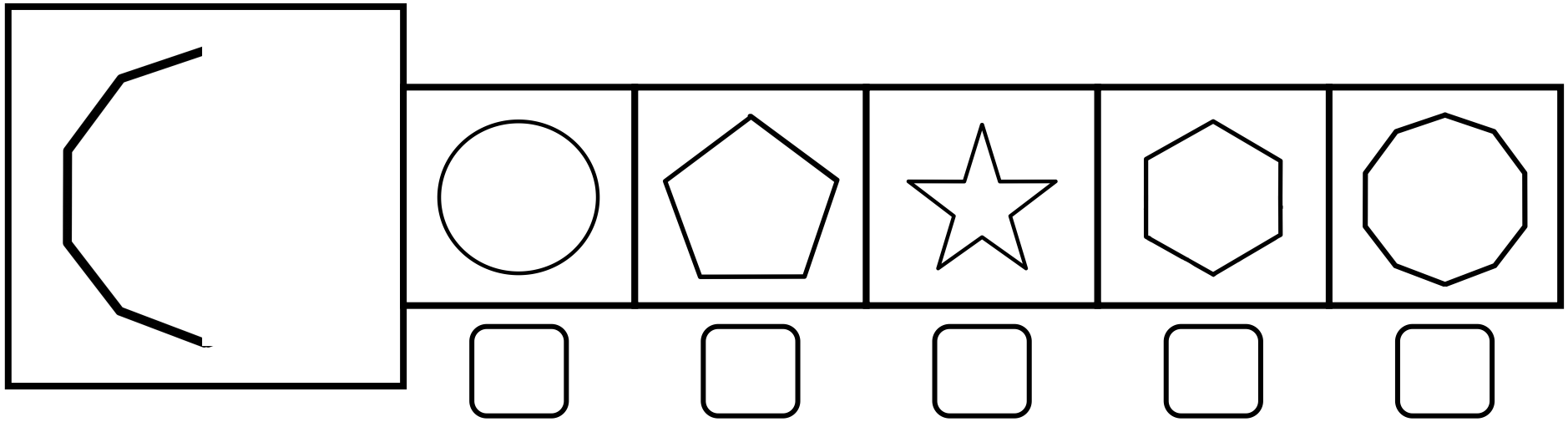

Orientación Andújar

Marca cual es la forma geométrica que aparece incompleta a la derecha y complétala

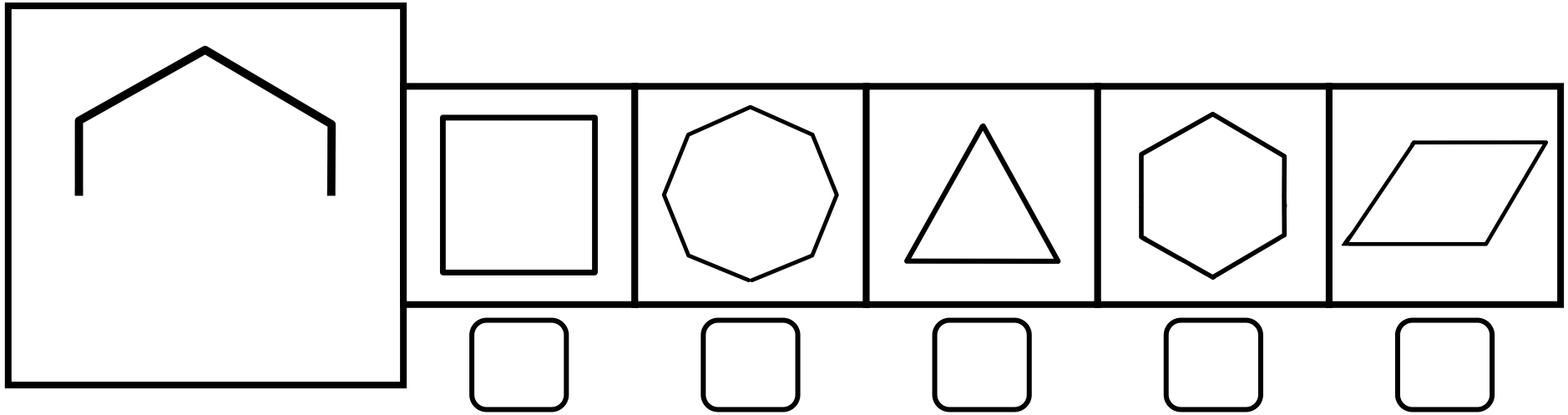

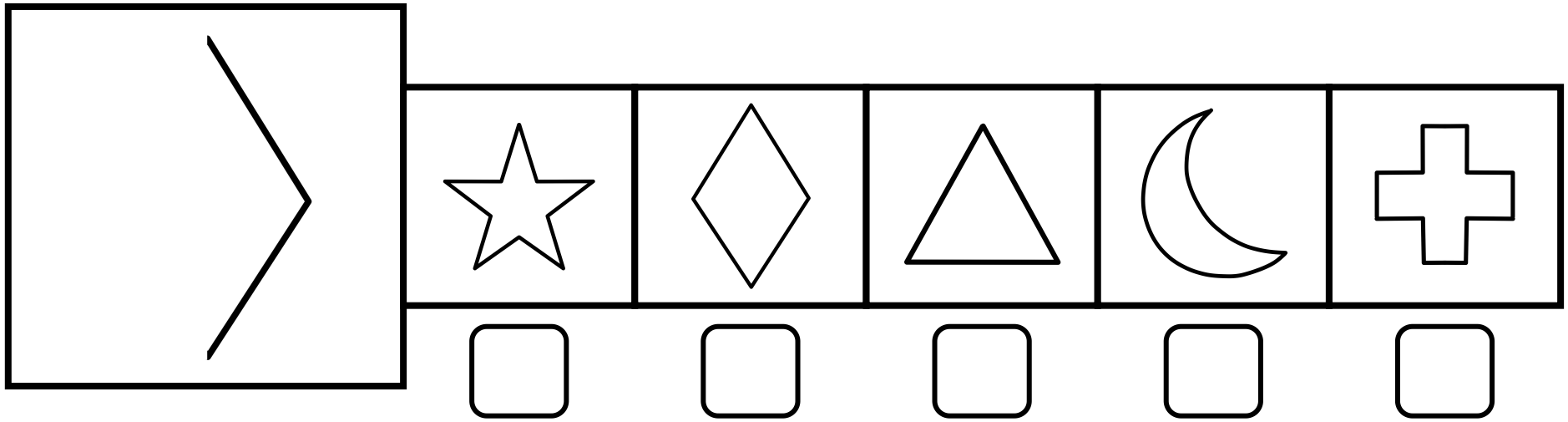

Orientación Andújar