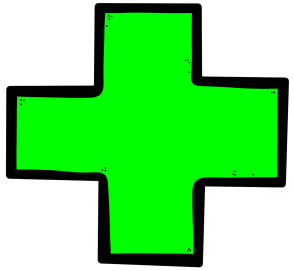

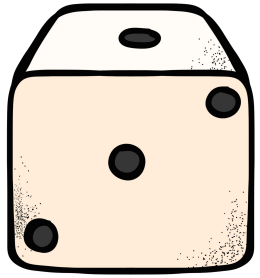

Cálculo mental con dados:

Dibuja la cara de los dados, cuya suma dan como resultado el número del recuadro.

María Olivares para Orientación Andújar

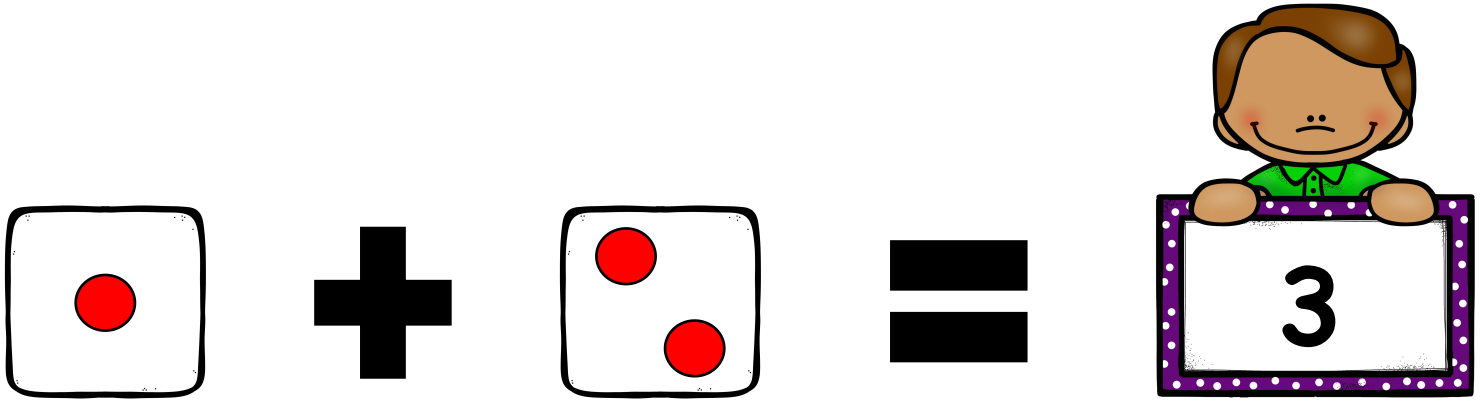

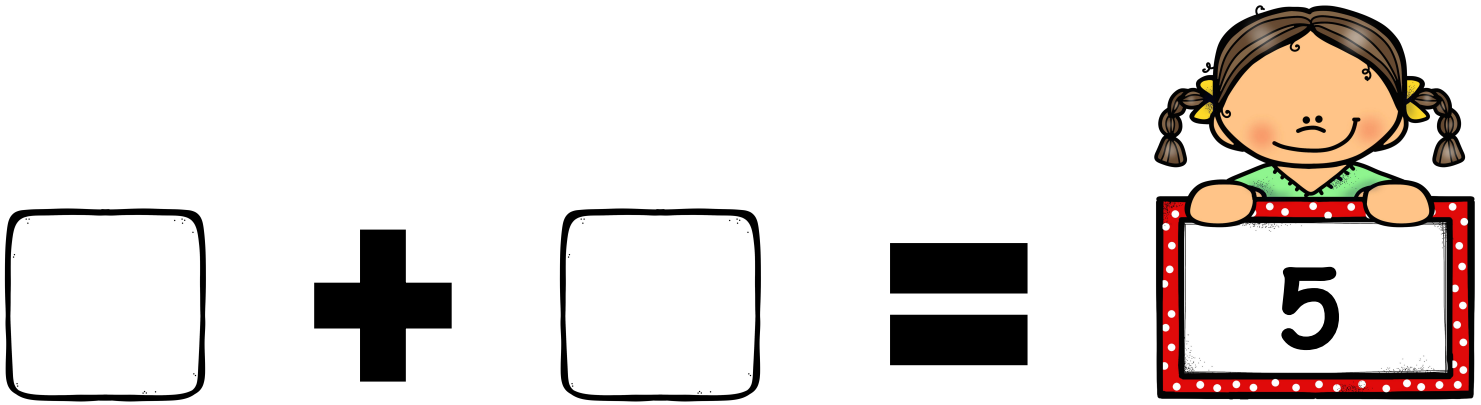

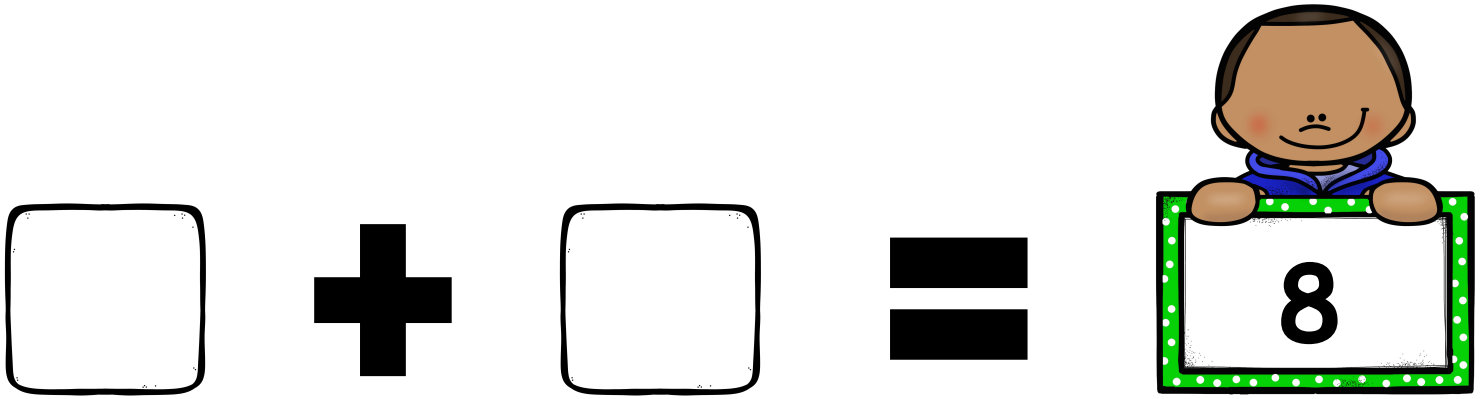

Orientación Andújar

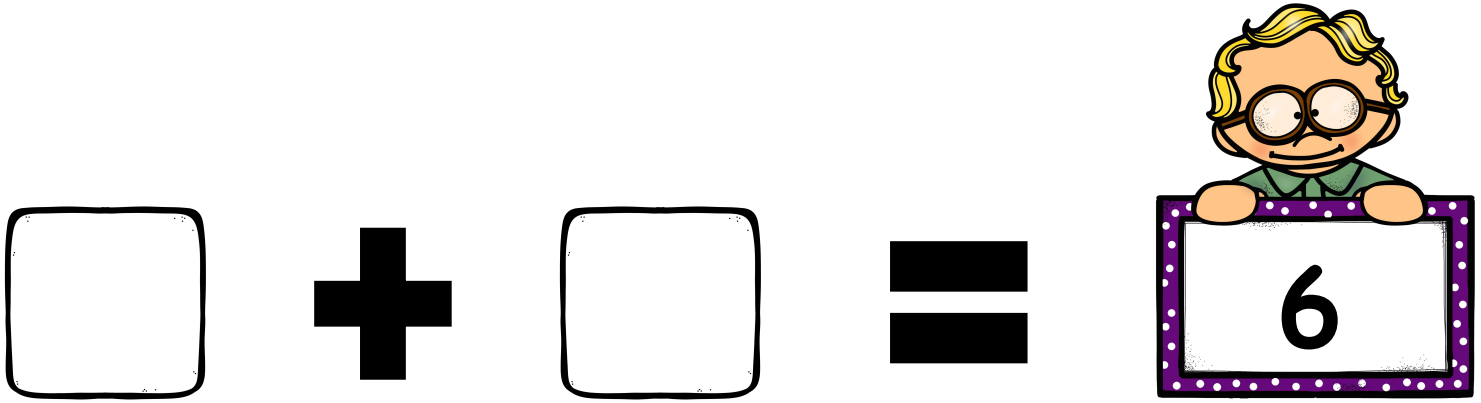

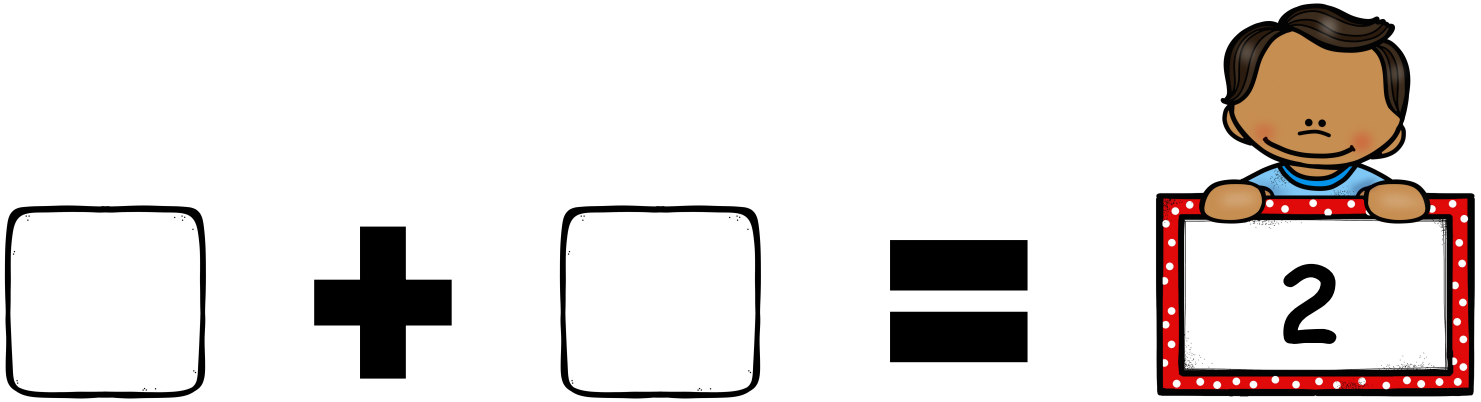

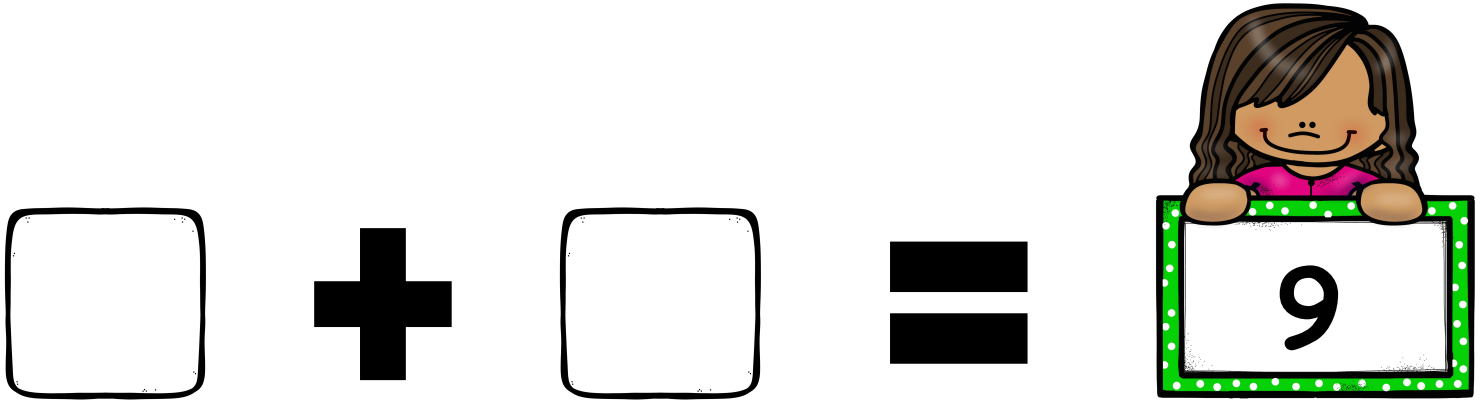

Orientación Andújar

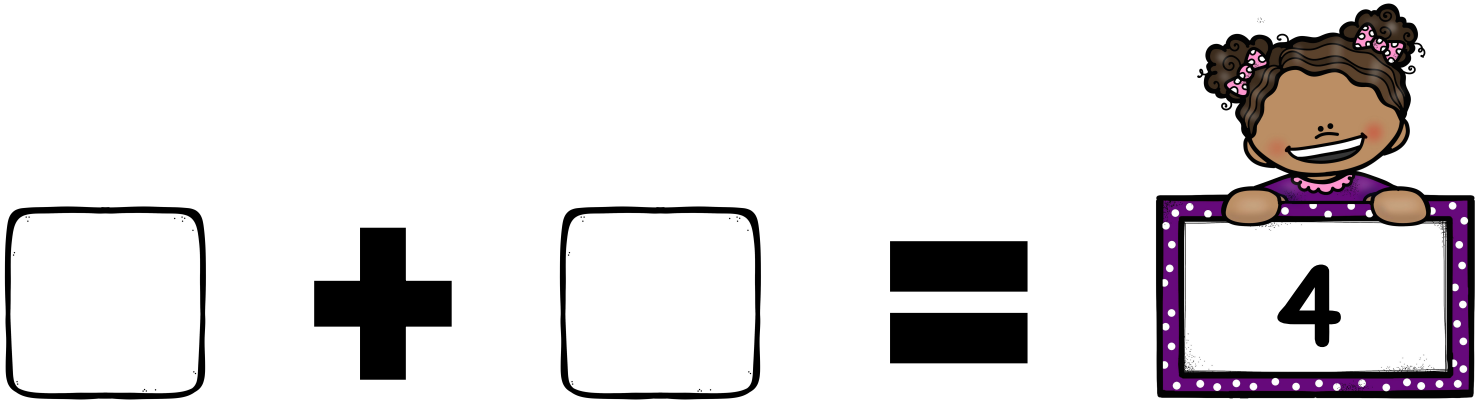

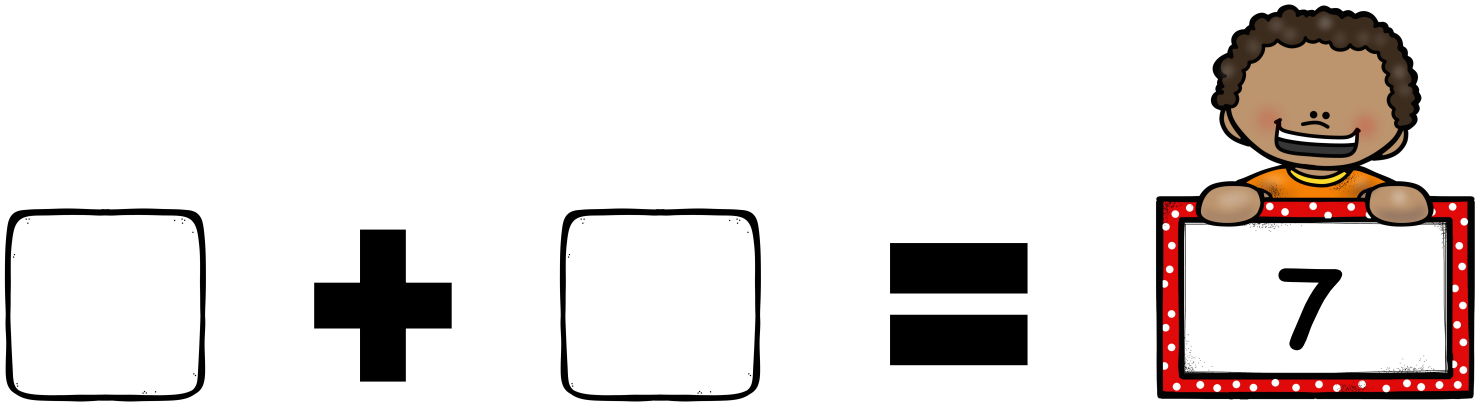

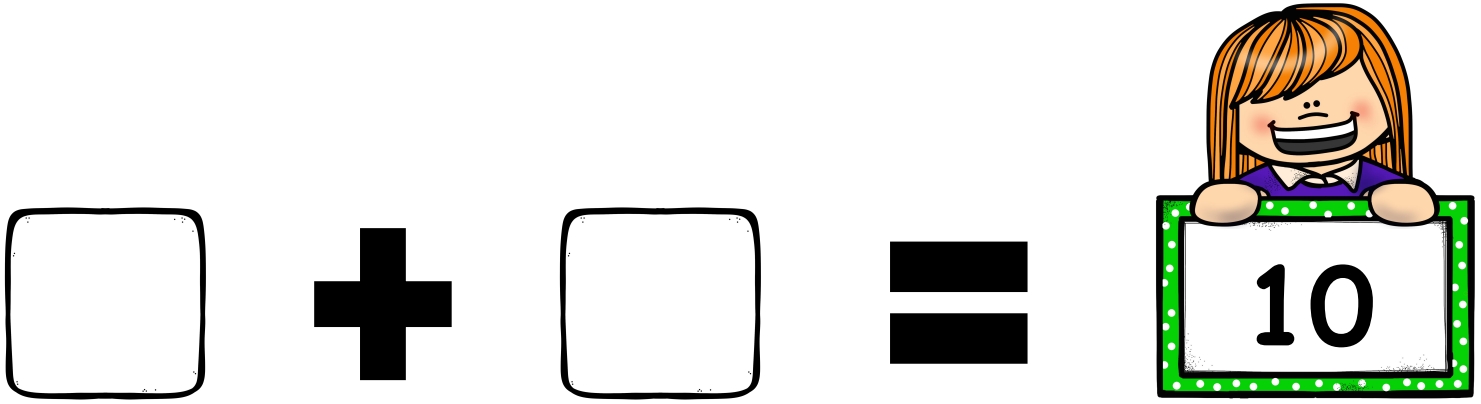

Orientación Andújar

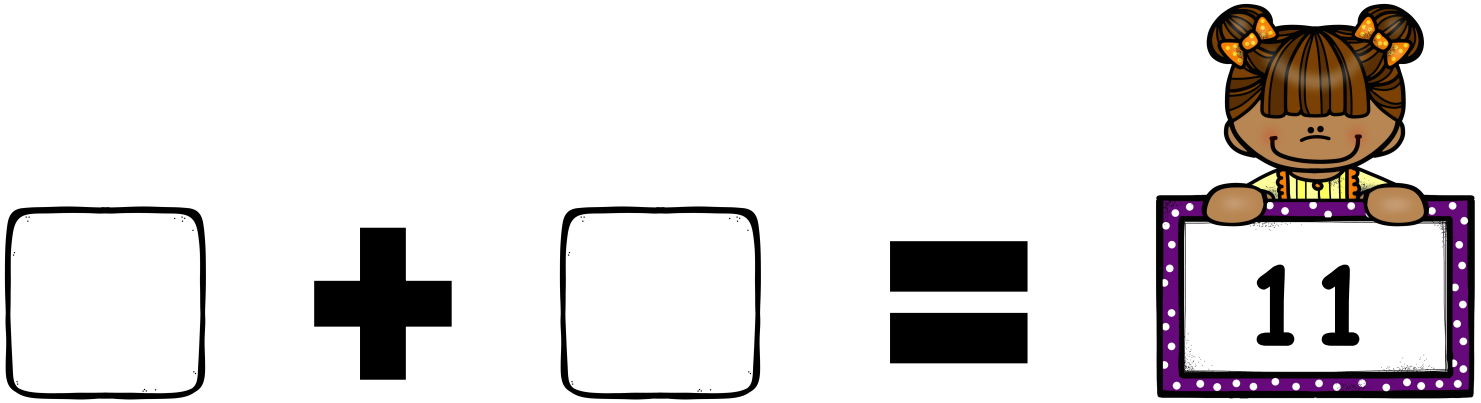

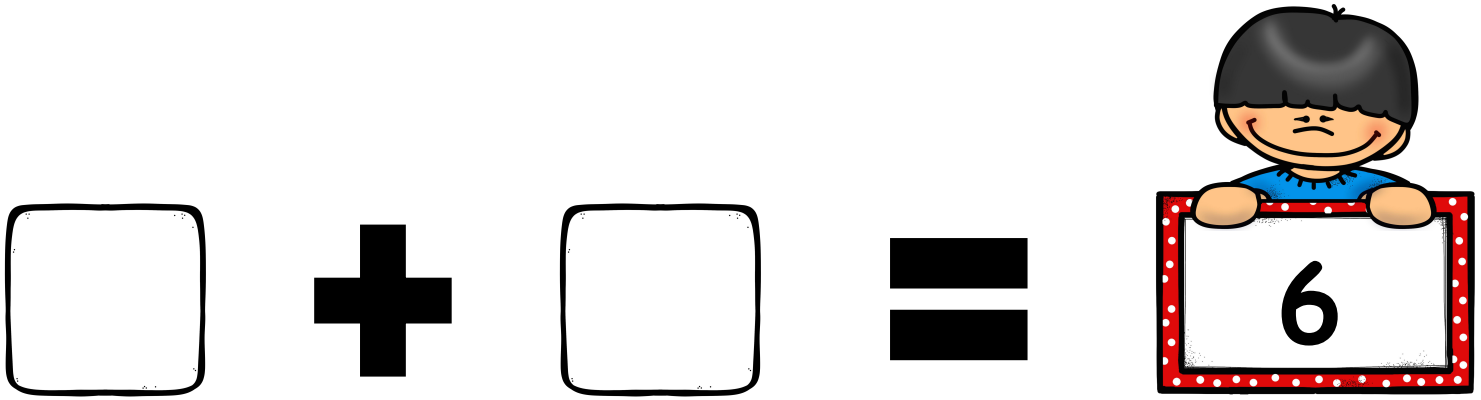

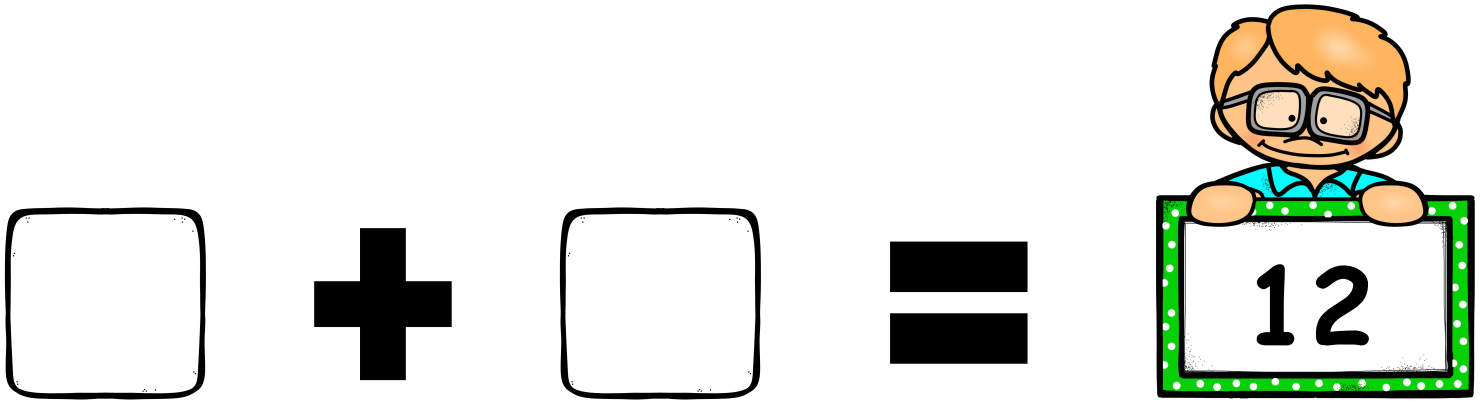

Orientación Andújar

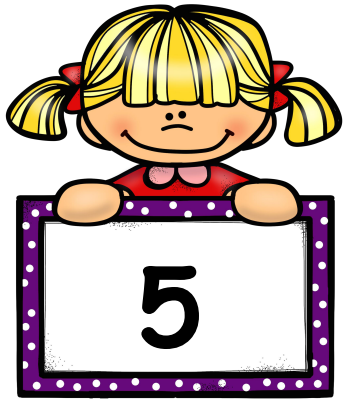

□ + □ =

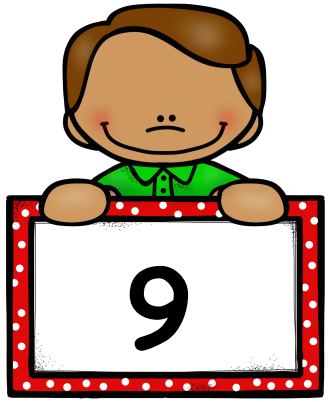

□ + □ =

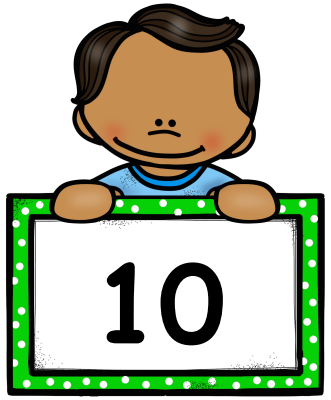

□ + □ =

Orientación Andújar