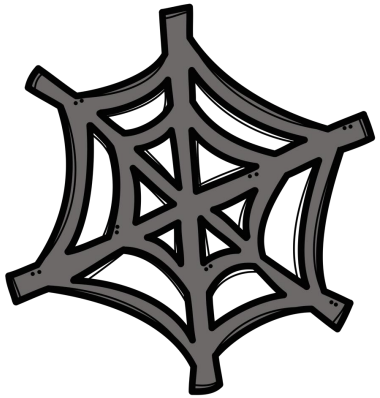

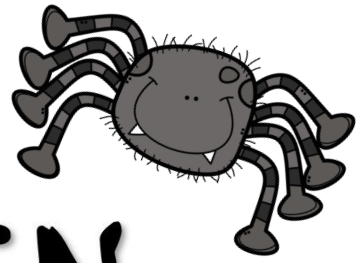

# SUMAS HALLOWEEN

María Olivares para Orientación Andújar

# Dibuja las arañas necesarias para representar la suma:

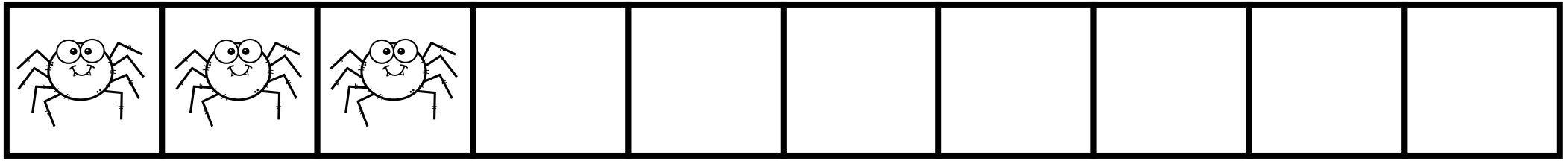

$$3 + \square = 5$$

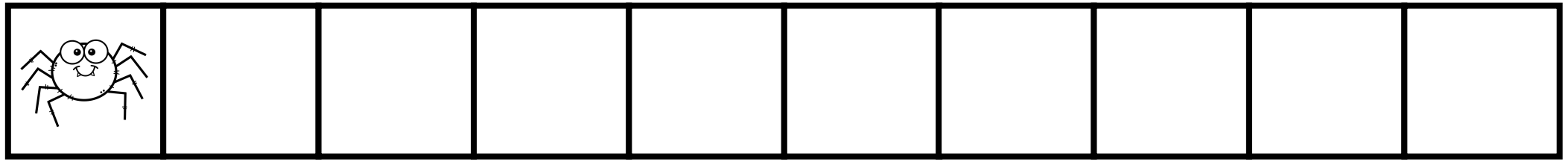

$$1 + \square = 4$$

Orientación Andújar

# Dibuja las arañas necesarias para representar la suma:

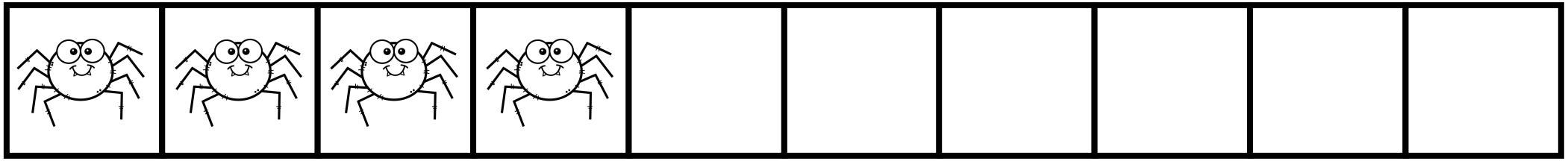

$$4 + \square = 7$$

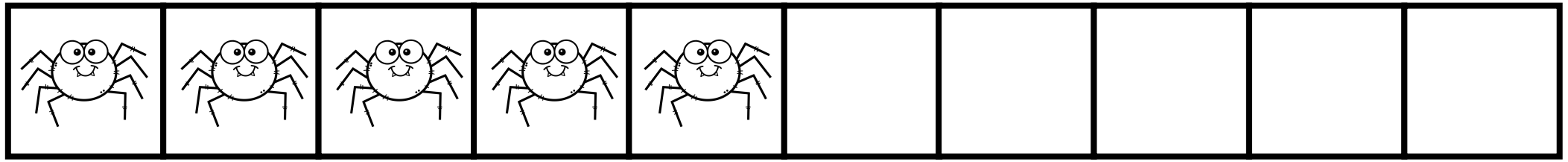

$$5 + \square = 10$$

Orientación Andújar

# Dibuja las arañas necesarias para representar la suma:

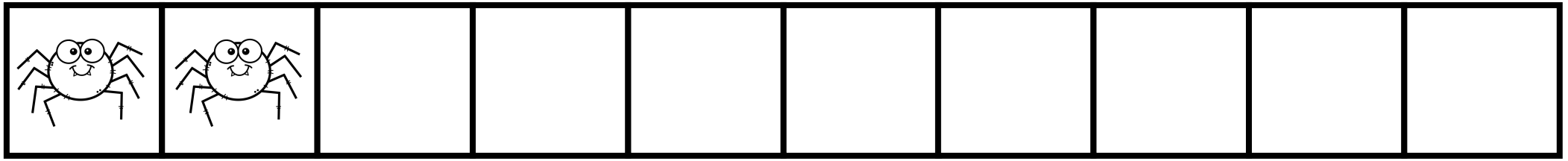

$$2 + \square = 8$$

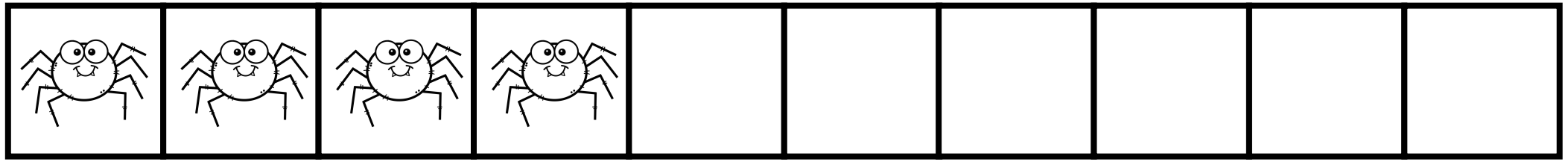

$$4 + \square = 10$$

Orientación Andújar

# Dibuja las arañas necesarias para representar la suma:

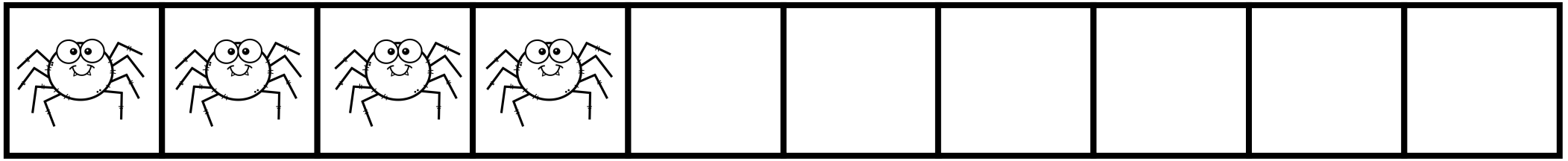

$$4 + \square = 6$$

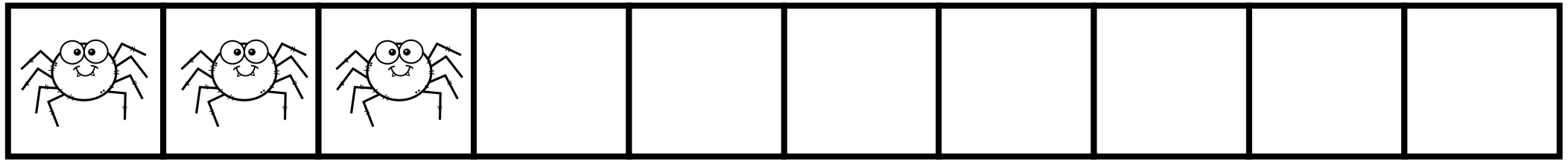

$$3 + \square = 8$$

Orientación Andújar

# Dibuja las arañas necesarias para representar la suma:

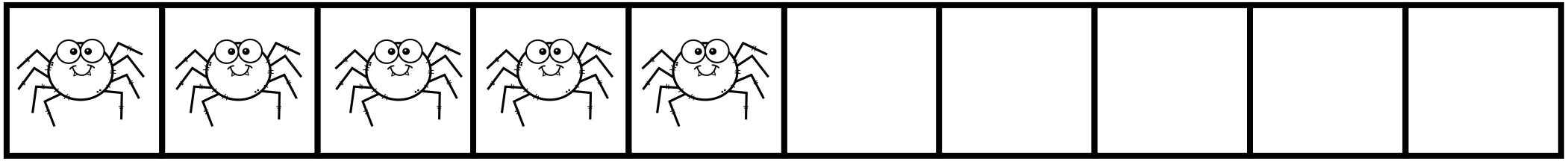

$$5 + \square = 9$$

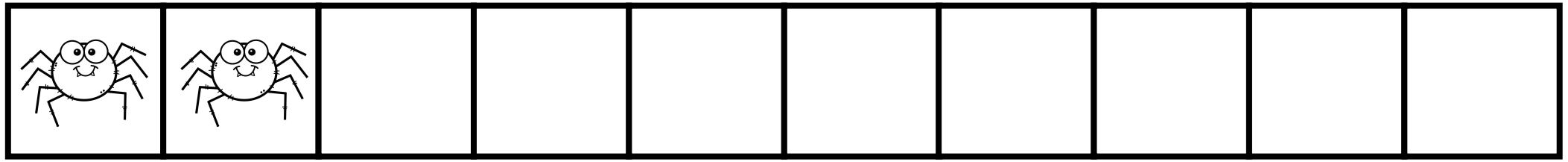

$$2 + \square = 7$$

Orientación Andújar

# Dibuja las arañas necesarias para representar la suma:

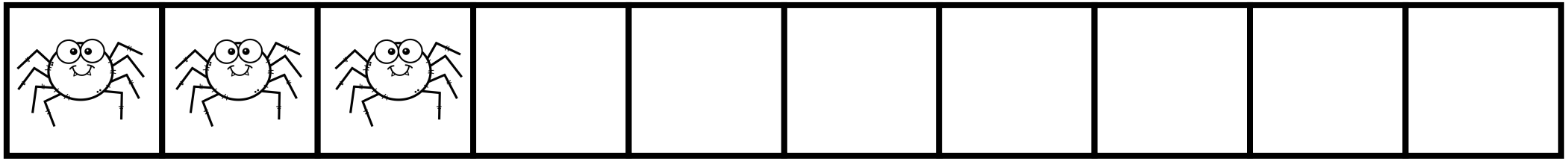

$$3 + \square = 10$$

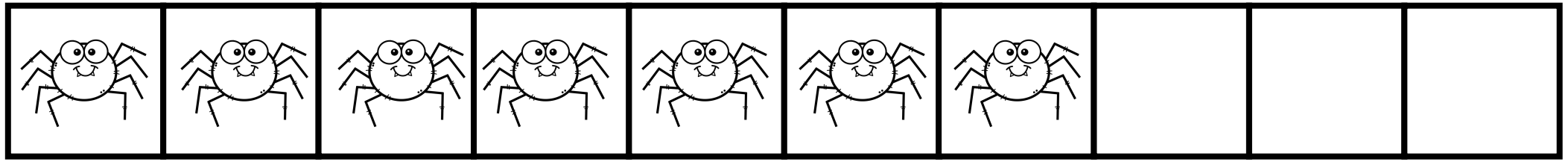

$$7 + \square = 9$$

Orientación Andújar

# Dibuja las arañas necesarias para representar la suma:

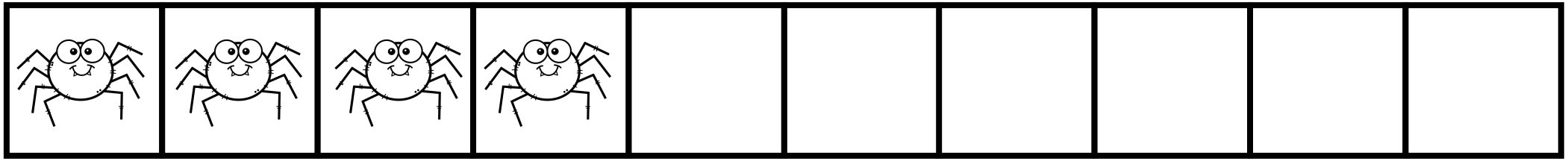

$$4 + \square = 8$$

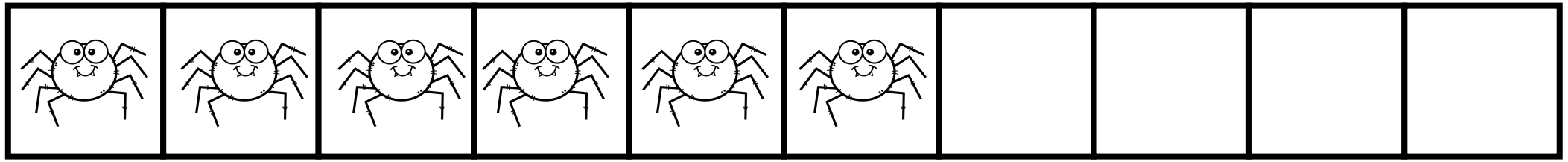

$$6 + \square = 9$$

Orientación Andújar

# Dibuja las arañas necesarias para representar la suma:

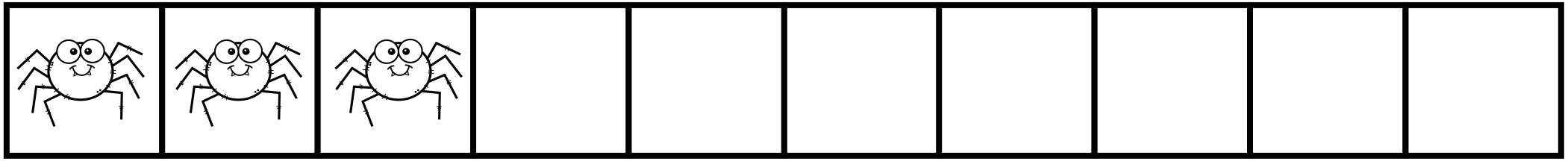

$$3 + \square = 6$$

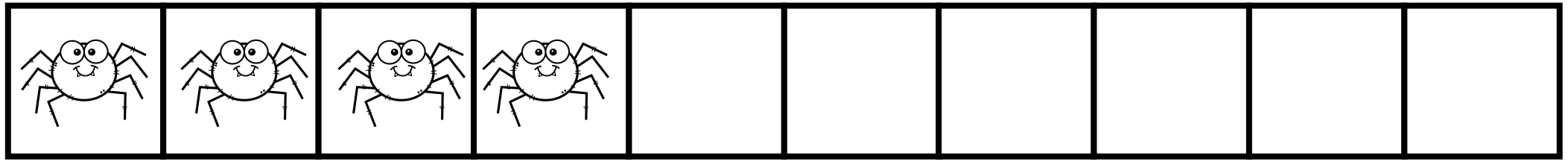

$$4 + \square = 5$$

Orientación Andújar

# Dibuja las arañas necesarias para representar la suma:

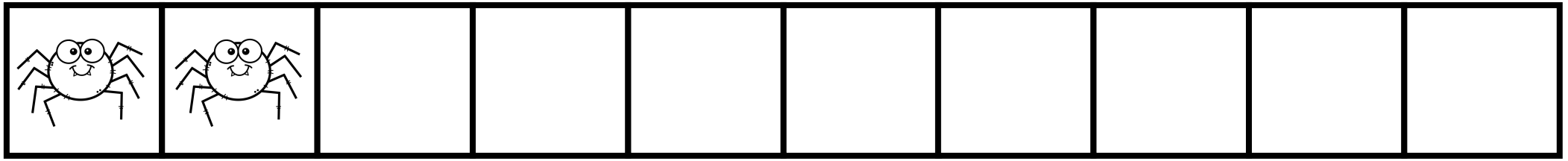

$$2 + \square = 10$$

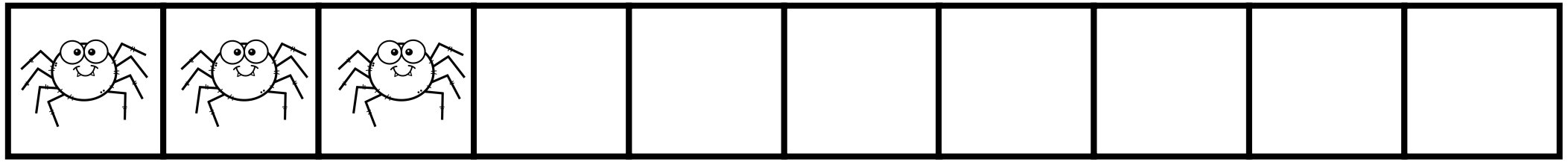

$$3 + \square = 9$$

Orientación Andújar