Escribe el número correspondiente:

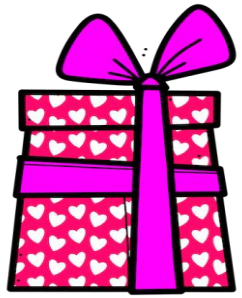

1

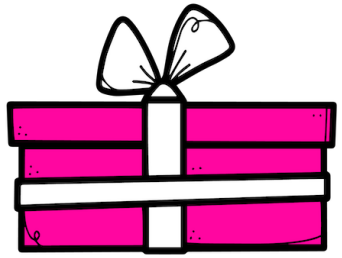

2

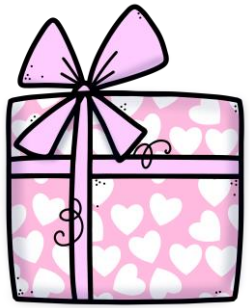

3

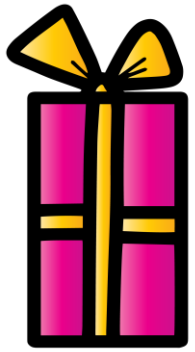

4

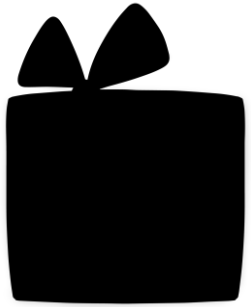

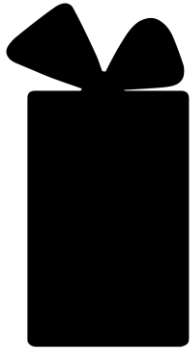

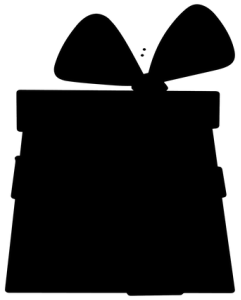

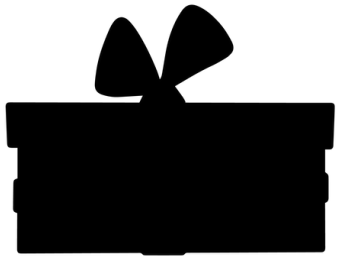

Escribe el número correspondiente:

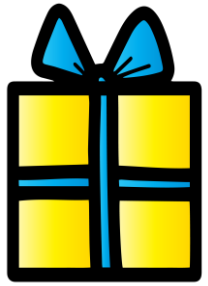

1

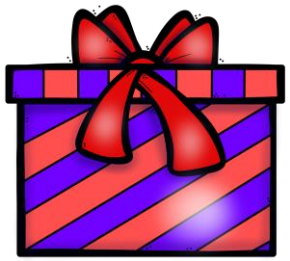

2

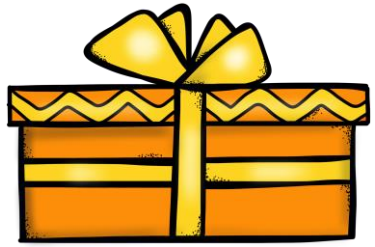

3

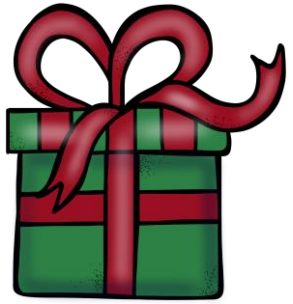

4

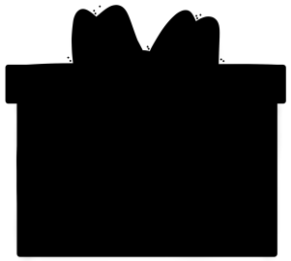

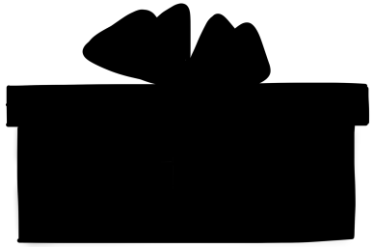

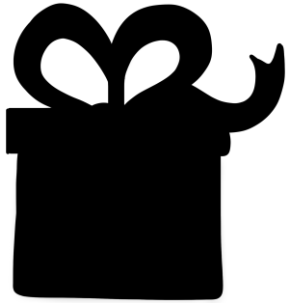

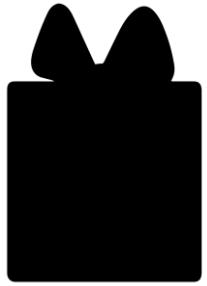

Escribe el número correspondiente:

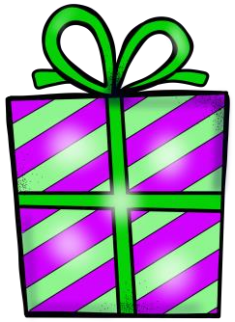

1

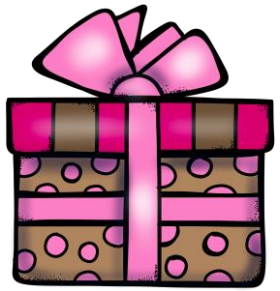

2

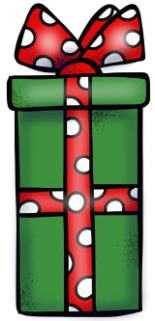

3

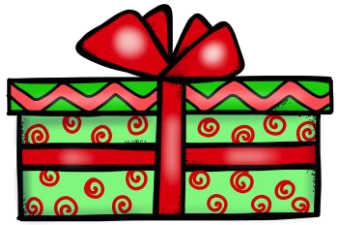

4

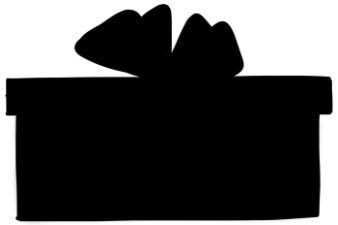

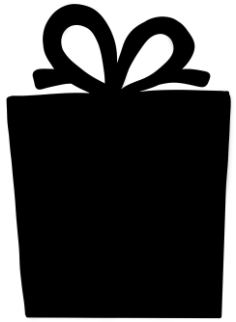

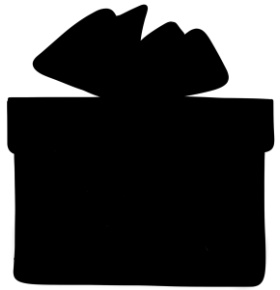

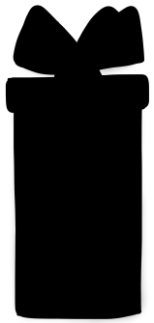

Escribe el número correspondiente:

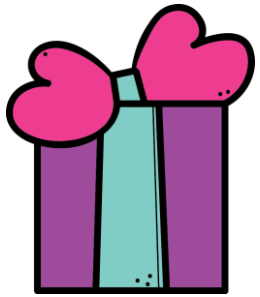

1

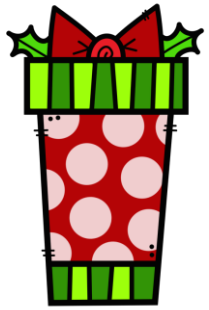

2

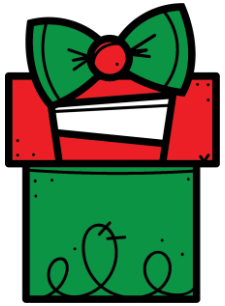

3

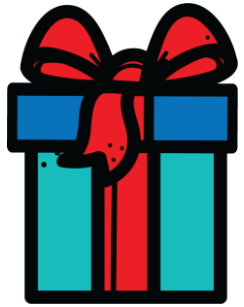

4

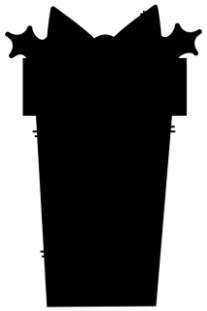

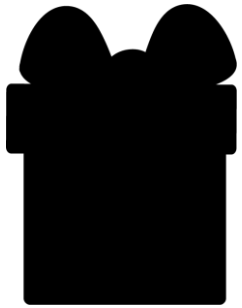

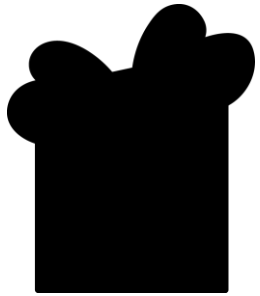

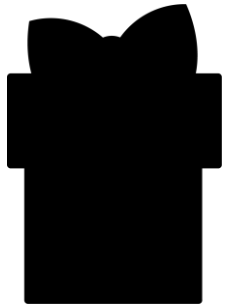

Escribe el número correspondiente:

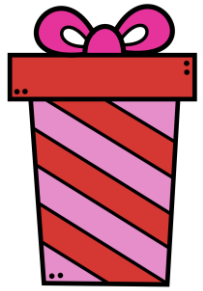

1

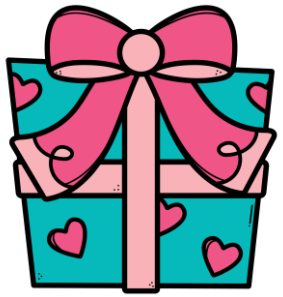

2

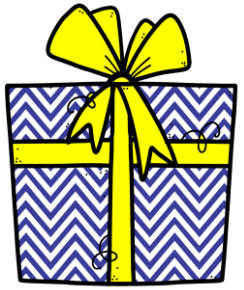

3

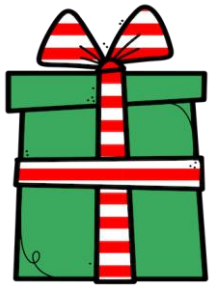

4

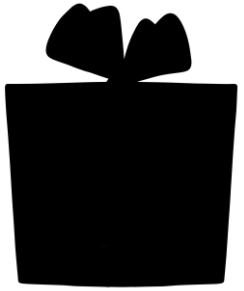

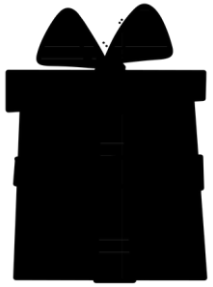

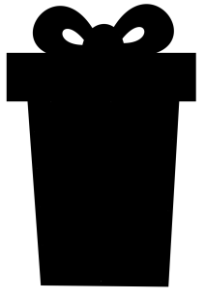

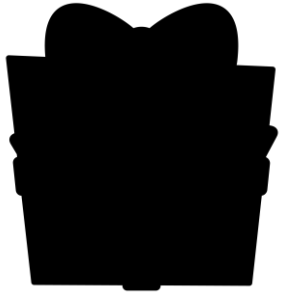