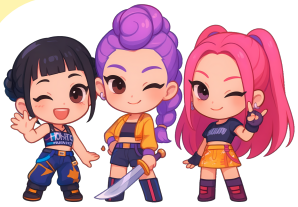

¿Qué hora es?

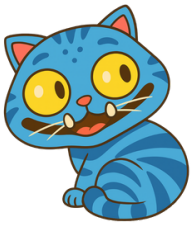

Escribe en el recuadro la hora que marca el reloj.

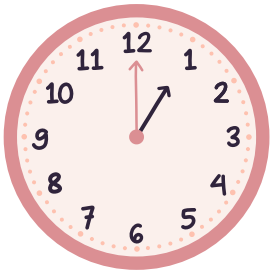

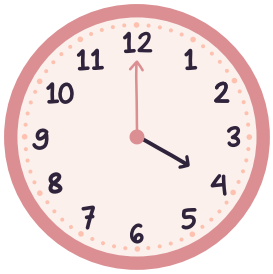

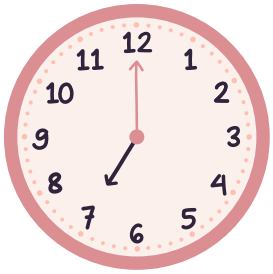

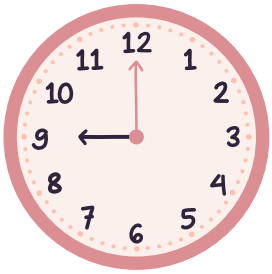

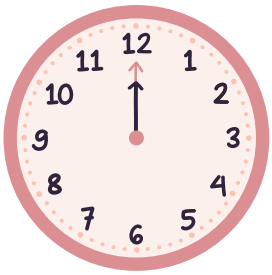

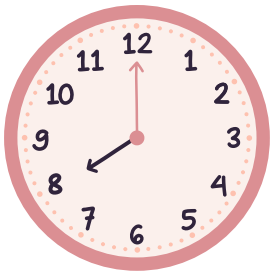

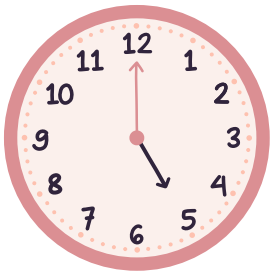

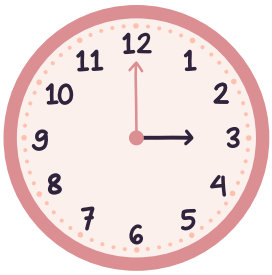

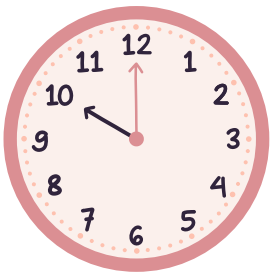

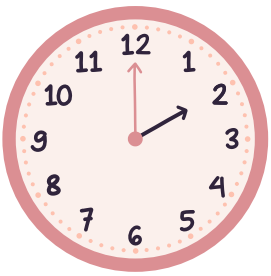

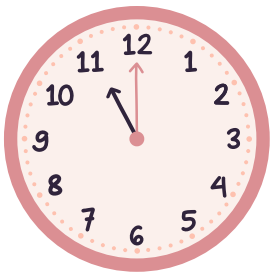

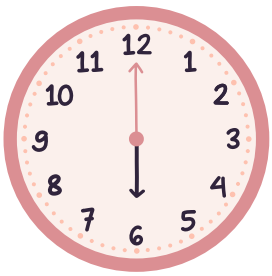

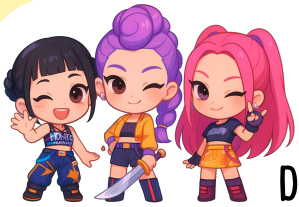

¿Qué hora es?

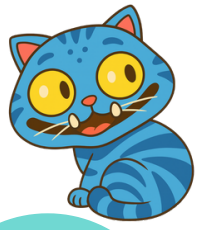

Dibuja las manecillas del reloj e indica si es AM o PM.

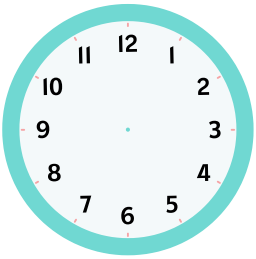

08:45

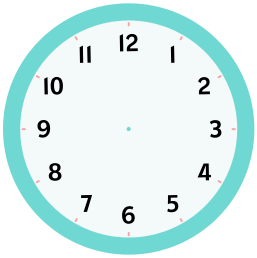

16: 15

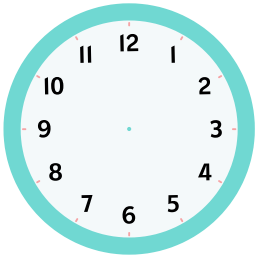

04:00

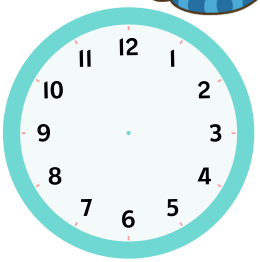

05:30

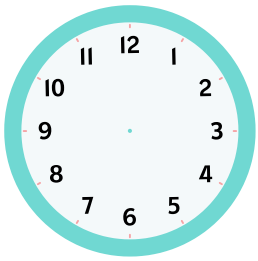

18: 15

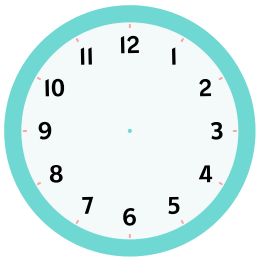

21:45

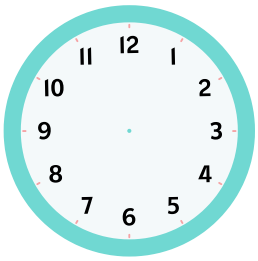

14:30

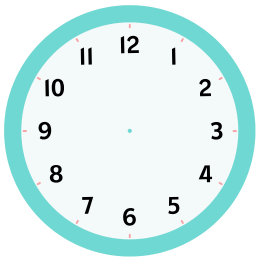

17: 15

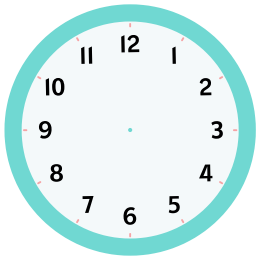

07: 15

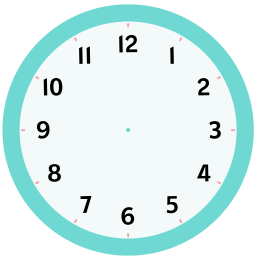

00:45

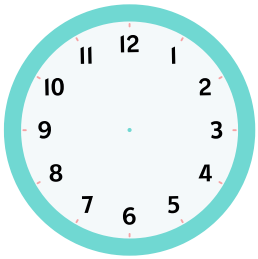

03:30

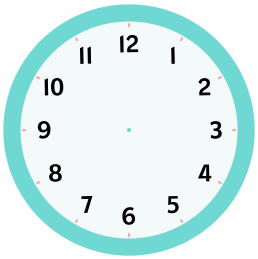

21:00