MATEMÁTICAS CON BICHOS

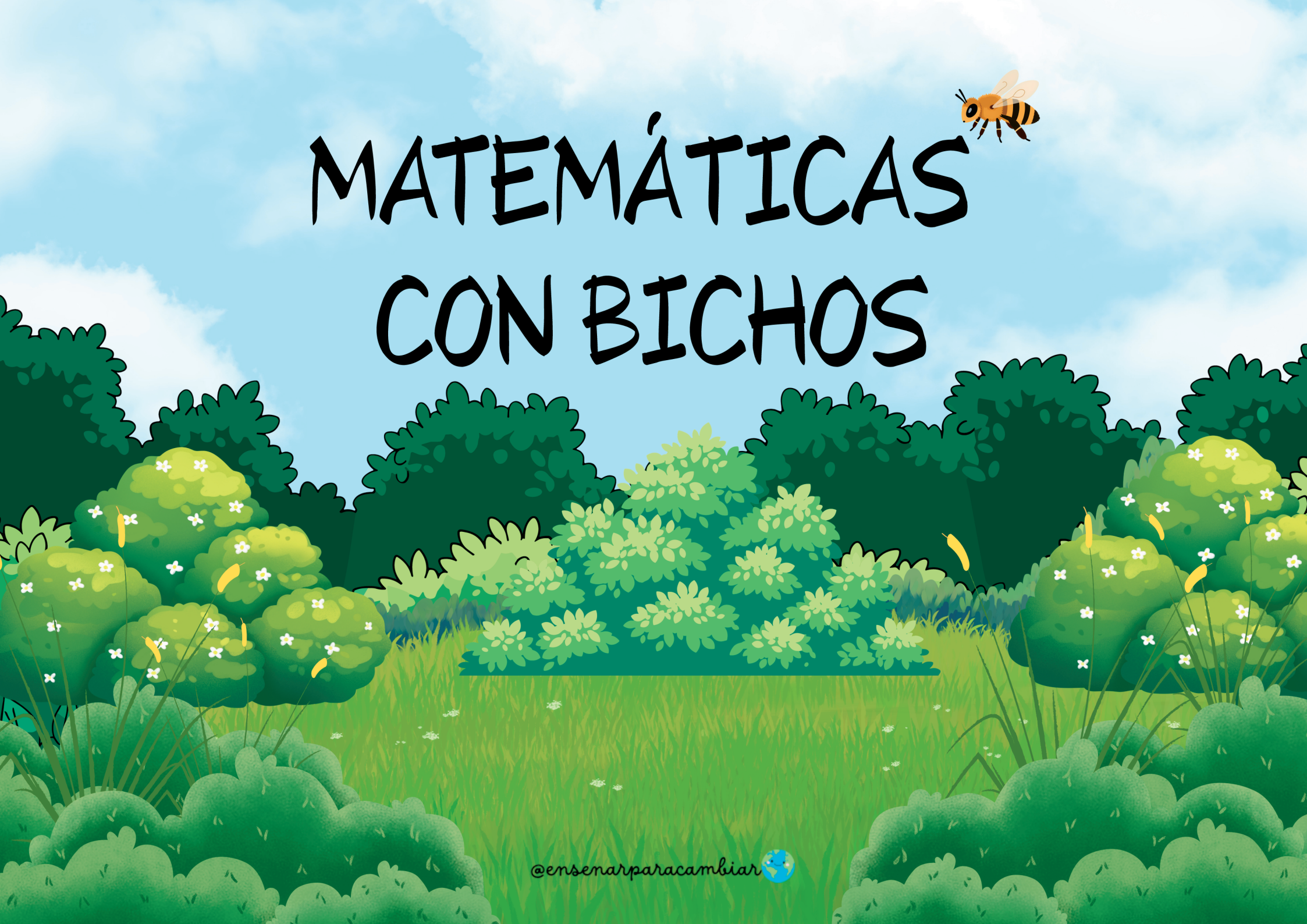

CONTEO

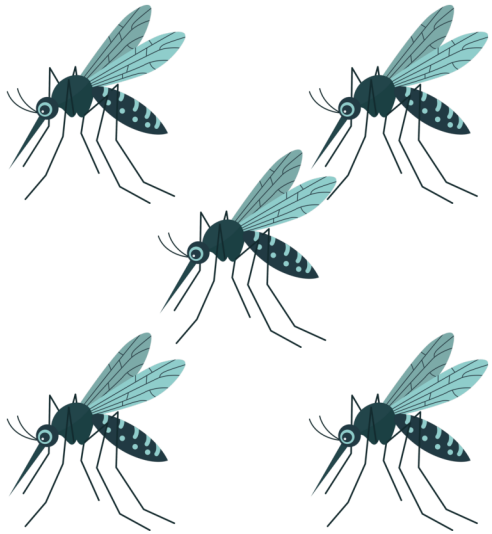

5

8

3

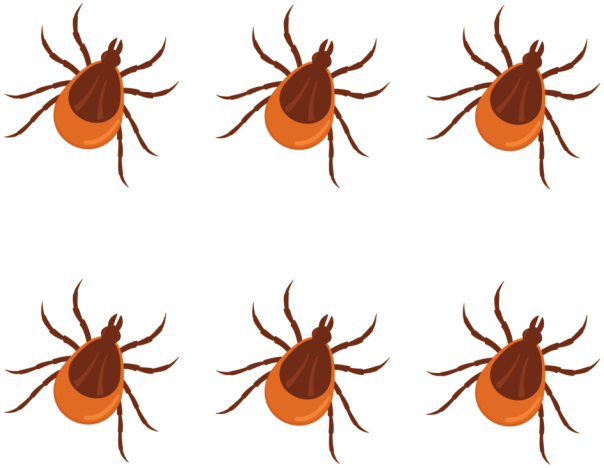

2

6

9

@ensenarparacambiar

CONTEO

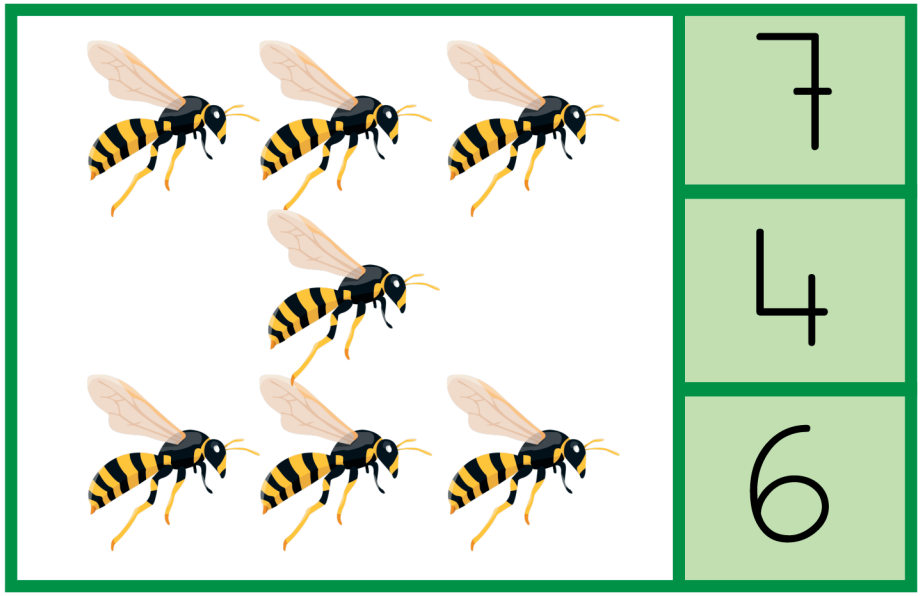

7

4

6

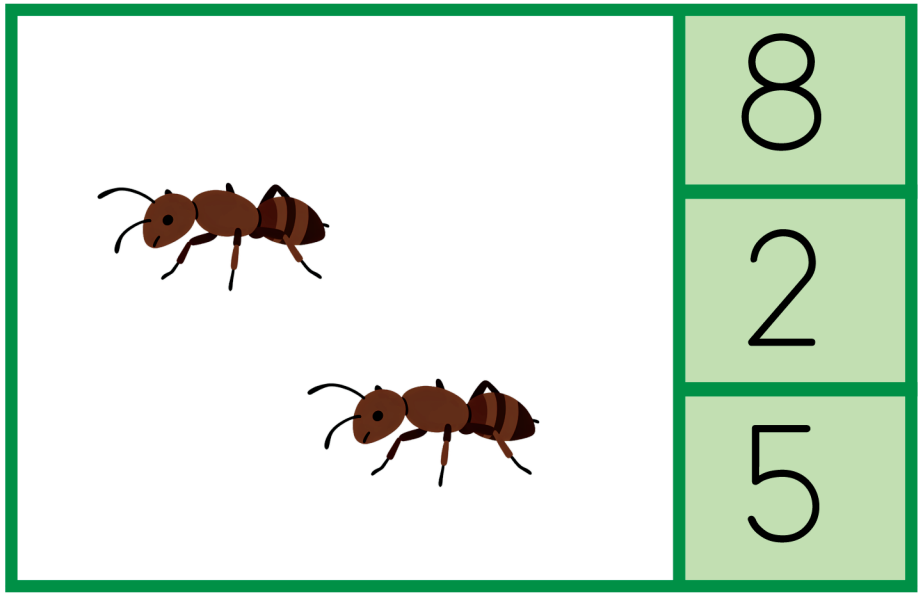

8

2

5

@ensenarparacambiar

CONTEO

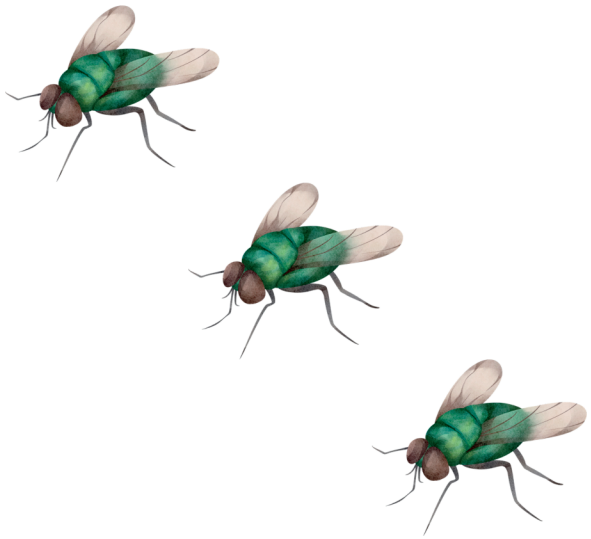

3

1

8

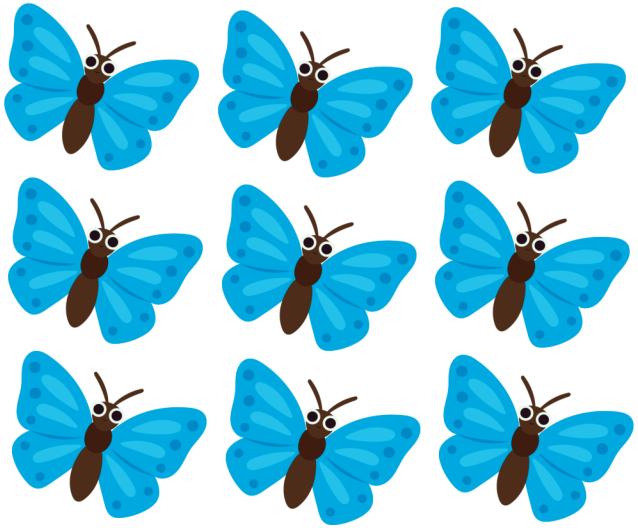

4

9

7

@ensenarparacambiar

CONTEO

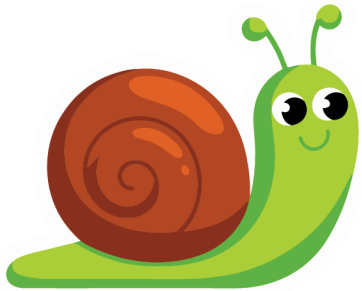

9
6
1

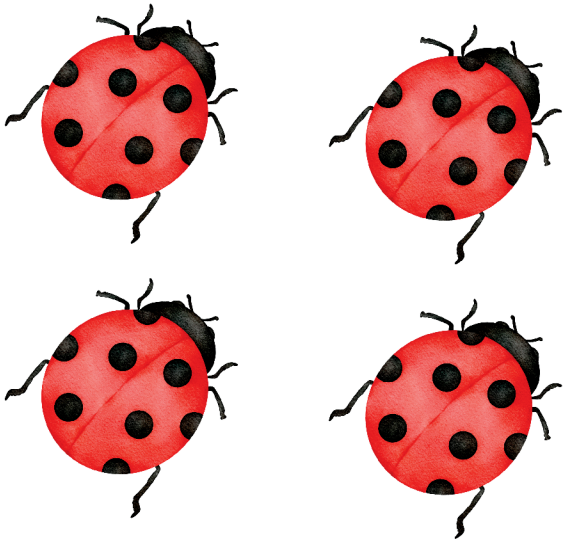

4
7
3

@ensenarparacambiar

CONTEO

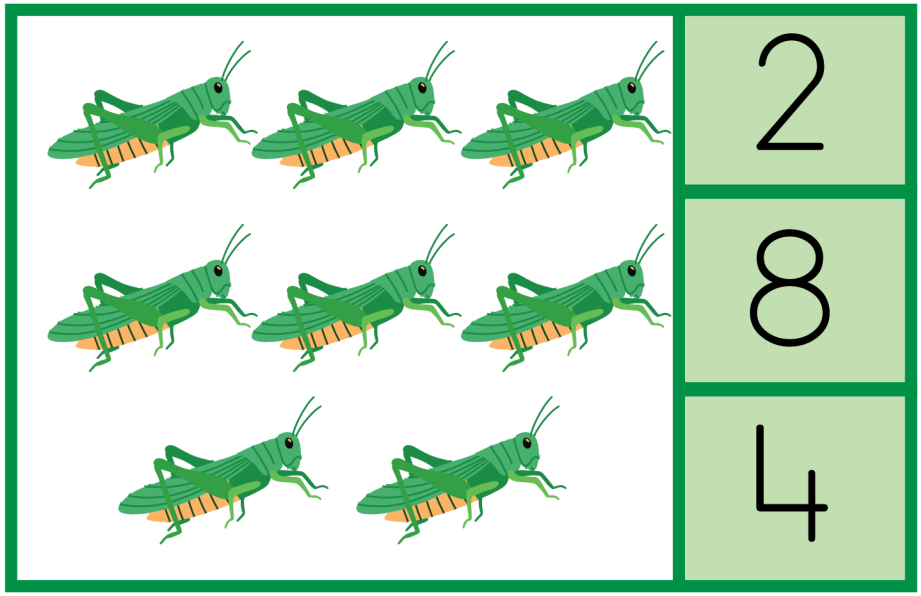

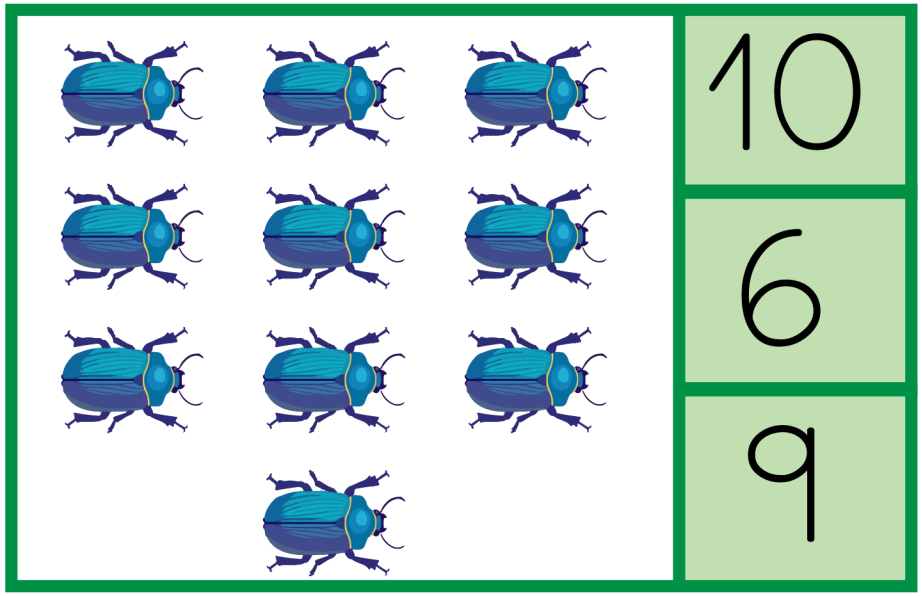

@ensenarparacambiar

MEMORY DE BICHOS

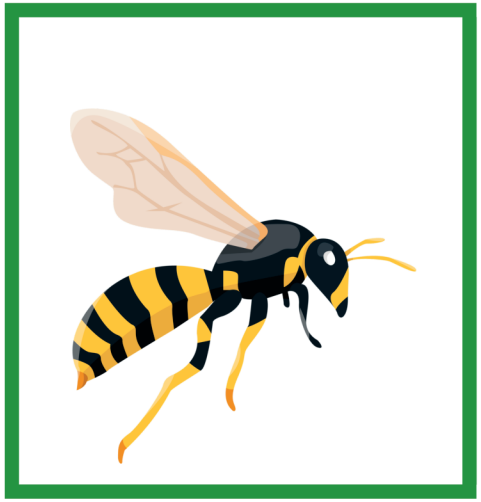
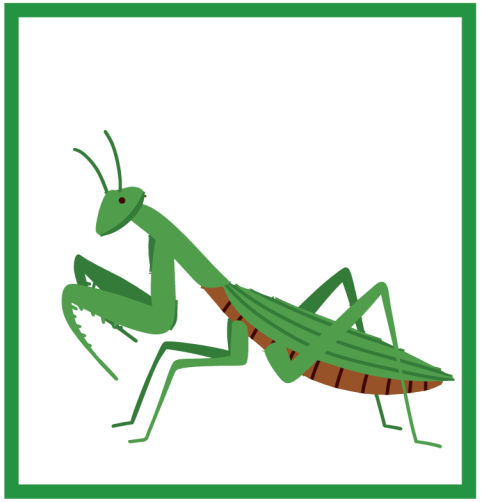
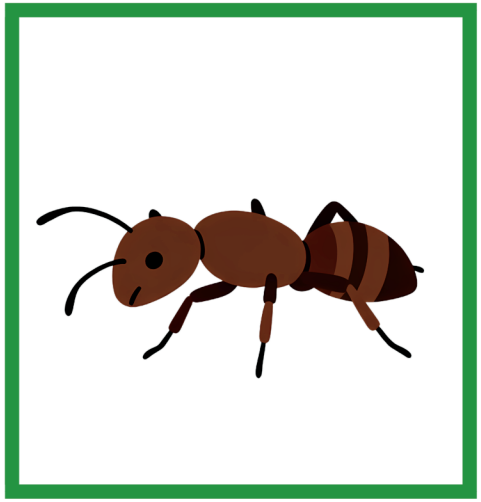
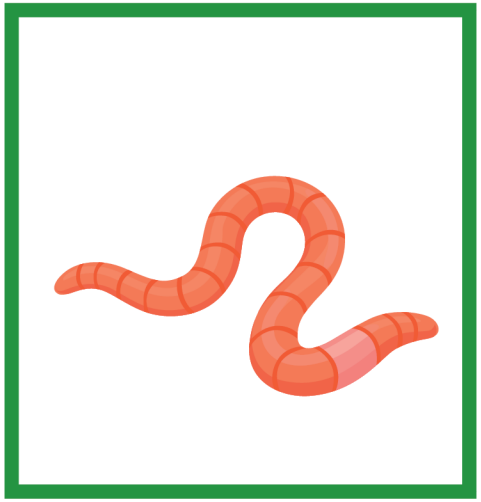
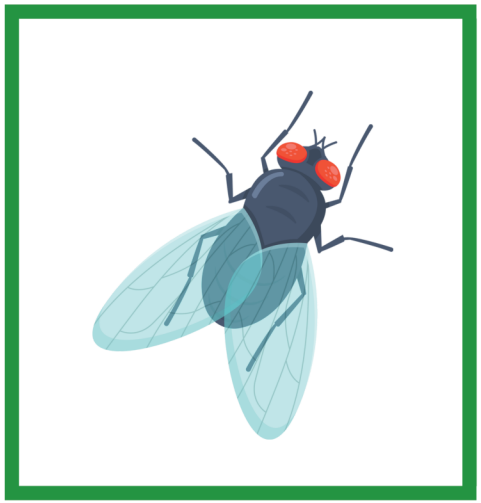
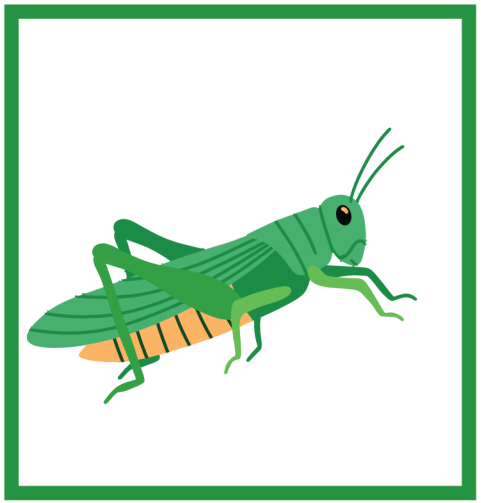
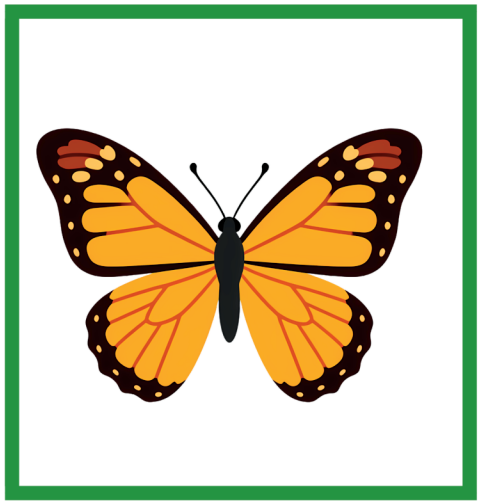
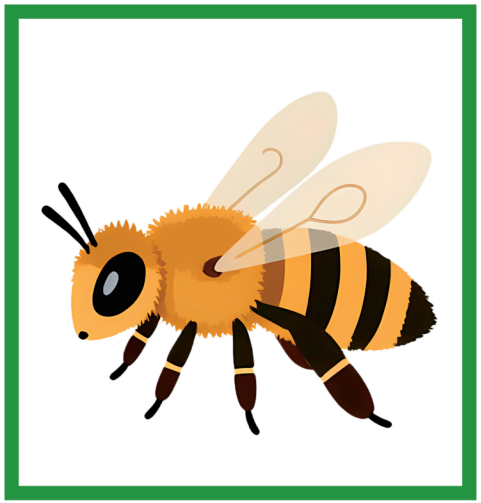

@ensenarparacambiar

MEMORY DE BICHOS

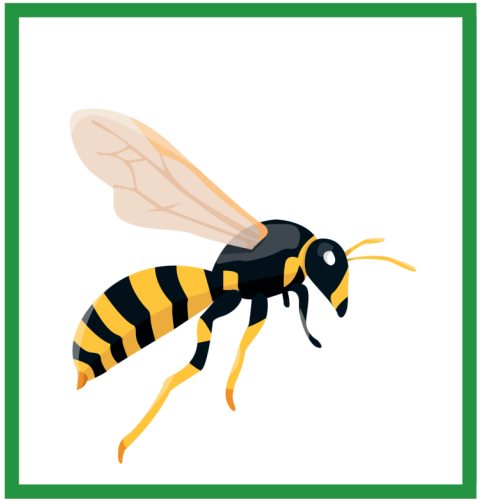
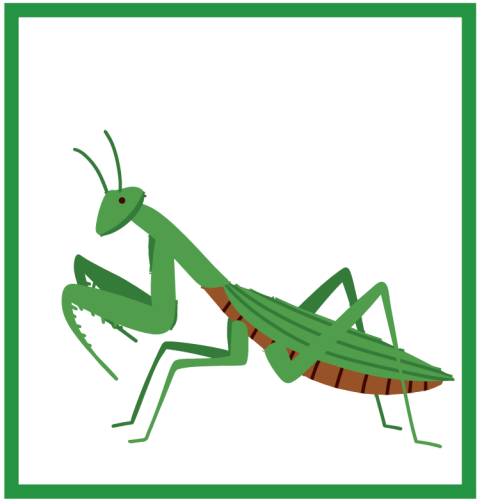
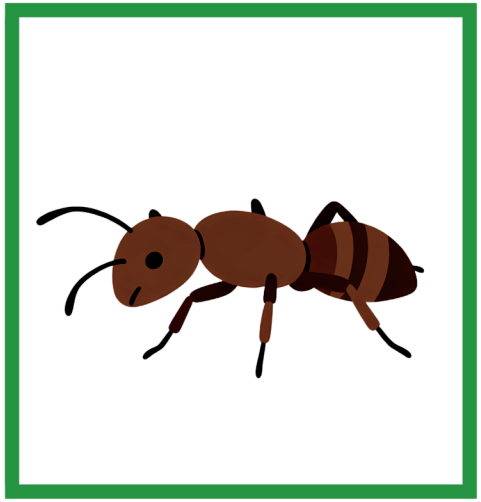
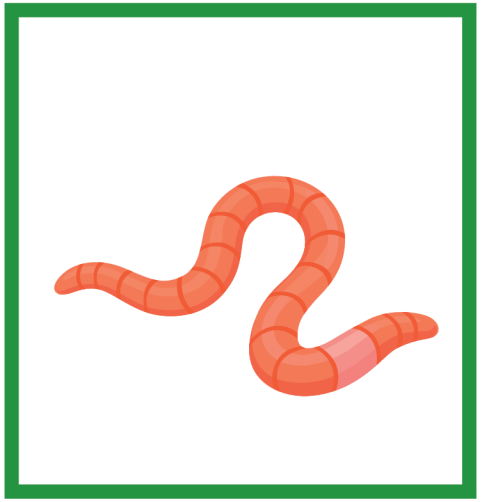
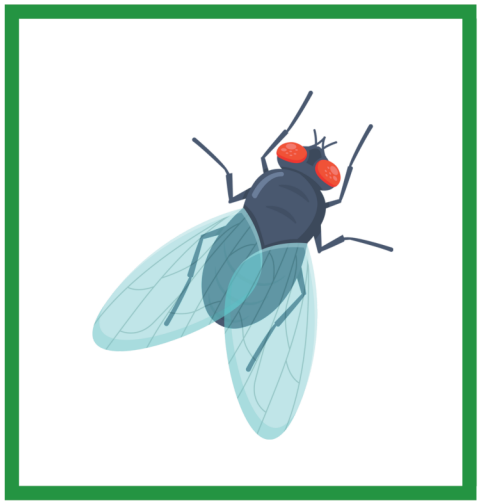
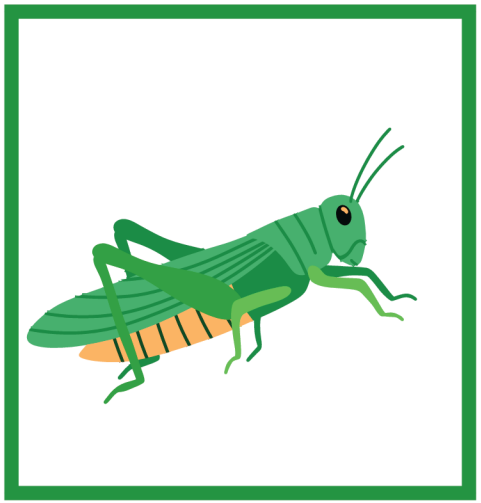
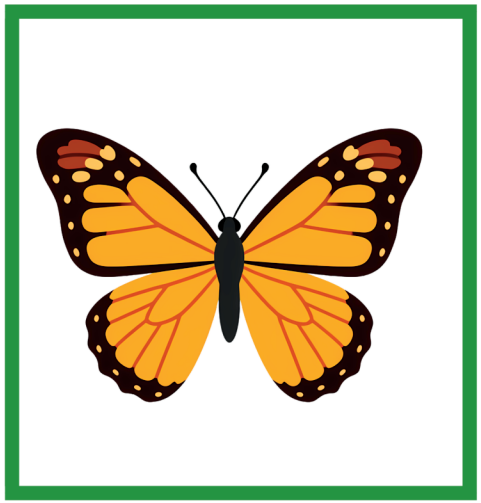
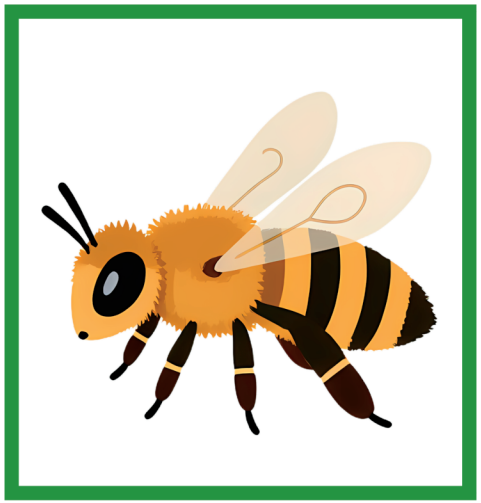

@ensenarparacambiar

MEMORY DE BICHOS

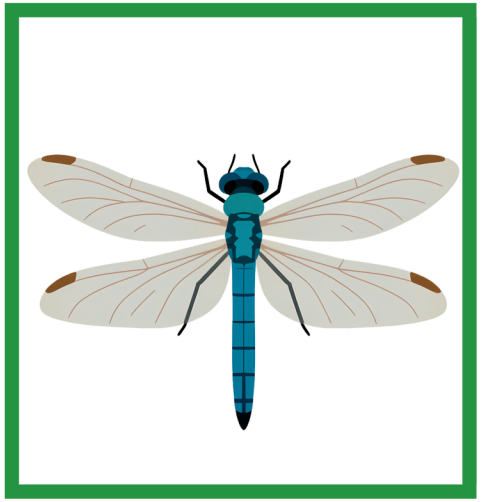
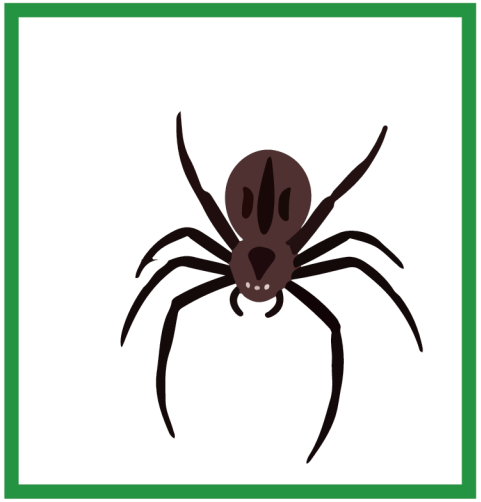
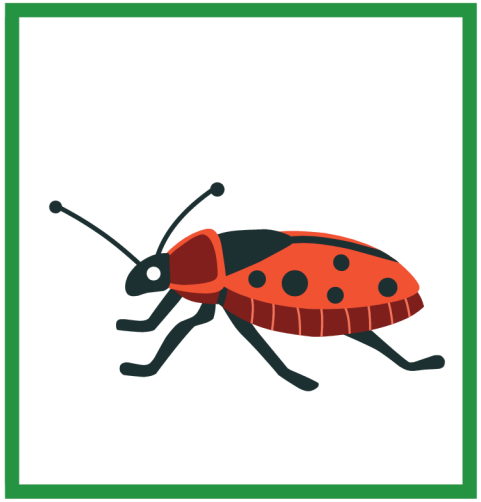
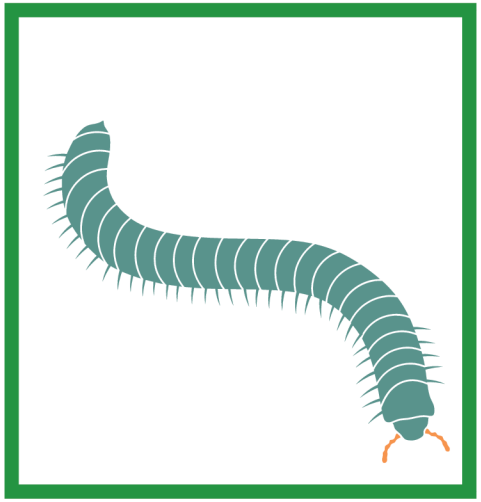
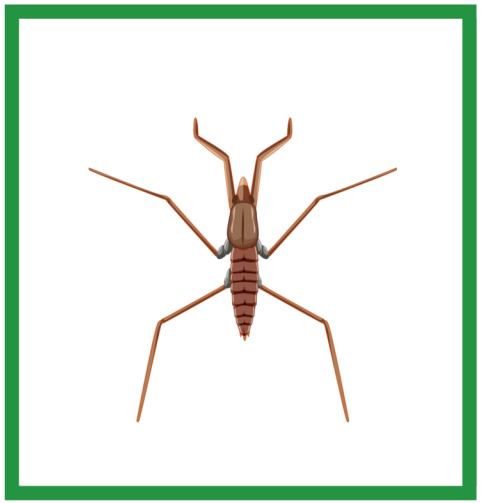
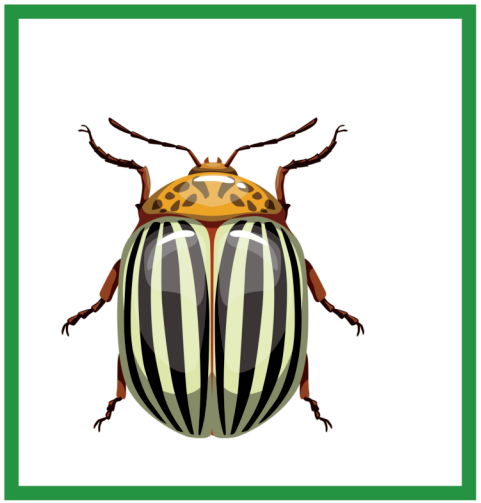
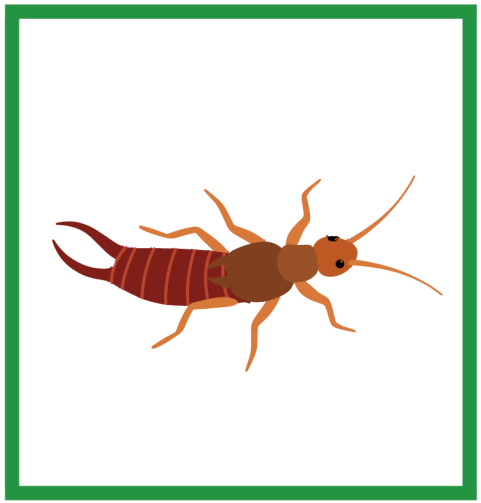
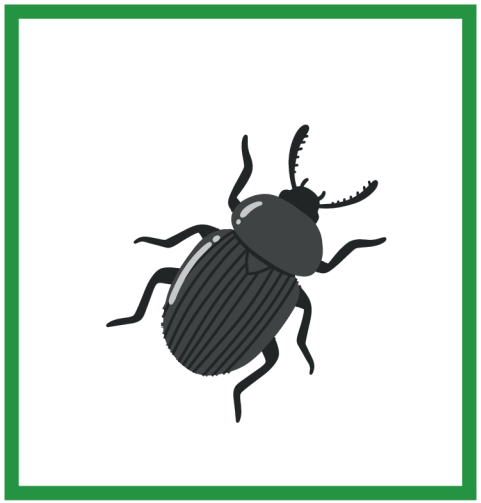

@ensenarparacambiar

MEMORY DE BICHOS

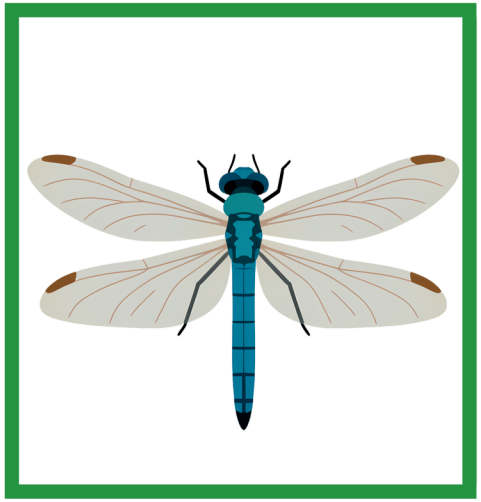
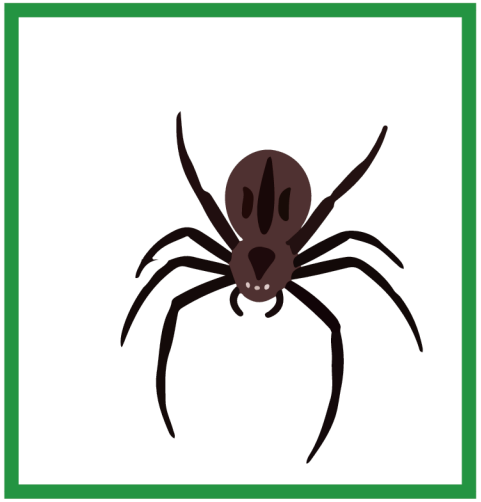
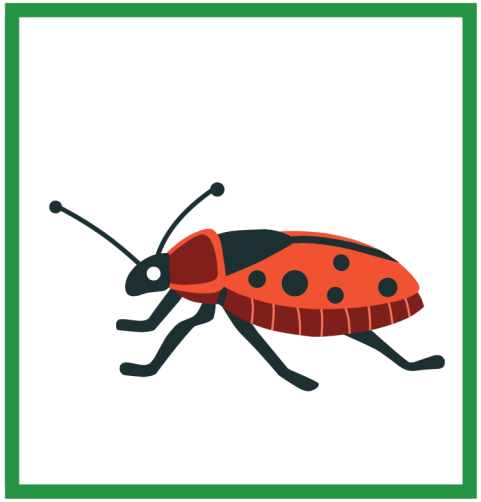
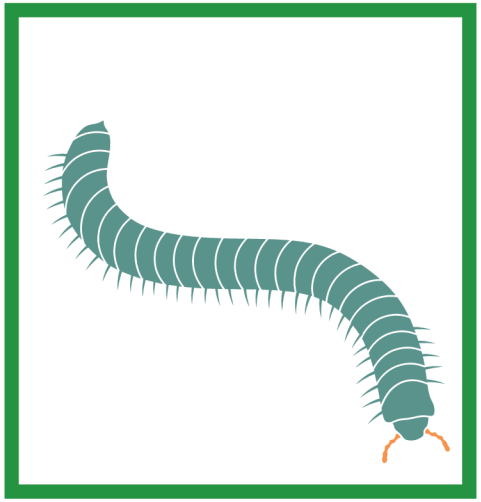
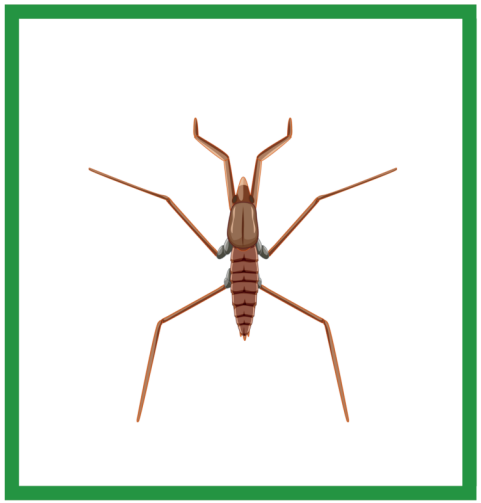
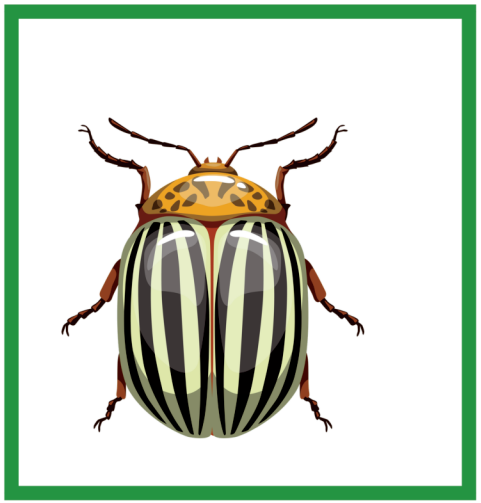
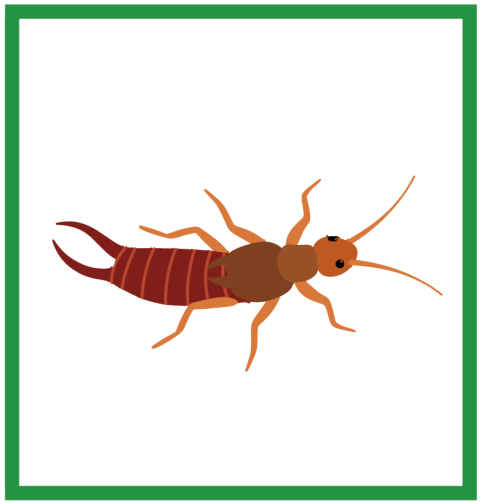
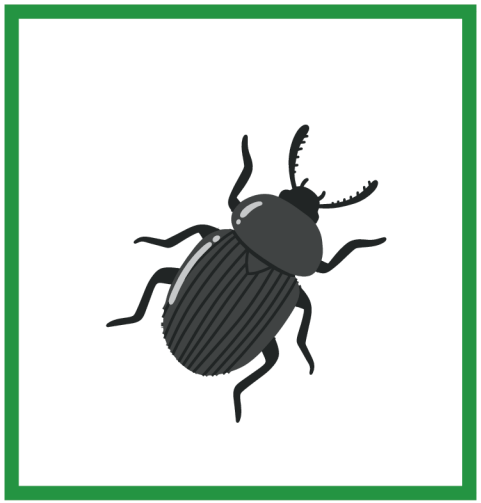

@ensenarparacambiar

MEMORY DE BICHOS

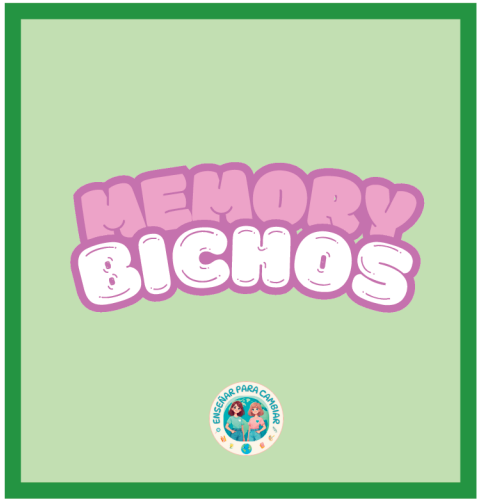

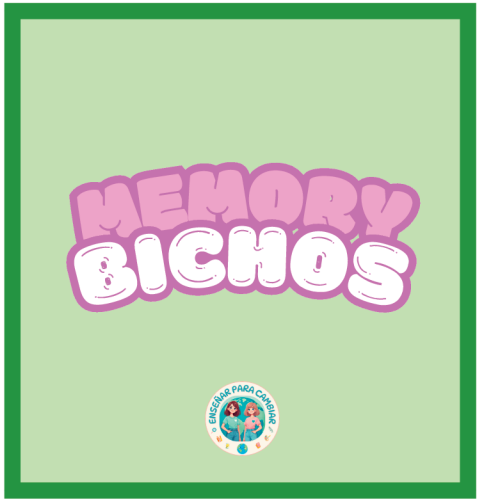

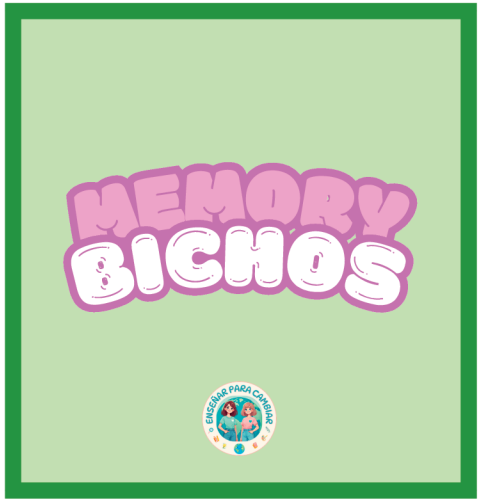

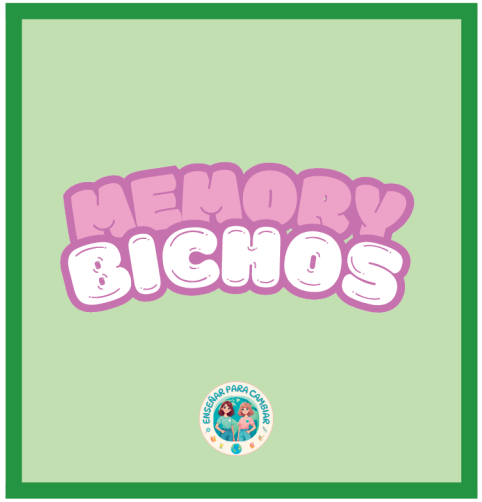

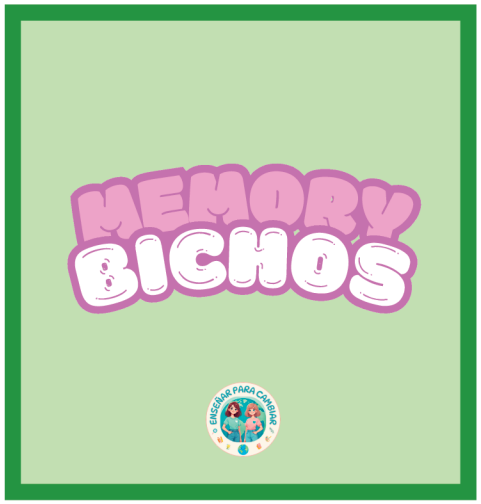

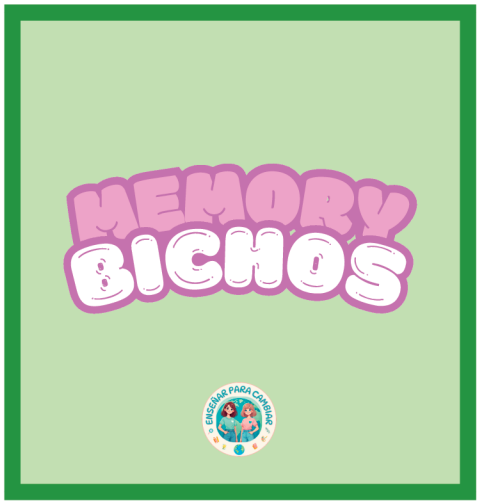

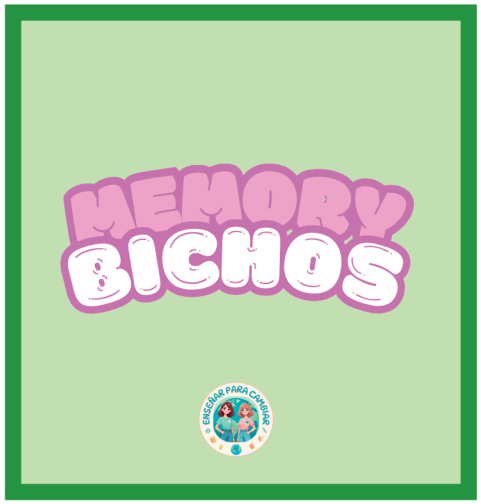

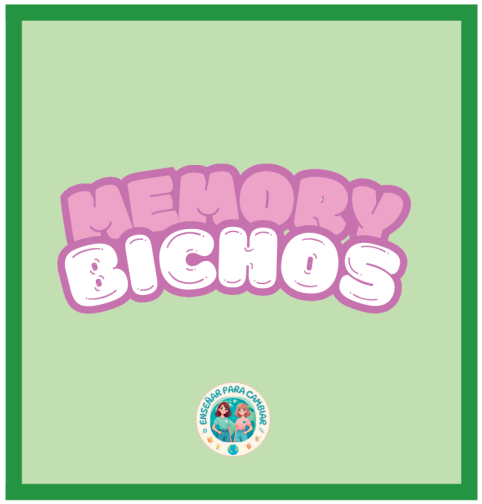

@ensenarparacambiar

CUENTA LAS HORMIGAS DE CADA CAMINO

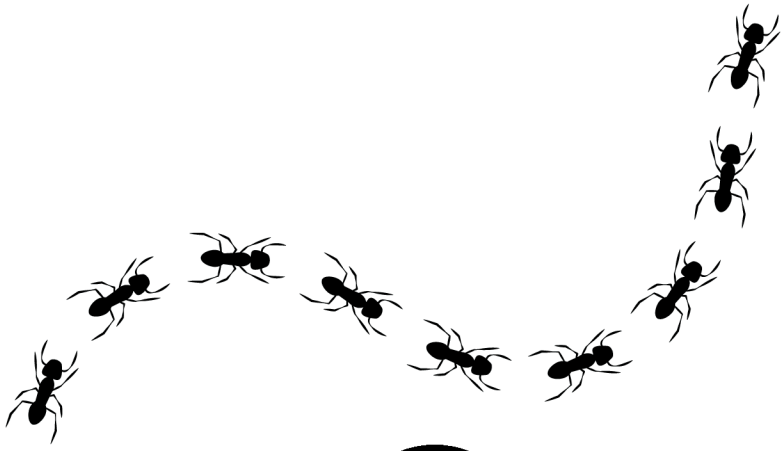

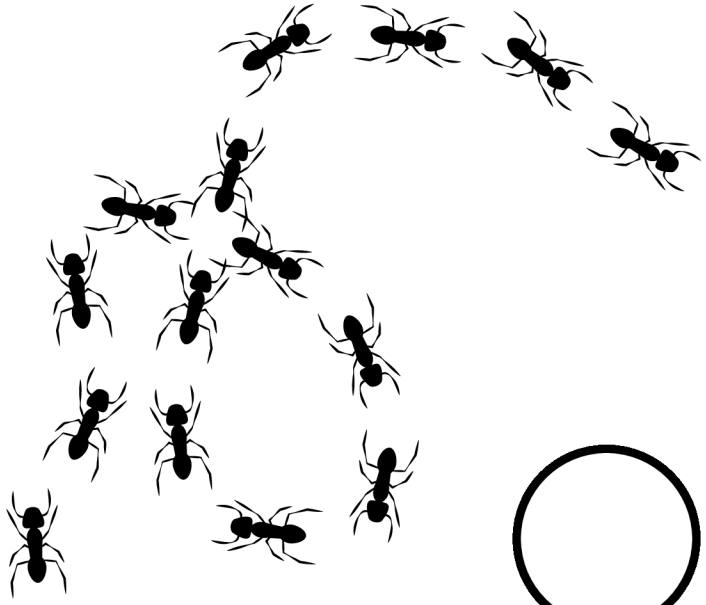

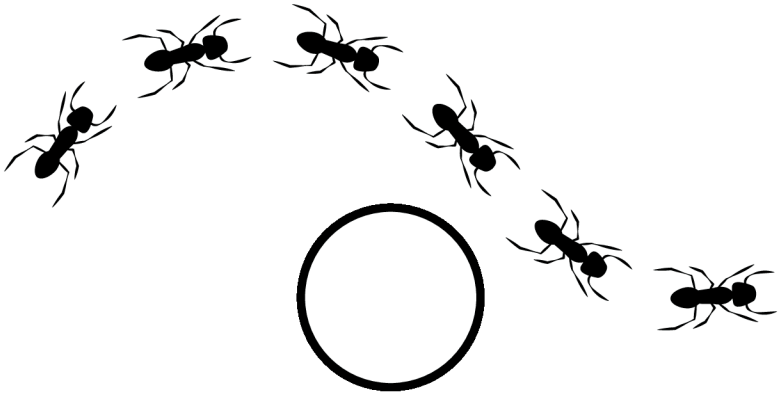

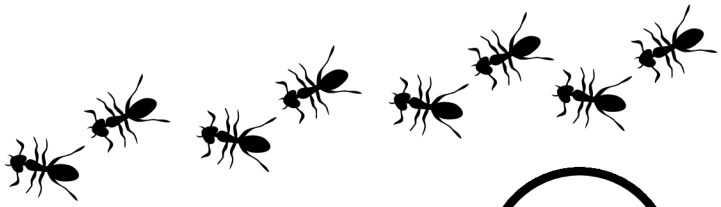

MISIÓN COMPLETADA

@ensenarparacambiar

GUSANO NUMÉRICO

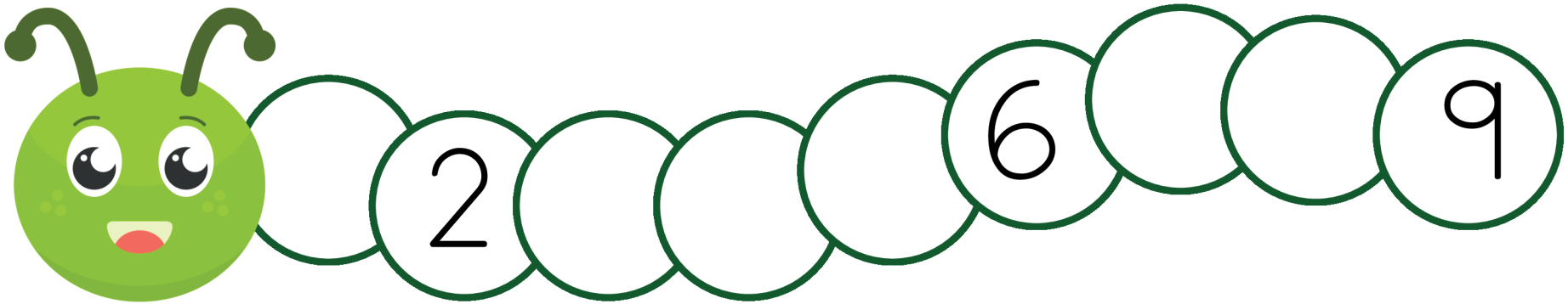

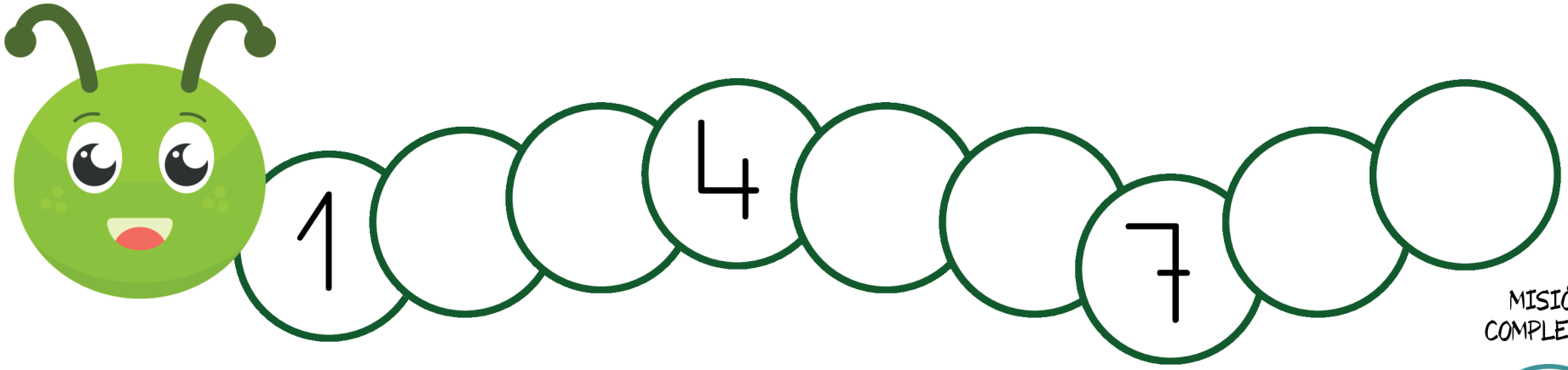

MISIÓN COMPLETADA

@ensenarparacambiar

GUSANO NUMÉRICO

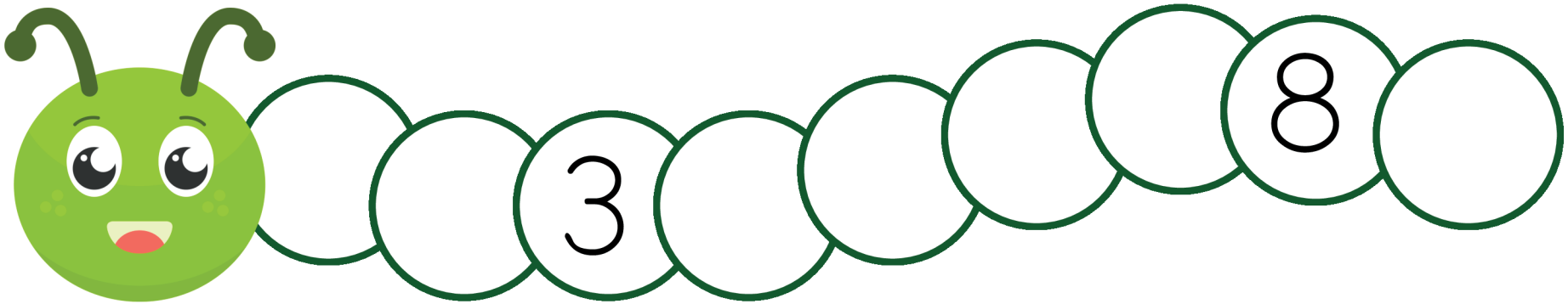

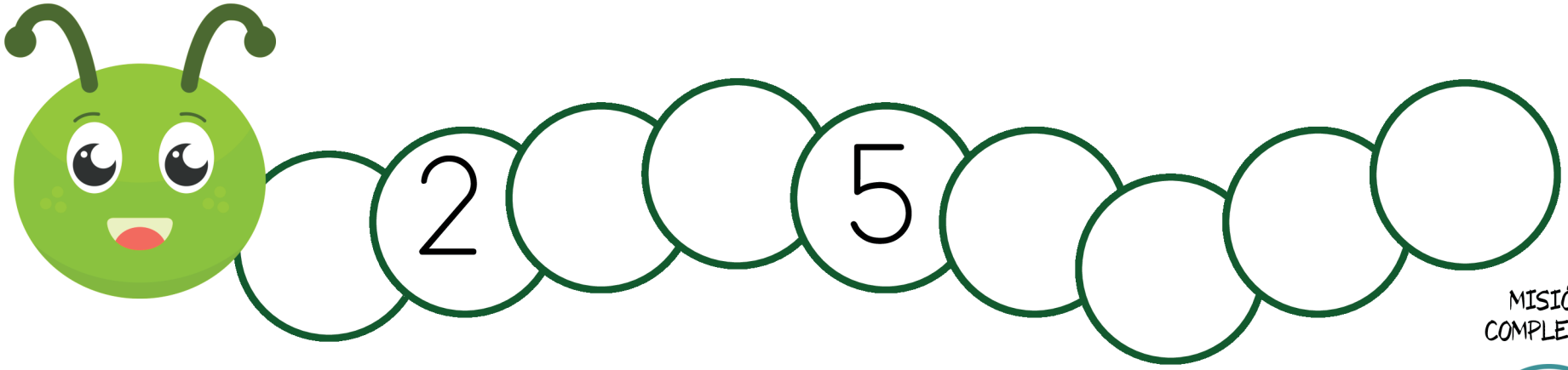

MISIÓN COMPLETADA

@ensenarparacambiar

GUSANO NUMÉRICO

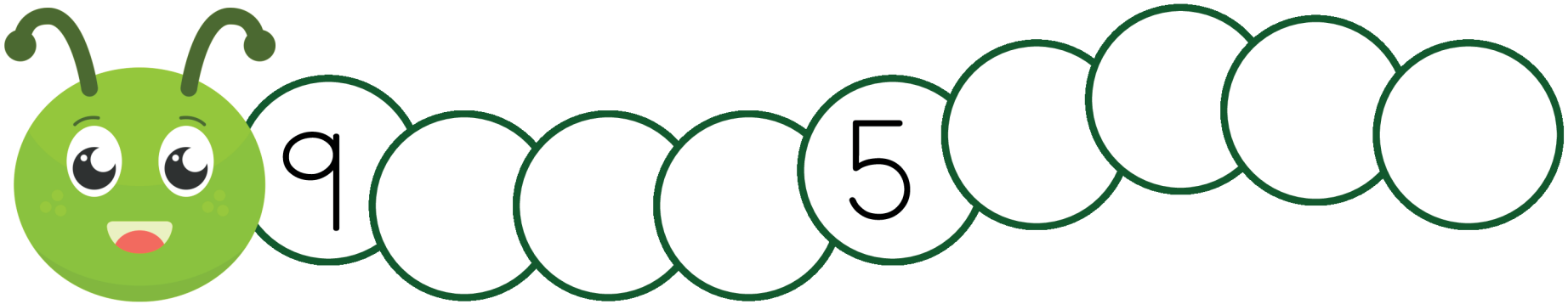

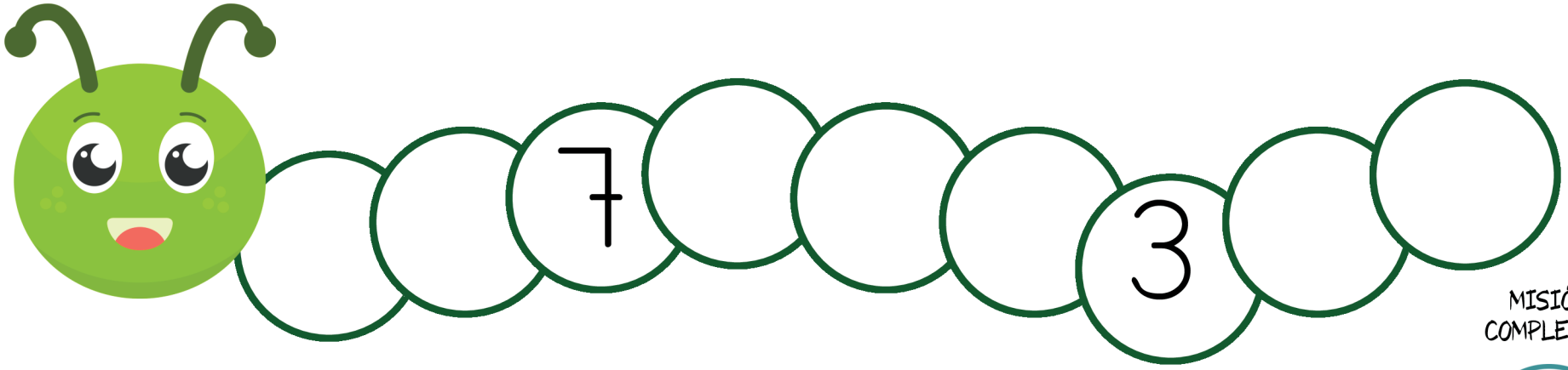

MISIÓN COMPLETADA

@ensenarparacambiar

SIMETRÍA

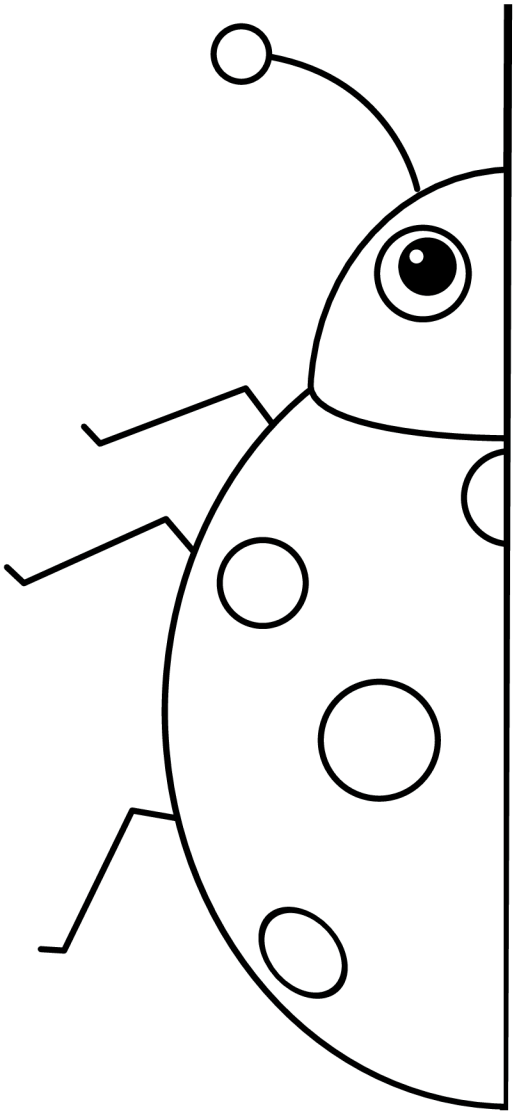

MISIÓN COMPLETADA

@ensenarparacambiar

SIMETRÍA

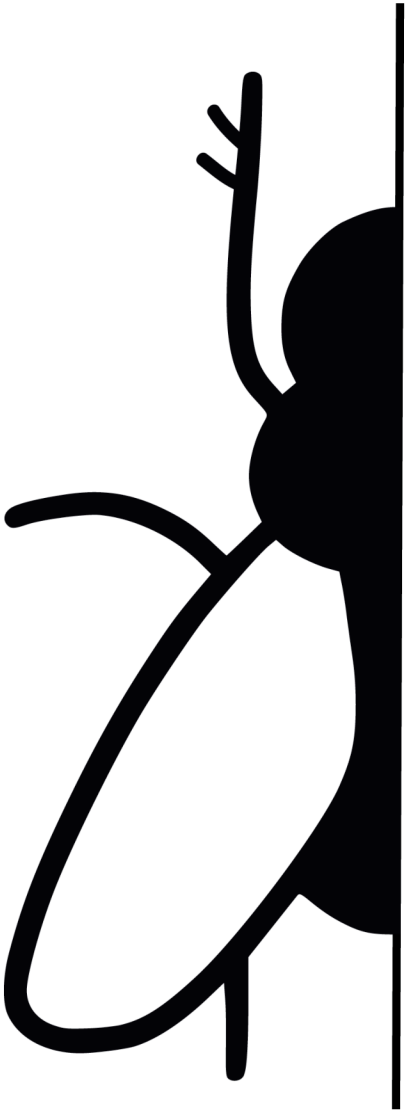

MISIÓN
COMPLETADA

@ensenarparacambiar

SIMETRÍA

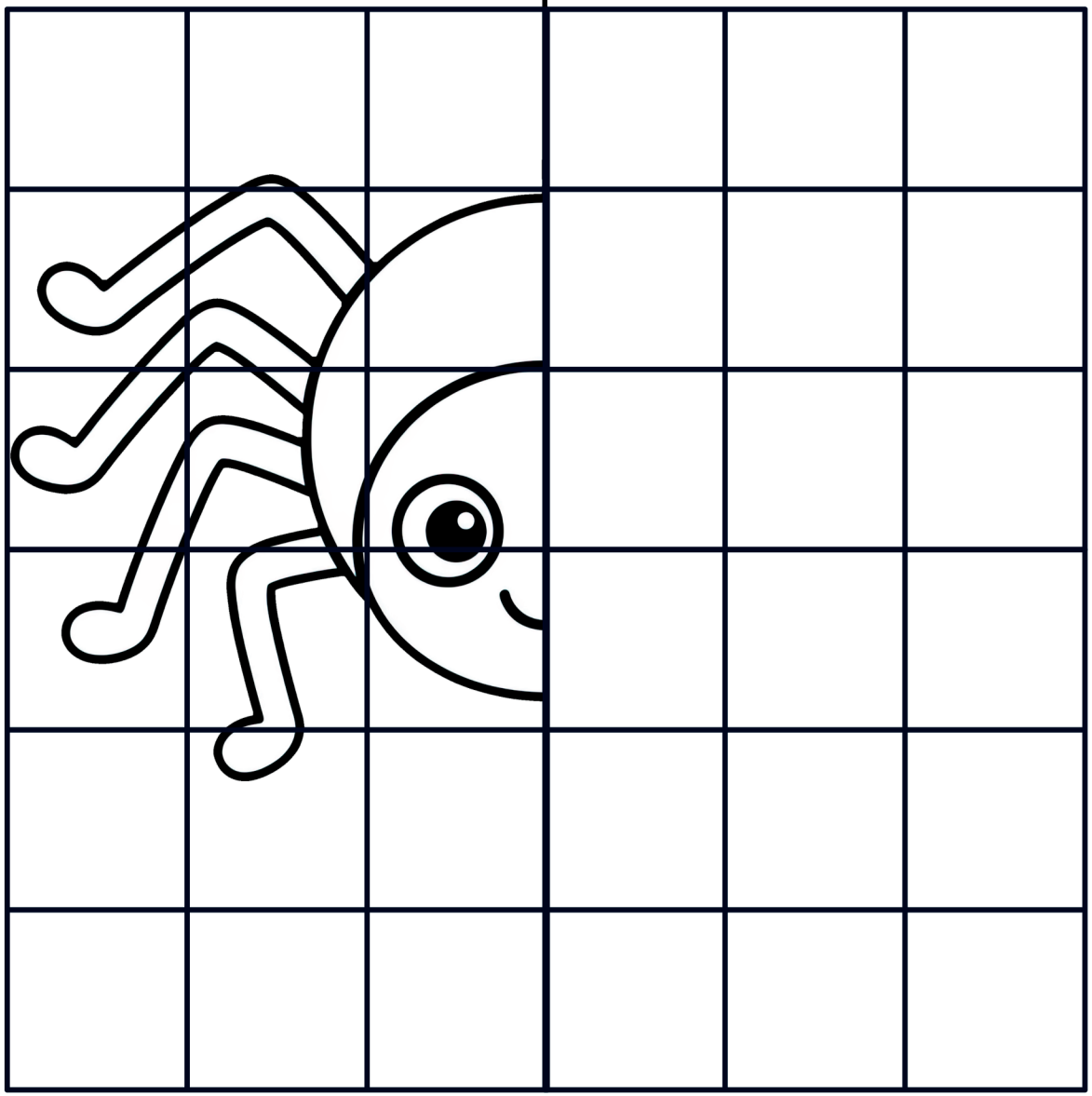

MISIÓN COMPLETADA

@ensenarparacambiar

SIMETRÍA

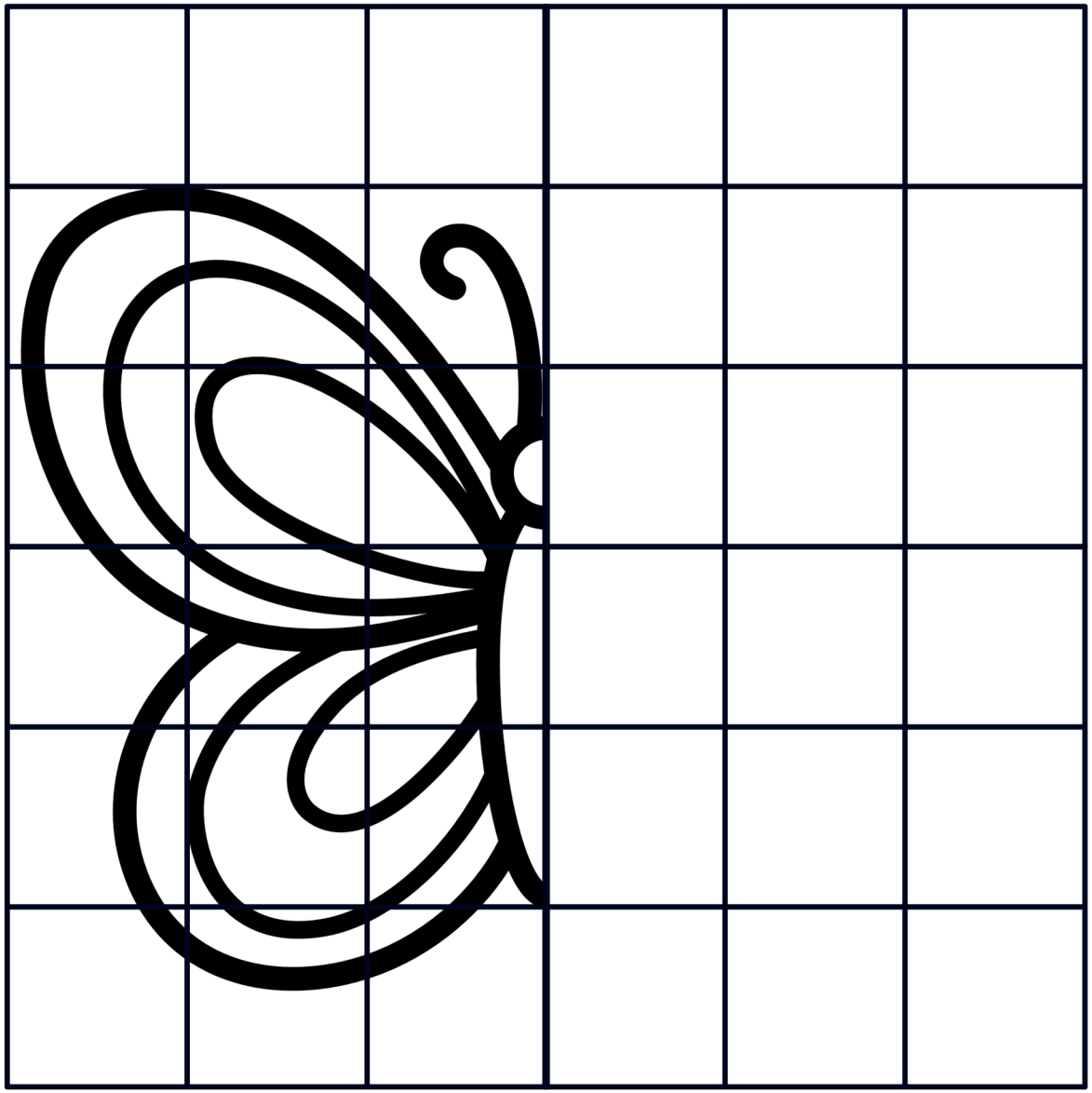

MISIÓN COMPLETADA

@ensenarparacambiar

COLMENAS DE SUMAS

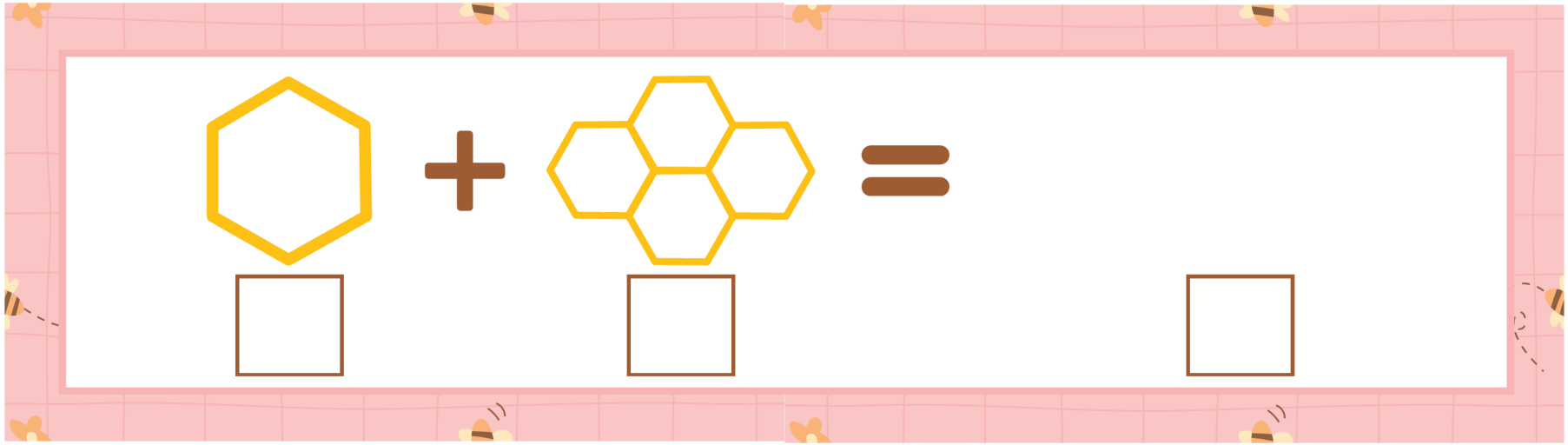

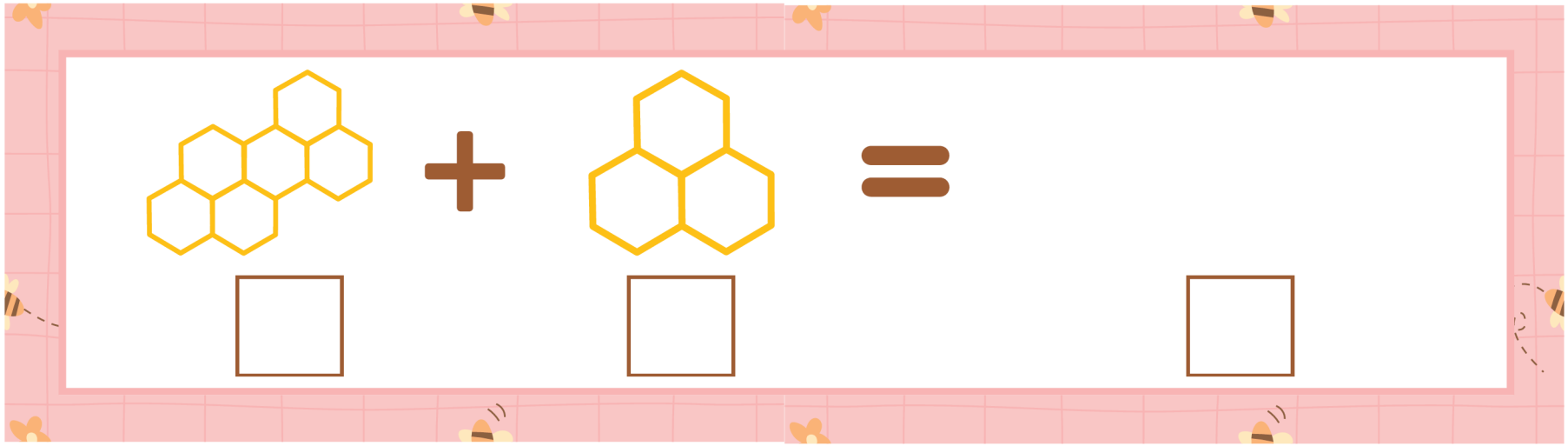

MISIÓN COMPLETADA

@ensenarparacambiar

COLMENAS DE SUMAS

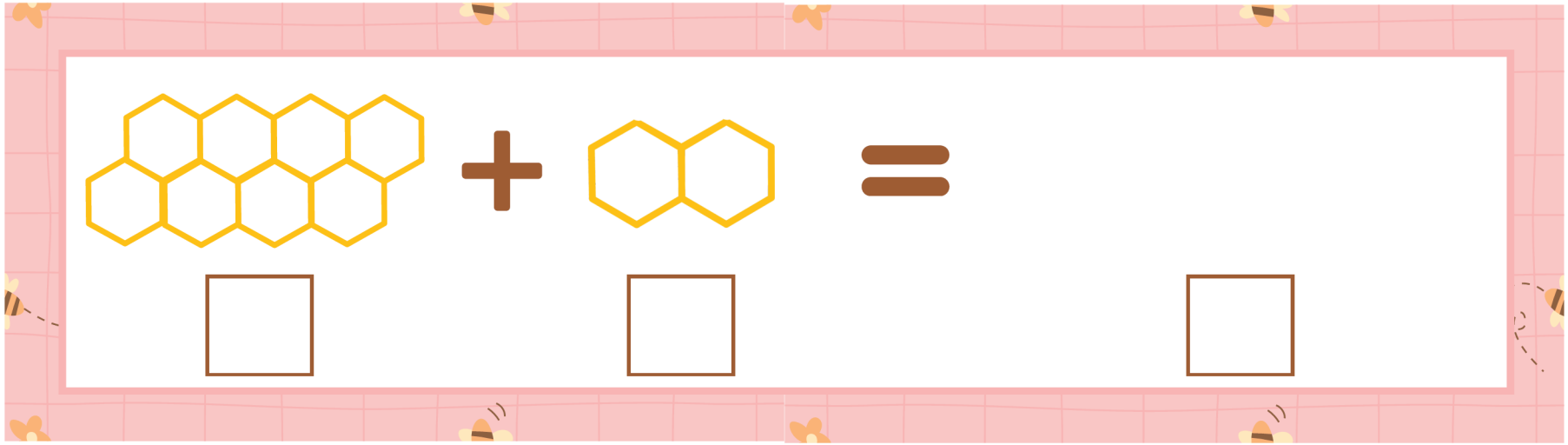

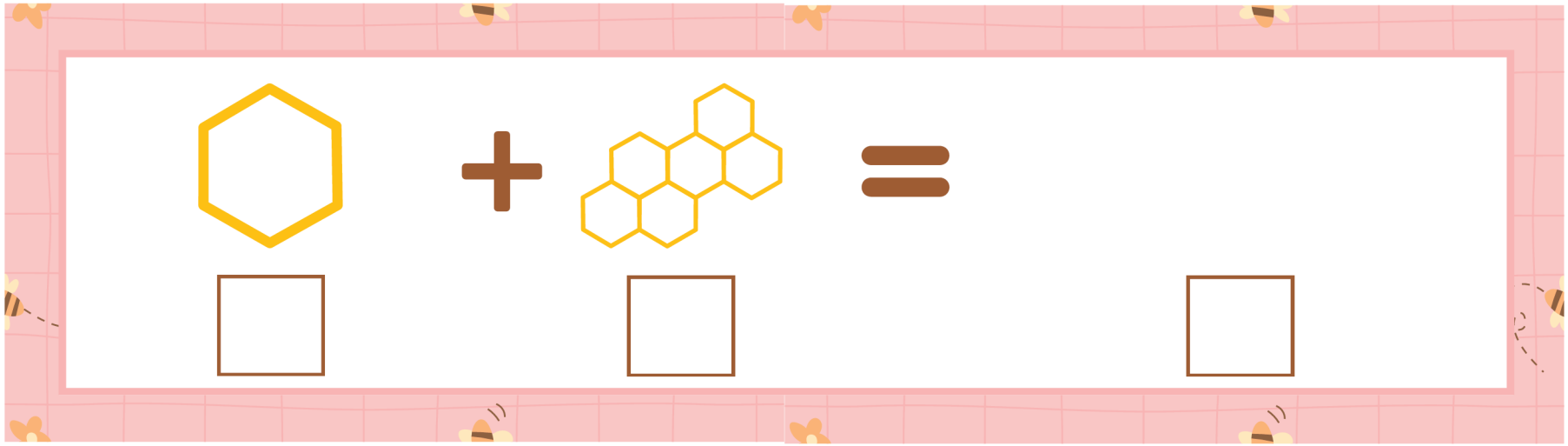

MISIÓN COMPLETADA

@ensenarparacambiar

COLMENAS DE SUMAS

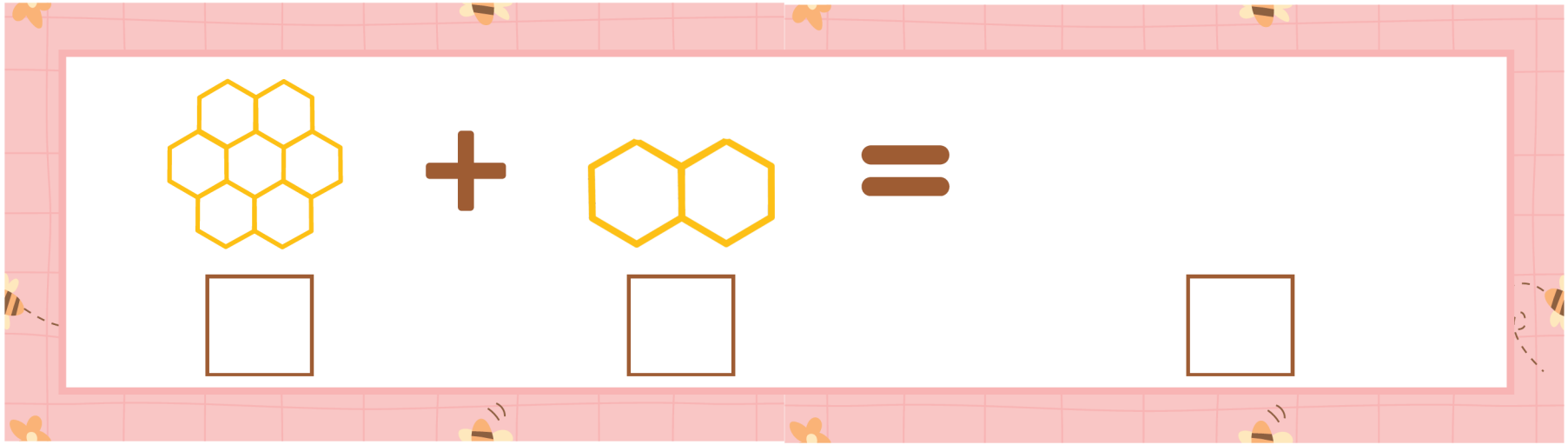

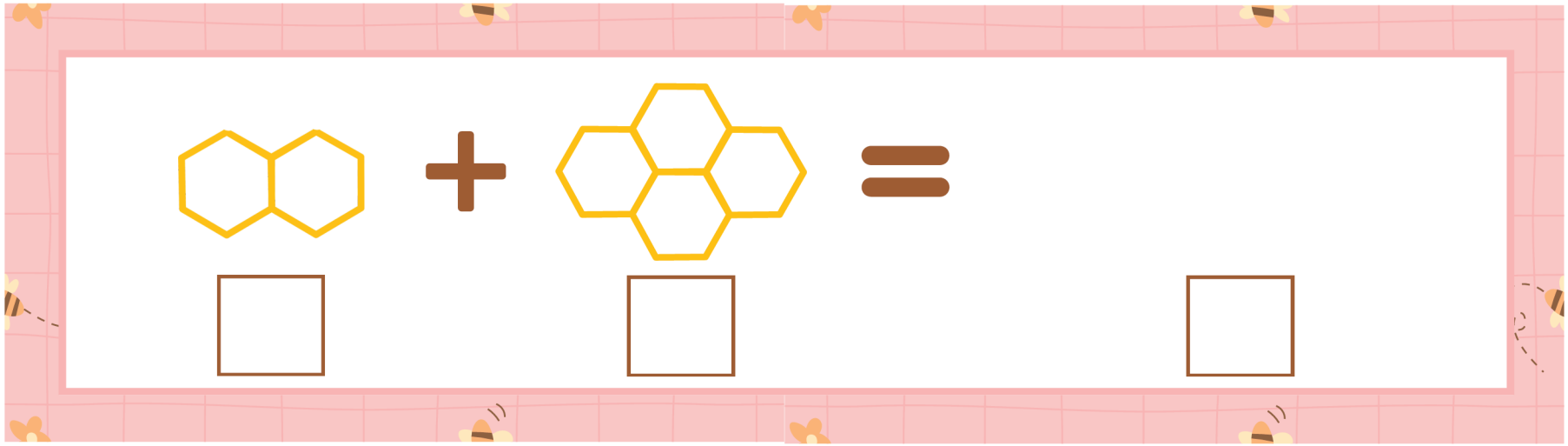

MISIÓN COMPLETADA

@ensenarparacambiar

SERIES DE BICHOS

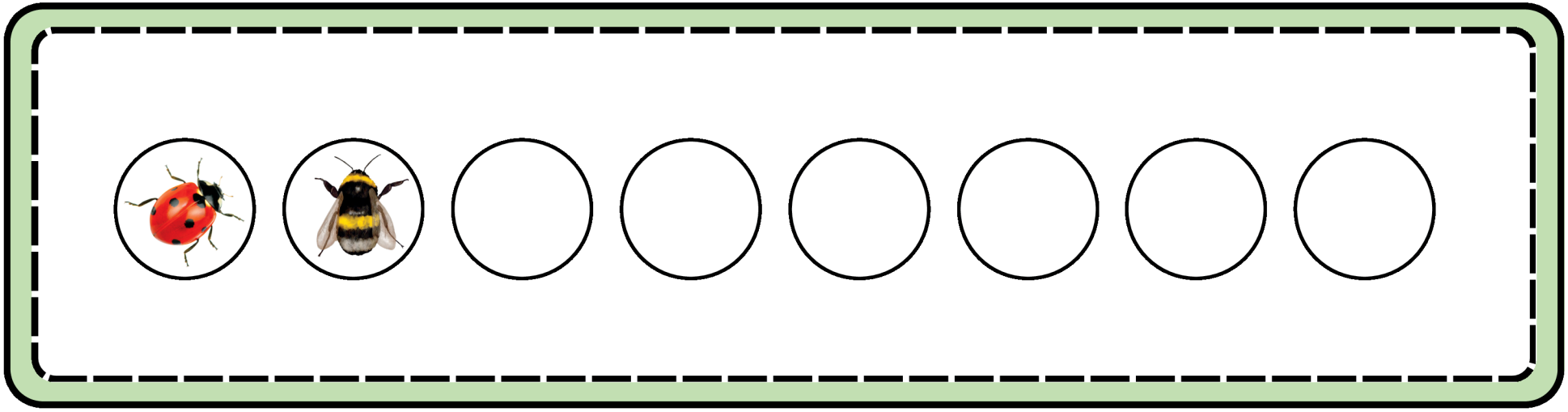

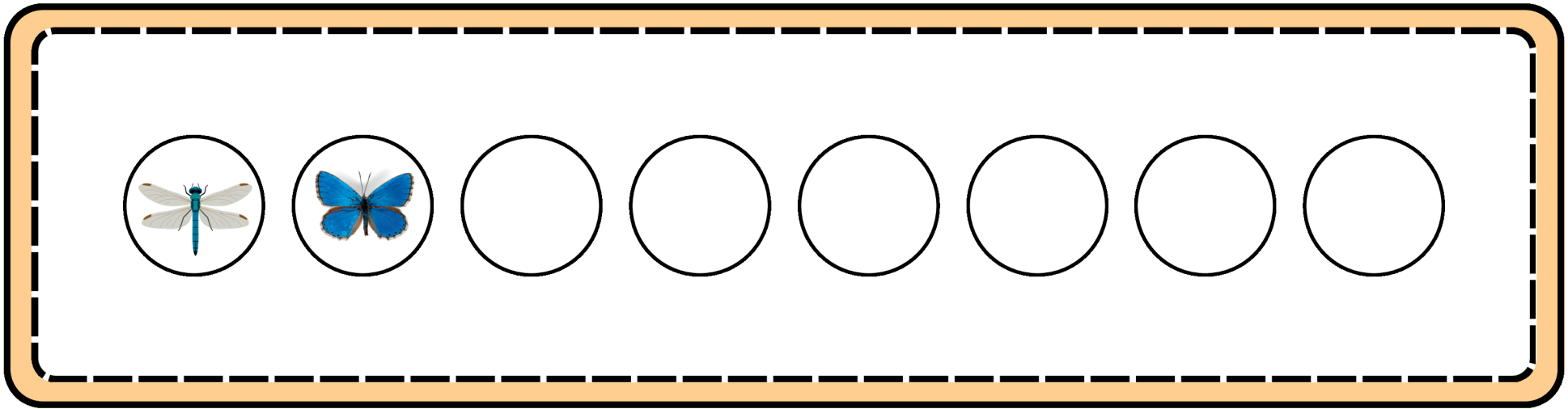

MISIÓN COMPLETADA

@ensenarparacambiar

SERIES DE BICHOS

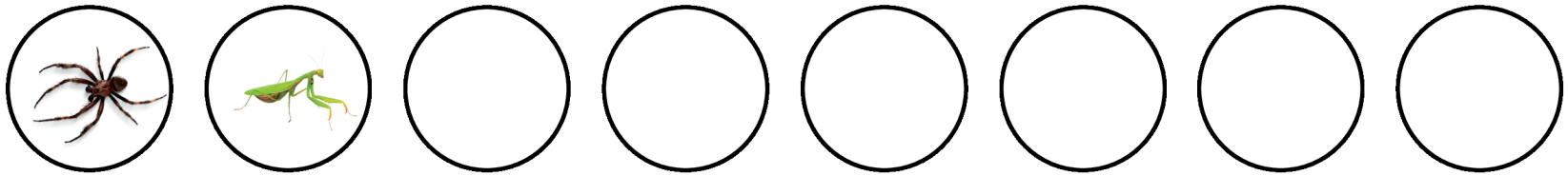

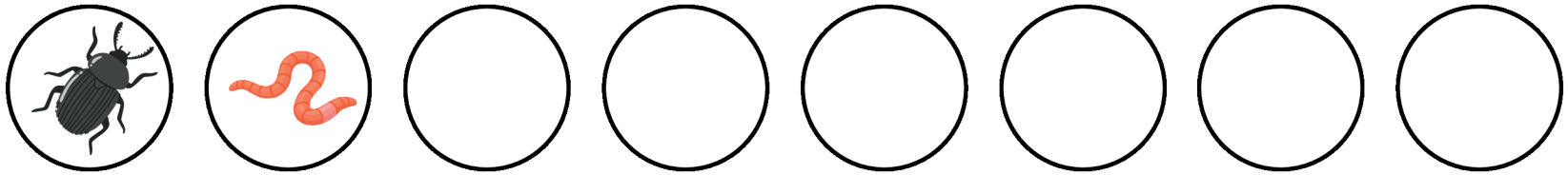

MISIÓN COMPLETADA

@ensenarparacambiar

SERIES DE BICHOS

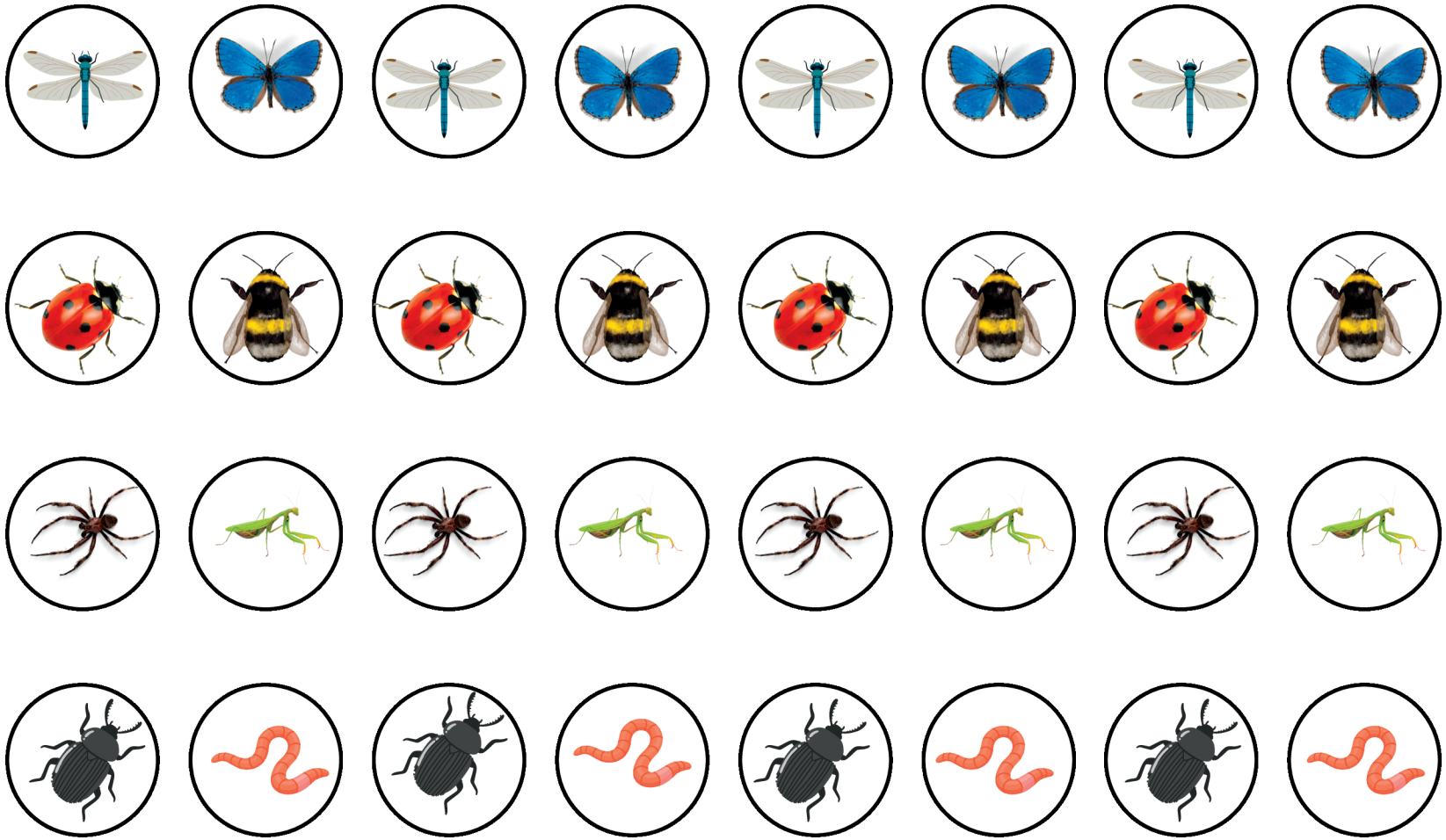

@ensenarparacambiar

MAYOR QUE MENOR QUE

63		28
38		40

MISIÓN COMPLETADA

@ensenarparacambiar

MAYOR QUE MENOR QUE

43 ☐ 13

28 ☐ 32

MISIÓN COMPLETADA

@ensenarparacambiar

MAYOR QUE MENOR QUE

8 ☐ 5

20 ☐ 39

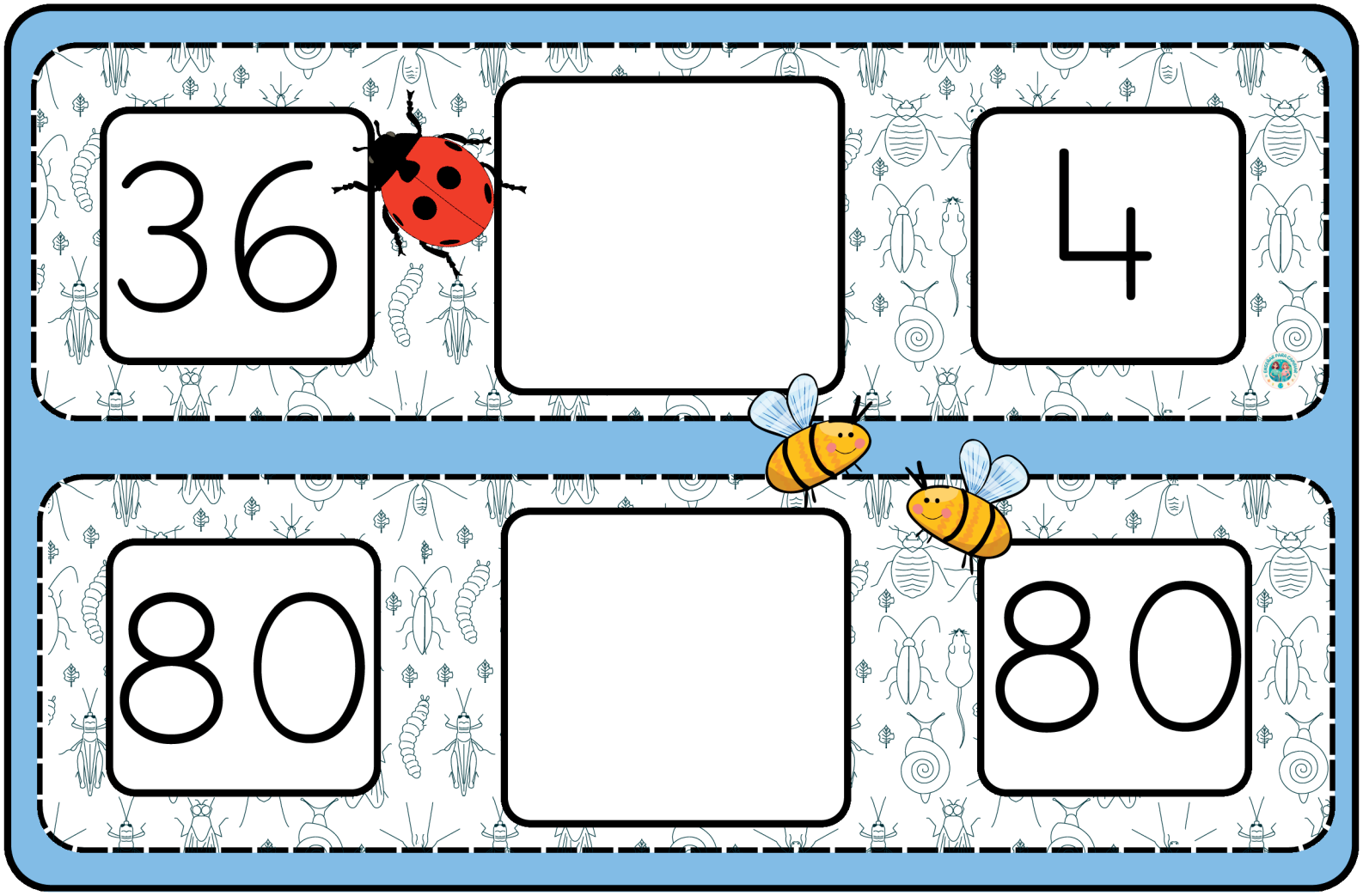

MISIÓN COMPLETADA

@ensenarparacambiar

MAYOR QUE MENOR QUE

MISIÓN COMPLETADA

@ensenarparacambiar

MAYOR QUE MENOR QUE

22 ☐ 12

33 ☐ 35

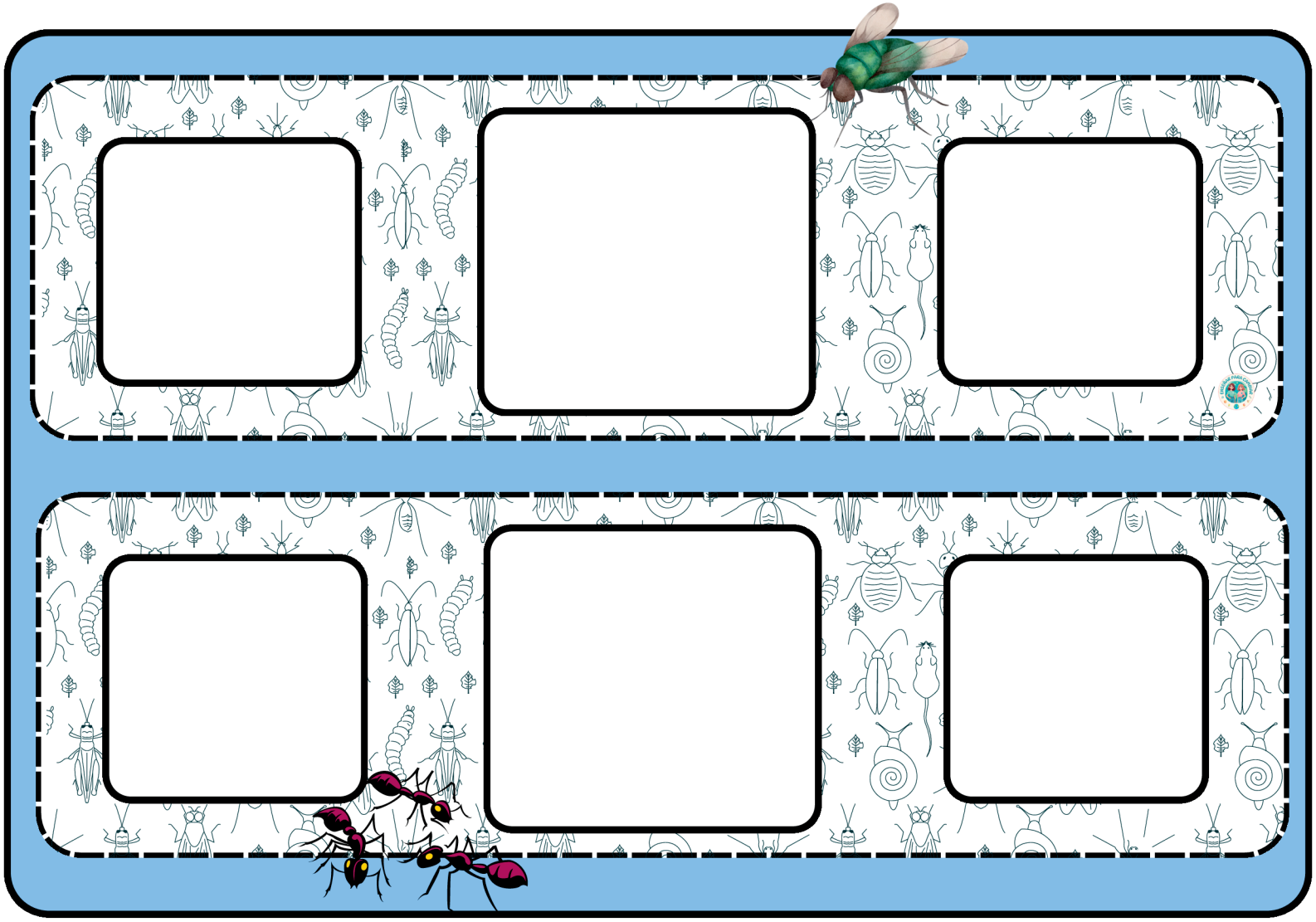

MISIÓN COMPLETADA

@ensenarparacambiar

MAYOR QUE MENOR QUE

MISIÓN COMPLETADA

@ensenarparacambiar

Recorta y colócalos en el lugar correcto

> mayor que	< menor que	= igual
> mayor que	< menor que	= igual
> mayor que	< menor que	= igual

@ensenarparacambiar

Recorta y colócalos en el lugar correcto

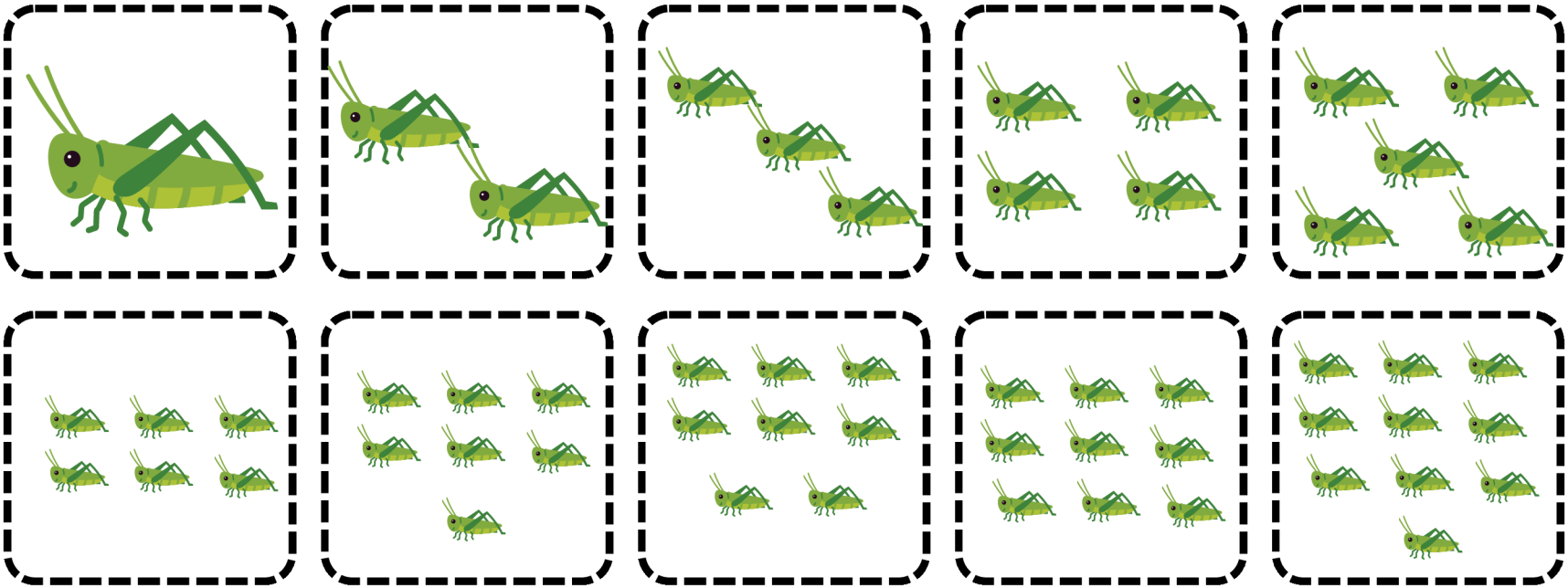

¿CUÁNTOS BICHOS HAY DENTRO DEL TARRO?

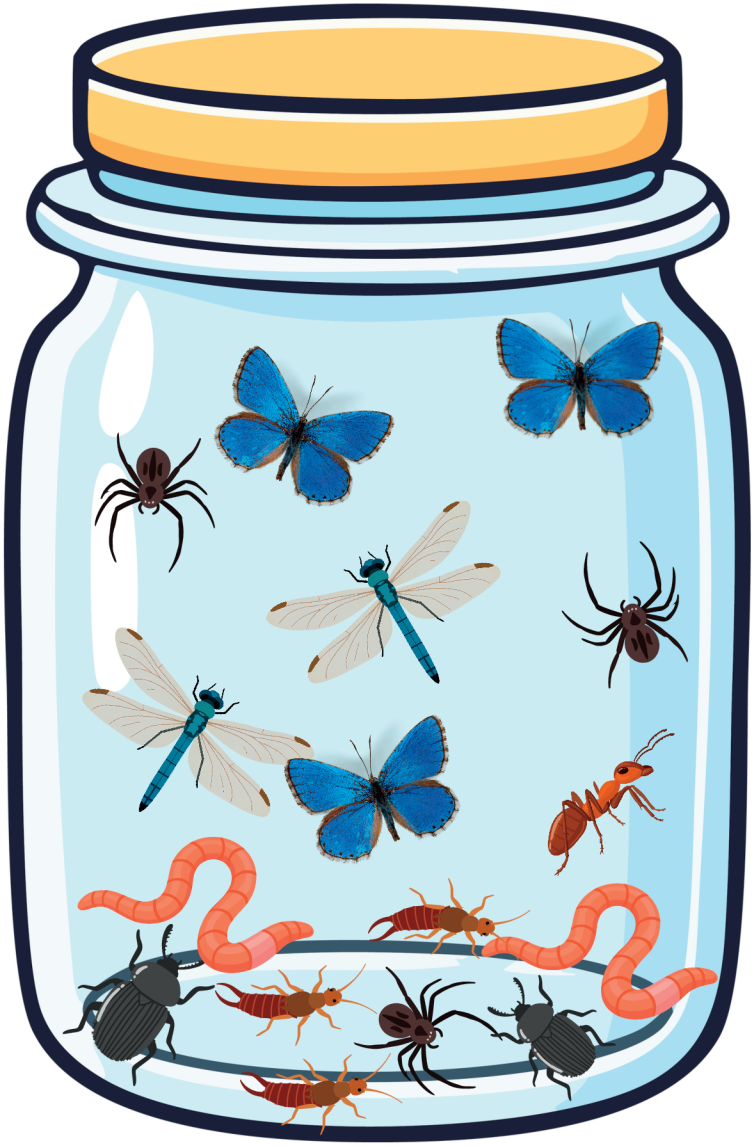

MISIÓN COMPLETADA

@ensenarparacambiar

¿CUÁNTOS BICHOS HAY FUERA DEL TARRO?

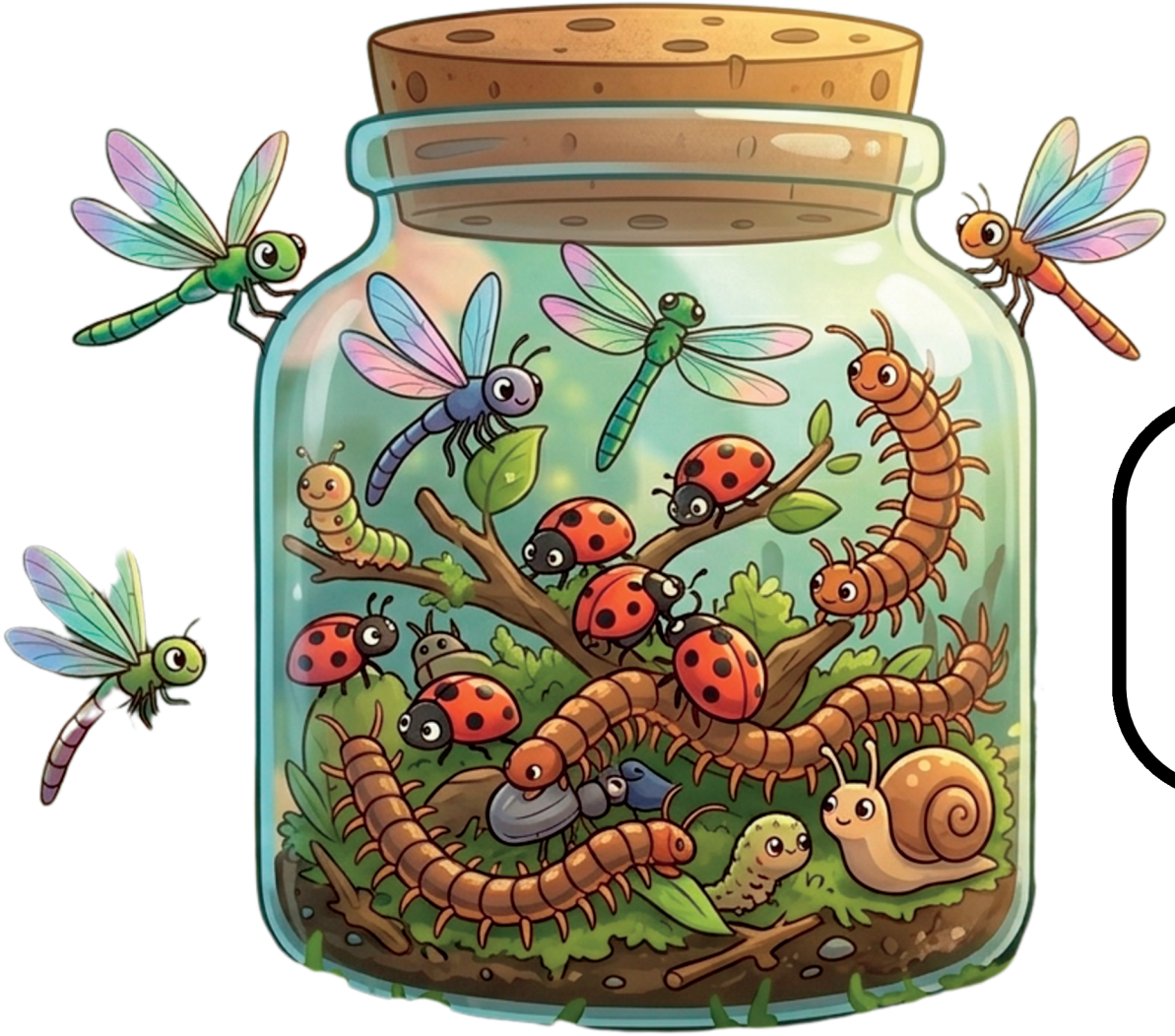

MISIÓN COMPLETADA

@ensenarparacambiar

¡SE ESCAPAN LOS BICHOS!

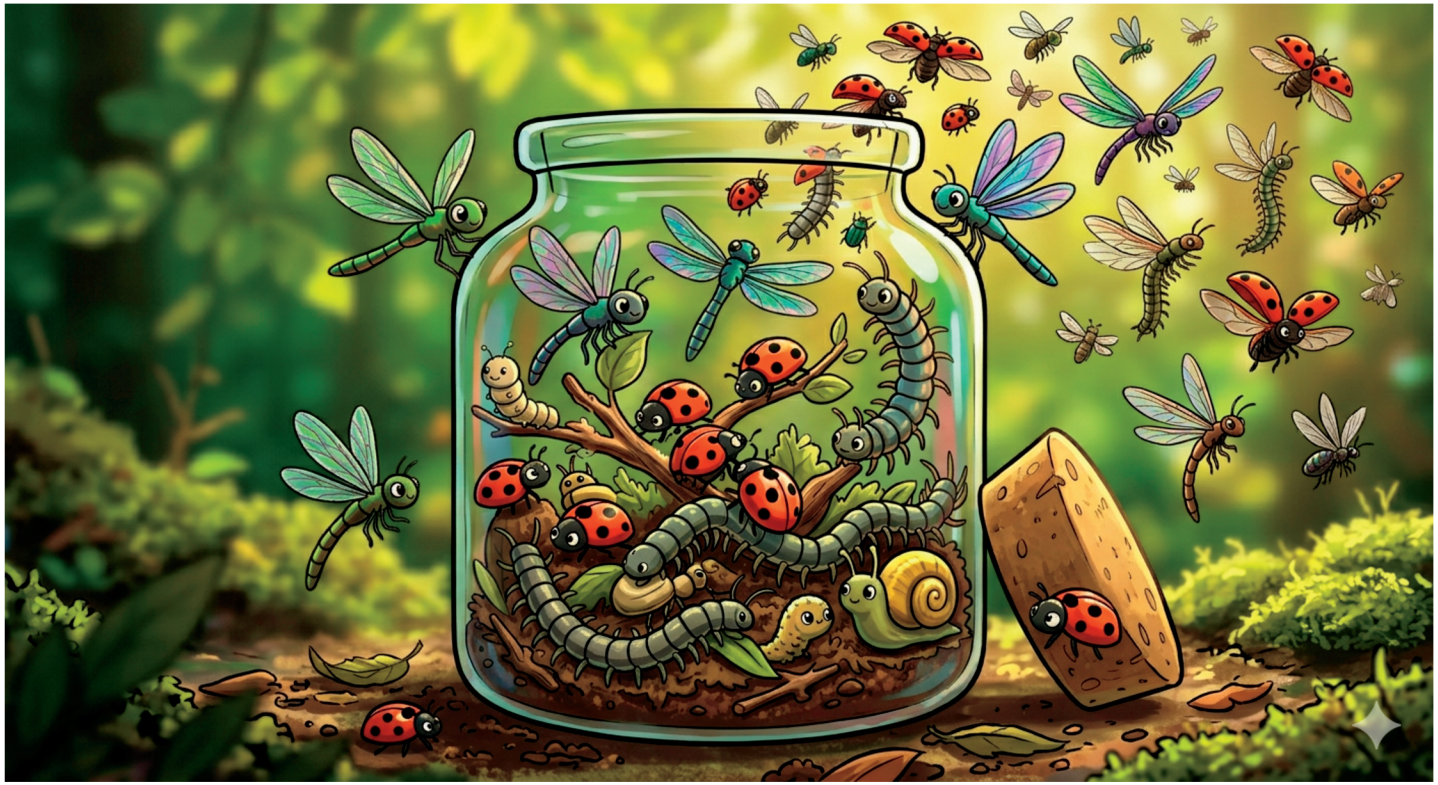

Cuenta los que se han escapado del bote

MISIÓN COMPLETADA